JUMP Math Inf.1

Libro Inf Parte 1 de 2

Índice

Unidad 1: Contar y numerar: números del 1 al 5	1
Unidad 2: Contar y numerar: comparar números del 1 al 5	39
Unidad 3: Geometría: figuras planas	69
Unidad 4: Contar y numerar: números del 6 al 10	107
Unidad 5: Contar y numerar: comparar hasta el 10	133
Unidad 6: Medidas y datos: categorías y clasificación	159

¡Pon aquí tu nombre o tu foto!

jump math™
MULTIPLYING POTENTIAL.

Copyright © 2017 JUMP Math

Se pueden reproducir fragmentos extraídos de esta publicación con el consentimiento escrito de JUMP Math o bajo el amparo de la ley.

En cualquier otro caso se reservan los derechos. Por tanto, se prohíbe la reproducción, el almacenamiento y la cesión de esta publicación de todas las maneras o a través de cualquier medio (electrónico, mecánico, fotocopia, escaneo, grabación, entre otros) excepto que se autorice de manera explícita.

UpSocial
www.upsocial.org
www.jumpmath.cl

Autores: Dr. Heather Betel, Dr. Francisco Kibedi, Julie Lorinc
Editores: Megan Burns, Liane Tsui, Julie Takasaki, Natalie Francis, Jackie Dulson, Janice Dyer, Rita Vanden Heuvel
Diseño e ilustraciones: Linh Lam, Fely Guinasao-Fernandes, Sawyer Paul
Diseño de la portada: Blakeley Words+Pictures
Fotografía de la portada: © Photo Pegah

Primera edición en español: septiembre de 2017

Publicado por UpSocial bajo acuerdo de licencia con JUMP Math (www.jumpmath.org).
Publicado originalmente por JUMP Math en inglés en Estados Unidos en 2016 bajo el título
JUMP Math Assessment & Practice Book K.2 (ISBN 978-1-927457-72-6).

Traducción, corrección y revisión: L'Apòstrof, SCCL (Alícia Almonacid, Laia Brossa, Mar Esteller, Eva Girona, Núria Vila)

Impresión: Salesianos Impresores S.A.

ISBN: 978-84-947359-3-6
Depósito legal: B 16972-2017

Impreso en Santiago, Chile, 2020

Este producto proviene de bosques manejados en forma sustentable y fuentes controladas
PEFC
PEFC/24-31-5000
www.pefc.org

Nota para educadores, familias y todos los que piensen que las matemáticas son tan importantes como las lenguas para el pleno funcionamiento de la sociedad.

Bienvenido a JUMP Math

Entrar en el mundo de JUMP Math significa creer que todos los niños y niñas tienen habilidades para la aritmética y para disfrutar de las matemáticas. El fundador y matemático John Mighton ha utilizado esta premisa para desarrollar este método innovador. Los recursos del programa aíslan y describen los conceptos de una manera tan clara y gradual que cualquiera puede entenderlos.

El programa JUMP Math consta de guías para los docentes (el núcleo del programa), lecciones interactivas para realizar en la pizarra, libros de práctica y evaluación para los alumnos, materiales de evaluación, programas de divulgación y formación para docentes. Para más información visiten la web de JUMP Math: **www.jumpmath.es**

Los educadores de los centros que implantan JUMP Math tienen acceso a las guías para docentes en nuestra web. Recomendamos que lean la introducción antes de utilizar estos recursos para poder entender la filosofía y la metodología de JUMP Math. Los libros de práctica y evaluación están pensados para que los alumnos los usen con la ayuda de adultos. Cada estudiante tiene unas necesidades únicas y es importante darle apoyo y animarlo a medida que trabaja el material.

Siempre que sea posible, dejen que los alumnos descubran los conceptos por sí mismos. En el ámbito de las matemáticas, los descubrimientos se pueden realizar de manera progresiva. Descubrir un paso nuevo es como encajar piezas de un rompecabezas: emocionante y gratificante.

Los ejercicios marcados con el dibujo deben realizarse en un cuaderno. Es necesario que los alumnos dispongan de un cuaderno de papel cuadriculado para resolver los ejercicios extras o por si necesitan espacio adicional para realizar cálculos.

Índice

PARTE 1

Unidad 1: Contar y numerar: números del 1 al 5

CCInf-1	Contar del 1 al 10	1
CCInf-2	Los números 1 y 2	4
CCInf-3	El número 3	7
CCInf-4v	Contar	10
CCInf-5	Contar 1, 2 y 3	12
CCInf-6	Contar 1, 2 y 3 (ampliación)	14
CCInf-7	Escribir el 1, el 2 y el 3	16
CCInf-8	Contar 4	19
CCInf-9	El número 4	22
CCInf-10	Escribir el 4	26
CCInf-11	Contar 5	28
CCInf-12	El número 5	32
CCInf-13	Escribir el 5	35
CCInf-14	Repaso de 1, 2, 3, 4 y 5	37

Unidad 2: Contar y numerar: comparar números del 1 al 5

CCInf-15	Contar hasta el 20	39
CCInf-16	*Más*	40
CCInf-17	*Igual a* (relacionar)	44
CCInf-18	*Igual a* (contar)	47
CCInf-19	*Mayor que* (relacionar)	50
CCInf-20	*Mayor que* (contar)	52
CCInf-21	*Menor que* (relacionar)	55
CCInf-22	*Menor que* (contar)	58
CCInf-23	Cero	61
CCInf-24	Comparar números del 1 al 5	65

Unidad 3: Geometría: figuras planas

GInf-1	Contar hasta el 30	69
GInf-2	Círculos	70
GInf-3	Cuadrados	73
GInf-4	Rectángulos	76
GInf-5	Esquinas y lados	79
GInf-6	Contar esquinas y lados	81
GInf-7	Más cuadrados y rectángulos	85
GInf-8	Triángulos	89
GInf-9	Describir y comparar figuras	92
GInf-10	Figuras abiertas y figuras cerradas	94
GInf-11	*Encima*	96
GInf-12	*Debajo*	99
GInf-13	*Al lado*	102
GInf-14	Componer figuras	104

Unidad 4: Contar y numerar: números del 6 al 10

CCInf-25	Contar hasta el 40	107
CCInf-26	Contar 6 y 7	108
CCInf-27	Los números 6 y 7	111
CCInf-28	Escribir el 6 y el 7	114
CCInf-29	Contar 8 y 9	116
CCInf-30	Los números 8 y 9	119
CCInf-31	Escribir el 8 y el 9	122
CCInf-32	Contar 10	124
CCInf-33	El número 10	127
CCInf-34	Escribir el 10	129
CCInf-35	Repaso de 0 a 10	131

Unidad 5: Contar y numerar: comparar hasta el 10

CCInf-36	Contar hasta el 50	133
CCInf-37	*Igual a*	134
CCInf-38	*Mayor que*	140
CCInf-39	*Menor que*	146
CCInf-40	*Uno más que*	152
CCInf-41	Comparar números	156

Unidad 6: Medidas y datos: categorías y clasificación

MDInf-1	Contar hasta el 60	159
MDInf-2	Clasificar en dos grupos	160
MDInf-3	Clasificar en tres grupos	164
MDInf-4	Varias maneras de clasificar	168
MDInf-5	Clasificar por número de esquinas y lados	170

PARTE 2

Unidad 7: Operaciones y razonamiento algebraico: sumar hasta 5

OAInf-1	Contar hasta el 70	1
OAInf-2	Contar hasta 5 a partir de un número	2
OAInf-3	Representar la suma	5
OAInf-4	Sumar con objetos	7
OAInf-5	Sumar con dibujos	10
OAInf-6	Agrupar con objetos	13
OAInf-7	Agrupar con dibujos (1)	16
OAInf-8	Agrupar con dibujos (2)	20
OAInf-9	Descomponer el 5	23
OAInf-10	Descomponer hasta el 5	25
OAInf-11	Sumar	28
OAInf-12	Sumar 0 y 1	30

Unidad 8: Operaciones y razonamiento algebraico: sumar hasta 10

OAInf-13	Contar hasta el 80	33
OAInf-14	Contar hasta 10 a partir de un número	34
OAInf-15	Representar la suma hasta 10	37
OAInf-16	Sumar hasta 10 con objetos (1)	39
OAInf-17	Sumar hasta 10 con dibujos (1)	42
OAInf-18	Sumar hasta 10 con objetos (2)	46
OAInf-19	Sumar hasta 10 con dibujos (2)	49
OAInf-20	Descomponer el 10	53
OAInf-21	Descomponer hasta el 10	56
OAInf-22	Sumar hasta 10	59
OAInf-23	Completar hasta 10	63
OAInf-24	Obtener 10	65

Unidad 9: Geometría: cuerpos geométricos

GInf-15	Contar hasta el 90	69
GInf-16	Esferas y cubos	70
GInf-17	Cilindros y conos	75
GInf-18	Caras y esquinas	79
GInf-19	*Delante* y *detrás*	83
GInf-20	*Junto a*	85
GInf-21	Construir cuerpos geométricos	87

Unidad 10: Números y operaciones en base diez: números del 11 al 20

NBTInf-1	Contar hasta el 100	89
NBTInf-2	Los números 11, 12 y 13	90
NBTInf-3	Descomponer el 11, el 12 y el 13	94
NBTInf-4	Obtener 11, 12 y 13	97
NBTInf-5	Los números 14, 15 y 16	100
NBTInf-6	Descomponer el 14, el 15 y el 16	104
NBTInf-7	Obtener 14, 15 y 16	107
NBTInf-8	Los números 17, 18 y 19	110
NBTInf-9	Descomponer el 17, el 18 y el 19	114
NBTInf-10	Obtener 17, 18 y 19	117
NBTInf-11	El número 20	120
NBTInf-12	Contar hasta 20 con tablas	123

Unidad 11: Operaciones y razonamiento algebraico: restar hasta 5

OAInf-25	Contar de 10 en 10	125
OAInf-26	Representar la resta	127
OAInf-27	Restar con objetos (1)	130
OAInf-28	Restar con objetos (2)	134
OAInf-29	Restar con dibujos	138
OAInf-30	Restas	142
OAInf-31	Restar	145

OAInf-32	Escribir restas	148
OAInf-33	Componer el 5	150

Unidad 12: Operaciones y razonamiento algebraico: restar hasta 10

OAInf-34	Contar hasta 50 a partir de un número	153
OAInf-35	Representar la resta hasta 10	155
OAInf-36	Restar de 10 con objetos	157
OAInf-37	Restar hasta 10 con objetos	160
OAInf-38	Restar hasta 10 con dibujos	163
OAInf-39	Restar hasta 10	166
OAInf-40	Escribir restas hasta 10	169
OAInf-41	Componer el 10	173

Unidad 13: Operaciones y razonamiento algebraico: fluidez hasta 5

OAInf-42	Contar hasta 100 a partir de un número	177
OAInf-43	Sumar números pequeños	180
OAInf-44	Fluidez con la suma	184
OAInf-45	Restar números pequeños	187
OAInf-46	Fluidez con la resta	190
OAInf-47	Familias de números	193
OAInf-48	Sumar números al 5	197

Unidad 14: Medidas y datos: medidas

MDInf-6	Capacidad	199
MDInf-7	Altura	201
MDInf-8	Longitud	204
MDInf-9	Peso	207
MDInf-10	Formas de ser mayor o menor	209
MDInf-11	Componer figuras (ampliación)	212

Nombre _____

CCInf-1 Contar del 1 al 10

☐ Colorea.

1.

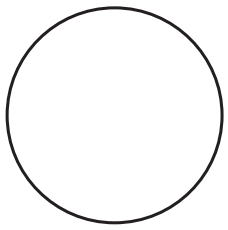

2.

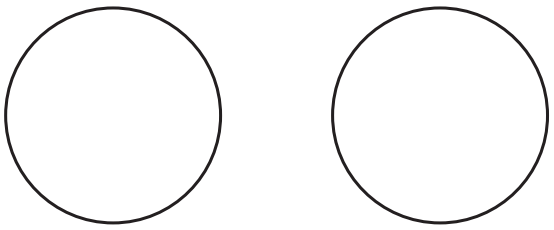

COPYRIGHT © 2017 JUMP MATH: PROHIBIDA LA REPRODUCCIÓN. EDICIÓN EN ESPAÑOL

Colorea.

3.

4.

COPYRIGHT © 2017 JUMP MATH: PROHIBIDA LA REPRODUCCIÓN. EDICIÓN EN ESPAÑOL

Nombre _____

Colorea.

5. EXTRA

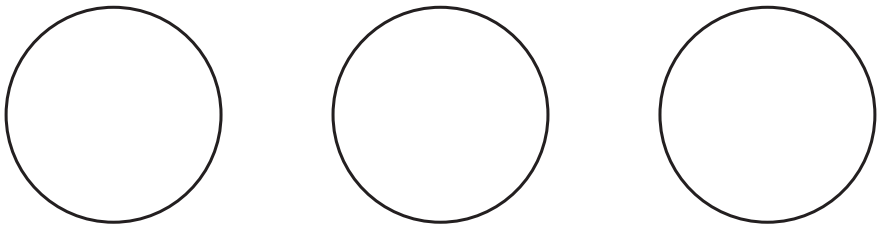

6. EXTRA

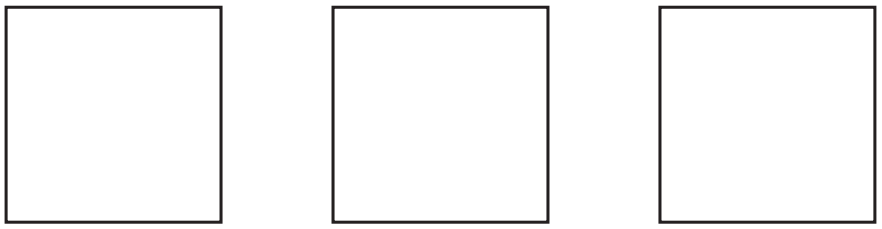

COPYRIGHT © 2017 JUMP MATH: PROHIBIDA LA REPRODUCCIÓN. EDICIÓN EN ESPAÑOL

CCInf-2 Los números 1 y 2

☐ Pega el número 1 o 2.

1.

2.

3.

4.

5.

6.

COPYRIGHT © 2017 JUMP MATH: PROHIBIDA LA REPRODUCCIÓN. EDICIÓN EN ESPAÑOL

Nombre _____

☐ Pega un dibujo de 1 o 2.

7.

2

8.

1

9.

1

10.

2

11.

2

12.

1

COPYRIGHT © 2017 JUMP MATH: PROHIBIDA LA REPRODUCCIÓN. EDICIÓN EN ESPAÑOL

☐ **EXTRA:** Colorea ☺ si coincide. Colorea ☹ si no coincide.

13.

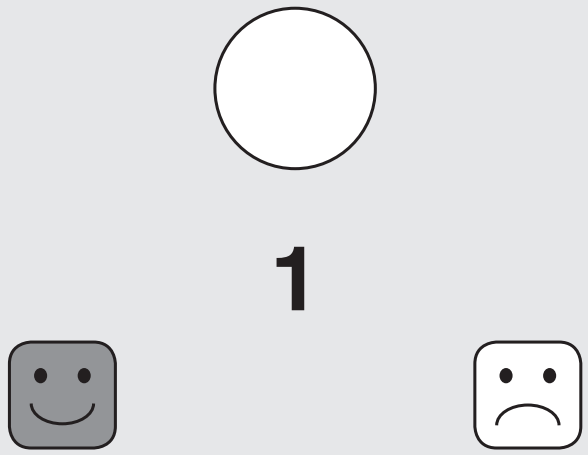

14.

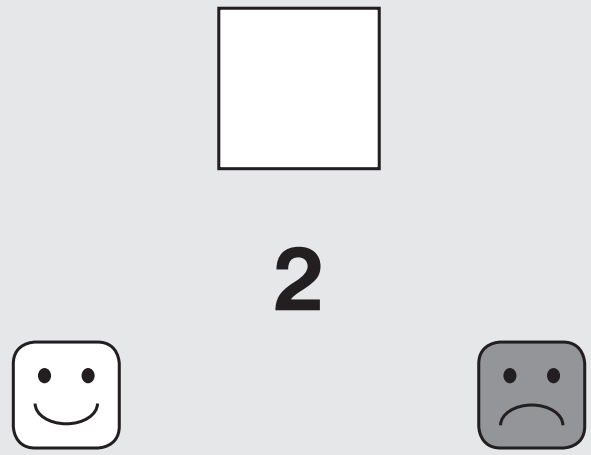

15.

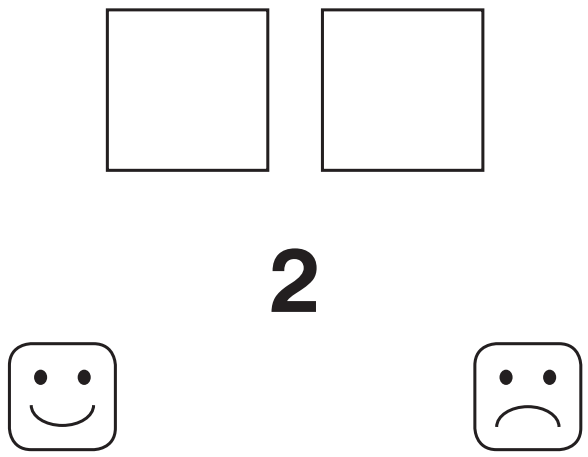

16.

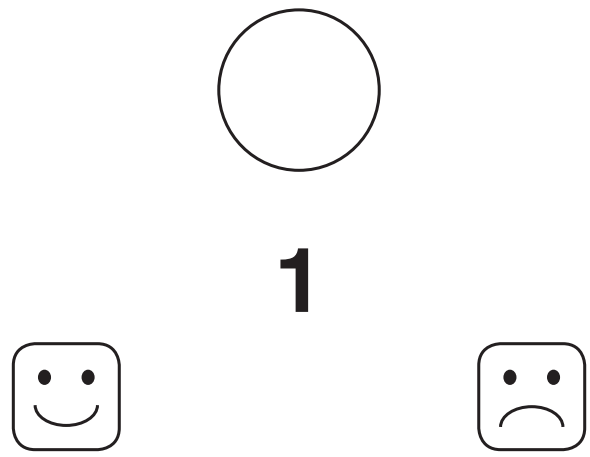

17.

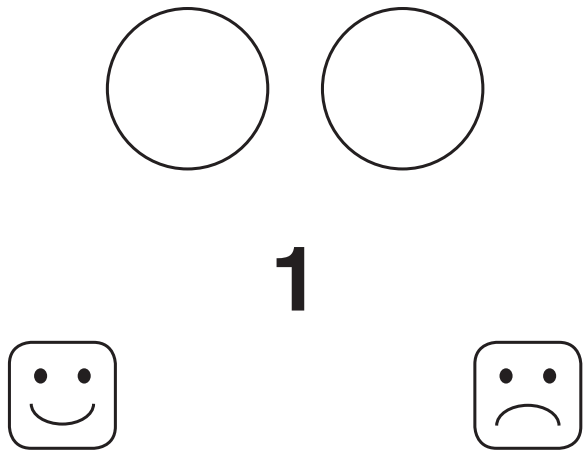

18.

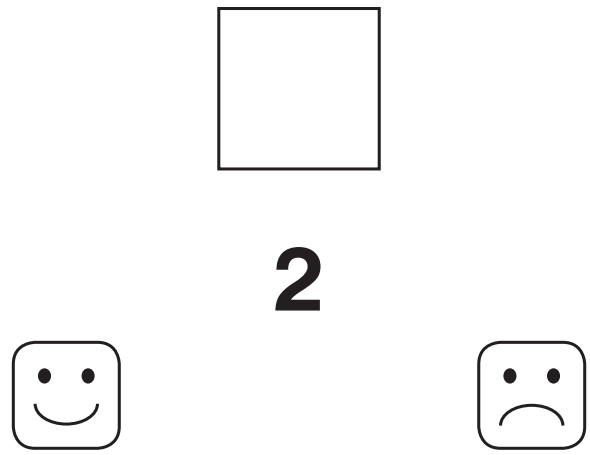

COPYRIGHT © 2017 JUMP MATH: PROHIBIDA LA REPRODUCCIÓN. EDICIÓN EN ESPAÑOL

Nombre _____

CCInf-3 El número 3

☐ Pega el número 1, 2 o 3.

1.

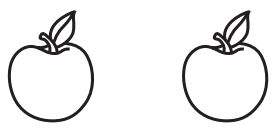

2.

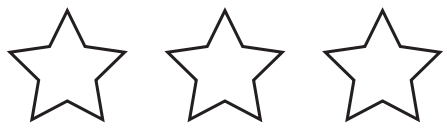

3.

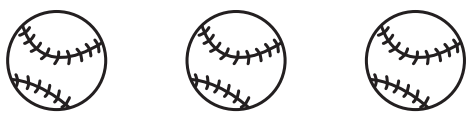

4.

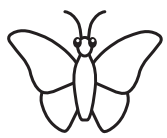

5.

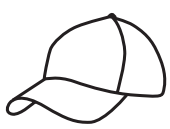

6.

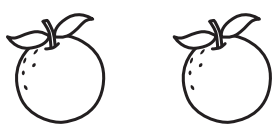

COPYRIGHT © 2017 JUMP MATH: PROHIBIDA LA REPRODUCCIÓN. EDICIÓN EN ESPAÑOL

☐ Pega un dibujo de 1, 2 o 3.

7.

2

8.

1

9.

3

10.

2

11.

1

12.

3

COPYRIGHT © 2017 JUMP MATH: PROHIBIDA LA REPRODUCCIÓN. EDICIÓN EN ESPAÑOL

Nombre _____

☐ **EXTRA:** Colorea ☺ si es correcto. Colorea ☹ si no es correcto.

13.

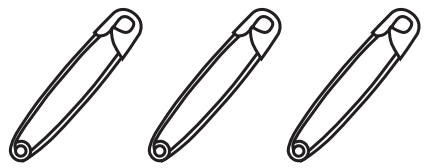

2

14.

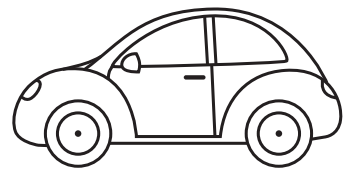

1

15.

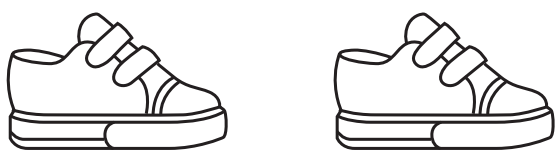

1

16.

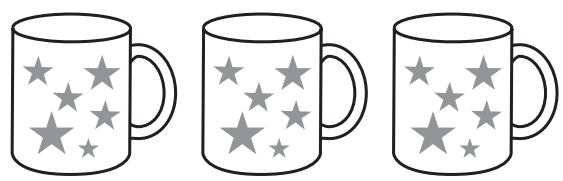

3

17.

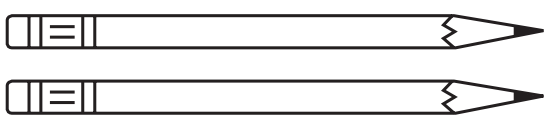

2

18.

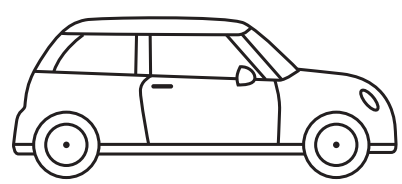

3

COPYRIGHT © 2017 JUMP MATH: PROHIBIDA LA REPRODUCCIÓN. EDICIÓN EN ESPAÑOL

☐ Cuenta.

1.

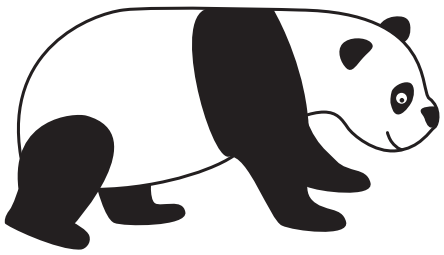

2.

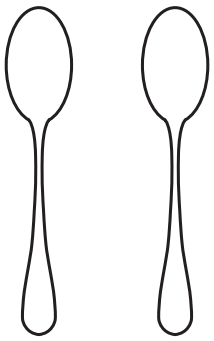

3.

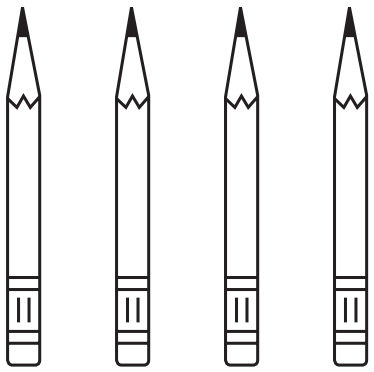

4.

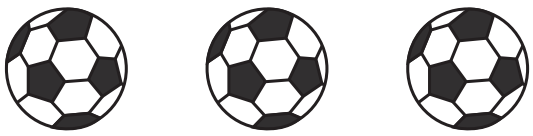

5.

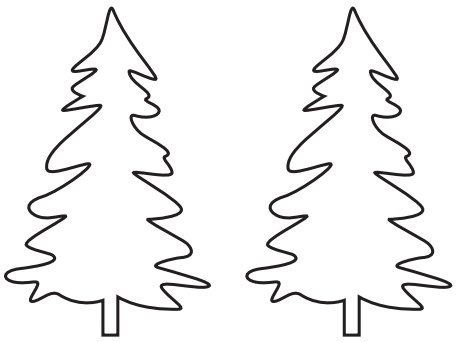

6.

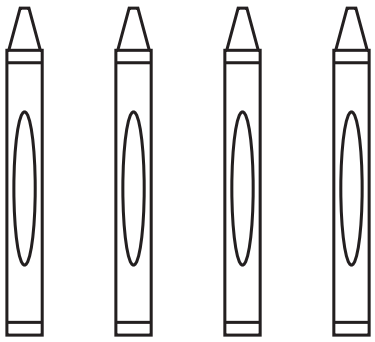

COPYRIGHT © 2017 JUMP MATH: PROHIBIDA LA REPRODUCCIÓN. EDICIÓN EN ESPAÑOL

Nombre _____

☐ Cuenta.

7.

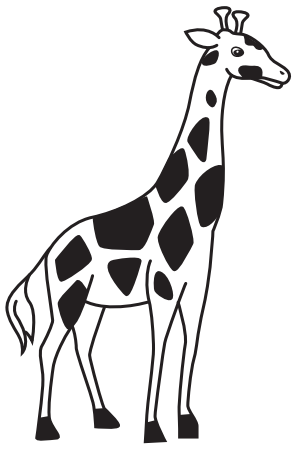

8.

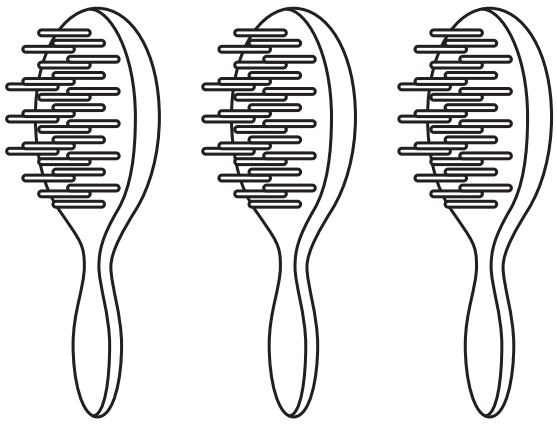

9.

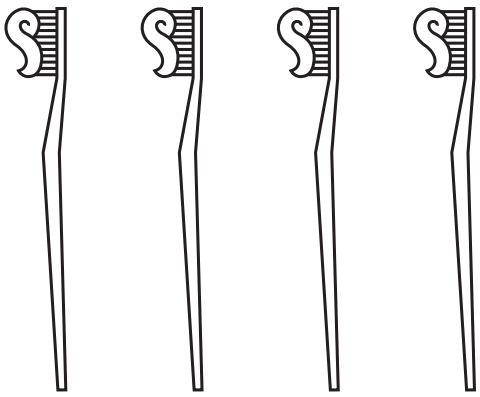

10.

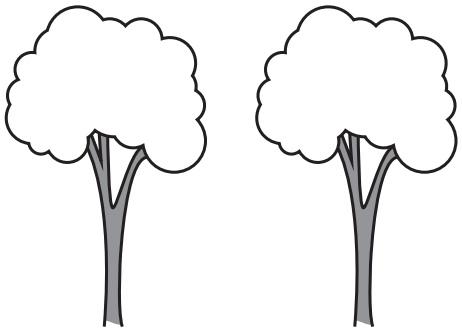

11.

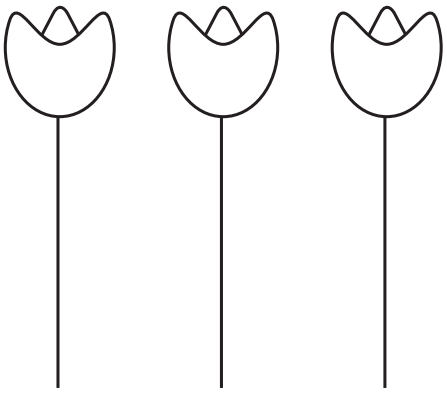

12.

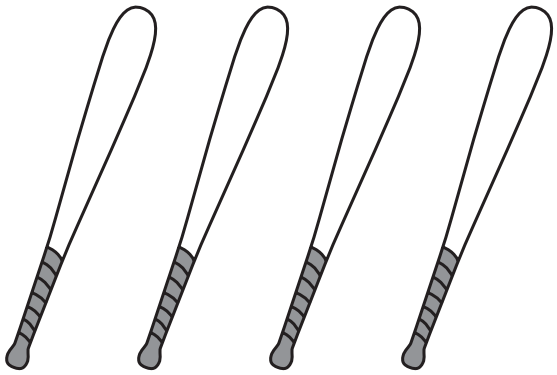

COPYRIGHT © 2017 JUMP MATH: PROHIBIDA LA REPRODUCCIÓN. EDICIÓN EN ESPAÑOL

☐ Cuenta y rodea el número.

1.

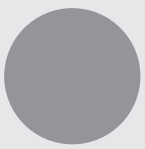

① 2 3

2.

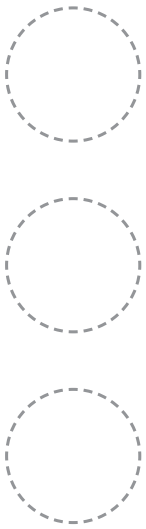

1 2 3

3.

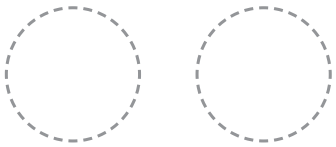

1 2 3

4.

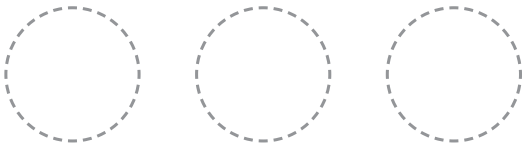

1 2 3

COPYRIGHT © 2017 JUMP MATH: PROHIBIDA LA REPRODUCCIÓN. EDICIÓN EN ESPAÑOL

Nombre _____

Cuenta y rodea el número.

5.

1 2 3

6.

1 2 3

7.

1 2 3

8.

1 2 3

COPYRIGHT © 2017 JUMP MATH: PROHIBIDA LA REPRODUCCIÓN. EDICIÓN EN ESPAÑOL

Contar 1, 2 y 3 (ampliación)

☐ Cuenta y tacha.

1.

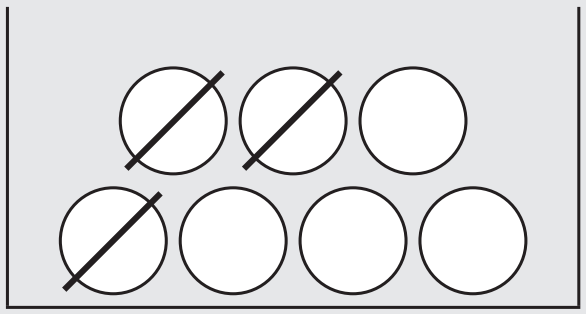

3

2.

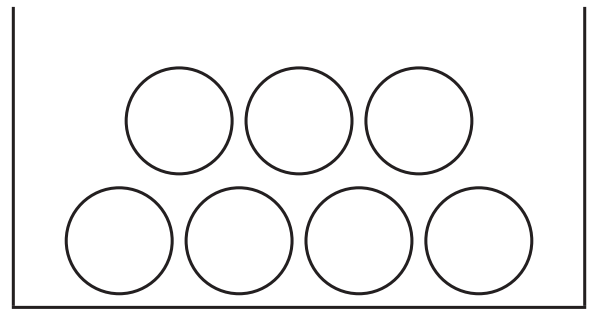

1

3.

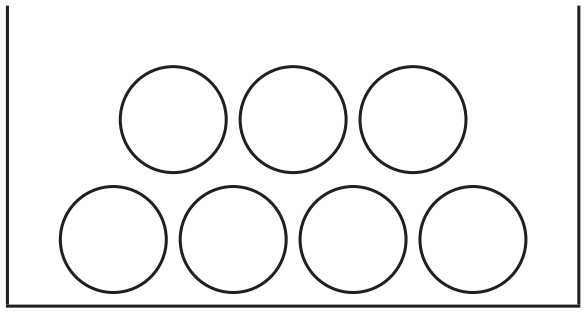

2

4.

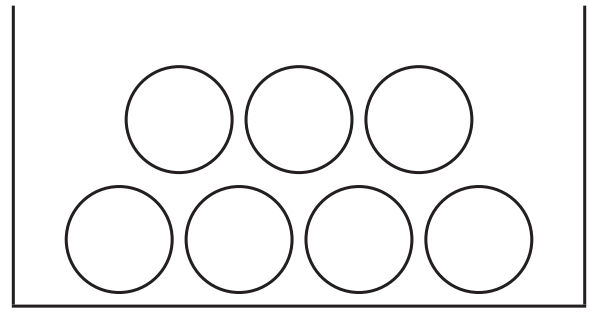

3

5.

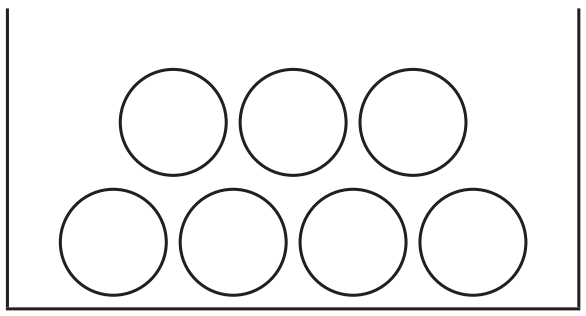

1

6.

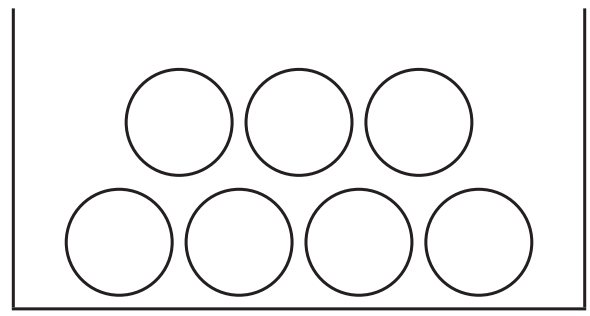

2

COPYRIGHT © 2017 JUMP MATH: PROHIBIDA LA REPRODUCCIÓN. EDICIÓN EN ESPAÑOL

Nombre _____

☐ **EXTRA:** Cuenta y tacha.

7.

3

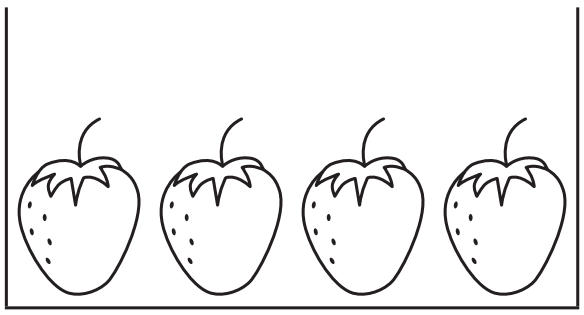

8.

2

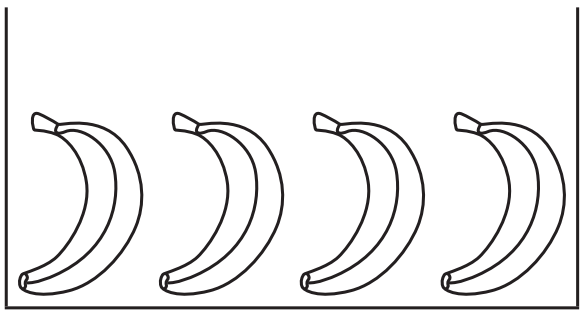

9.

1

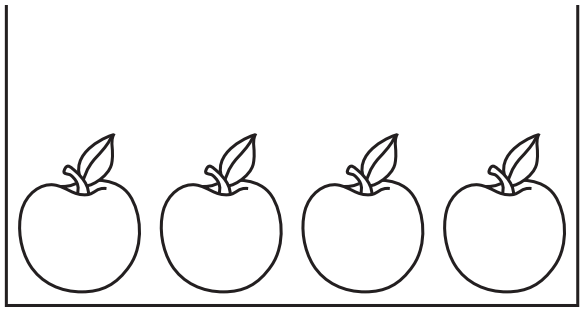

10.

3

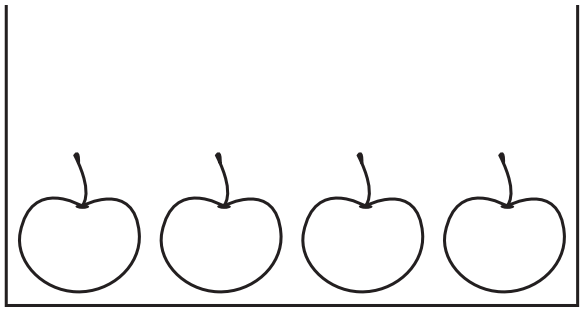

11.

2

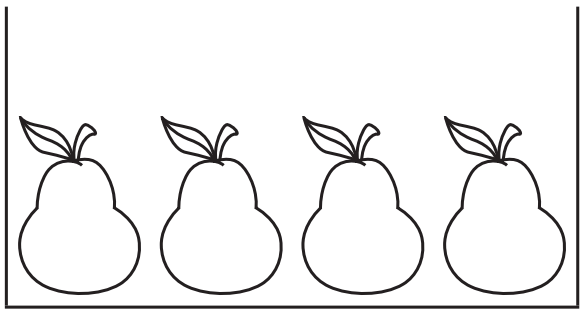

12.

1

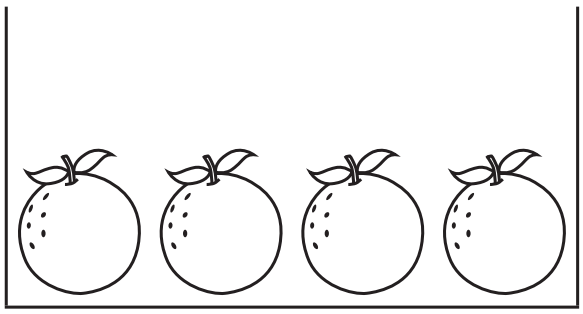

COPYRIGHT © 2017 JUMP MATH: PROHIBIDA LA REPRODUCCIÓN. EDICIÓN EN ESPAÑOL

CCInf-7 Escribir el 1, el 2 y el 3

☐ Repasa.

1.

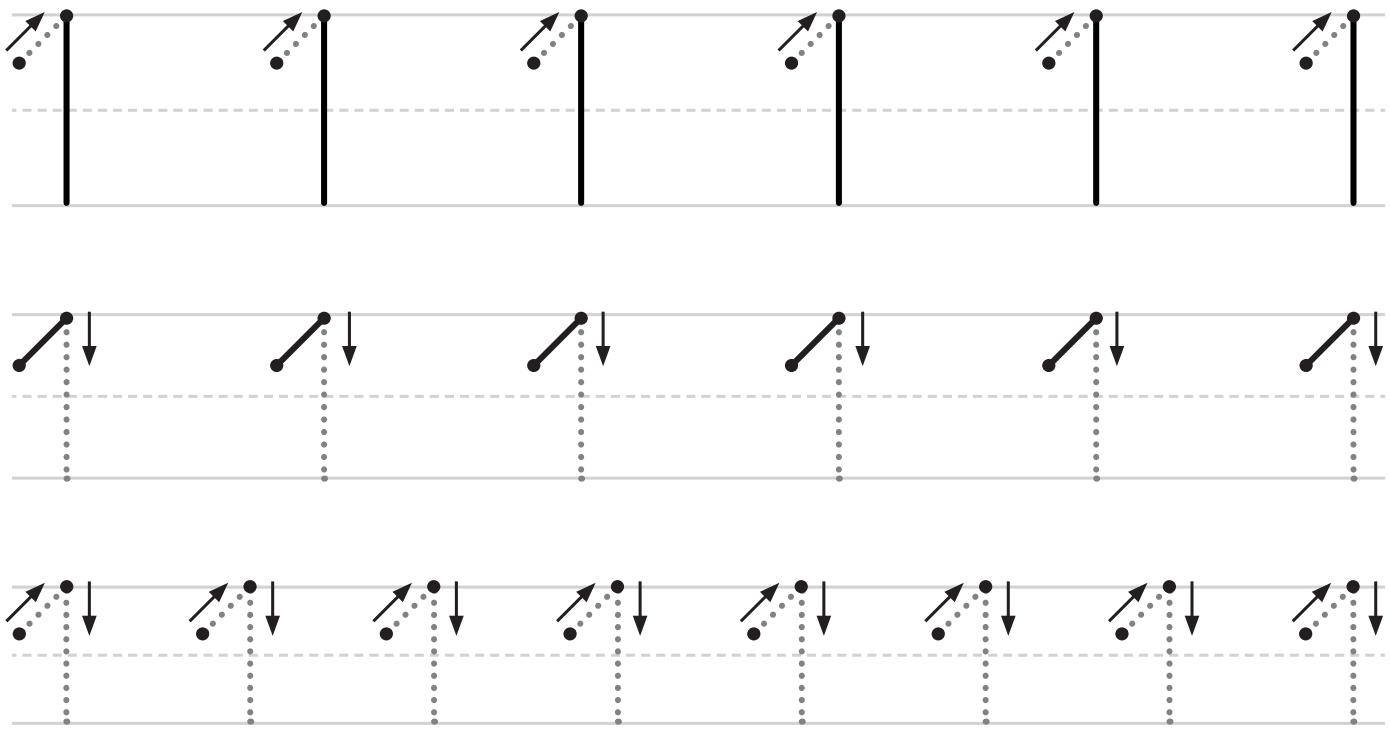

2.

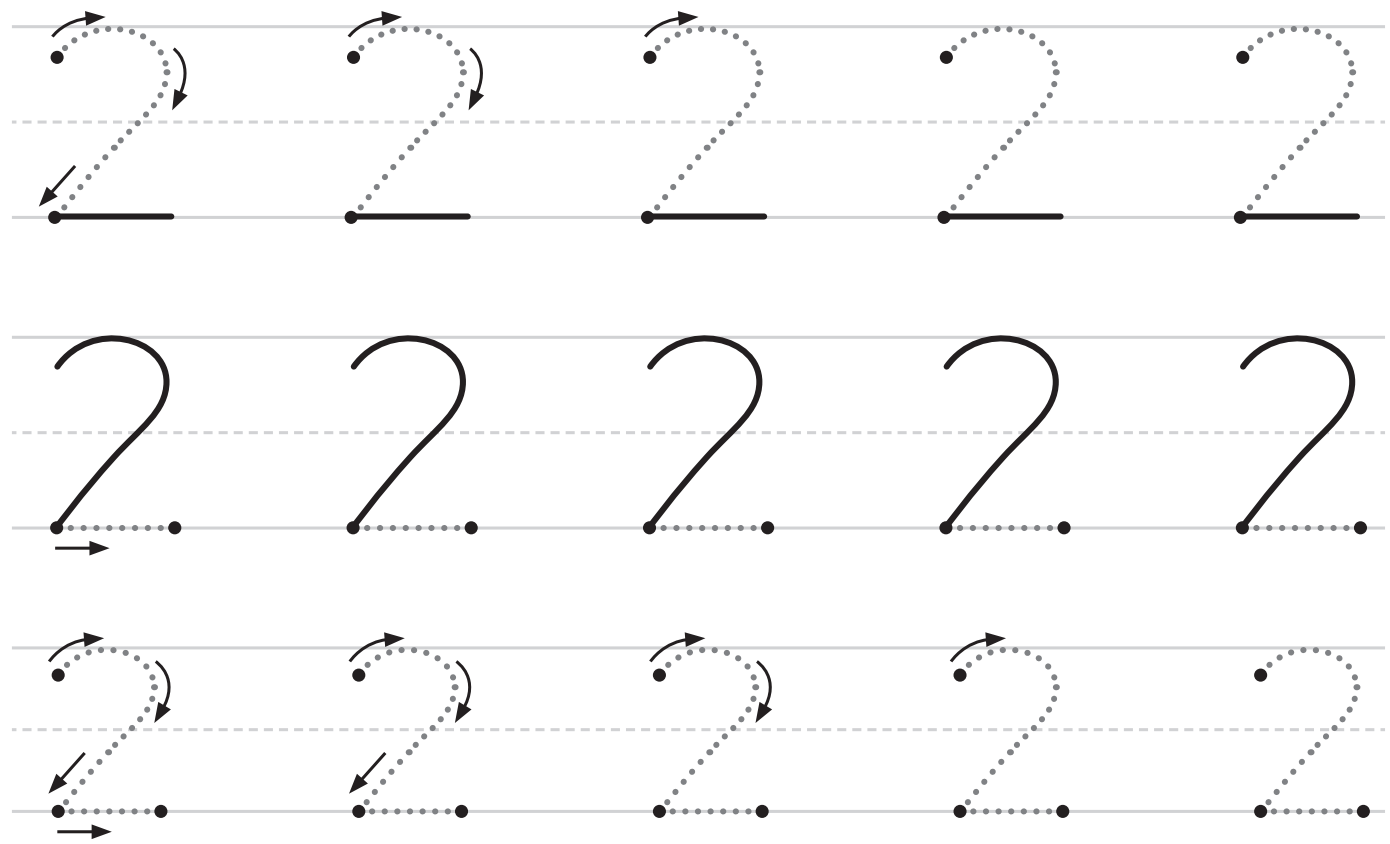

COPYRIGHT © 2017 JUMP MATH: PROHIBIDA LA REPRODUCCIÓN. EDICIÓN EN ESPAÑOL

Nombre _____

☐ Repasa.

3.

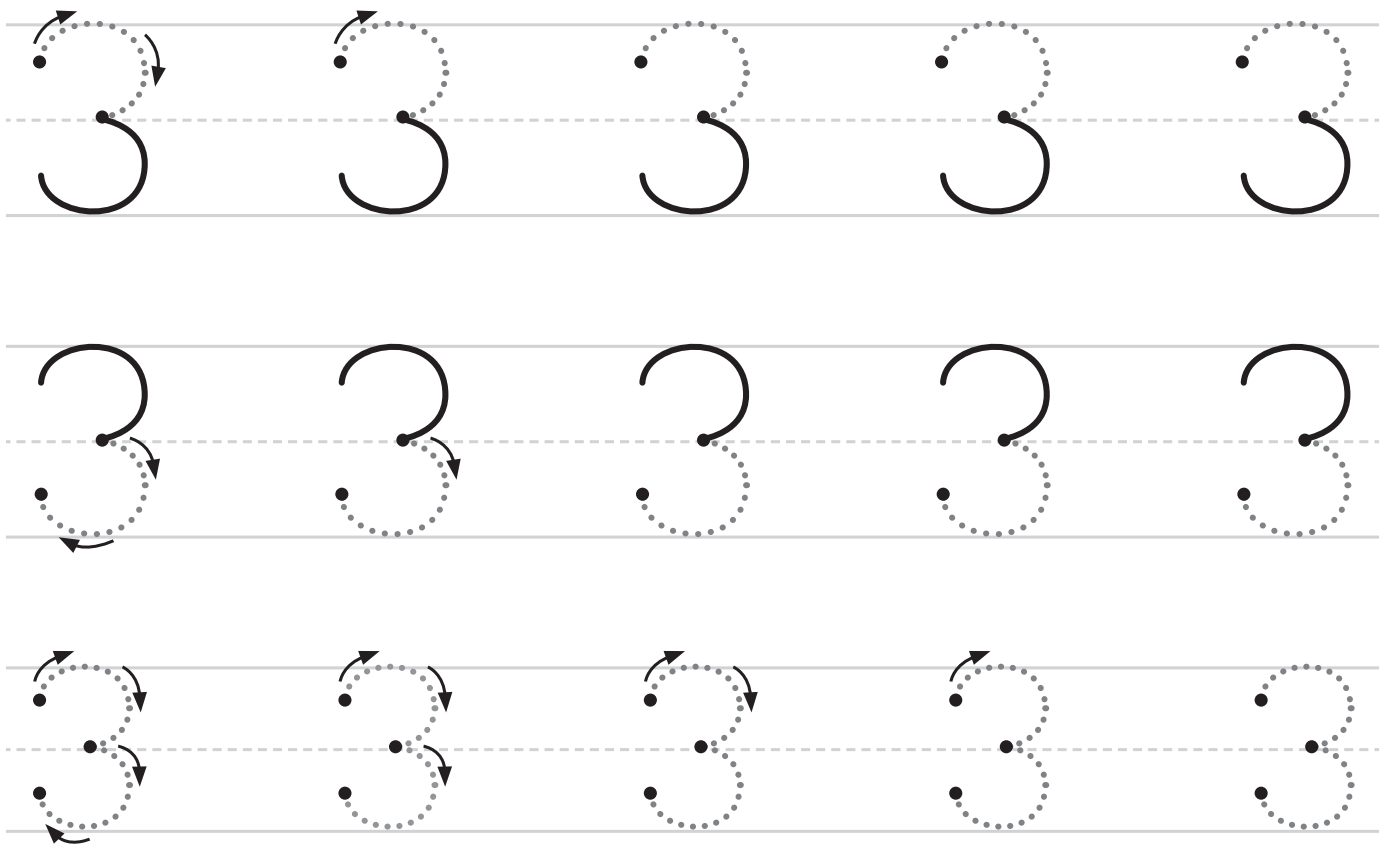

4.

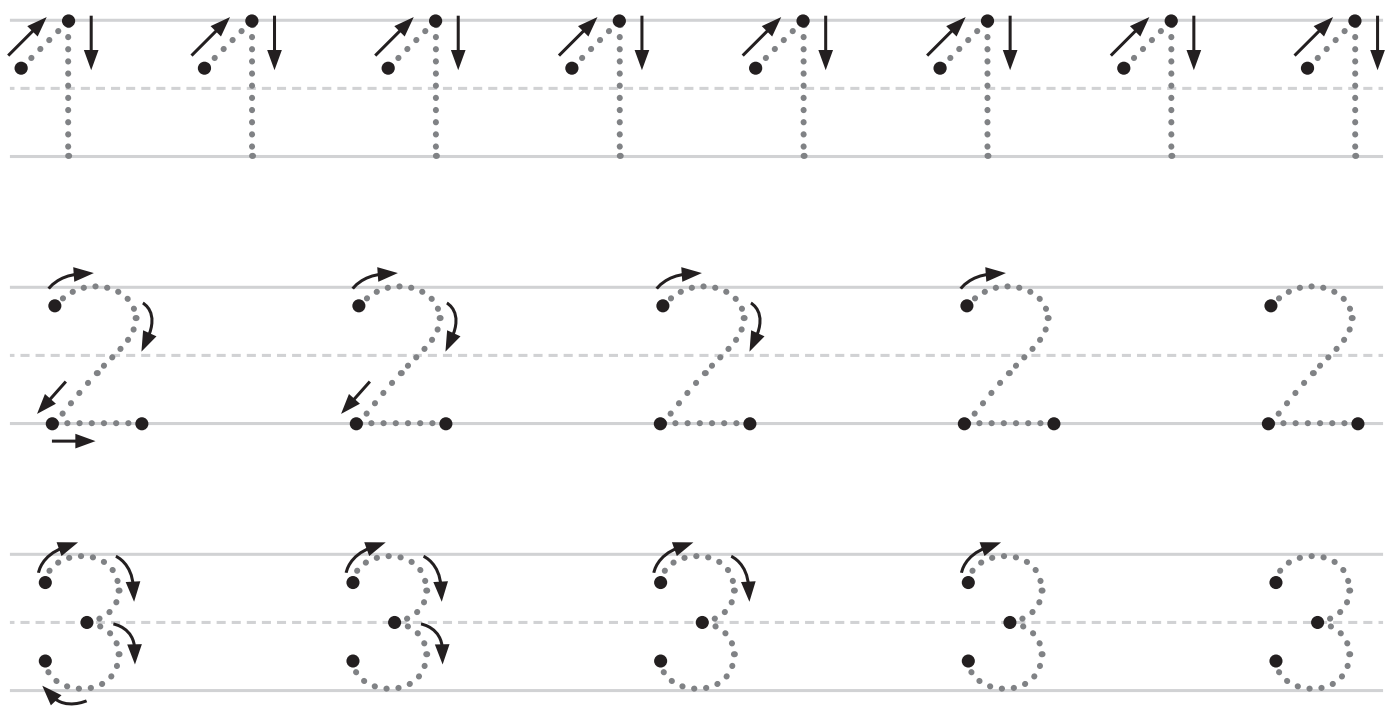

COPYRIGHT © 2017 JUMP MATH: PROHIBIDA LA REPRODUCCIÓN. EDICIÓN EN ESPAÑOL

☐ Repasa y colorea.

5.

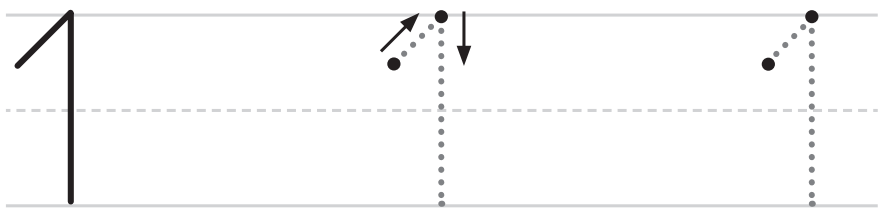

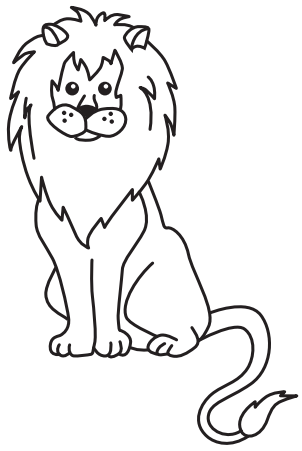

6.

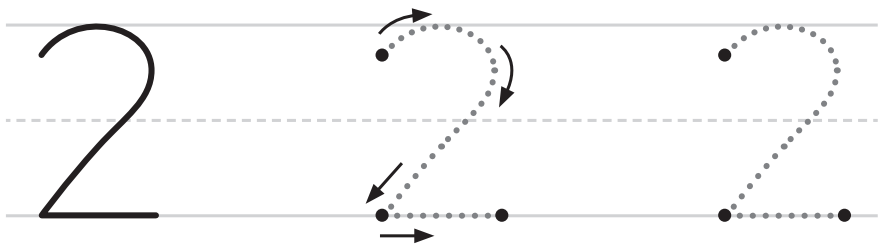

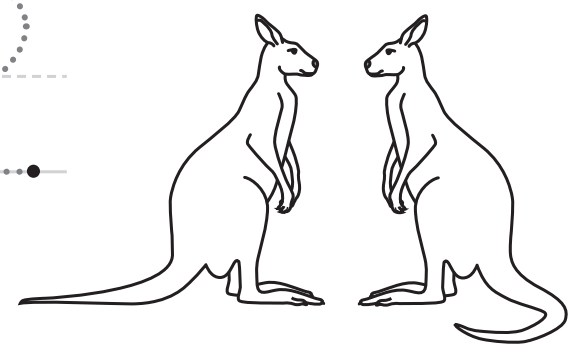

7.

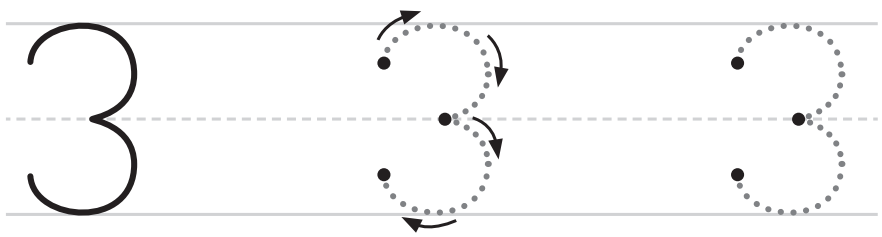

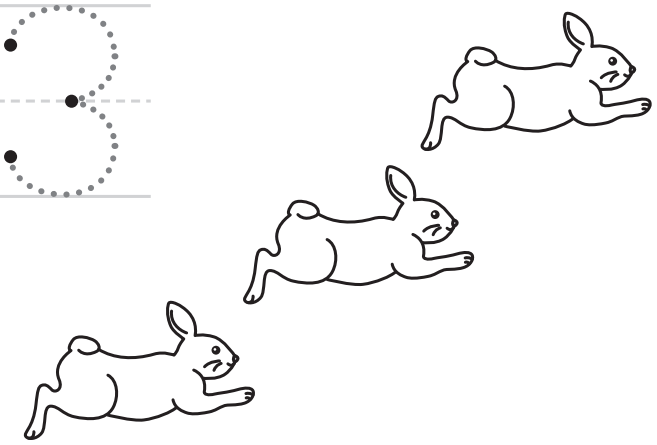

COPYRIGHT © 2017 JUMP MATH: PROHIBIDA LA REPRODUCCIÓN. EDICIÓN EN ESPAÑOL

Nombre _____

CCInf-8 Contar 4

☐ Usa ●. Cuenta.

1.

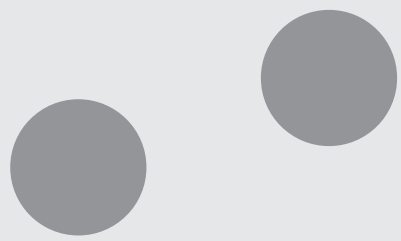

1 ② 3 4

2.

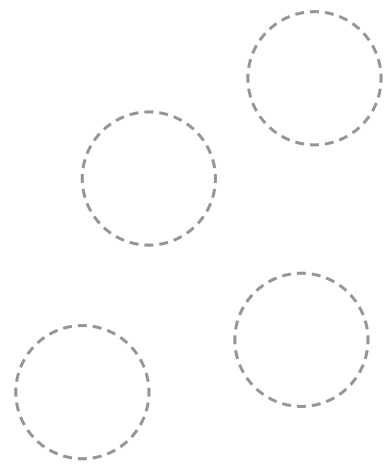

1 2 3 4

3.

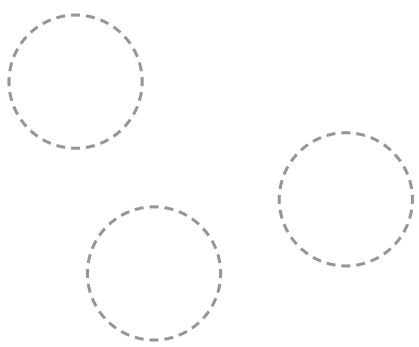

1 2 3 4

4.

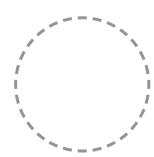

1 2 3 4

COPYRIGHT © 2017 JUMP MATH: PROHIBIDA LA REPRODUCCIÓN. EDICIÓN EN ESPAÑOL

☐ Cuenta y tacha.

5.

4

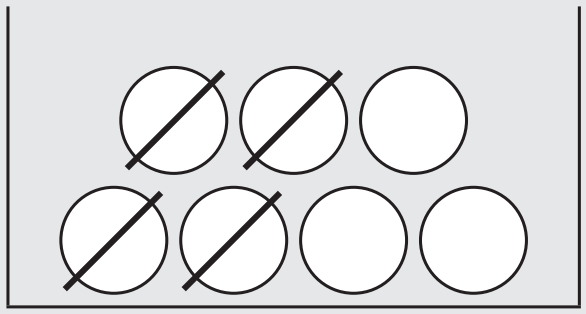

6.

2

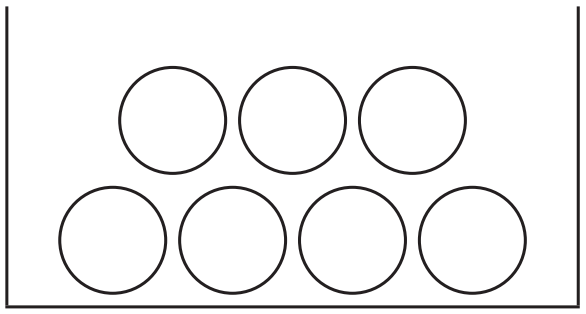

7.

1

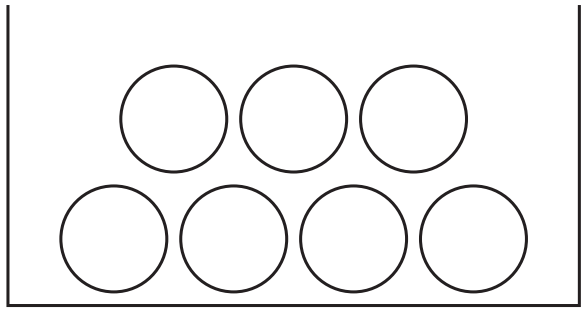

8.

3

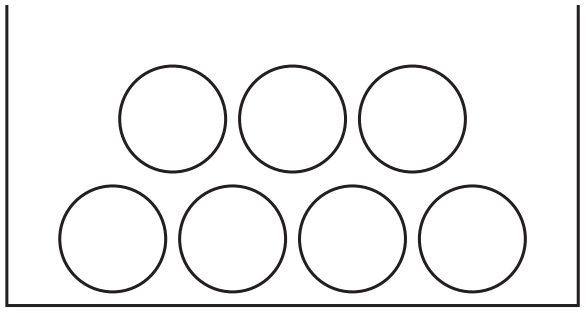

9.

3

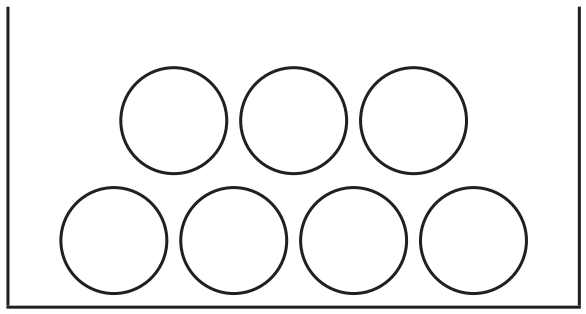

10.

4

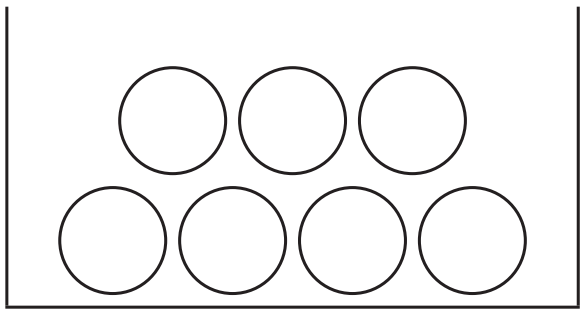

COPYRIGHT © 2017 JUMP MATH: PROHIBIDA LA REPRODUCCIÓN. EDICIÓN EN ESPAÑOL

Nombre _____

☐ **EXTRA:** Cuenta y tacha.

11.

3

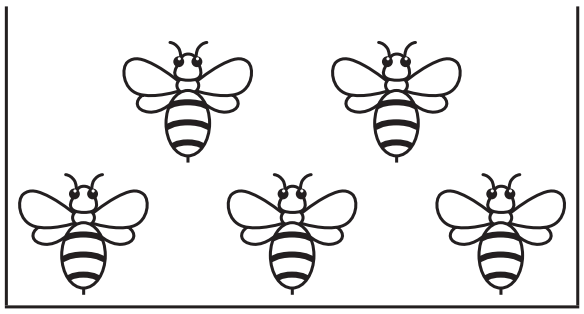

12.

2

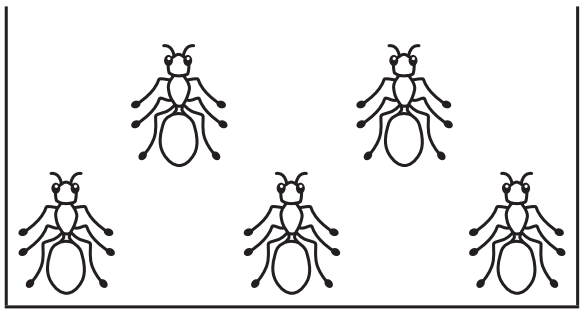

13.

4

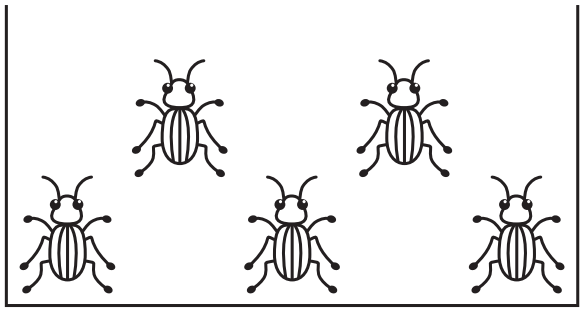

14.

1

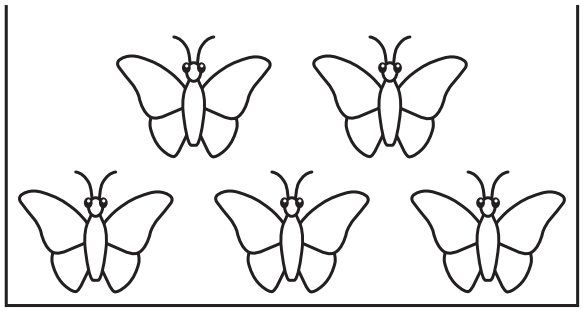

15.

3

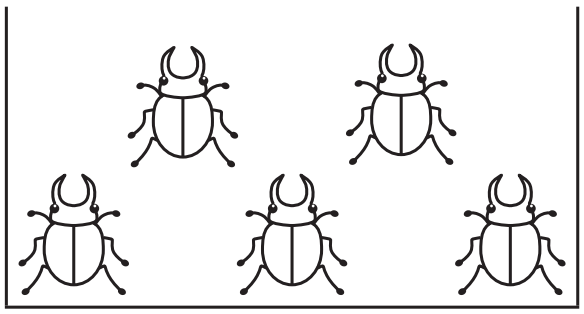

16.

4

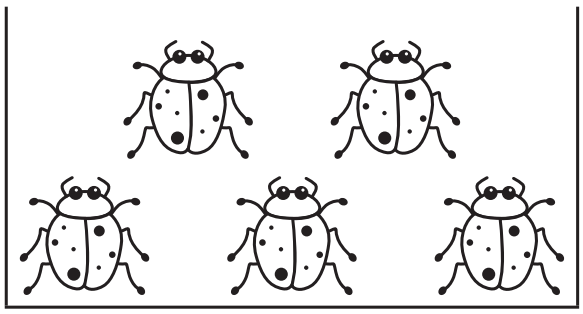

COPYRIGHT © 2017 JUMP MATH: PROHIBIDA LA REPRODUCCIÓN. EDICIÓN EN ESPAÑOL

CCInf-9 El número 4

☐ Pega el número 3 o 4.

1.

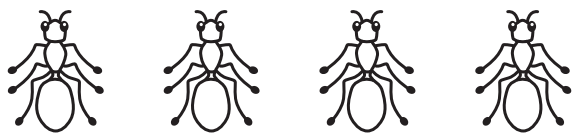

2.

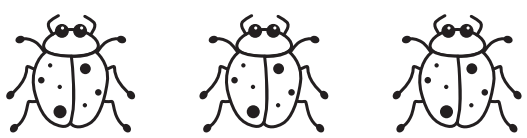

3.

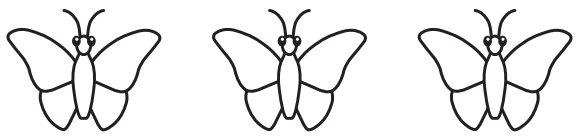

4.

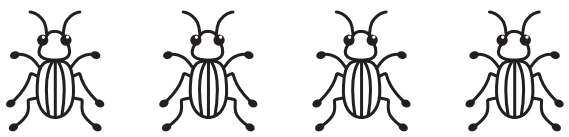

5.

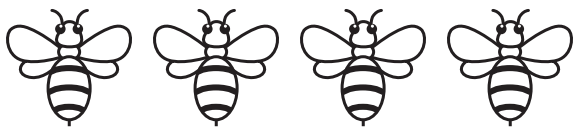

6.

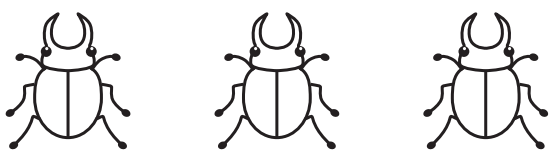

COPYRIGHT © 2017 JUMP MATH: PROHIBIDA LA REPRODUCCIÓN. EDICIÓN EN ESPAÑOL

Nombre _____

☐ Pega el número 1, 2, 3 o 4.

7.

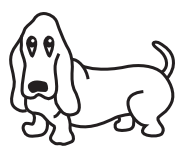

8.

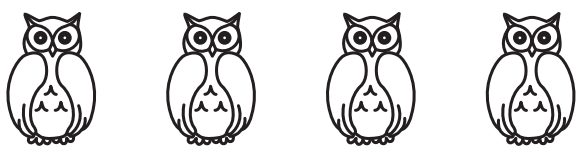

9.

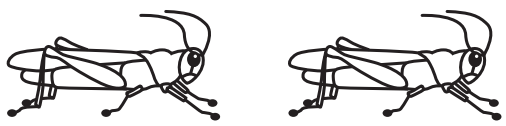

10.

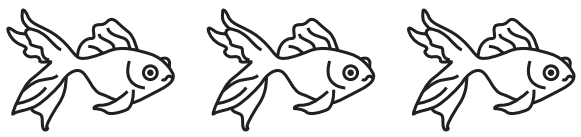

11.

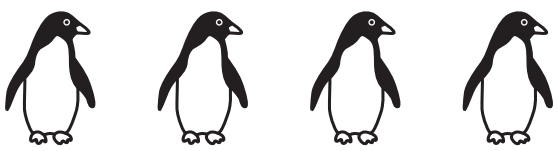

12.

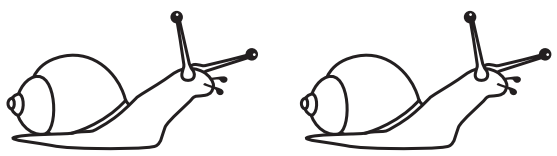

COPYRIGHT © 2017 JUMP MATH: PROHIBIDA LA REPRODUCCIÓN. EDICIÓN EN ESPAÑOL

☐ Pega un dibujo de 1, 2, 3 o 4.

13.

3

14.

1

15.

2

16.

4

17.

4

18.

3

COPYRIGHT © 2017 JUMP MATH: PROHIBIDA LA REPRODUCCIÓN. EDICIÓN EN ESPAÑOL

Nombre _____

☐ **EXTRA:** Colorea ☺ si es correcto. Colorea ☹ si no es correcto.

19.

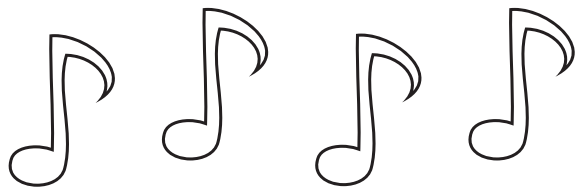

4

20.

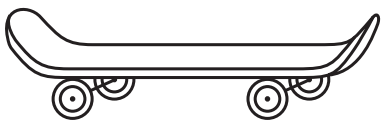

2

21.

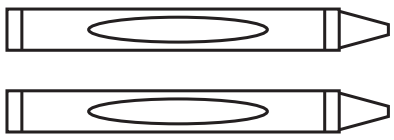

1

22.

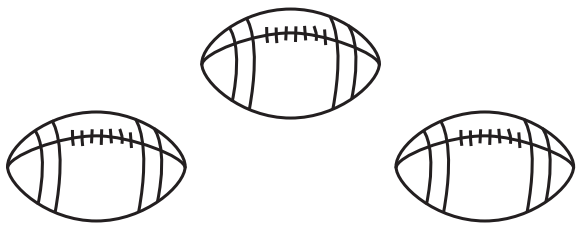

3

23.

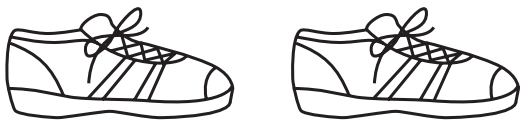

2

24.

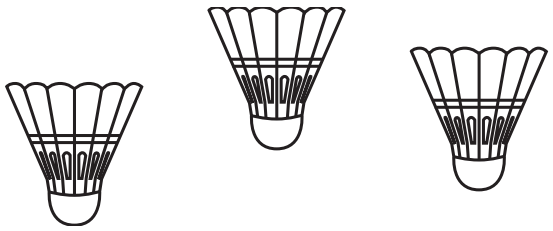

4

COPYRIGHT © 2017 JUMP MATH: PROHIBIDA LA REPRODUCCIÓN. EDICIÓN EN ESPAÑOL

CCInf-10 Escribir el 4

☐ Repasa.

1.

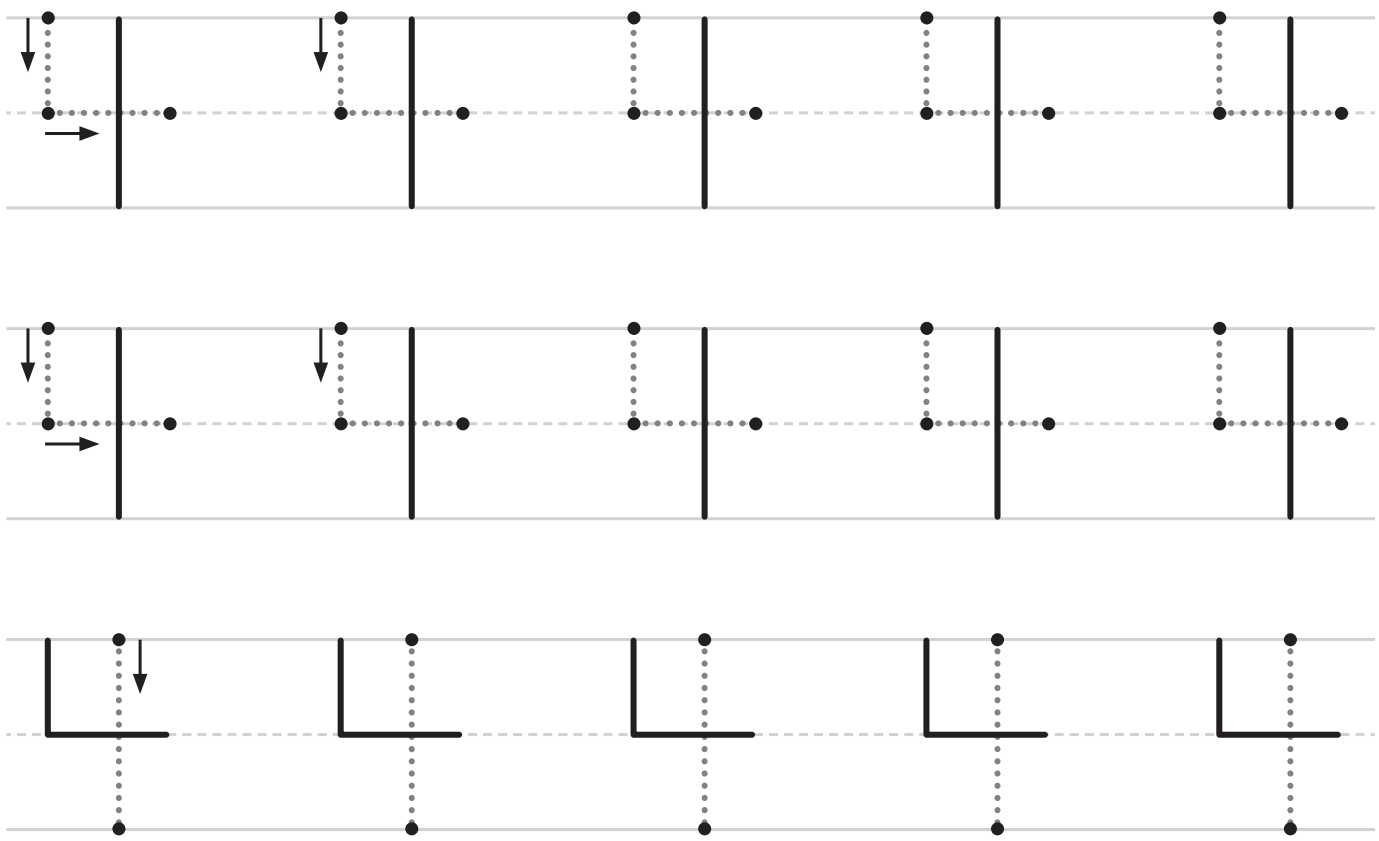

2.

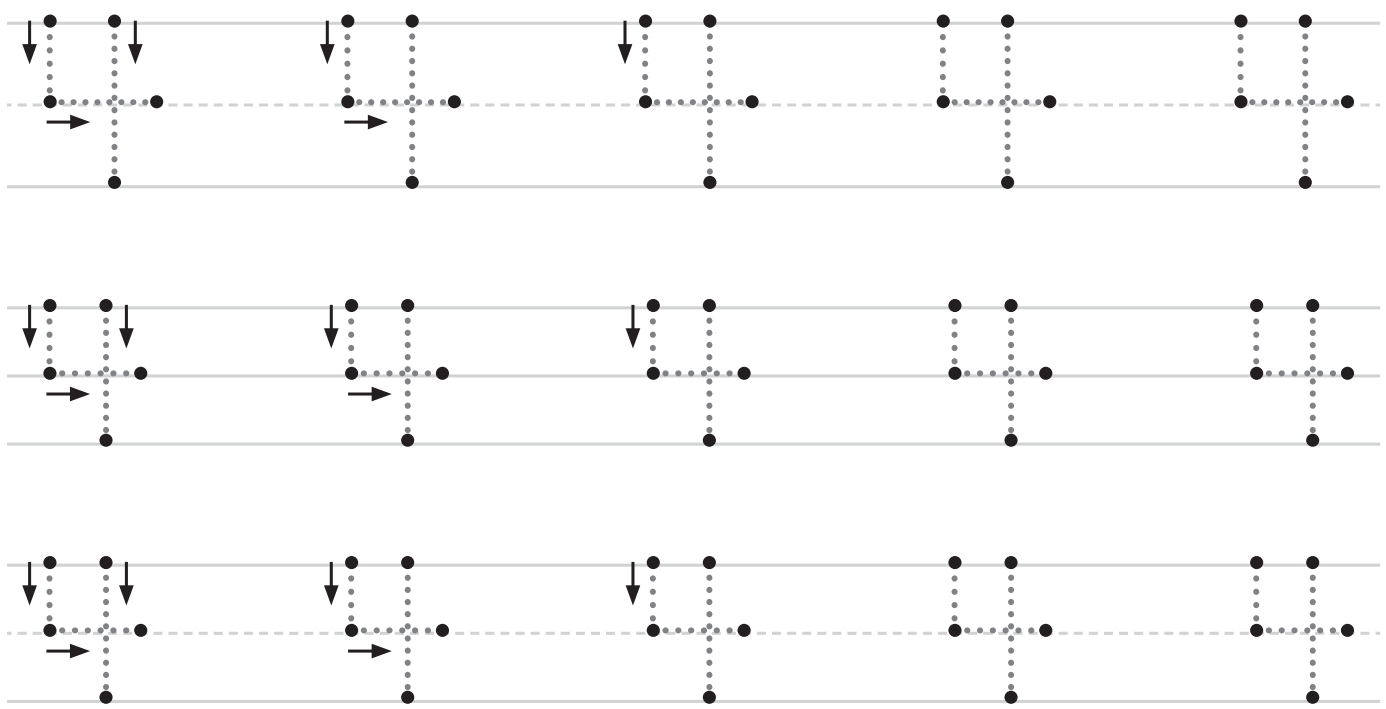

COPYRIGHT © 2017 JUMP MATH: PROHIBIDA LA REPRODUCCIÓN. EDICIÓN EN ESPAÑOL

Nombre _____

☐ Repasa y colorea.

3.

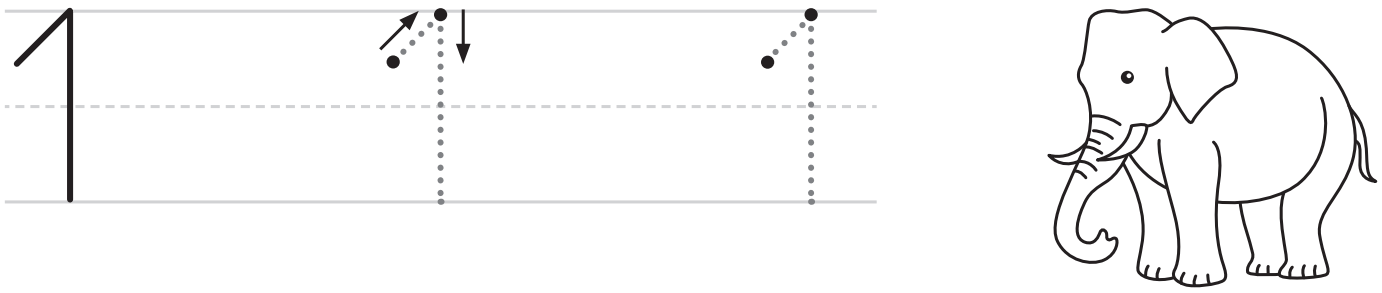

4.

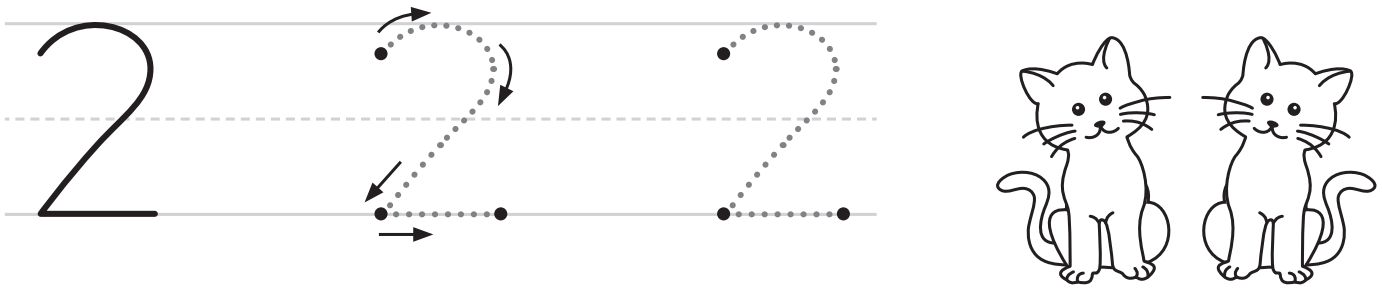

5.

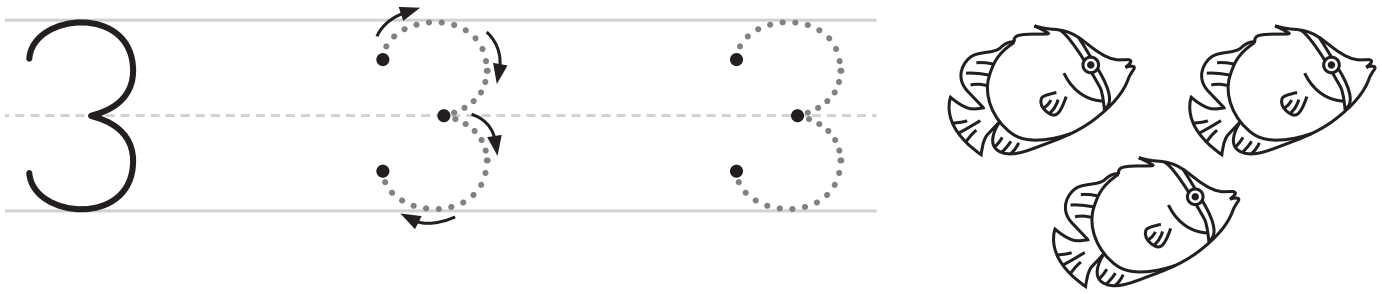

6.

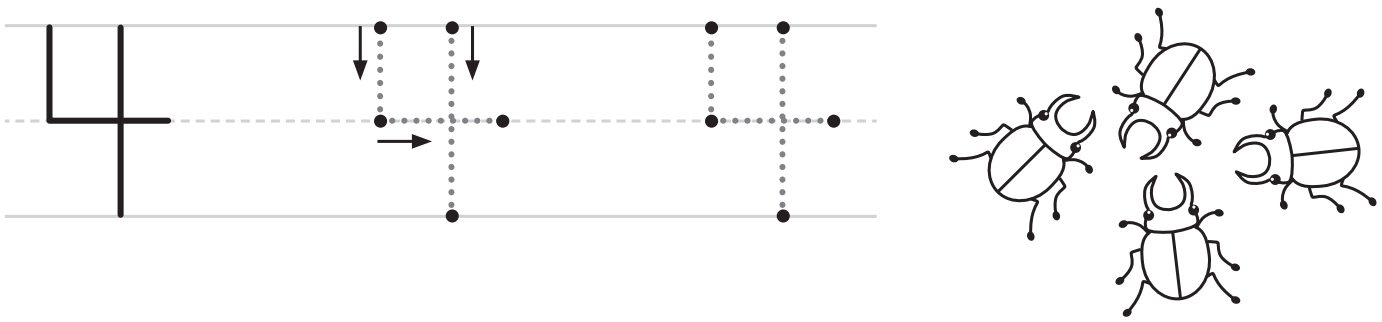

COPYRIGHT © 2017 JUMP MATH: PROHIBIDA LA REPRODUCCIÓN. EDICIÓN EN ESPAÑOL

☐ Cuenta y rodea el número.

1.

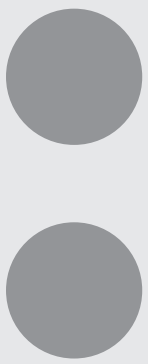

1 2 3 4 5

2.

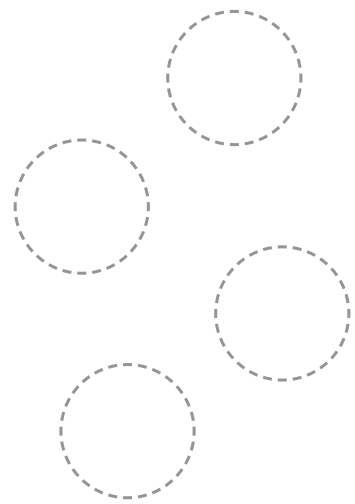

1 2 3 4 5

3.

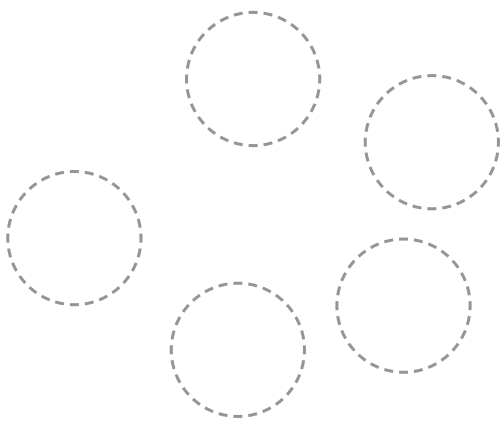

1 2 3 4 5

4.

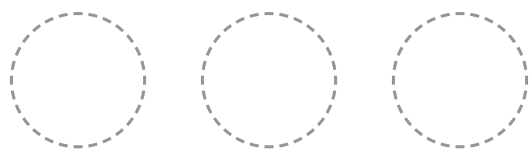

1 2 3 4 5

COPYRIGHT © 2017 JUMP MATH: PROHIBIDA LA REPRODUCCIÓN. EDICIÓN EN ESPAÑOL

Nombre _____

☐ Cuenta y rodea el número.

5.

1 2 3 4 5

6.

1 2 3 4 5

7.

1 2 3 4 5

8.

1 2 3 4 5

COPYRIGHT © 2017 JUMP MATH: PROHIBIDA LA REPRODUCCIÓN. EDICIÓN EN ESPAÑOL

☐ Cuenta y rodea el número.

9.

3

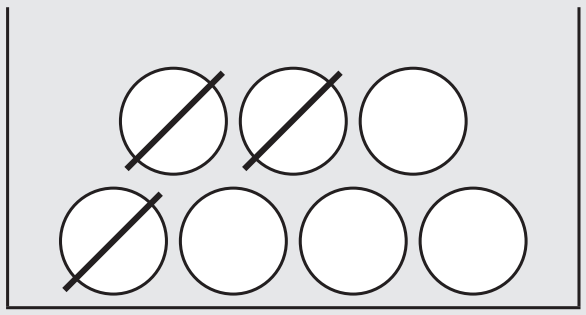

10.

5

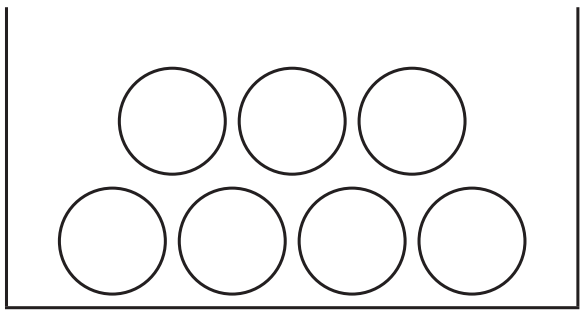

11.

2

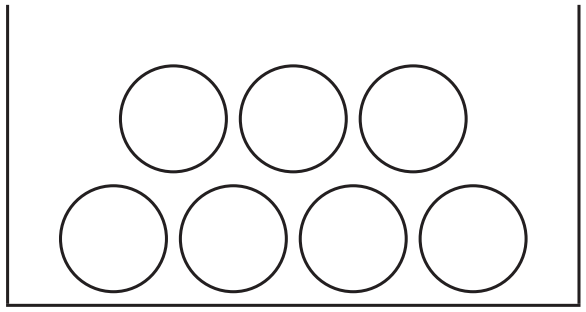

12.

4

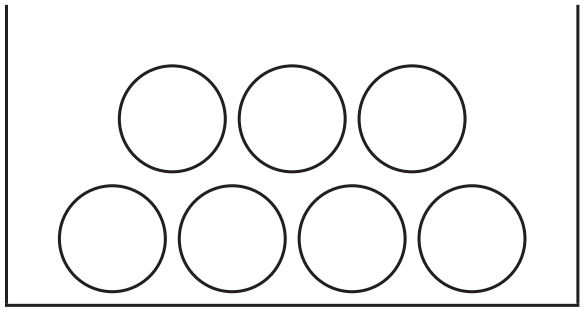

13.

5

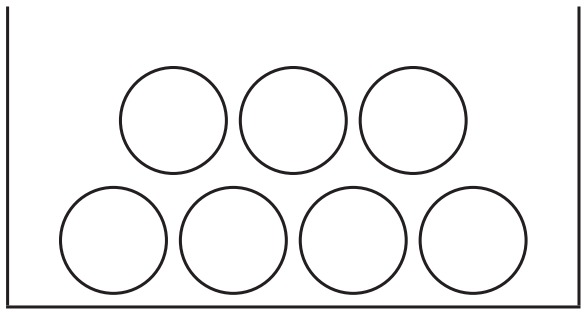

14.

1

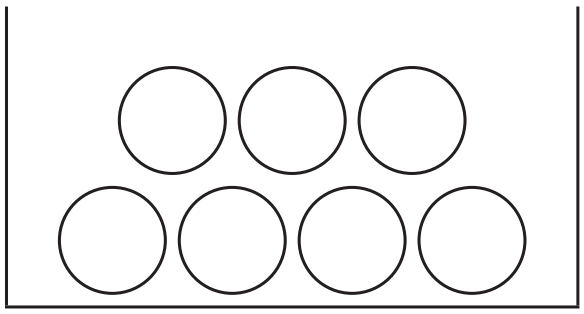

COPYRIGHT © 2017 JUMP MATH: PROHIBIDA LA REPRODUCCIÓN. EDICIÓN EN ESPAÑOL

Nombre _____

☐ **EXTRA:** Cuenta y tacha.

15.

4

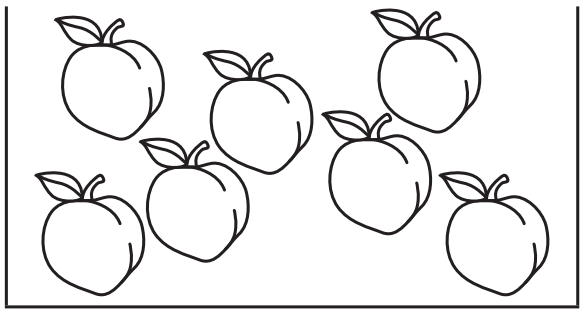

16.

3

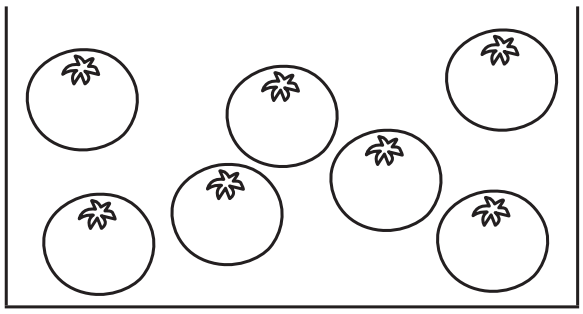

17.

5

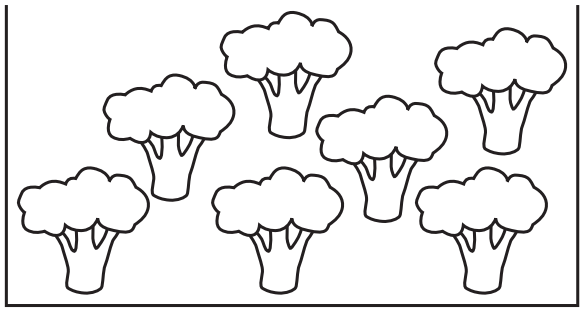

18.

2

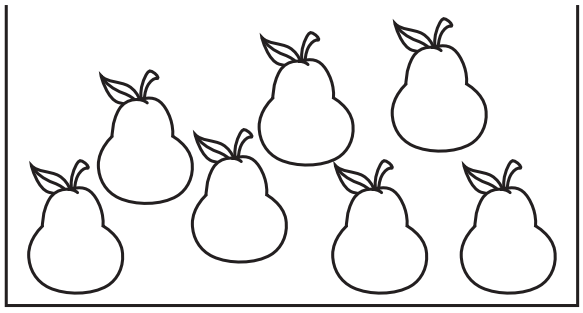

19.

3

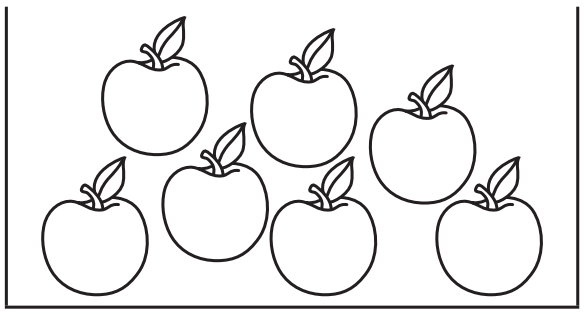

20.

5

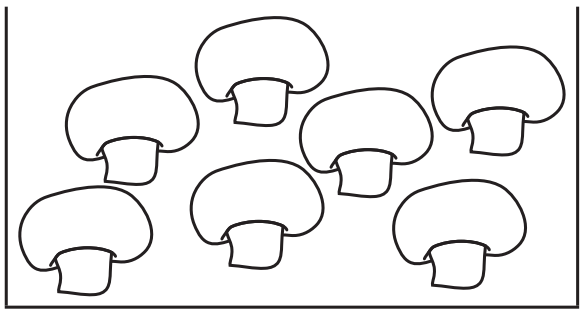

COPYRIGHT © 2017 JUMP MATH: PROHIBIDA LA REPRODUCCIÓN. EDICIÓN EN ESPAÑOL

CCInf-12 El número 5

☐ Pega el número 1, 2, 3, 4 o 5.

1.

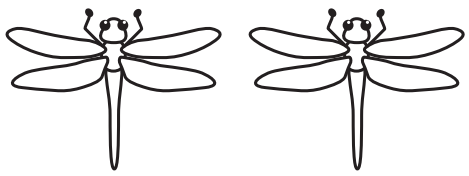

2.

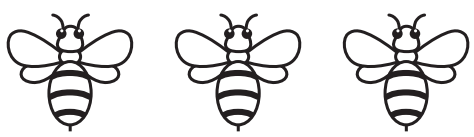

3.

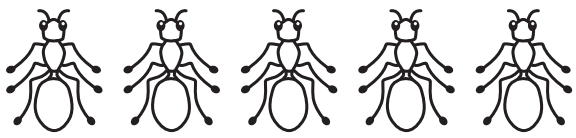

4.

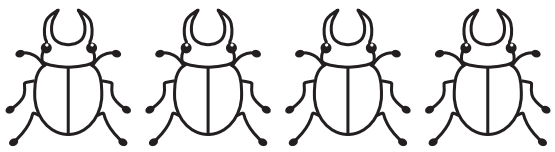

5.

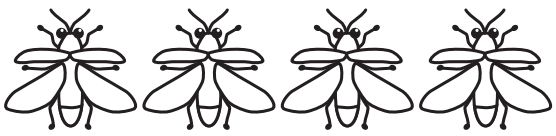

6.

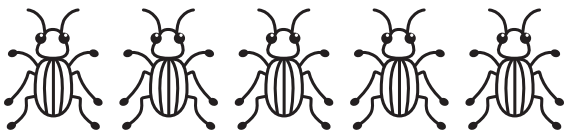

COPYRIGHT © 2017 JUMP MATH: PROHIBIDA LA REPRODUCCIÓN. EDICIÓN EN ESPAÑOL

Nombre _____

☐ Pega un dibujo de 1, 2, 3, 4 o 5.

7.

3

8.

2

9.

5

10.

4

11.

1

12.

5

COPYRIGHT © 2017 JUMP MATH: PROHIBIDA LA REPRODUCCIÓN. EDICIÓN EN ESPAÑOL

☐ **EXTRA:** Colorea ☺ si es correcto. Colorea ☹ si no es correcto.

13.

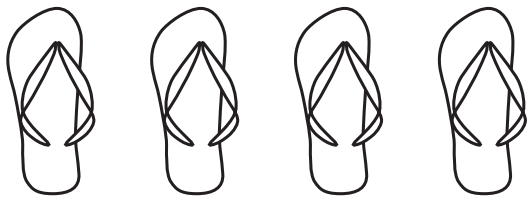

5

14.

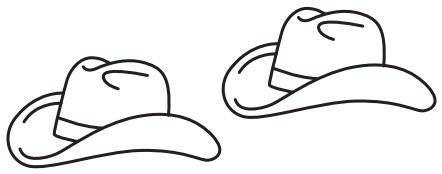

2

15.

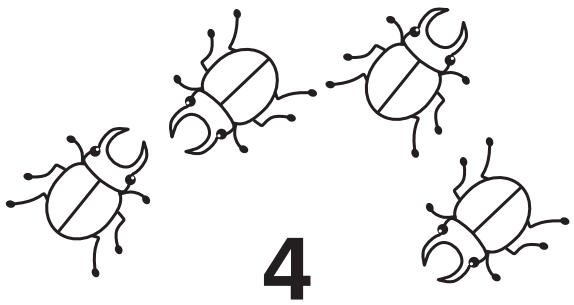

4

16.

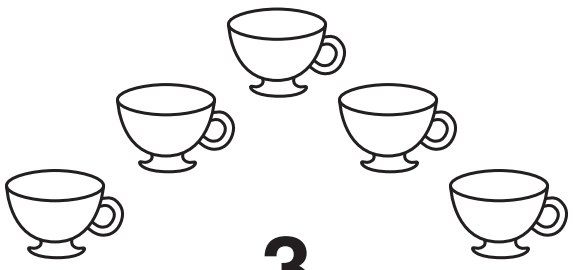

3

17.

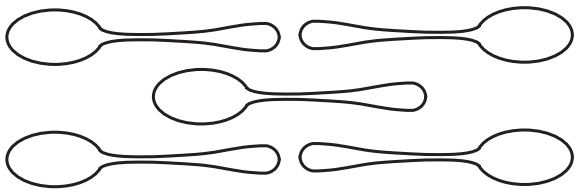

5

18.

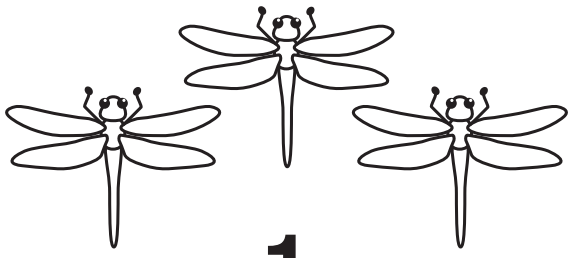

1

COPYRIGHT © 2017 JUMP MATH: PROHIBIDA LA REPRODUCCIÓN. EDICIÓN EN ESPAÑOL

Nombre _____

CCInf-13 Escribir el 5

☐ Repasa.

1.

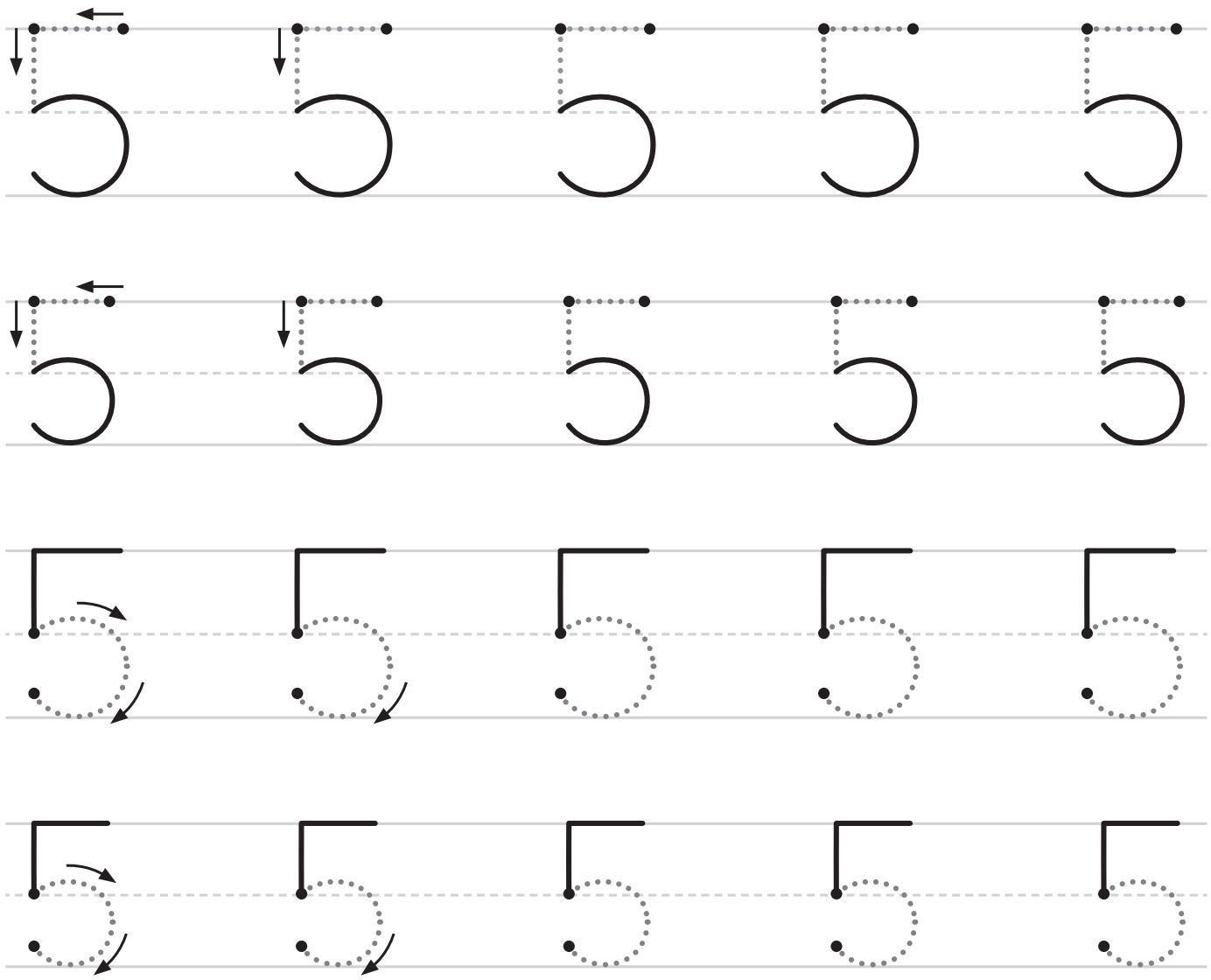

2.

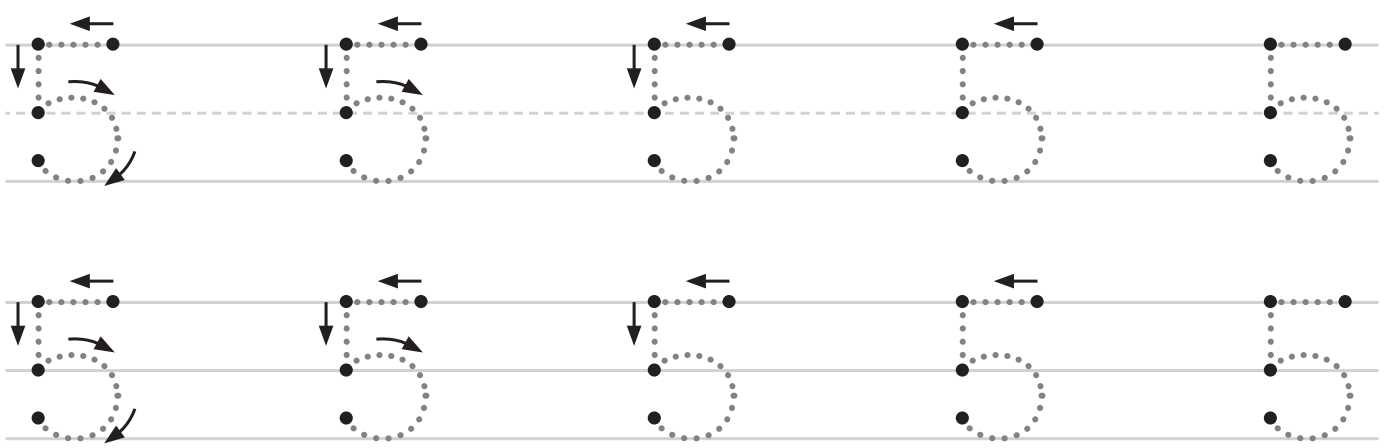

COPYRIGHT © 2017 JUMP MATH: PROHIBIDA LA REPRODUCCIÓN. EDICIÓN EN ESPAÑOL

☐ Repasa y colorea.

3.

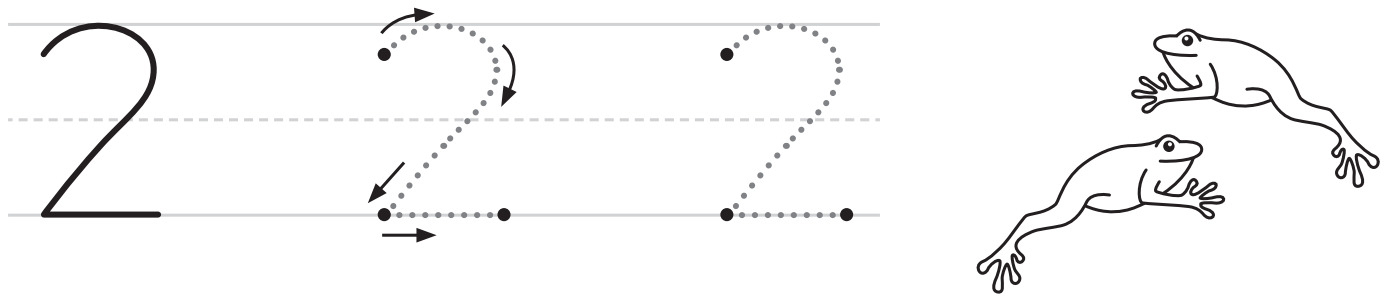

4.

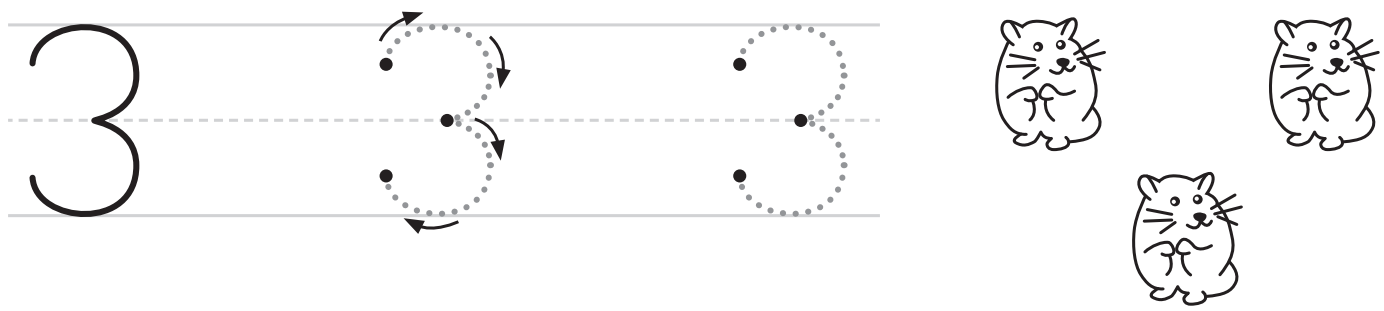

5.

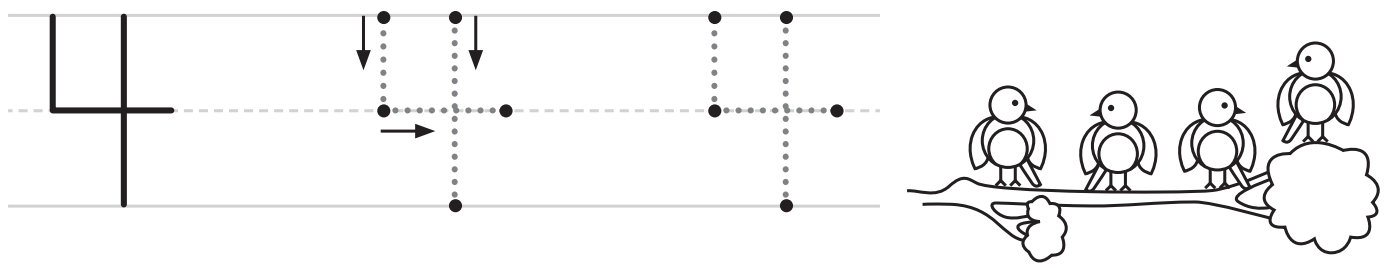

6.

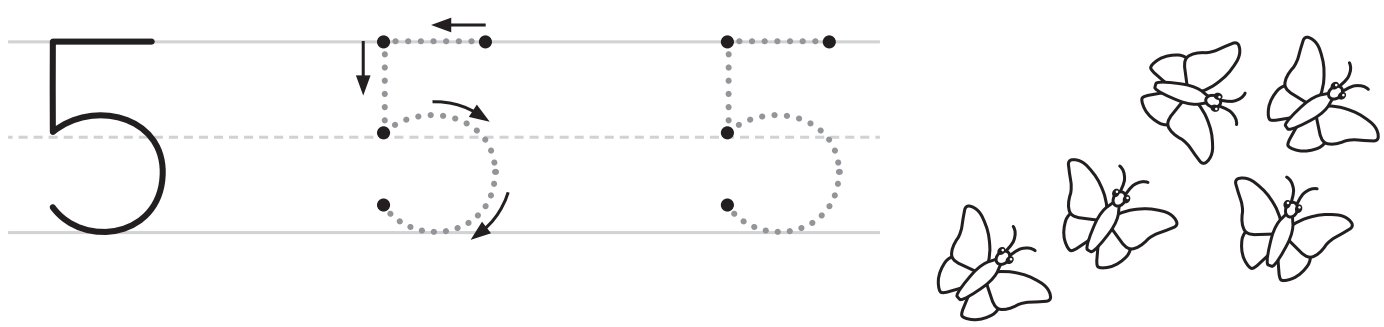

COPYRIGHT © 2017 JUMP MATH: PROHIBIDA LA REPRODUCCIÓN. EDICIÓN EN ESPAÑOL

Nombre _____

CCInf-14 Repaso de 1, 2, 3, 4 y 5

☐ Colorea.

1.

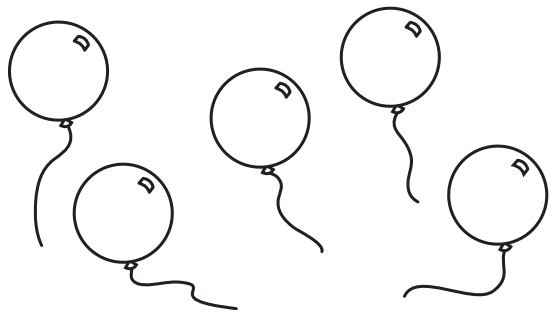

1

2.

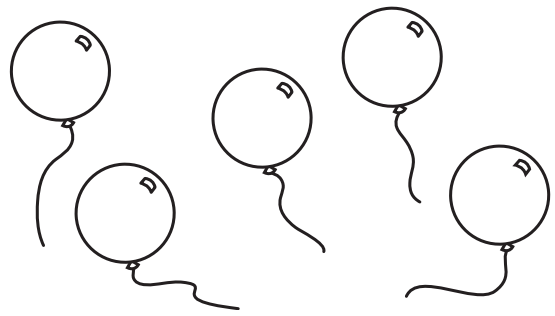

2

3.

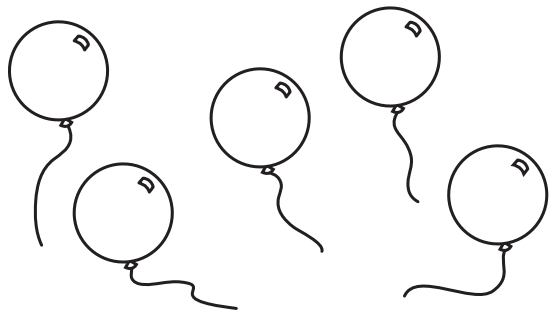

3

4.

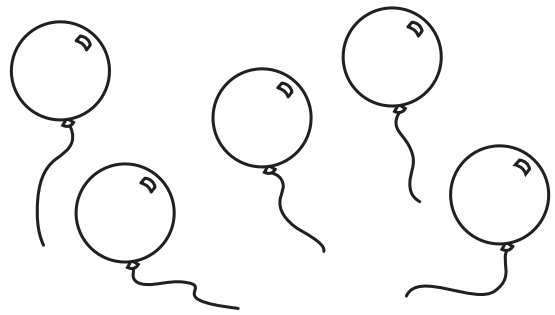

4

5.

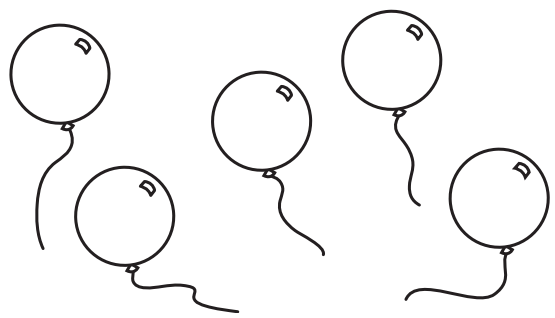

5

COPYRIGHT © 2017 JUMP MATH: PROHIBIDA LA REPRODUCCIÓN. EDICIÓN EN ESPAÑOL

☐ Colorea.

6.

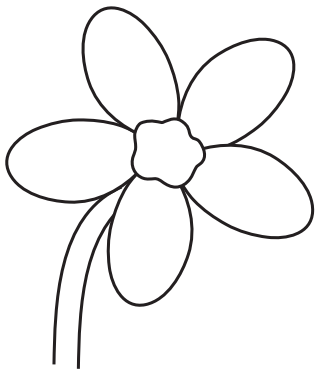

1

7.

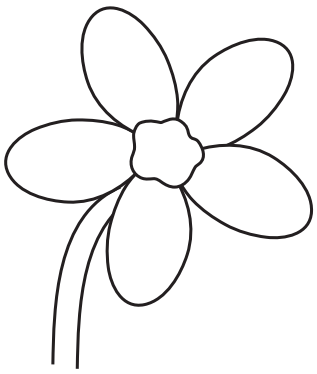

2

8.

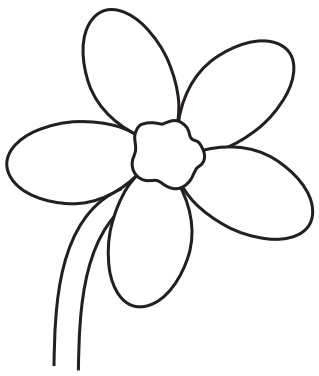

3

9.

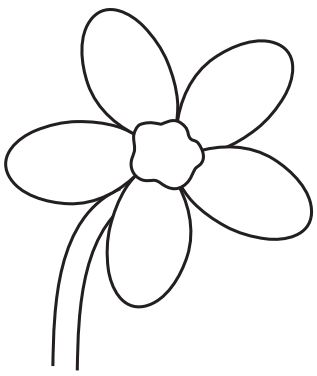

4

10.

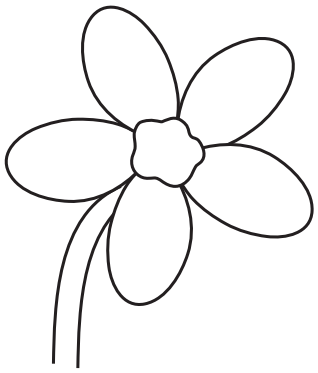

5

COPYRIGHT © 2017 JUMP MATH: PROHIBIDA LA REPRODUCCIÓN. EDICIÓN EN ESPAÑOL

Nombre _____

CCInf-15 Contar hasta el 20

☐ Repasa.

1.

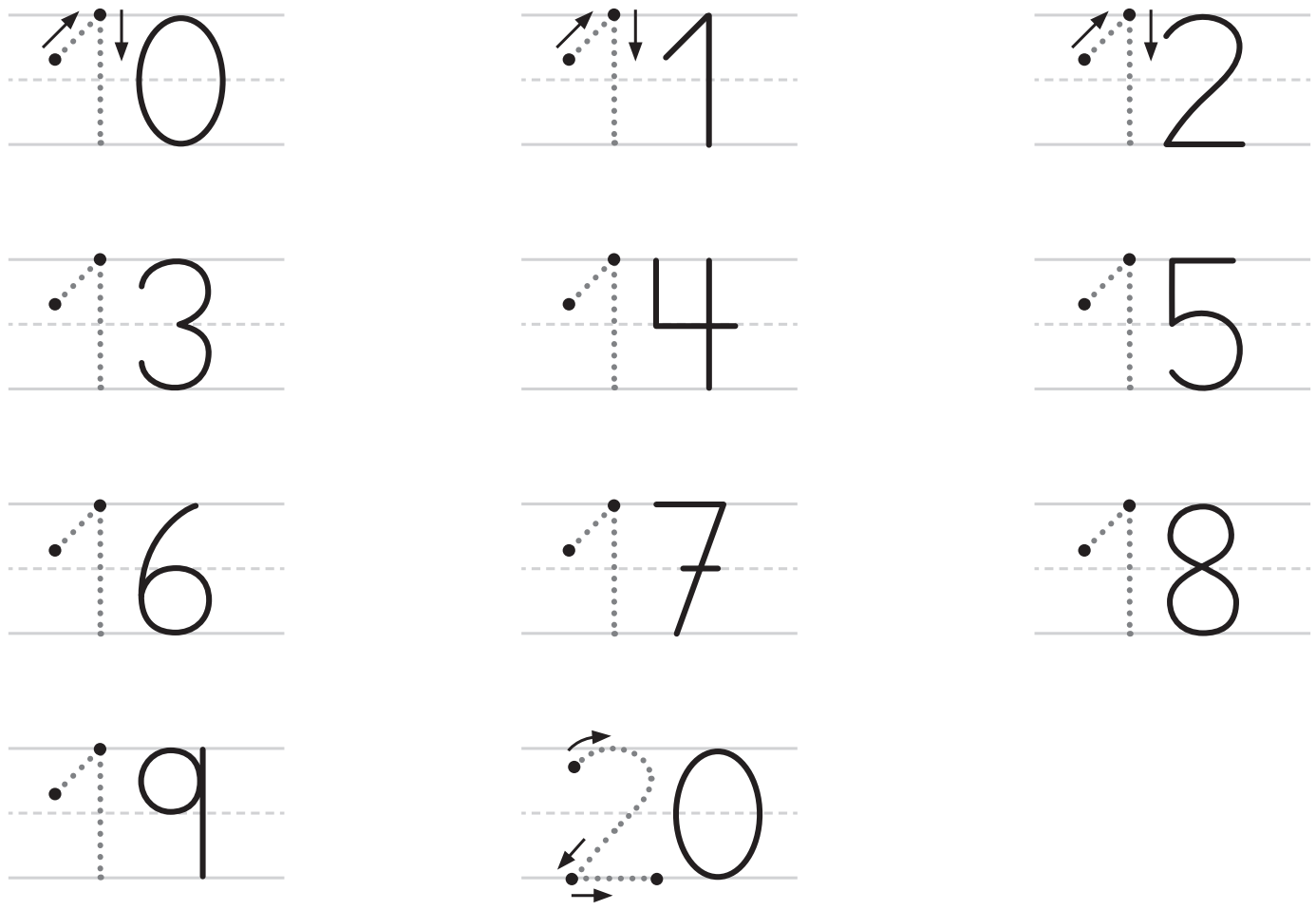

2.

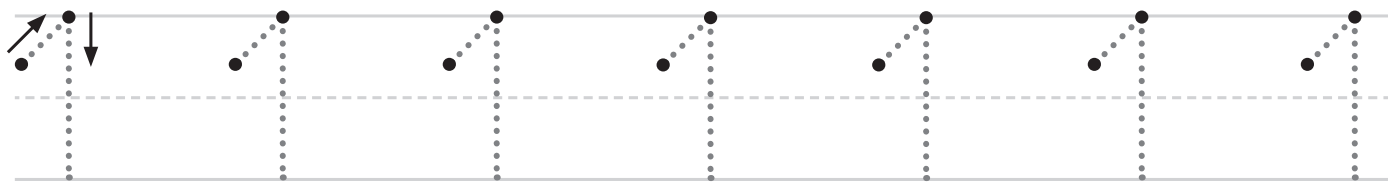

3.

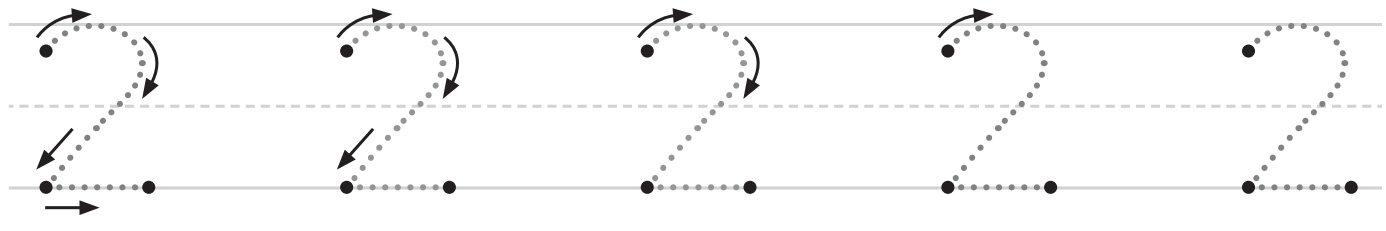

COPYRIGHT © 2017 JUMP MATH: PROHIBIDA LA REPRODUCCIÓN. EDICIÓN EN ESPAÑOL

☐ Colorea el ☼ del grupo que tiene **más elementos**.

1.

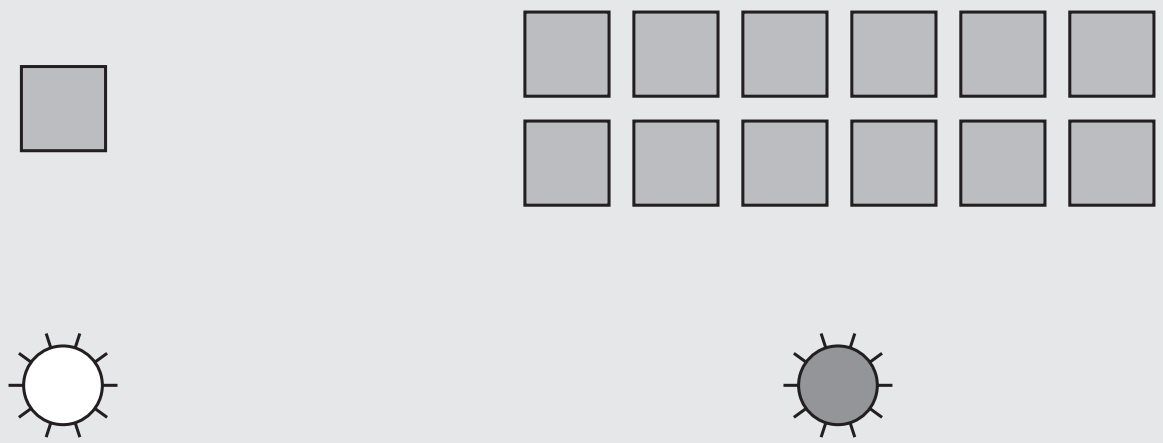

2.

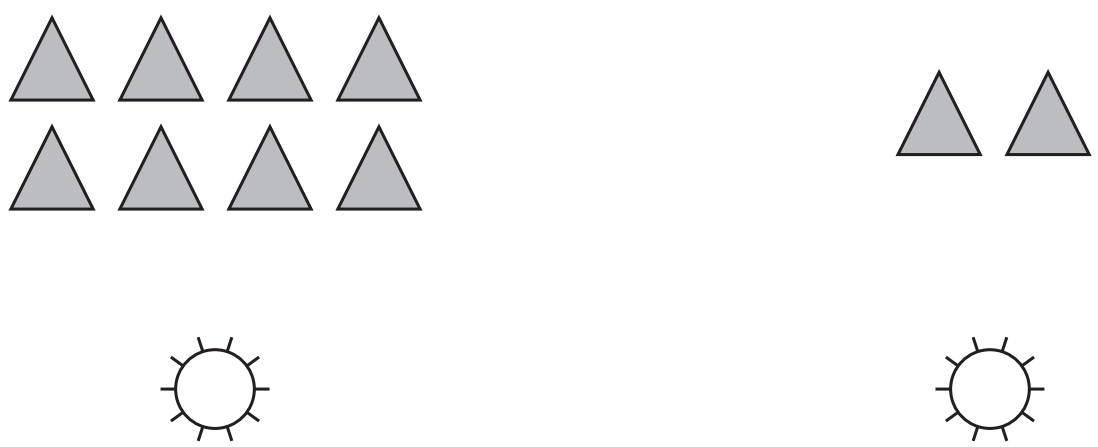

3.

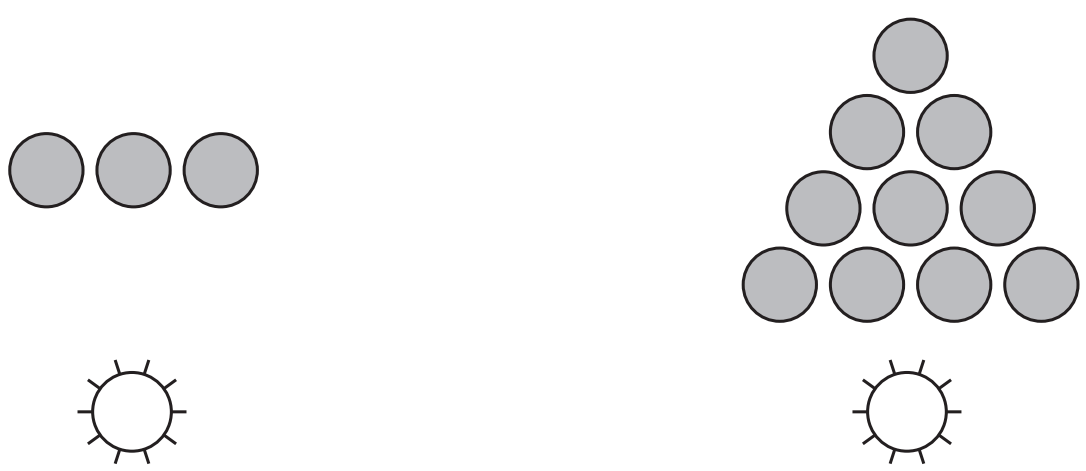

COPYRIGHT © 2017 JUMP MATH: PROHIBIDA LA REPRODUCCIÓN. EDICIÓN EN ESPAÑOL

Nombre _____

☐ Colorea el ☼ del grupo que tiene **más elementos**.

4.

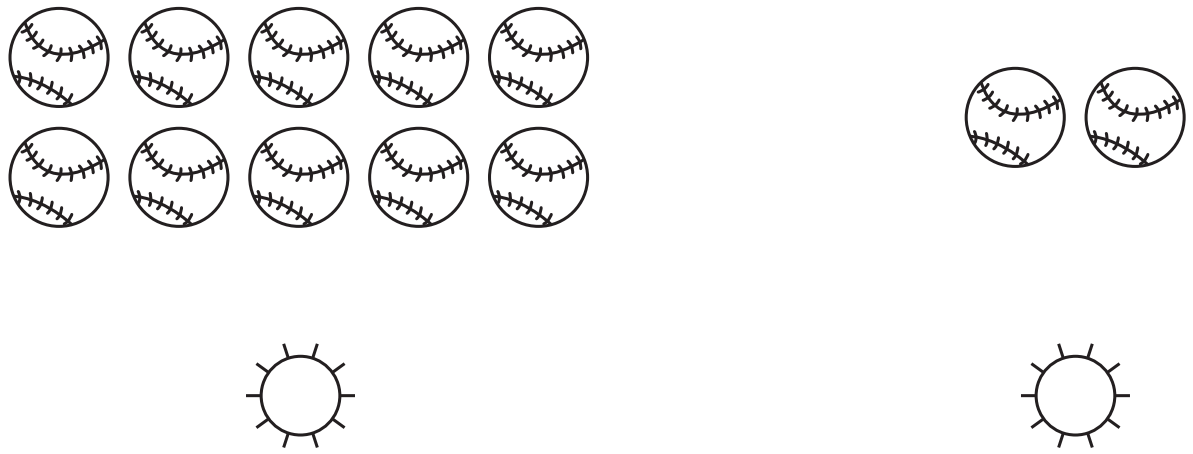

5.

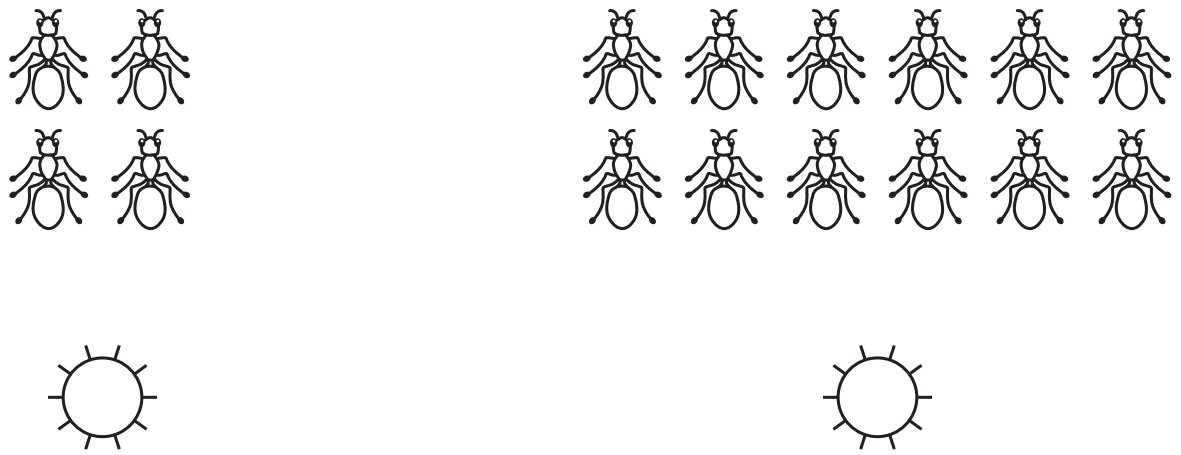

6.

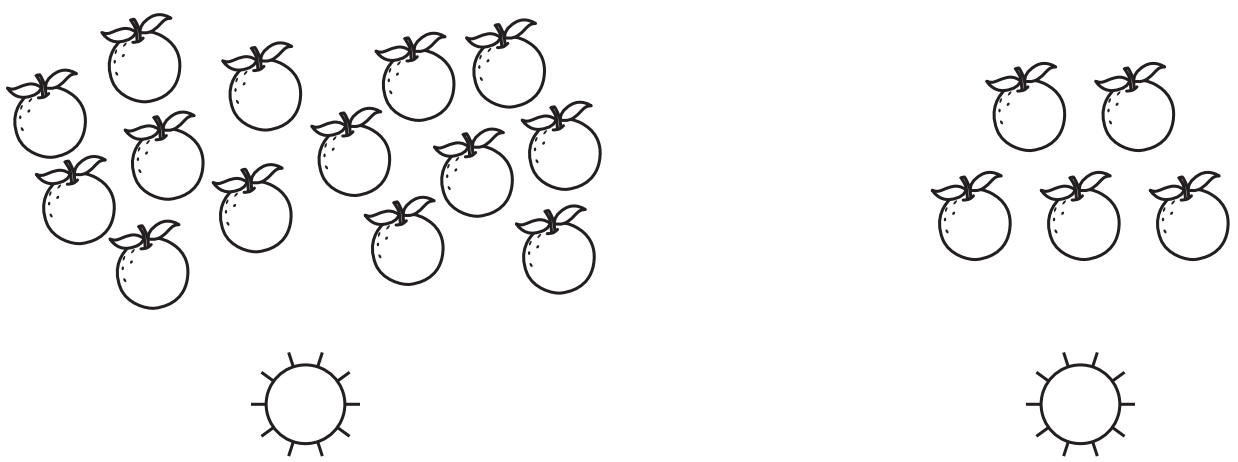

COPYRIGHT © 2017 JUMP MATH: PROHIBIDA LA REPRODUCCIÓN. EDICIÓN EN ESPAÑOL

☐ Une los puntos.

7.

8.

9.

10.

11.

12.

13.

14.

15.

16.

17.

18.

COPYRIGHT © 2017 JUMP MATH: PROHIBIDA LA REPRODUCCIÓN. EDICIÓN EN ESPAÑOL

Nombre _____

☐ Une los puntos.

19.

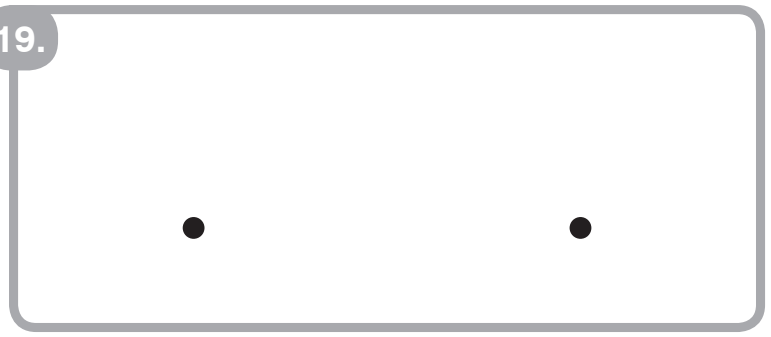

20.

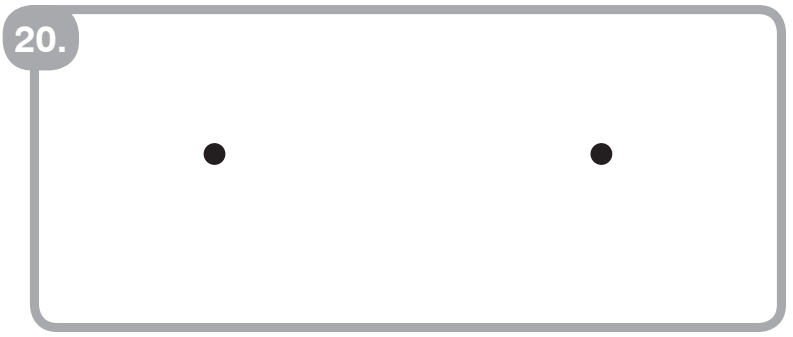

21.

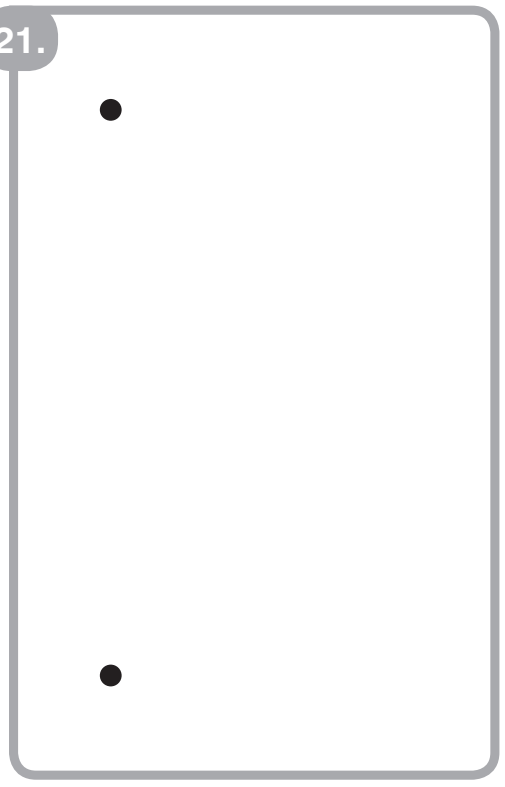

22.

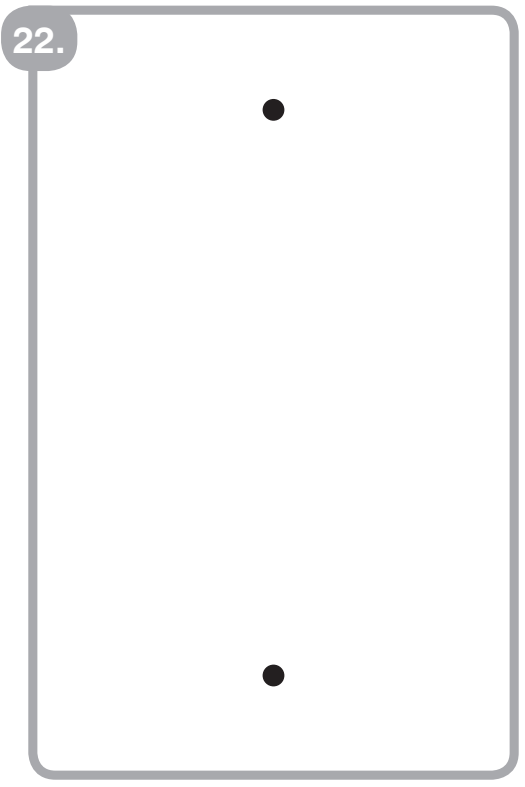

23.

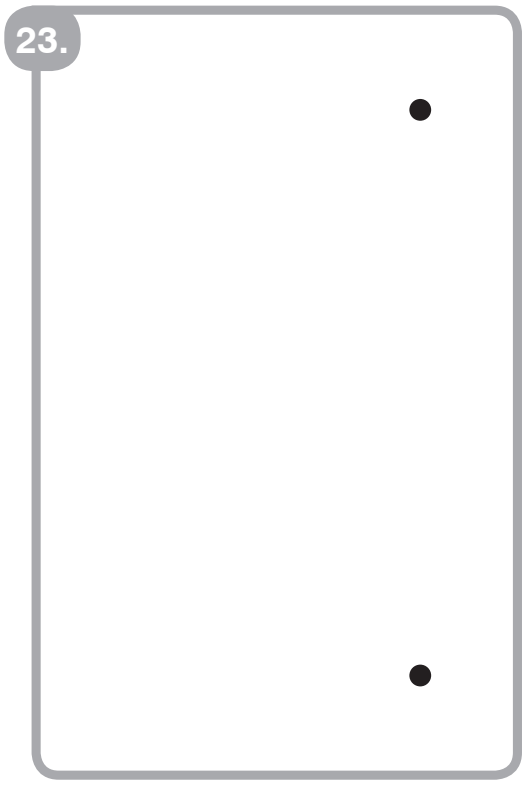

24.

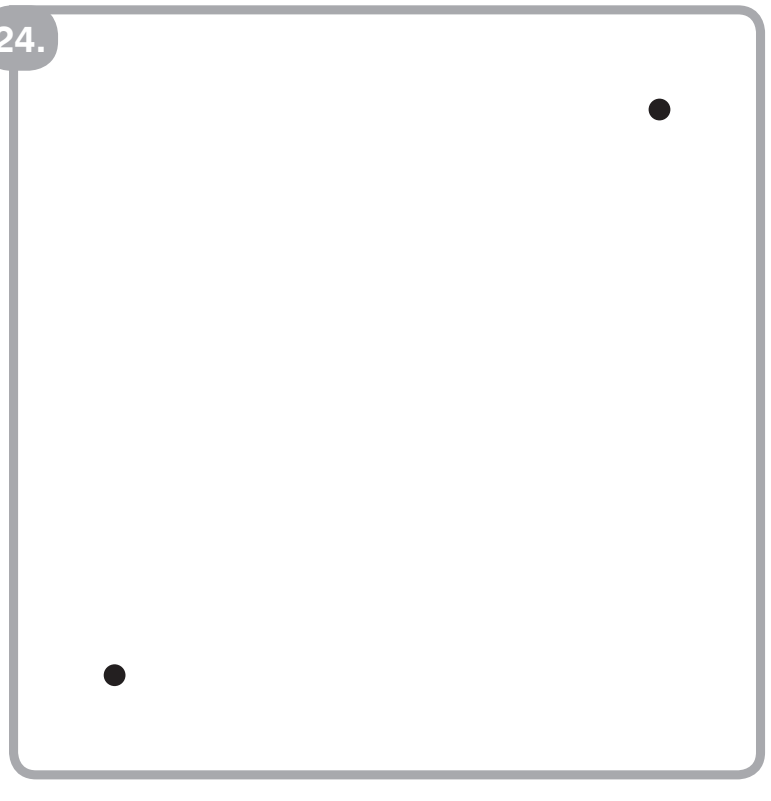

25.

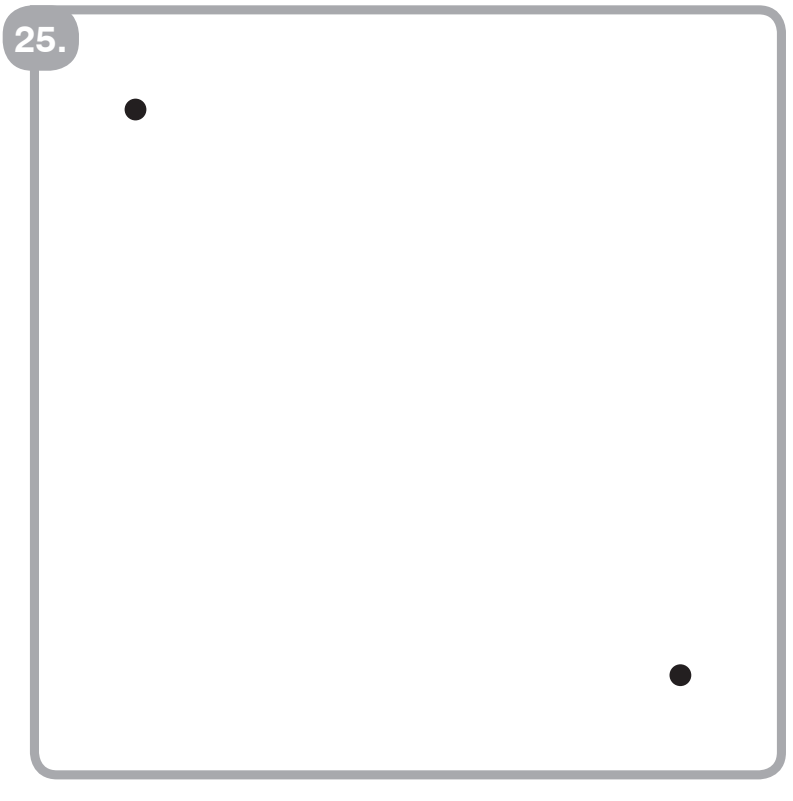

COPYRIGHT © 2017 JUMP MATH: PROHIBIDA LA REPRODUCCIÓN. EDICIÓN EN ESPAÑOL

☐ Dibuja una ⊡ en cada ⌂.

1.

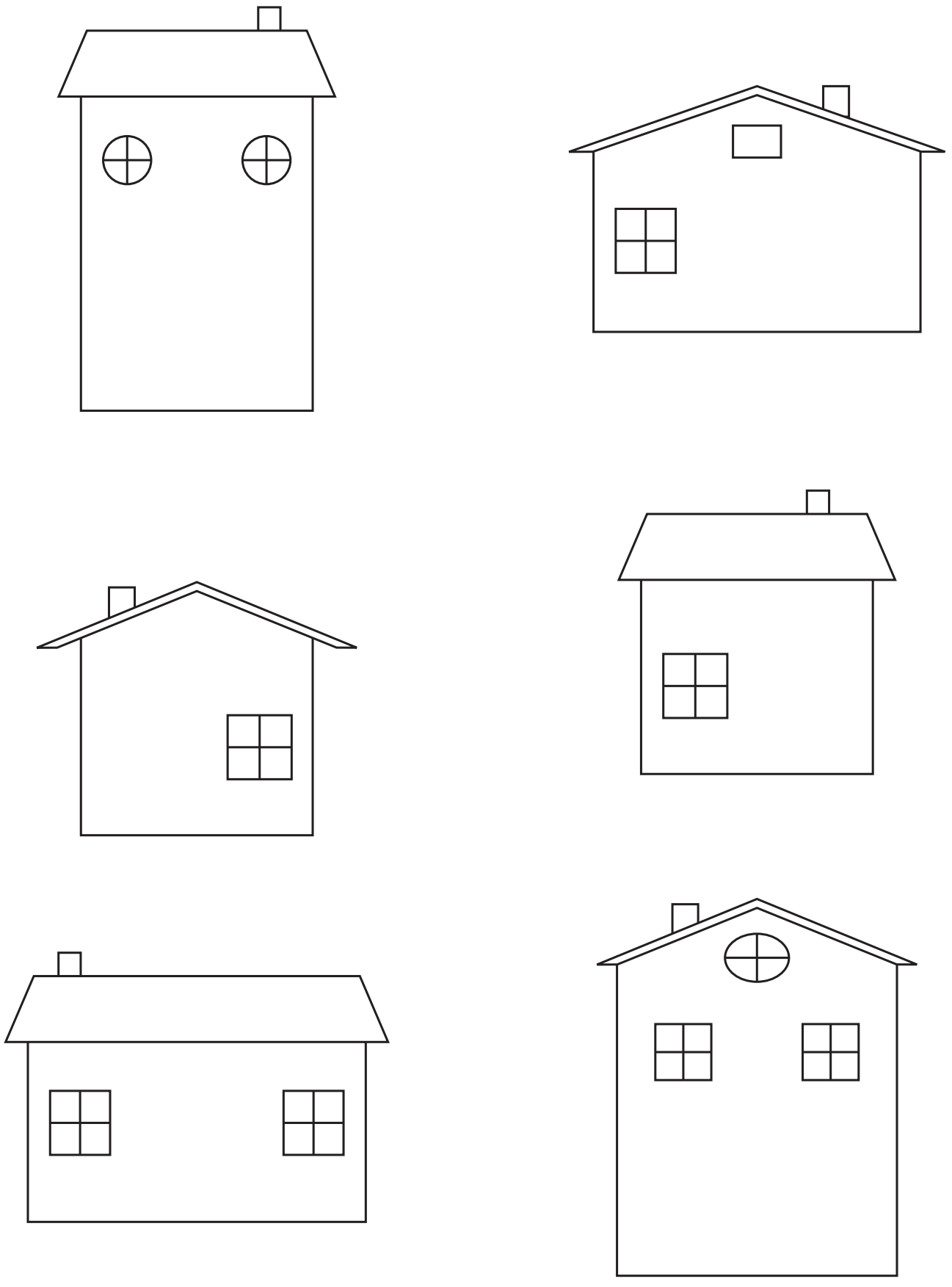

COPYRIGHT © 2017 JUMP MATH: PROHIBIDA LA REPRODUCCIÓN. EDICIÓN EN ESPAÑOL

Nombre _____

☐ Une con una línea cada 🧤 con una ✋.

2.

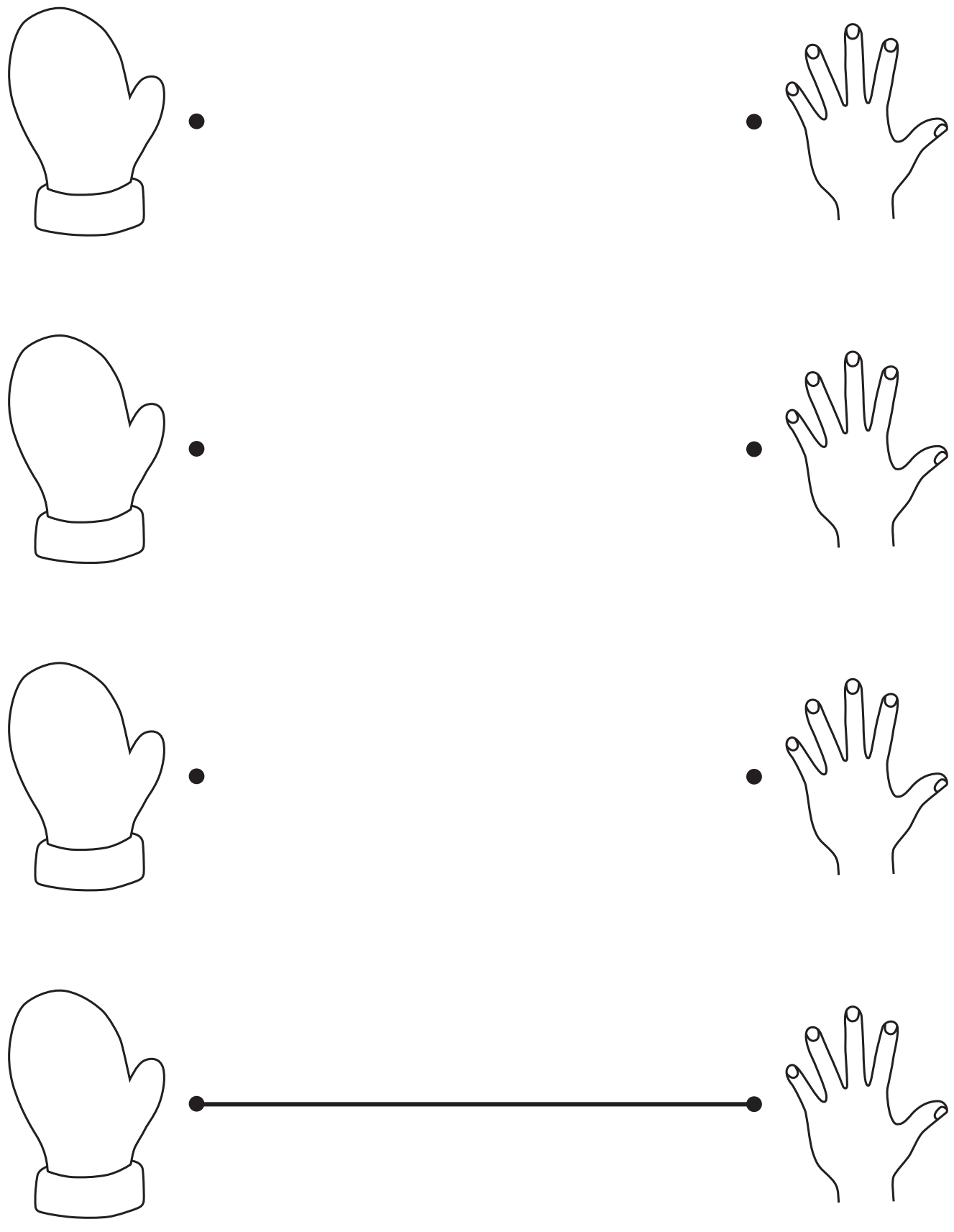

COPYRIGHT © 2017 JUMP MATH: PROHIBIDA LA REPRODUCCIÓN. EDICIÓN EN ESPAÑOL

☐ Une con una línea cada 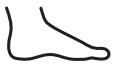 con un 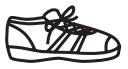 .

3.

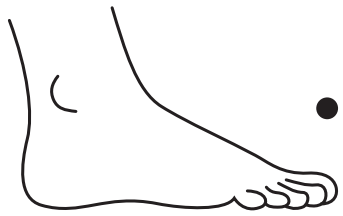

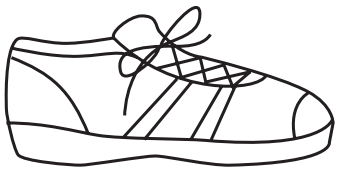

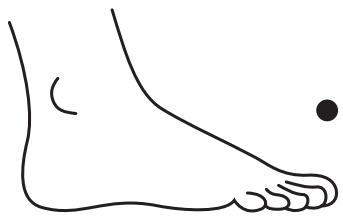

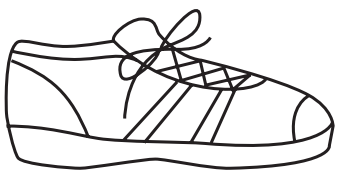

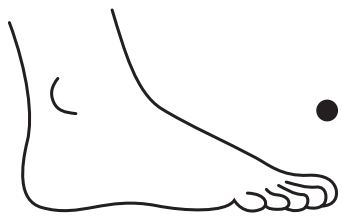

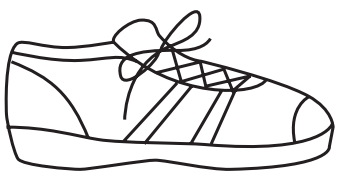

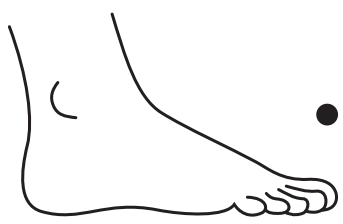

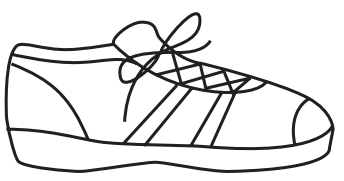

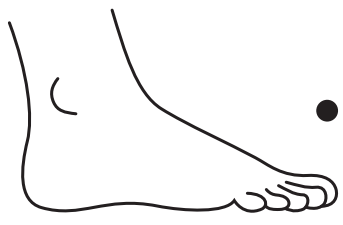

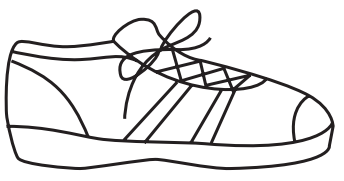

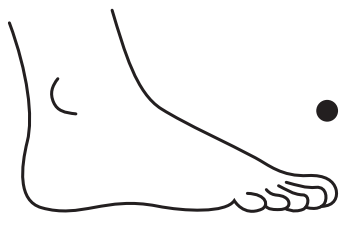

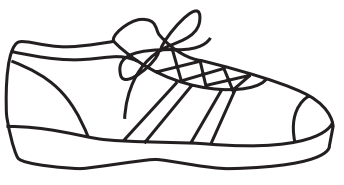

COPYRIGHT © 2017 JUMP MATH: PROHIBIDA LA REPRODUCCIÓN. EDICIÓN EN ESPAÑOL

Nombre _____

CCInf-18 *Igual a (contar)*

¿Qué números son **iguales**?

☐ Únelos con una línea.

1.

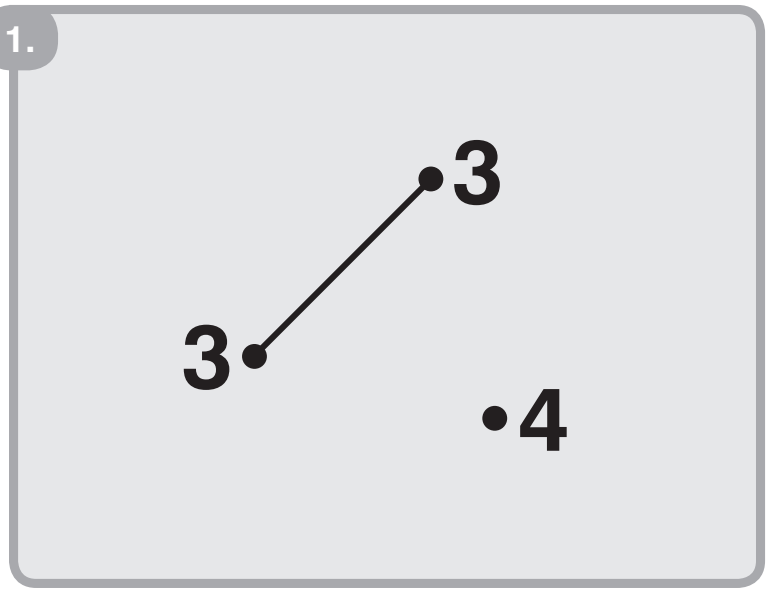

2.

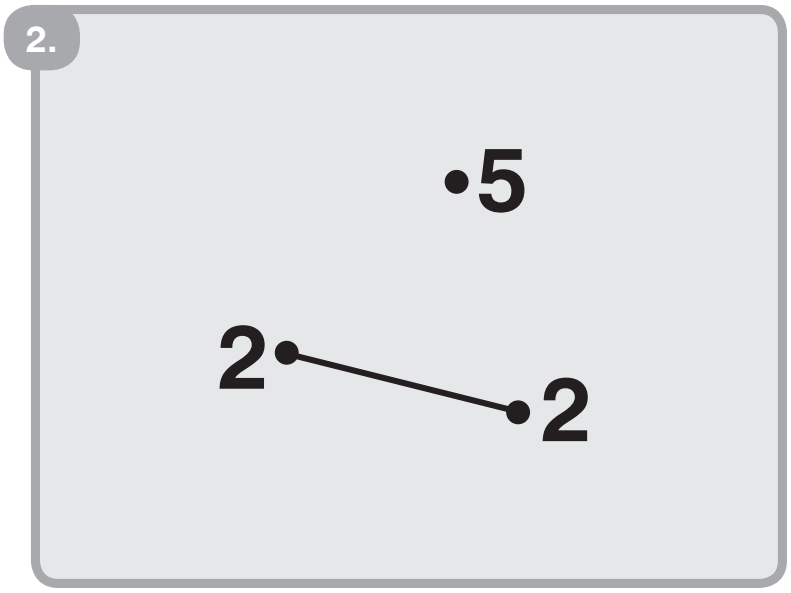

3.

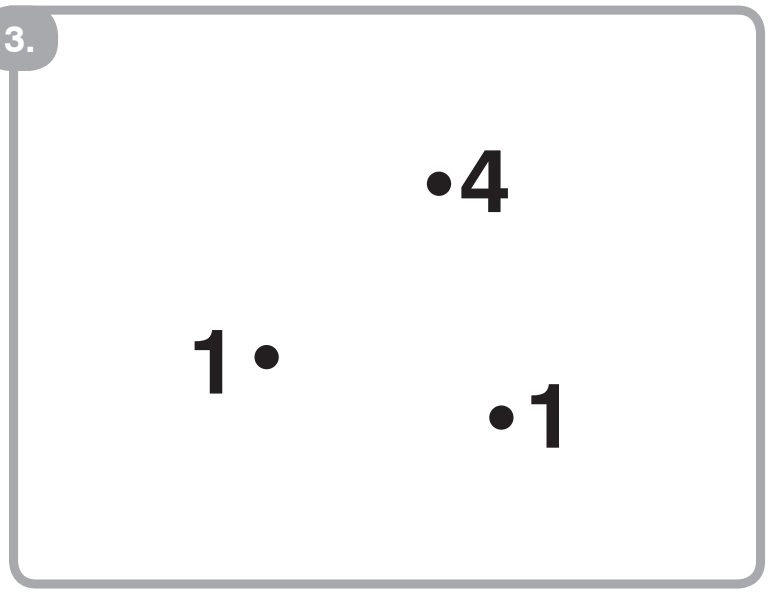

4.

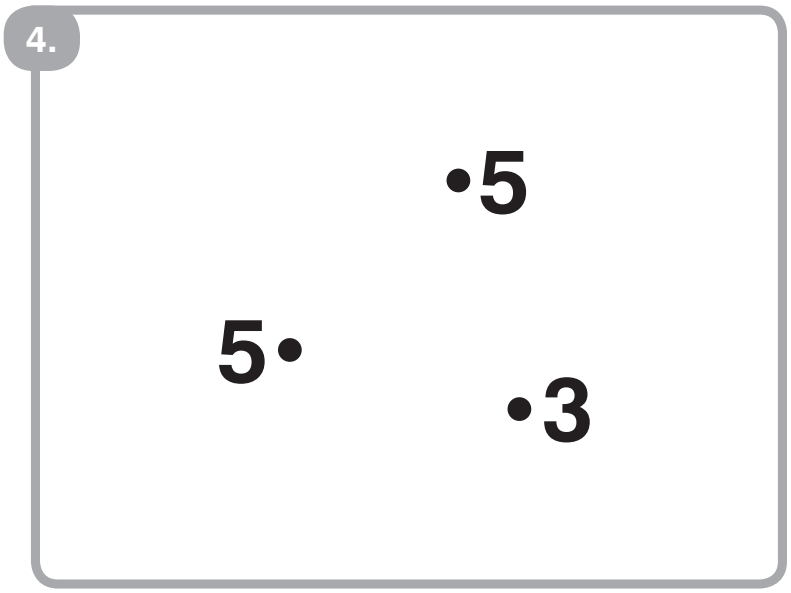

5.

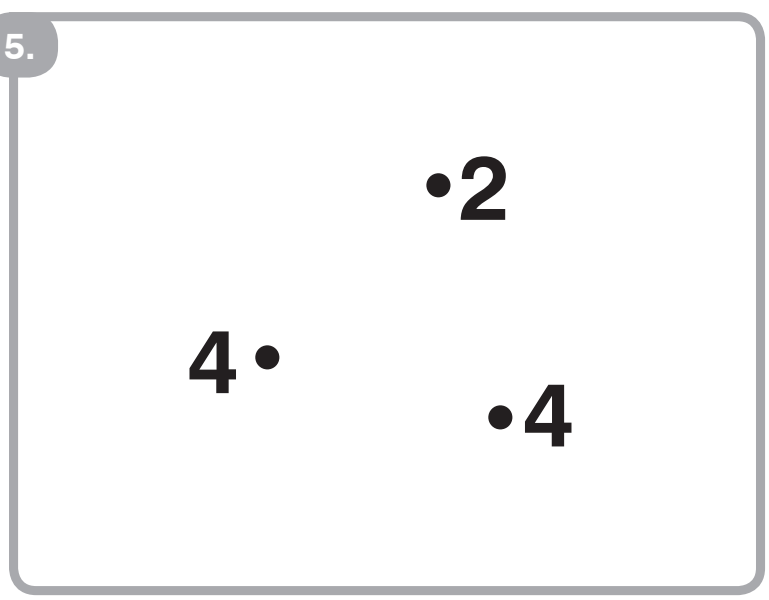

6.

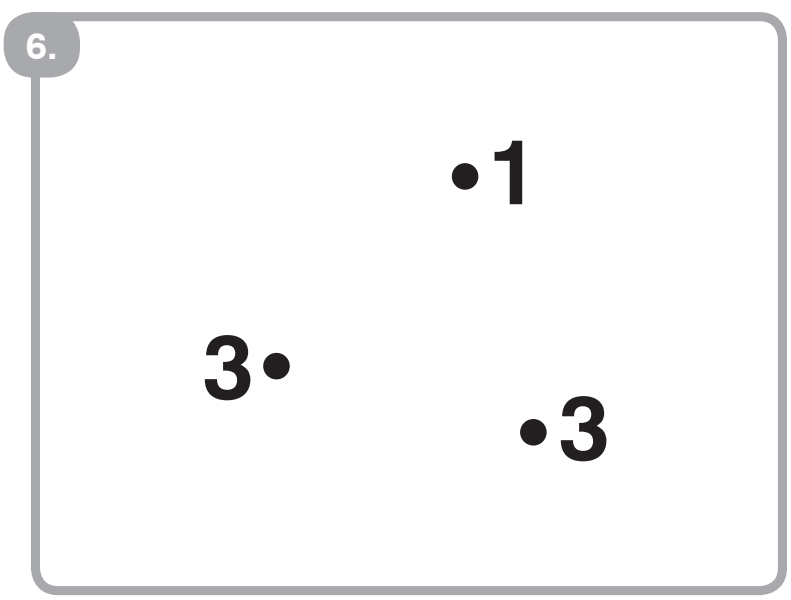

COPYRIGHT © 2017 JUMP MATH: PROHIBIDA LA REPRODUCCIÓN. EDICIÓN EN ESPAÑOL

☐ Cuenta. Rodea el número.

☐ Colorea ☺ si son iguales. Colorea ☹ si son diferentes.

7.

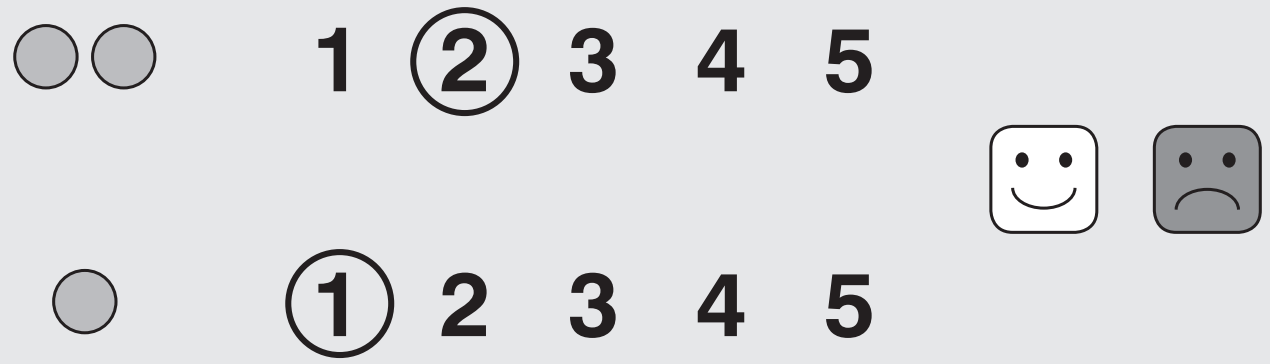

8.

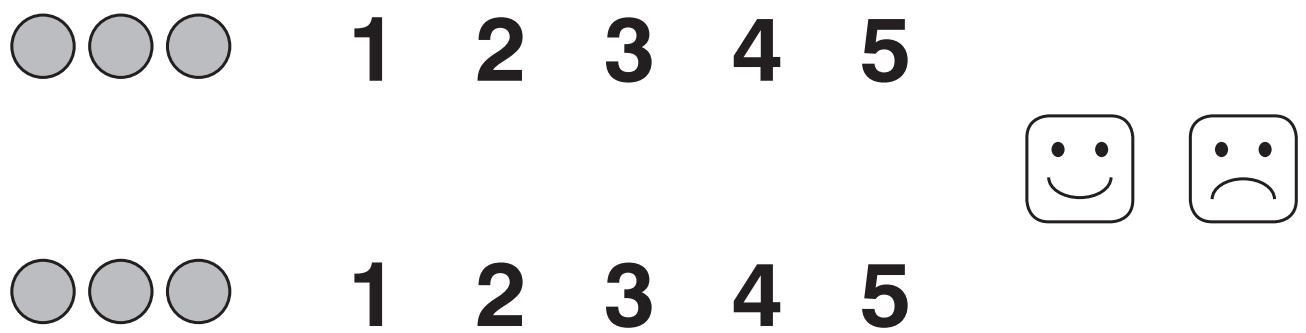

9.

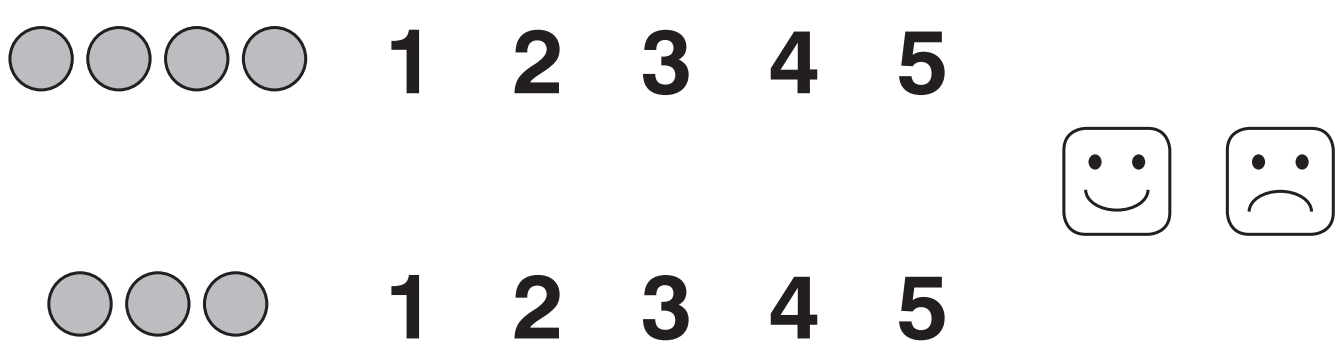

COPYRIGHT © 2017 JUMP MATH: PROHIBIDA LA REPRODUCCIÓN. EDICIÓN EN ESPAÑOL

Nombre _____

☐ Cuenta. Rodea el número.

☐ Colorea ☺ si son iguales. Colorea ☹ si son diferentes.

10.

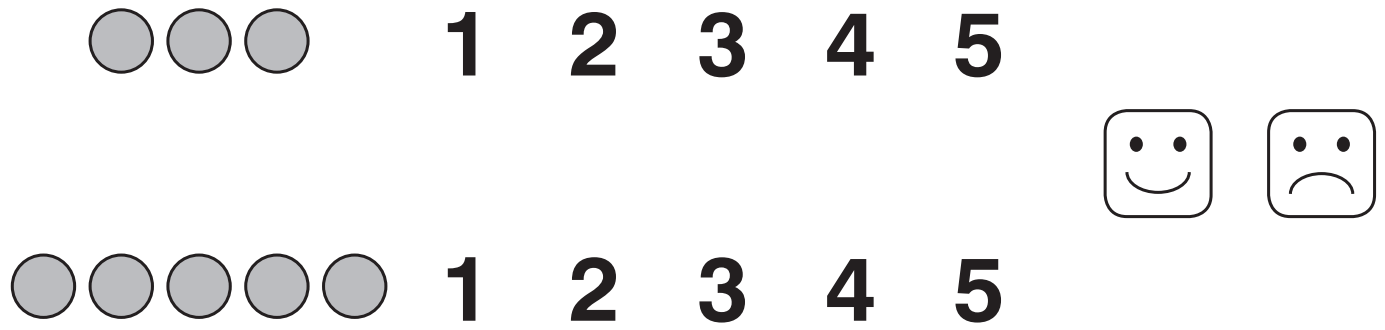

11.

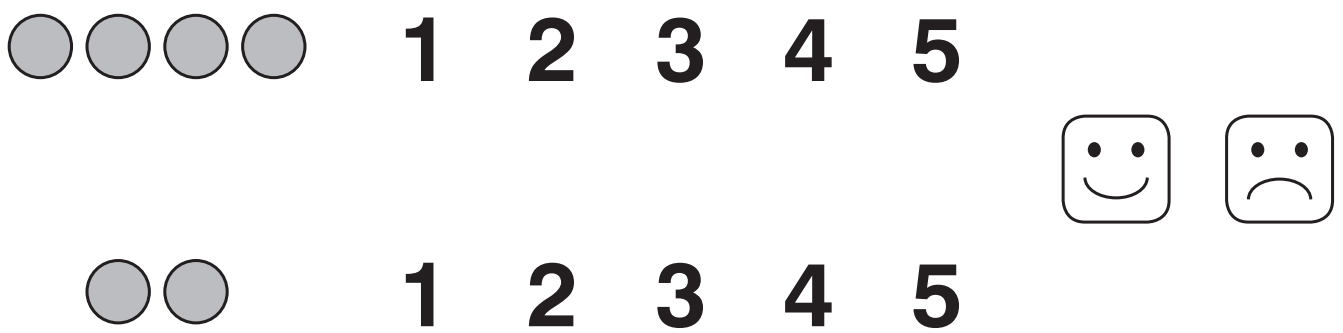

12.

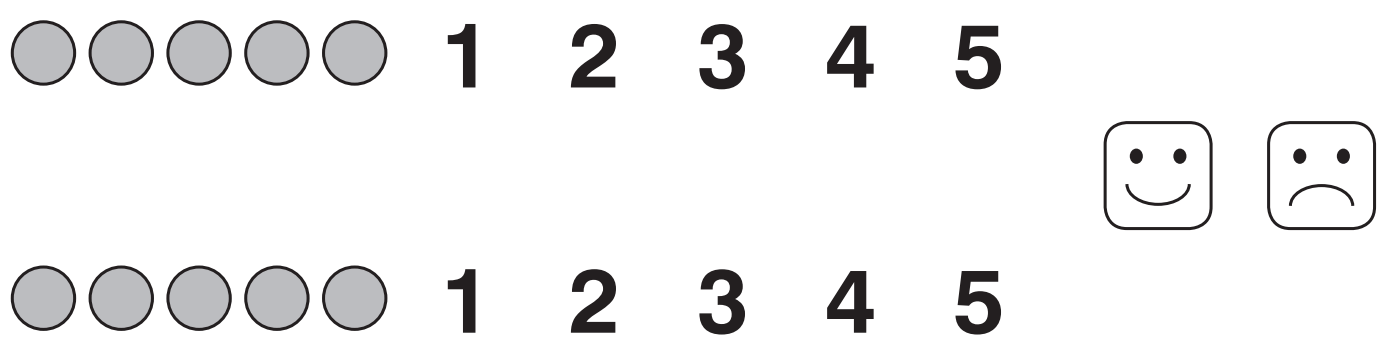

COPYRIGHT © 2017 JUMP MATH: PROHIBIDA LA REPRODUCCIÓN. EDICIÓN EN ESPAÑOL

☐ Une con una línea.

☐ Colorea el ☼ del lado que tiene **más elementos**.

1.

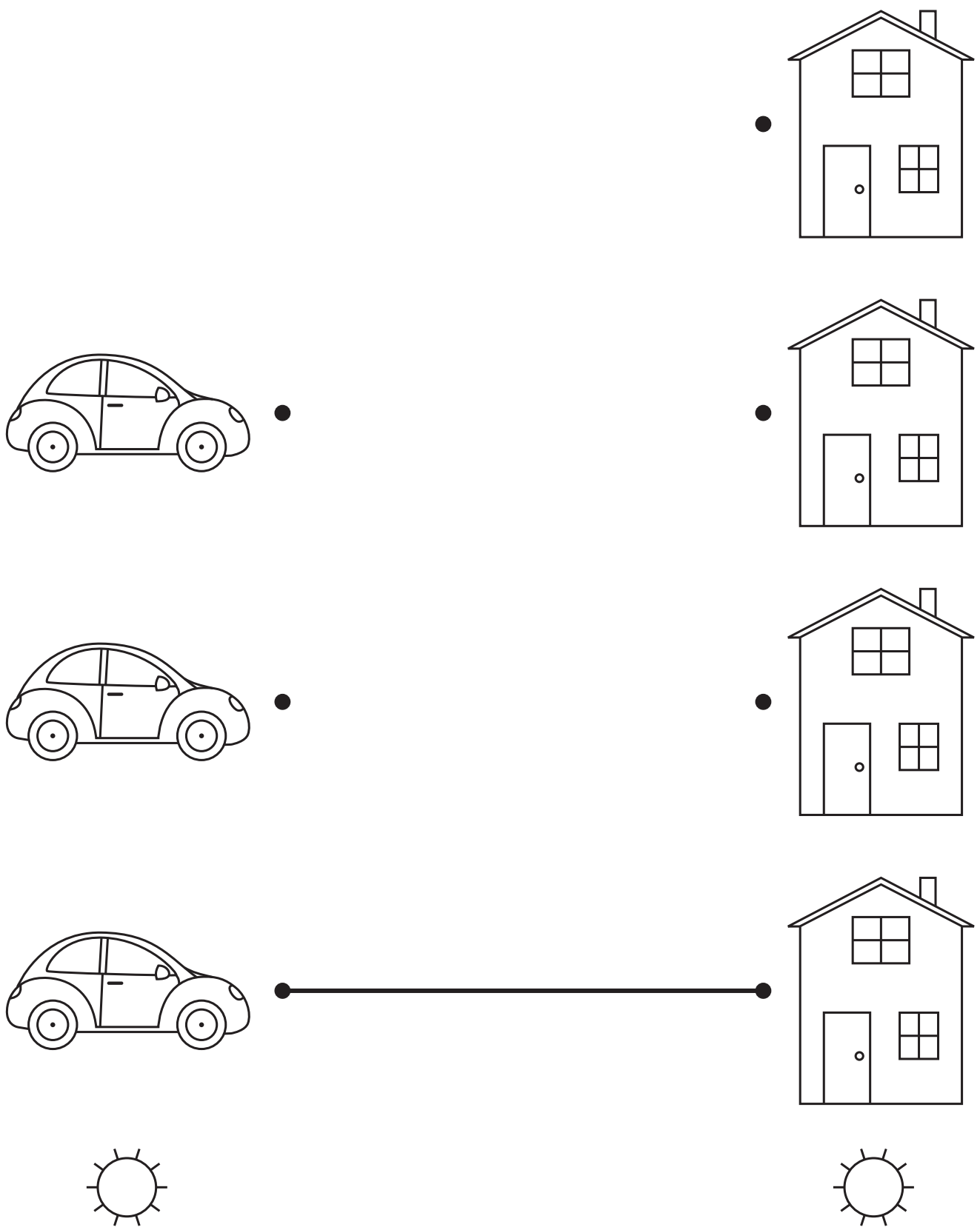

COPYRIGHT © 2017 JUMP MATH: PROHIBIDA LA REPRODUCCIÓN. EDICIÓN EN ESPAÑOL

Nombre _____

☐ Une con una línea.

☐ Colorea el ☼ del lado que tiene **más elementos**.

2.

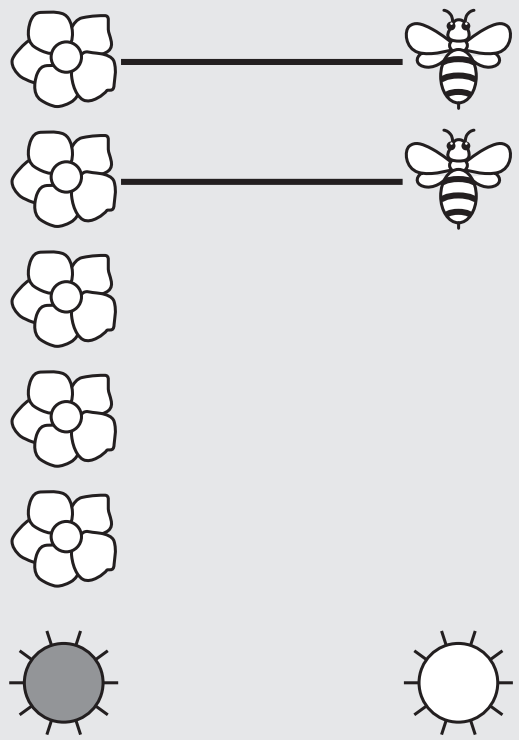

3.

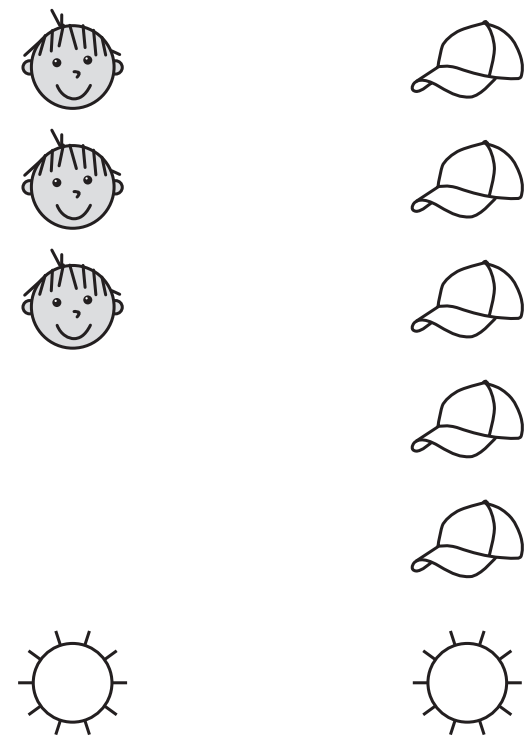

4.

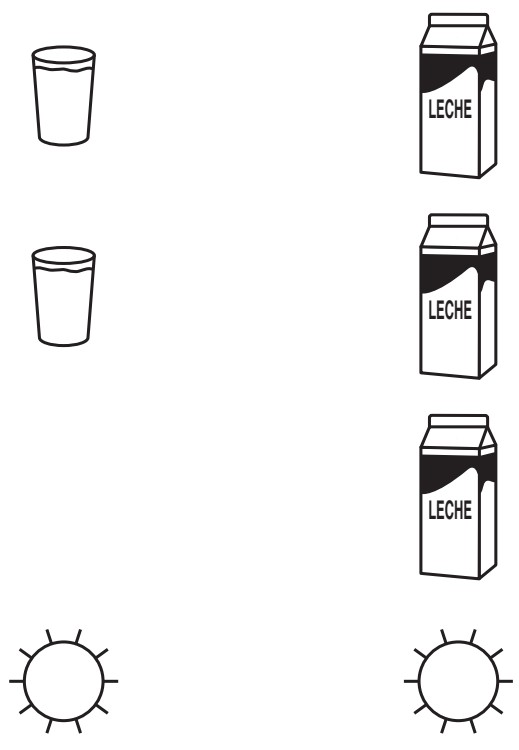

5.

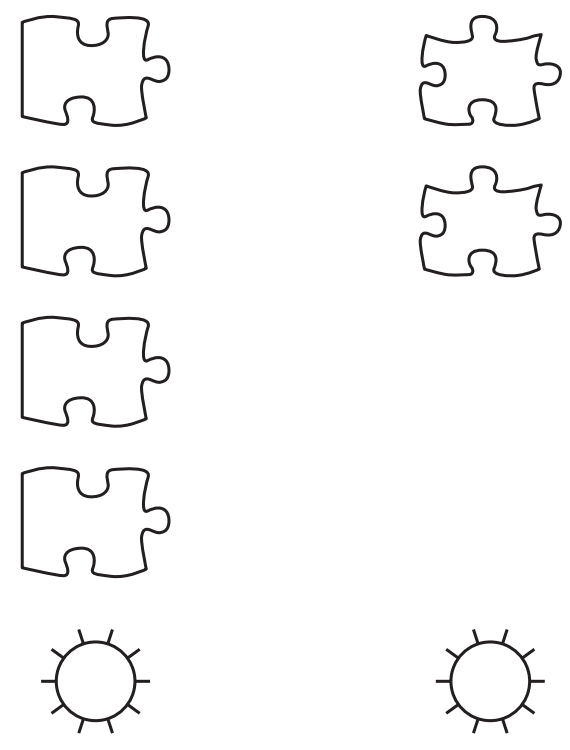

COPYRIGHT © 2017 JUMP MATH: PROHIBIDA LA REPRODUCCIÓN. EDICIÓN EN ESPAÑOL

1 2 3 4 5

☐ Rodea el número **mayor**.

1. 2 ④

2. ③ 1

3. 4 5

4. 2 5

5. 3 2

6. 4 3

7. 5 1

8. 1 4

COPYRIGHT © 2017 JUMP MATH: PROHIBIDA LA REPRODUCCIÓN. EDICIÓN EN ESPAÑOL

Nombre _____

☐ Cuenta. Rodea el número.

☐ Colorea el ☼ del número mayor.

9.

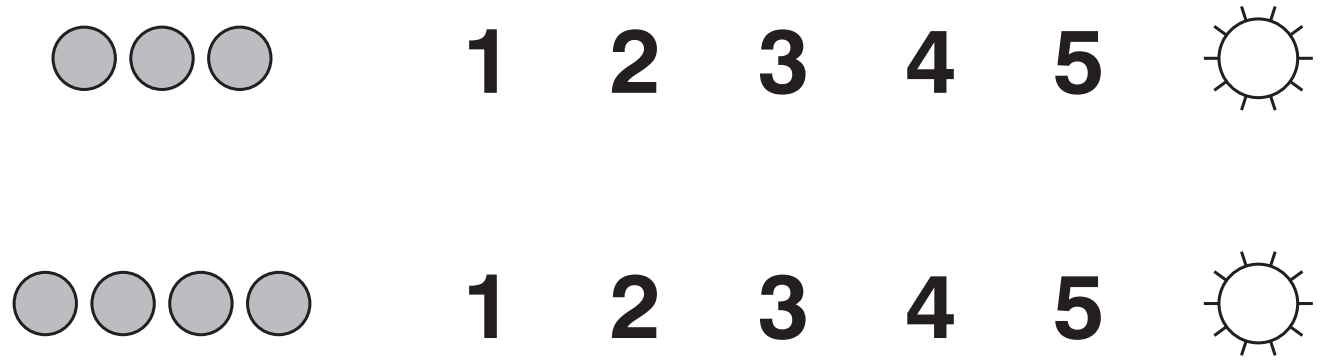

10.

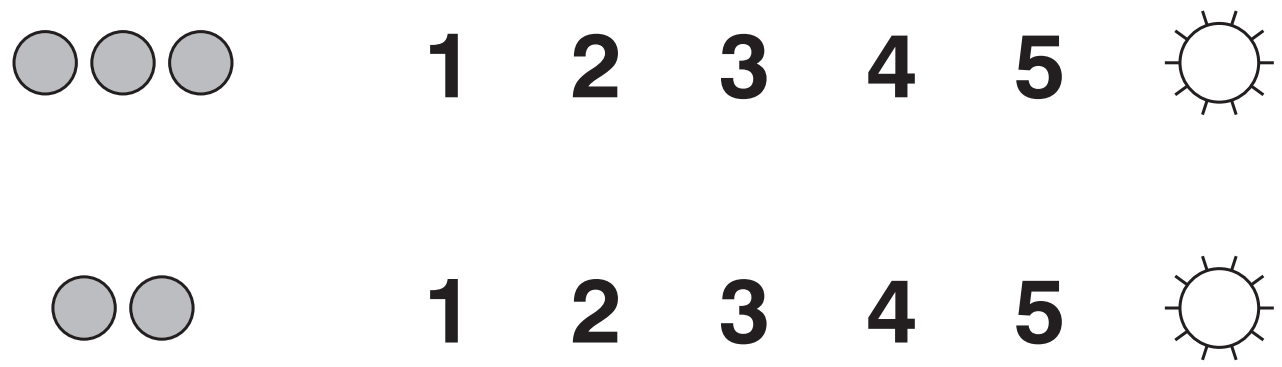

11.

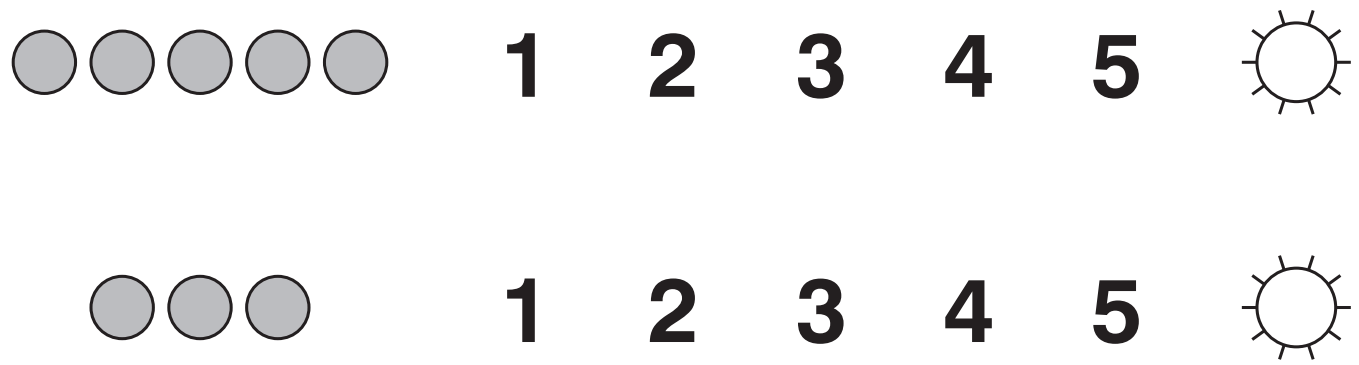

COPYRIGHT © 2017 JUMP MATH: PROHIBIDA LA REPRODUCCIÓN. EDICIÓN EN ESPAÑOL

☐ Cuenta. Rodea el número.

☐ Colorea el ☼ del número mayor.

12.

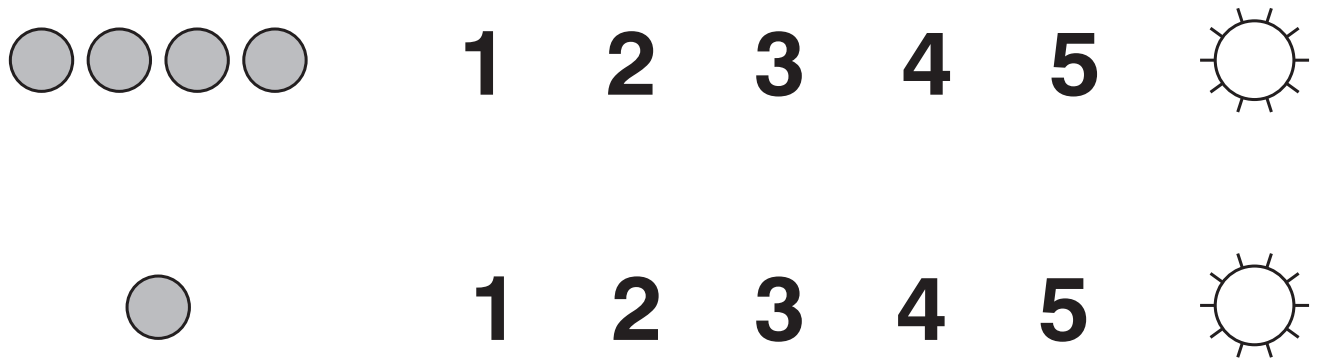

13.

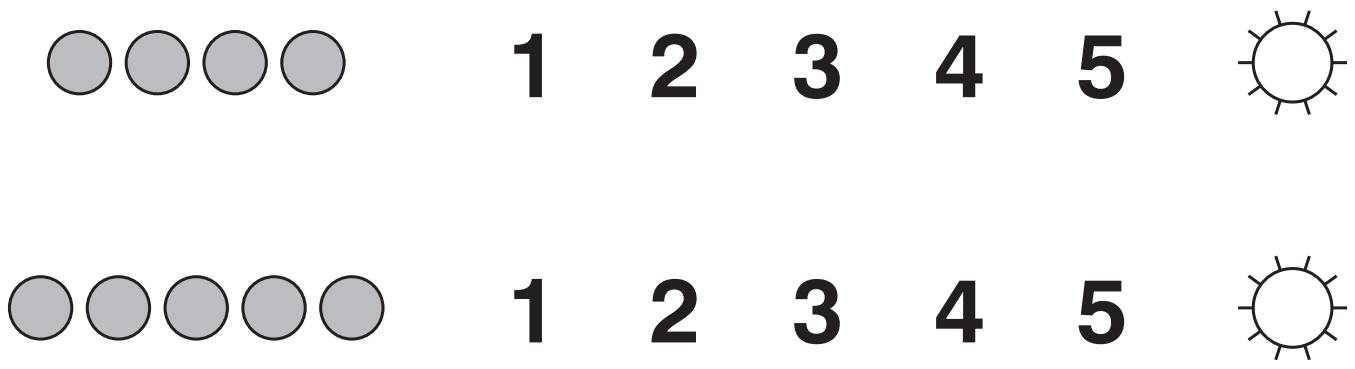

14.

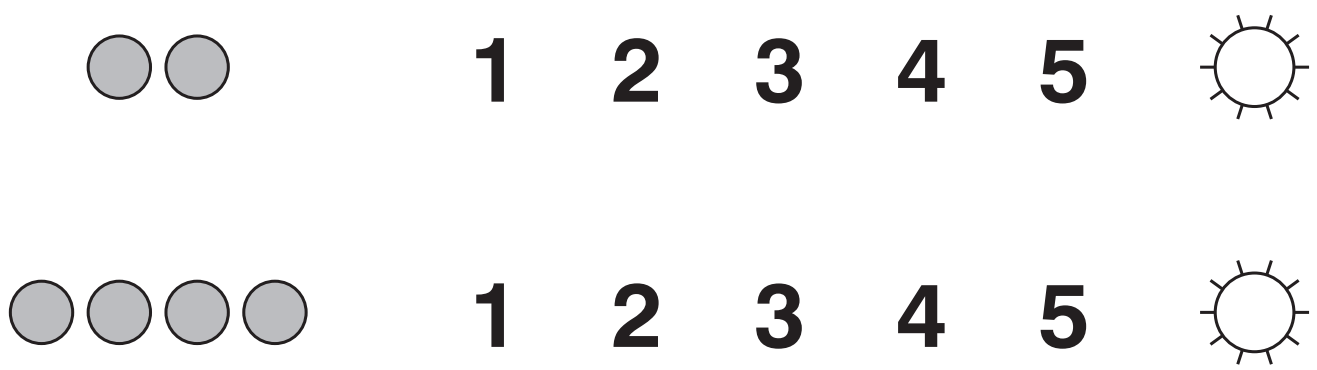

COPYRIGHT © 2017 JUMP MATH: PROHIBIDA LA REPRODUCCIÓN. EDICIÓN EN ESPAÑOL

Nombre _____

CCInf-21 *Menor que (relacionar)*

☐ Colorea el ☼ del grupo que tiene **menos elementos**.

1.

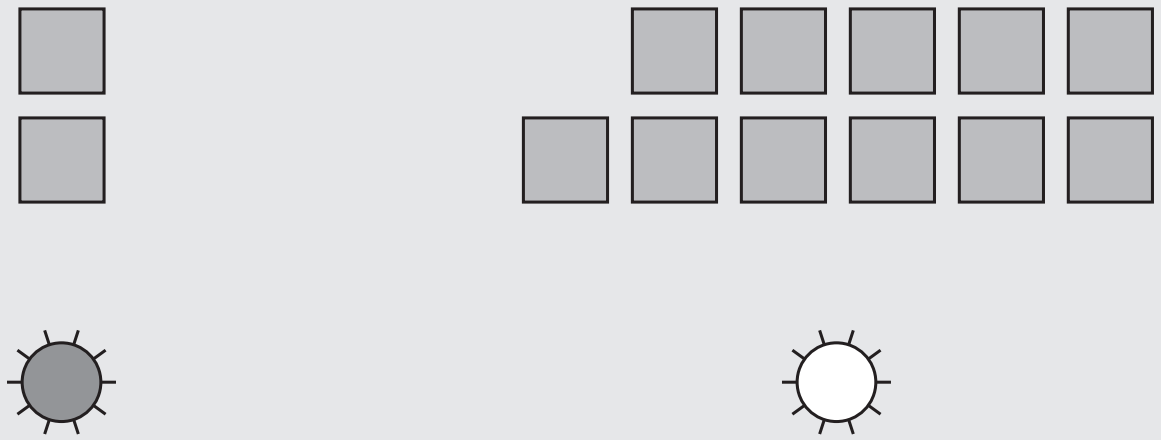

2.

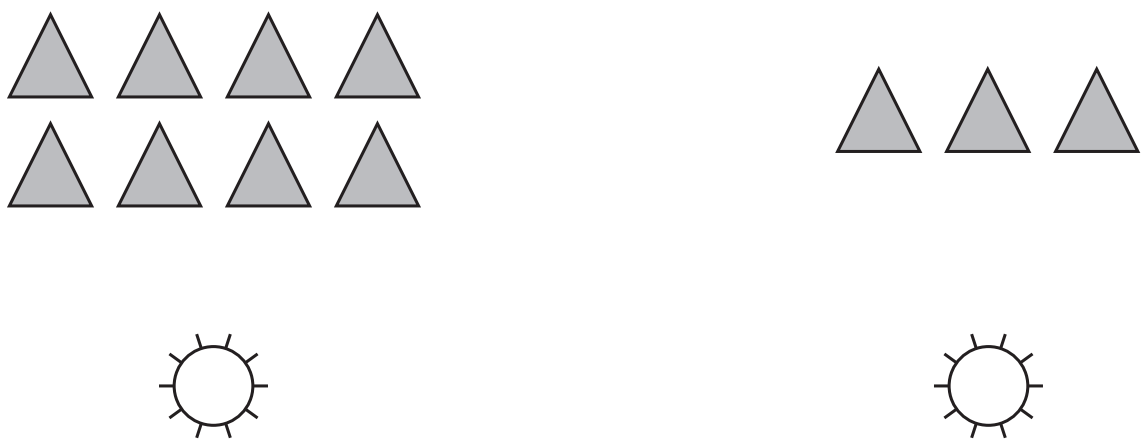

3.

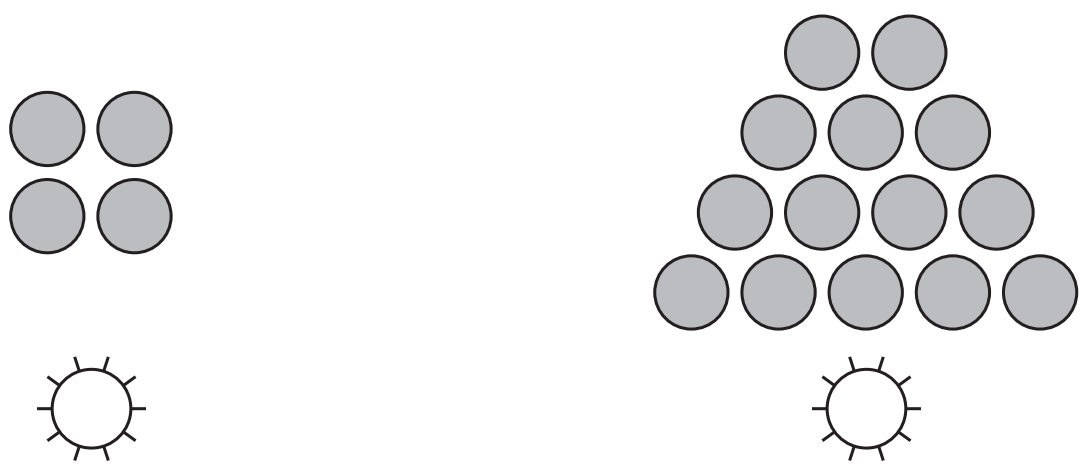

COPYRIGHT © 2017 JUMP MATH: PROHIBIDA LA REPRODUCCIÓN. EDICIÓN EN ESPAÑOL

☐ Une con una línea.

☐ Colorea el ☼ del lado que tiene menos elementos.

4.

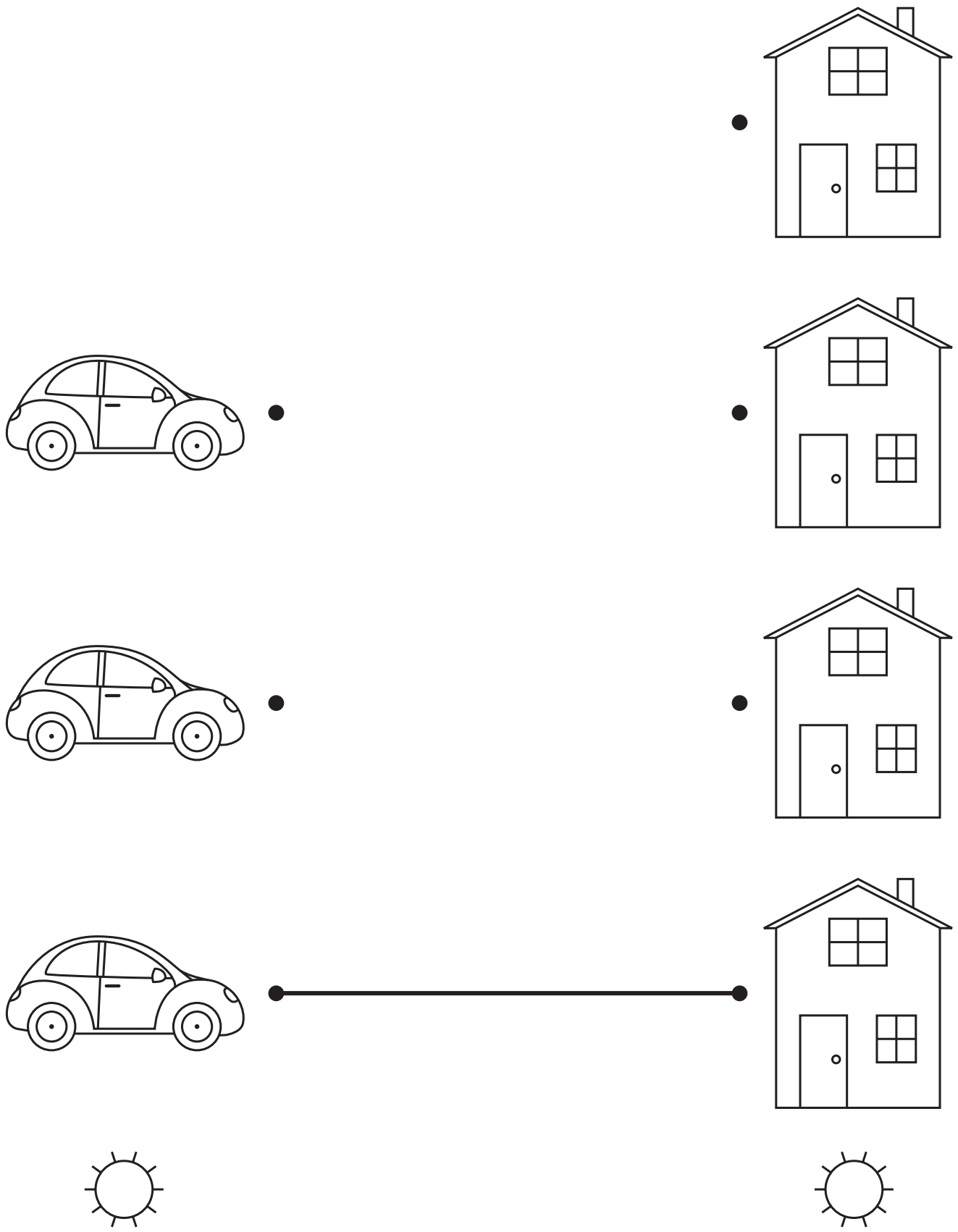

COPYRIGHT © 2017 JUMP MATH: PROHIBIDA LA REPRODUCCIÓN. EDICIÓN EN ESPAÑOL

Nombre _____

☐ Únelos con una línea.

☐ Colorea el ☼ del lado que tiene menos elementos.

5.

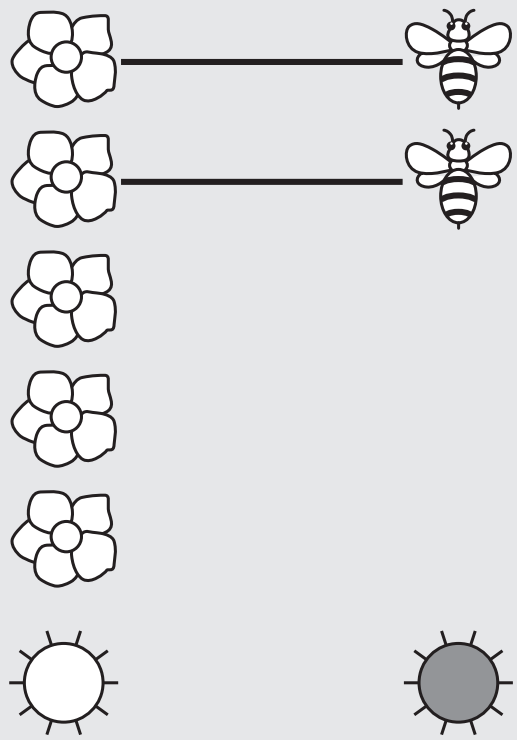

6.

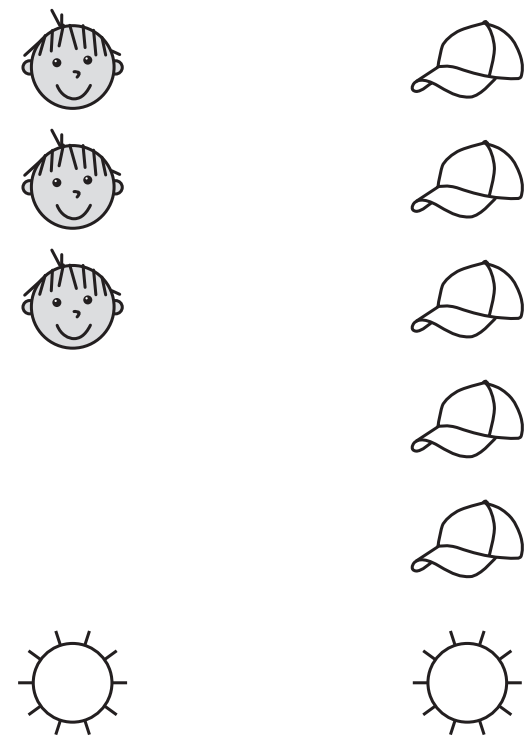

7.

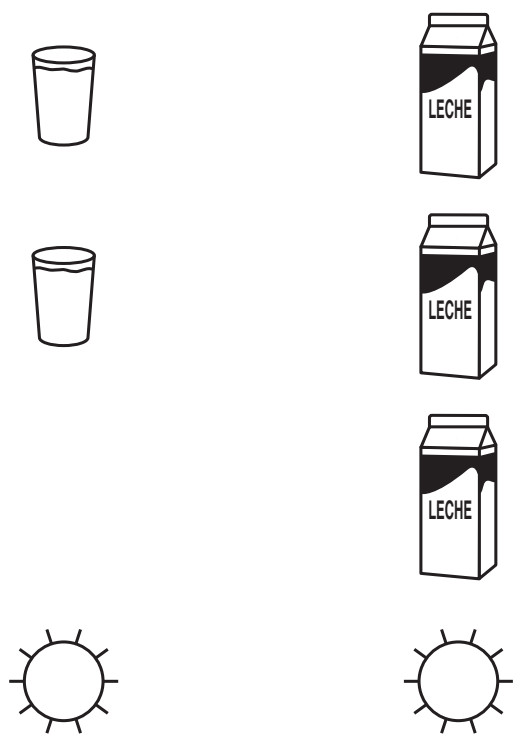

8.

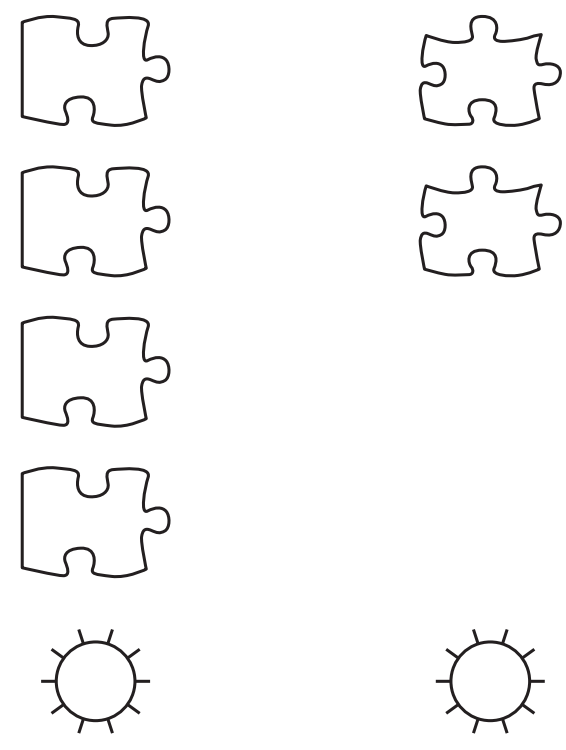

COPYRIGHT © 2017 JUMP MATH: PROHIBIDA LA REPRODUCCIÓN. EDICIÓN EN ESPAÑOL

1 2 3 4 5

☐ Rodea el número **menor**.

1. ② 4

2. 3 ①

3. 4 5

4. 2 5

5. 3 2

6. 4 3

7. 5 1

8. 1 4

COPYRIGHT © 2017 JUMP MATH: PROHIBIDA LA REPRODUCCIÓN. EDICIÓN EN ESPAÑOL

Nombre _____

☐ Cuenta. Rodea el número.

☐ Colorea el ☼ del número menor.

9.

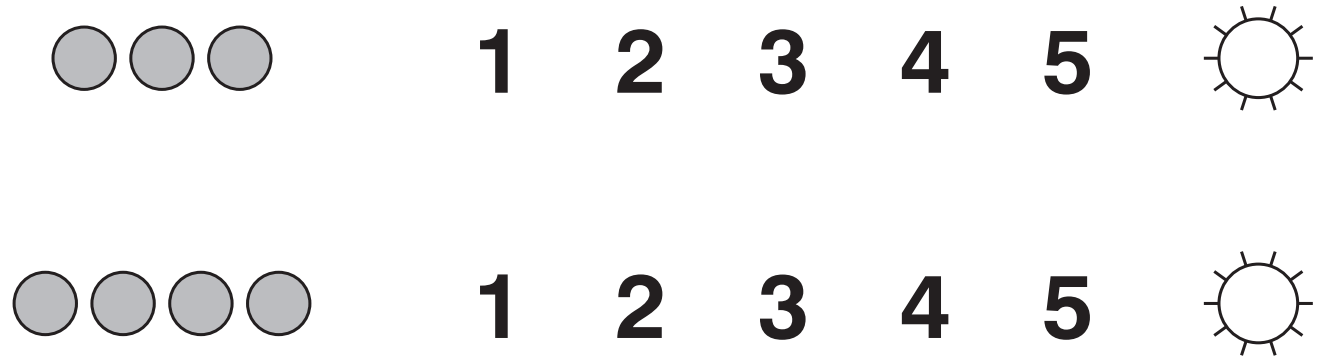

10.

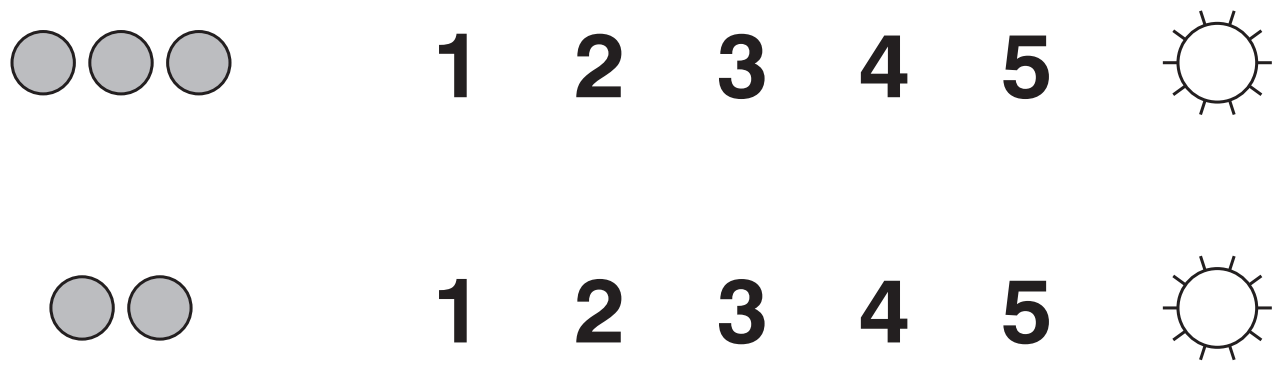

11.

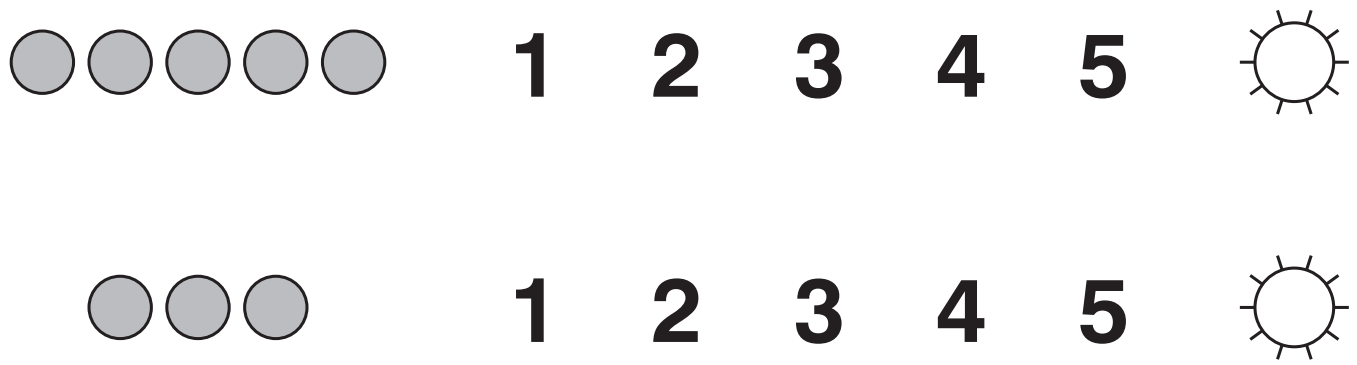

COPYRIGHT © 2017 JUMP MATH: PROHIBIDA LA REPRODUCCIÓN. EDICIÓN EN ESPAÑOL

☐ Cuenta. Rodea el número.

☐ Colorea el ☼ del número menor.

12.

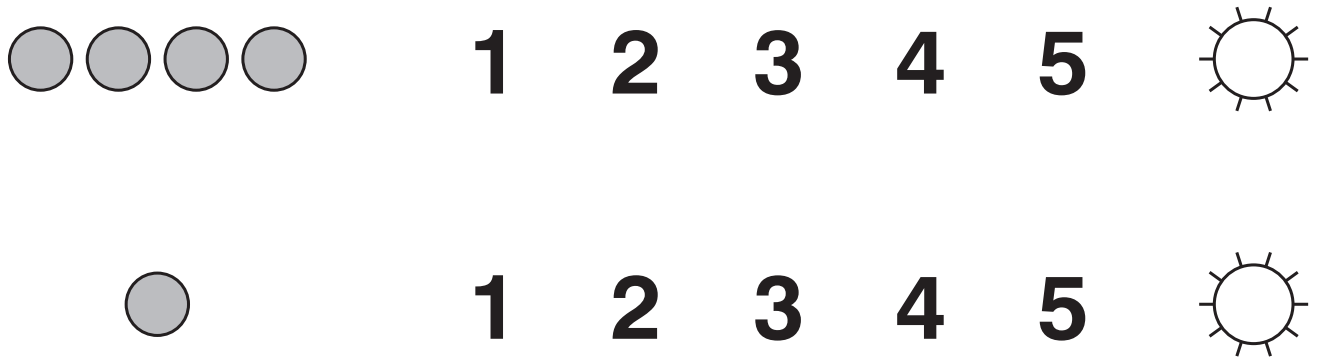

13.

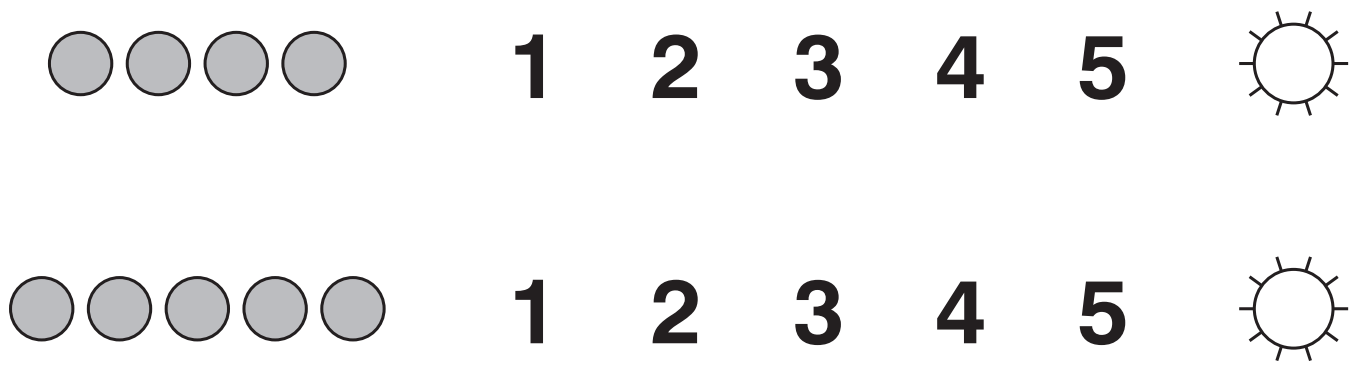

14.

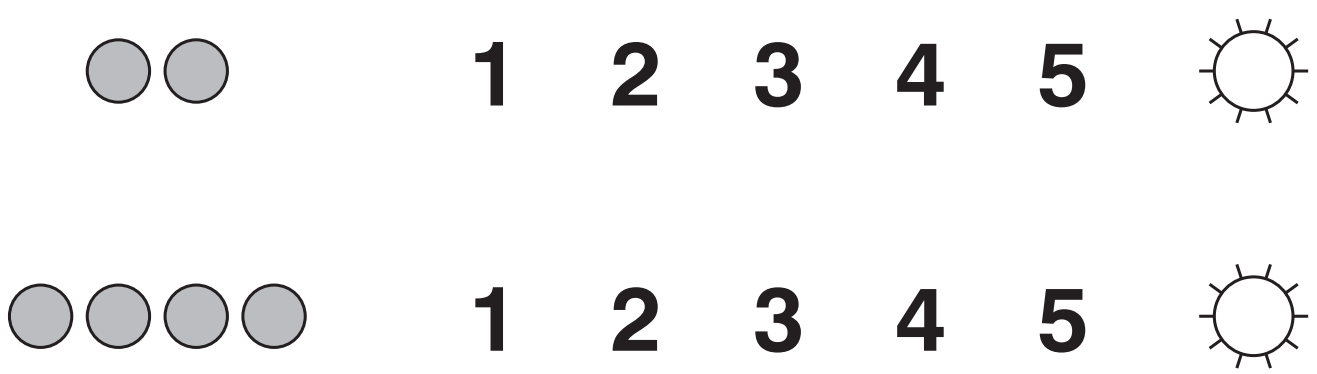

COPYRIGHT © 2017 JUMP MATH: PROHIBIDA LA REPRODUCCIÓN. EDICIÓN EN ESPAÑOL

Nombre _____

CCInf-23 Cero

☐ Colorea el ☼ para indicar cuál es 0.

1.

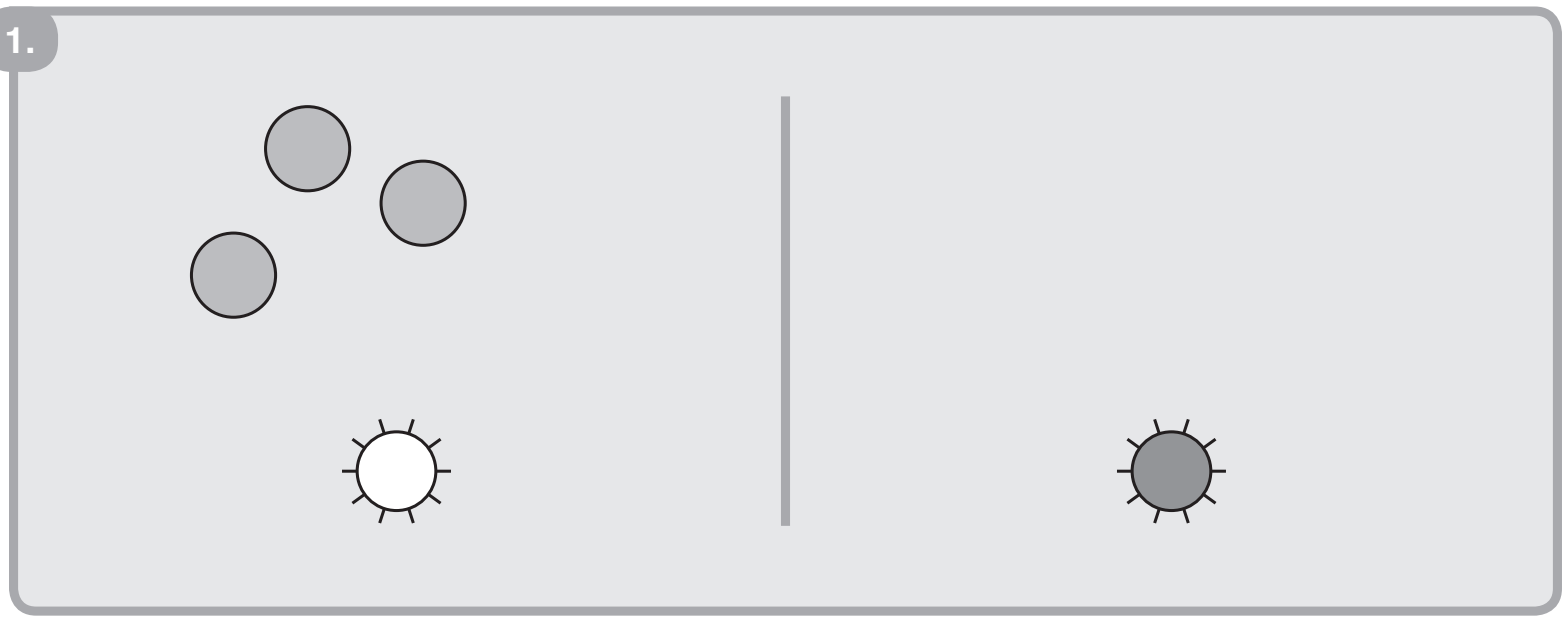

2.

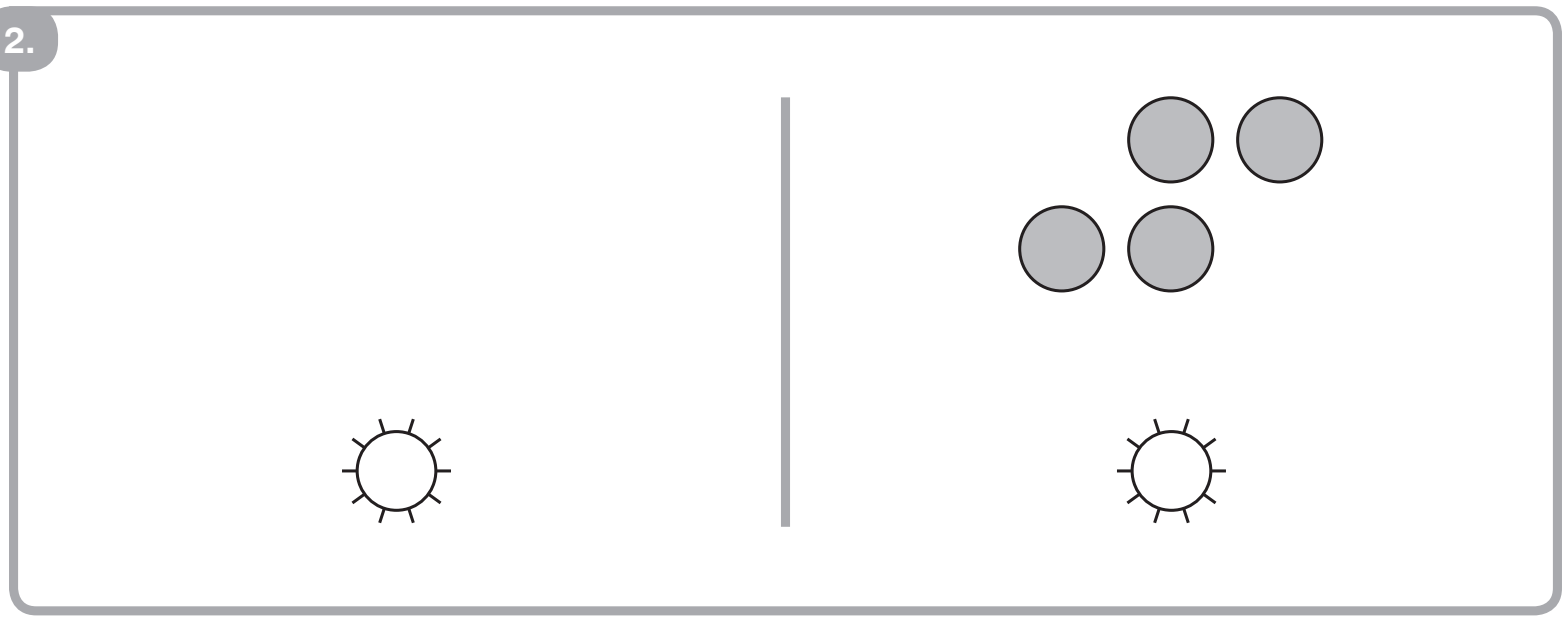

3.

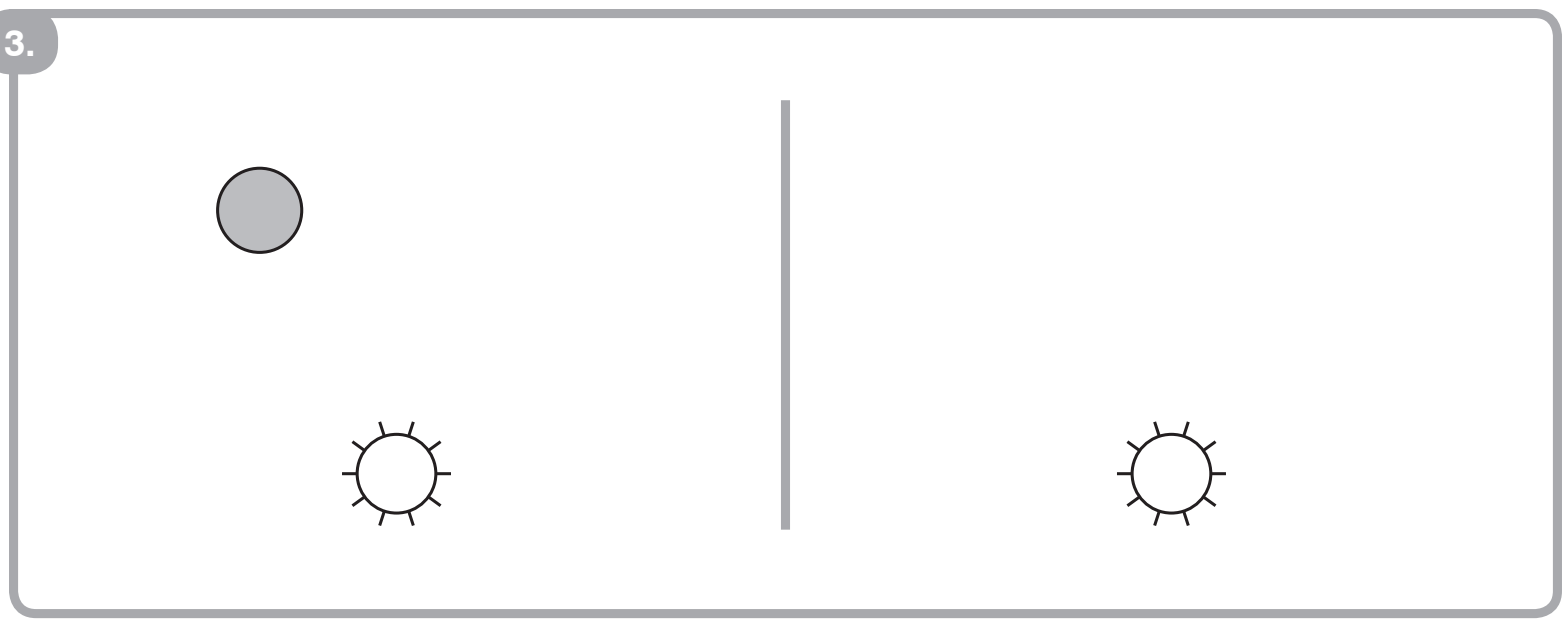

COPYRIGHT © 2017 JUMP MATH: PROHIBIDA LA REPRODUCCIÓN. EDICIÓN EN ESPAÑOL

☐ Colorea los puntos que indican los números.

4.

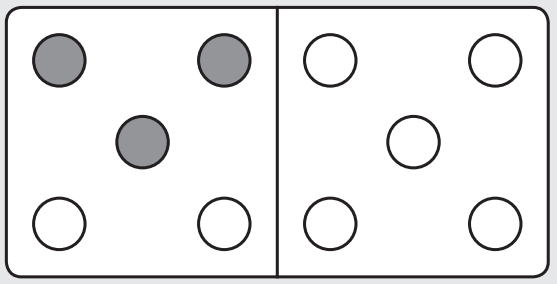

3 0

5.

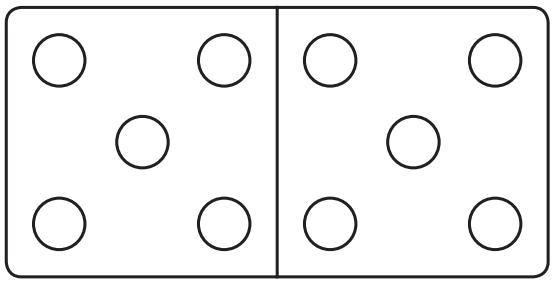

1 4

6.

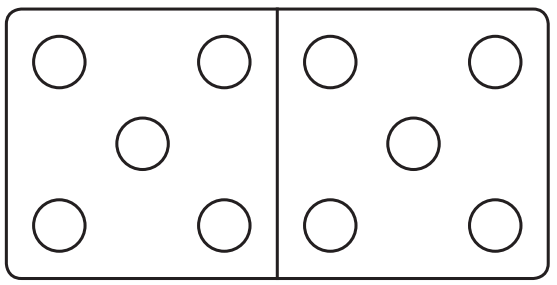

5 1

7.

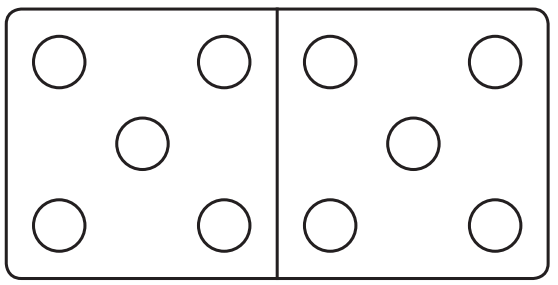

0 2

8.

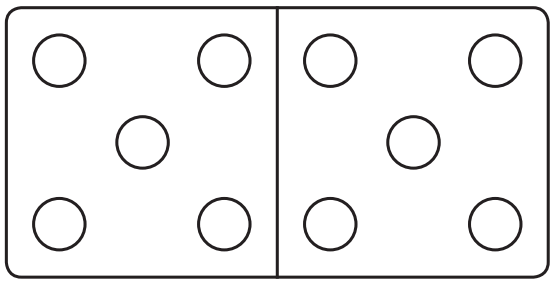

0 4

9.

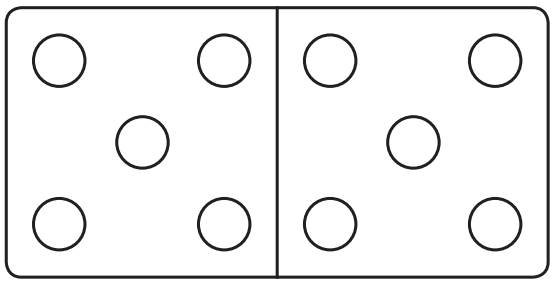

3 5

COPYRIGHT © 2017 JUMP MATH: PROHIBIDA LA REPRODUCCIÓN. EDICIÓN EN ESPAÑOL

Nombre _____

0 1 2 3 4 5

☐ Rodea el número **menor**.

10. 2 0

11. 0 4

12. 0 1

13. 3 1

14. 4 0

15. 2 5

16. 4 5

17. 3 0

COPYRIGHT © 2017 JUMP MATH: PROHIBIDA LA REPRODUCCIÓN. EDICIÓN EN ESPAÑOL

☐ Repasa.

18.

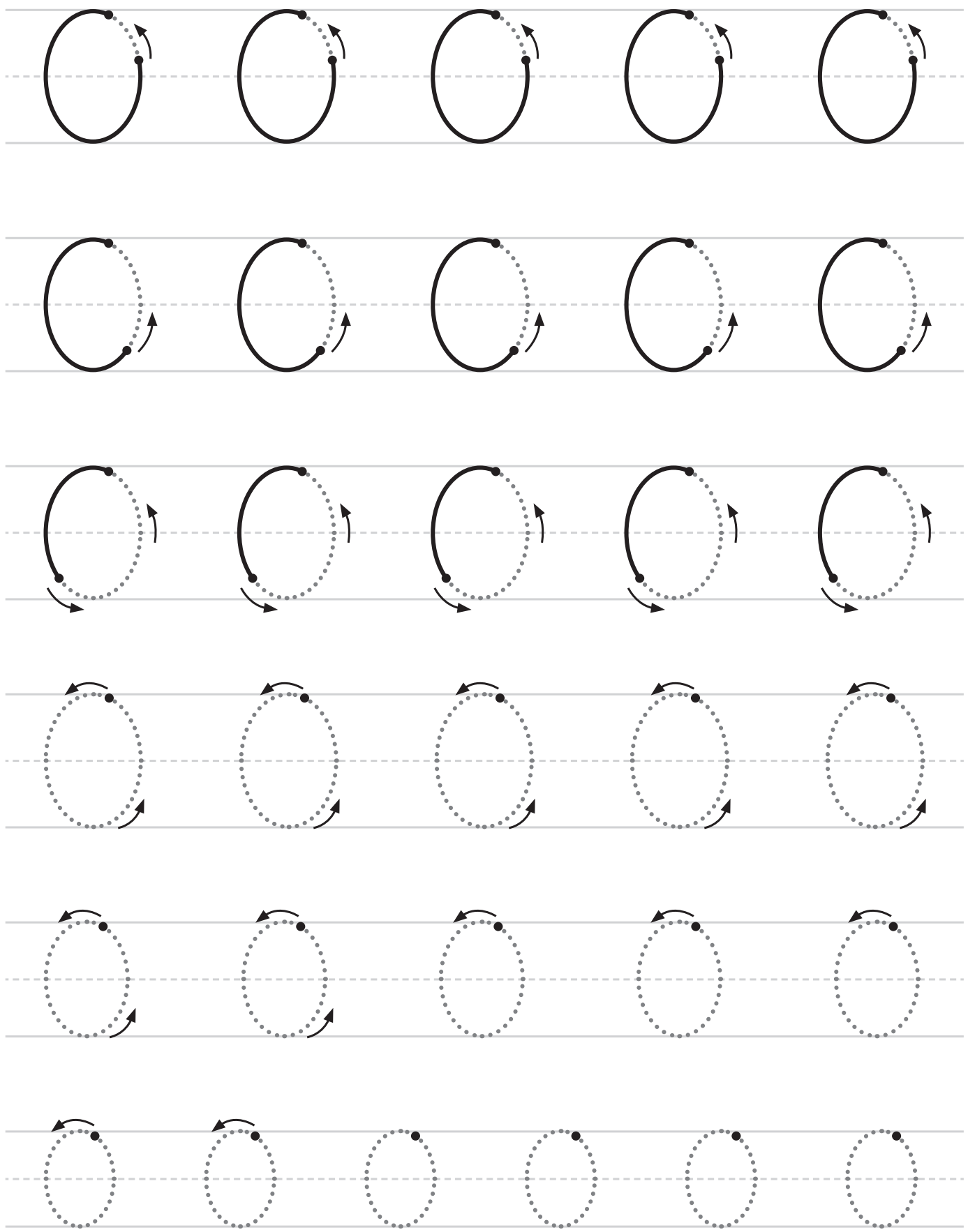

COPYRIGHT © 2017 JUMP MATH: PROHIBIDA LA REPRODUCCIÓN. EDICIÓN EN ESPAÑOL

Nombre _____

CCInf-24 Comparar números del 1 al 5

☐ Colorea los círculos que indican los números.

☐ Únelos con una línea.

1.

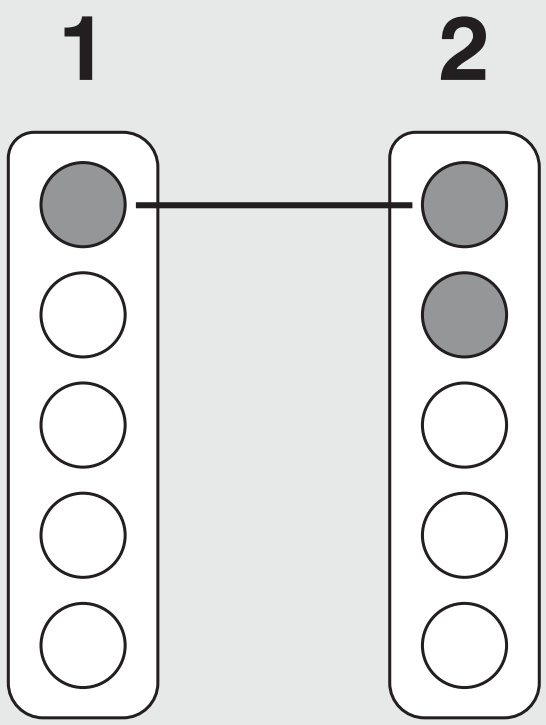

2.

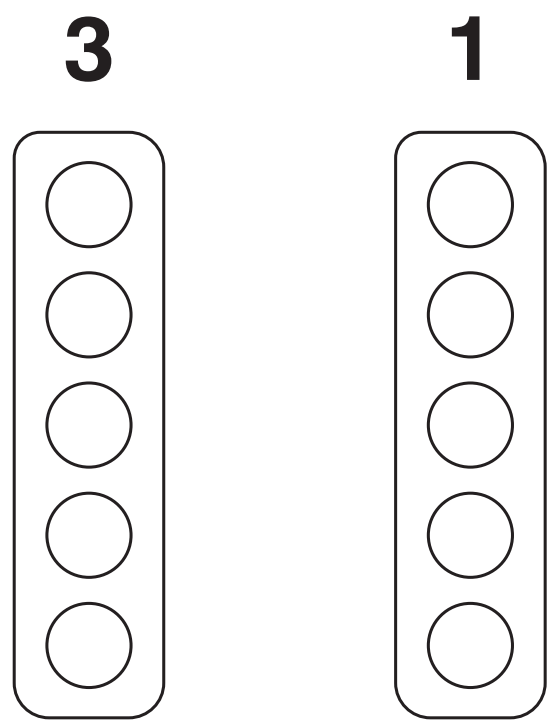

3.

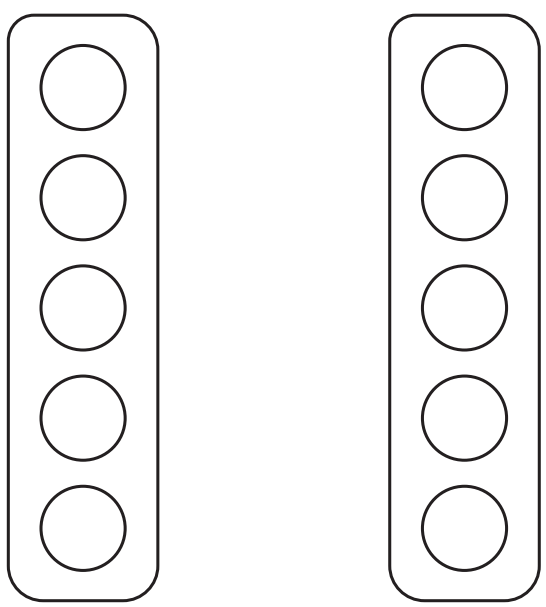

4.

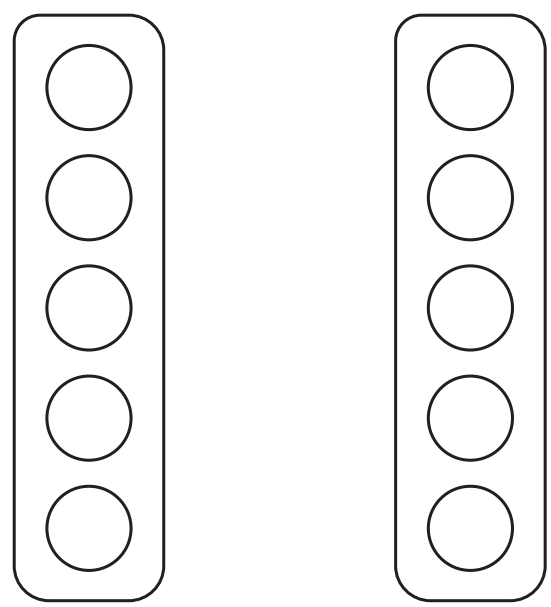

COPYRIGHT © 2017 JUMP MATH: PROHIBIDA LA REPRODUCCIÓN. EDICIÓN EN ESPAÑOL

☐ Colorea los círculos que indican los números y únelos.

☐ Colorea el ☼ del número mayor.

5.

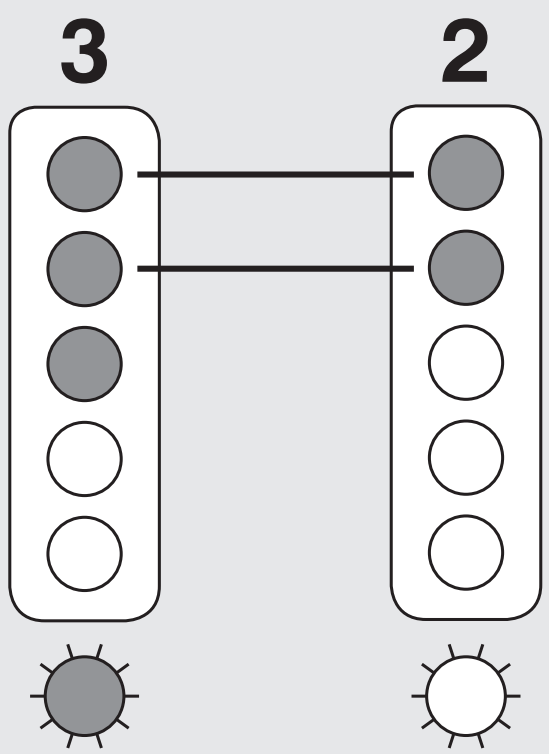

6.

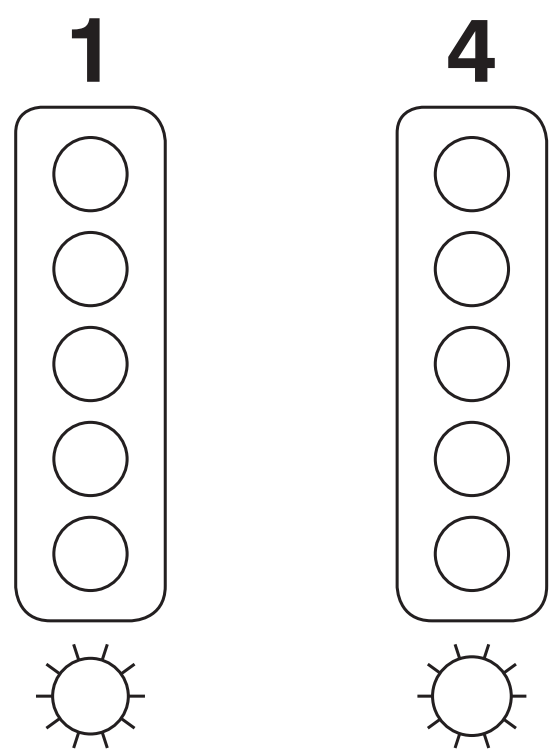

7.

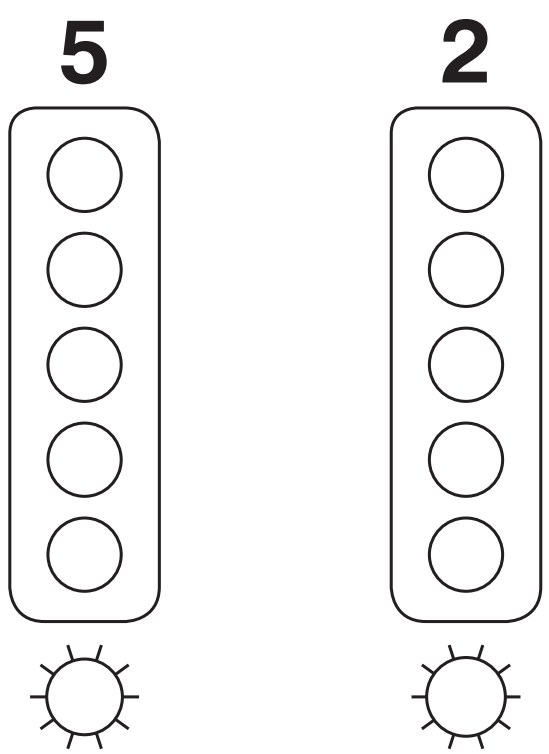

8.

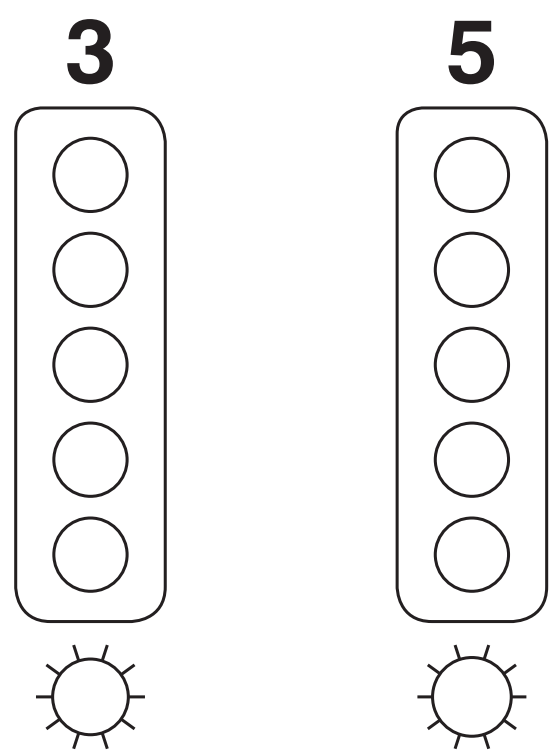

COPYRIGHT © 2017 JUMP MATH: PROHIBIDA LA REPRODUCCIÓN. EDICIÓN EN ESPAÑOL

Nombre _____

☐ Colorea los círculos que indican los números y únelos.

☐ Colorea el ☼ del número menor.

9.

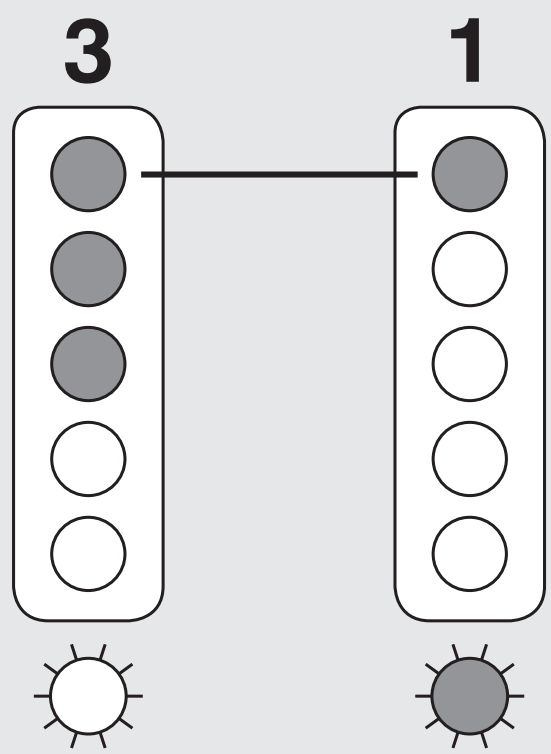

10.

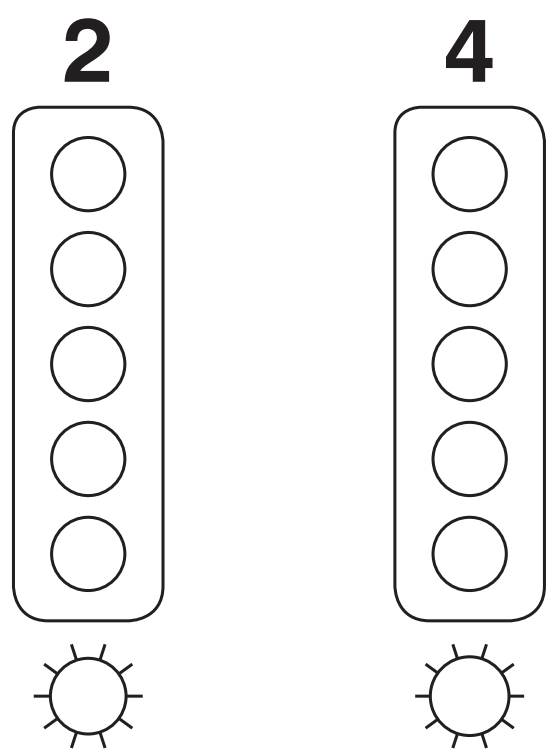

11.

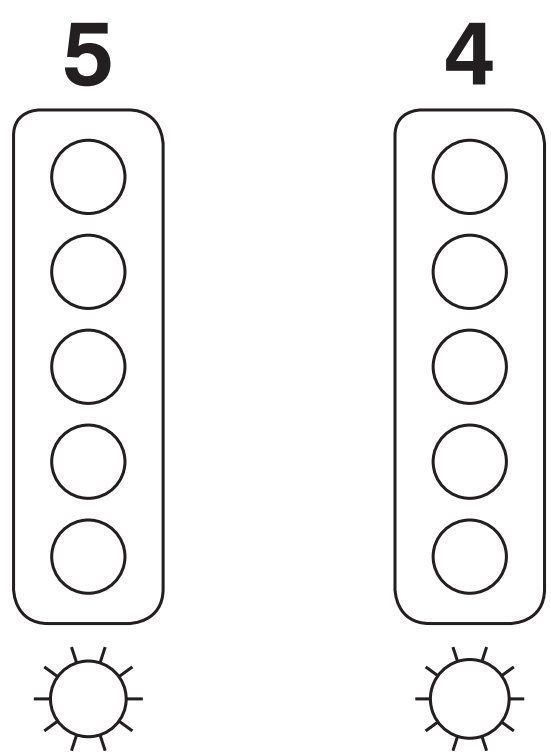

12.

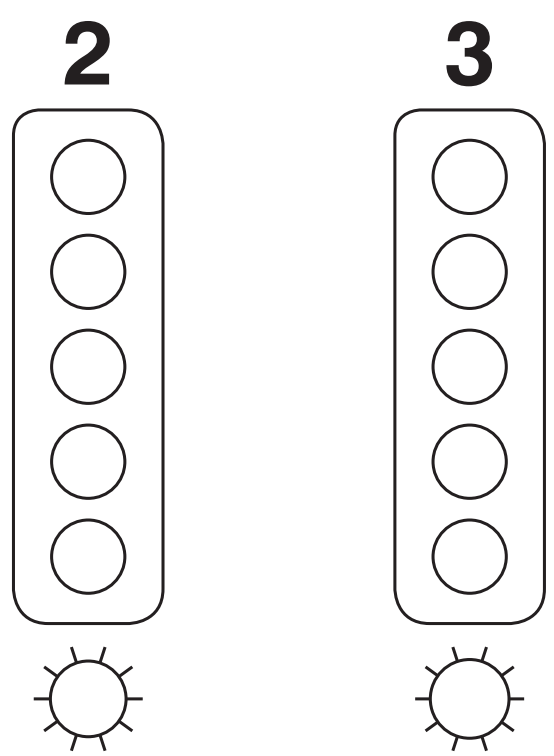

COPYRIGHT © 2017 JUMP MATH: PROHIBIDA LA REPRODUCCIÓN. EDICIÓN EN ESPAÑOL

Nombre _____

GInf-1 Contar hasta el 30

☐ Repasa.

1.

20 21 22

23 24 25

26 27 28

29 30

2.

2 2 2 2 2 2 2

☐ Escribe el 2.

3.

COPYRIGHT © 2017 JUMP MATH: PROHIBIDA LA REPRODUCCIÓN. EDICIÓN EN ESPAÑOL

Círculos

☐ Cuenta los ◯.

1.

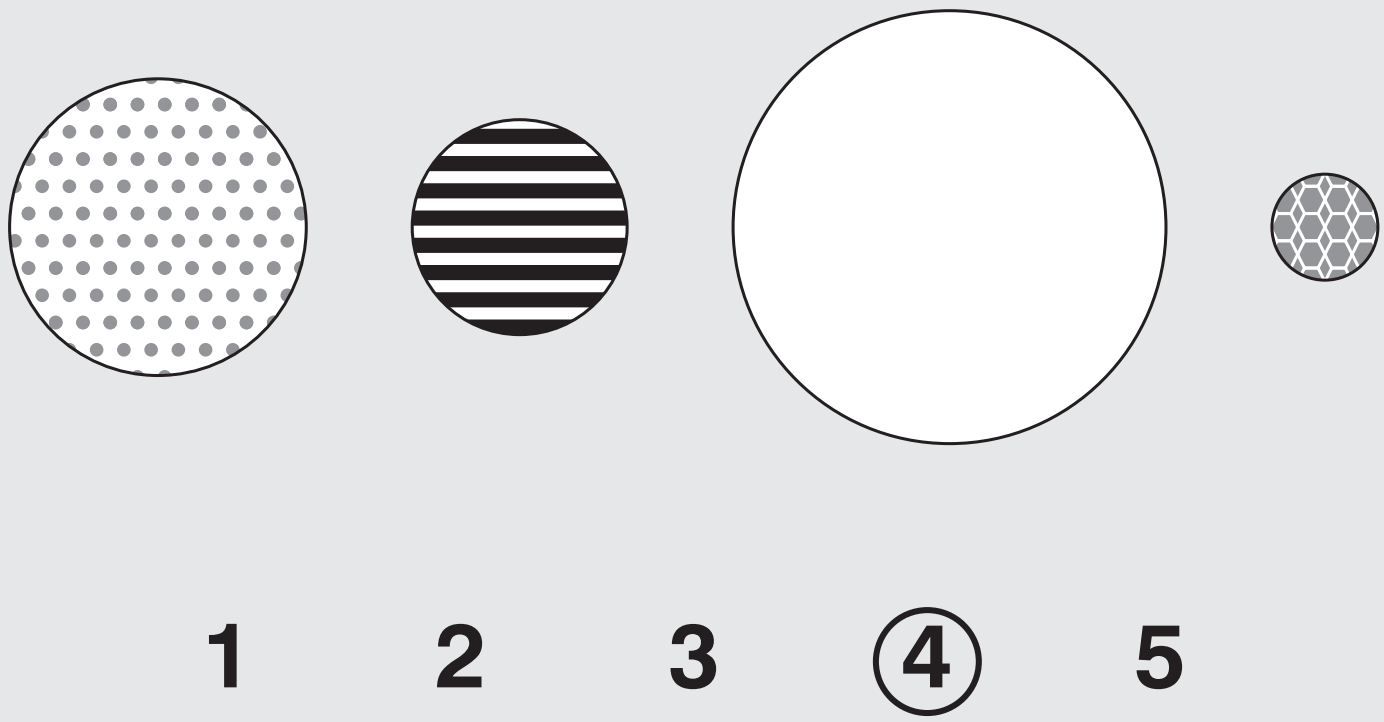

2.

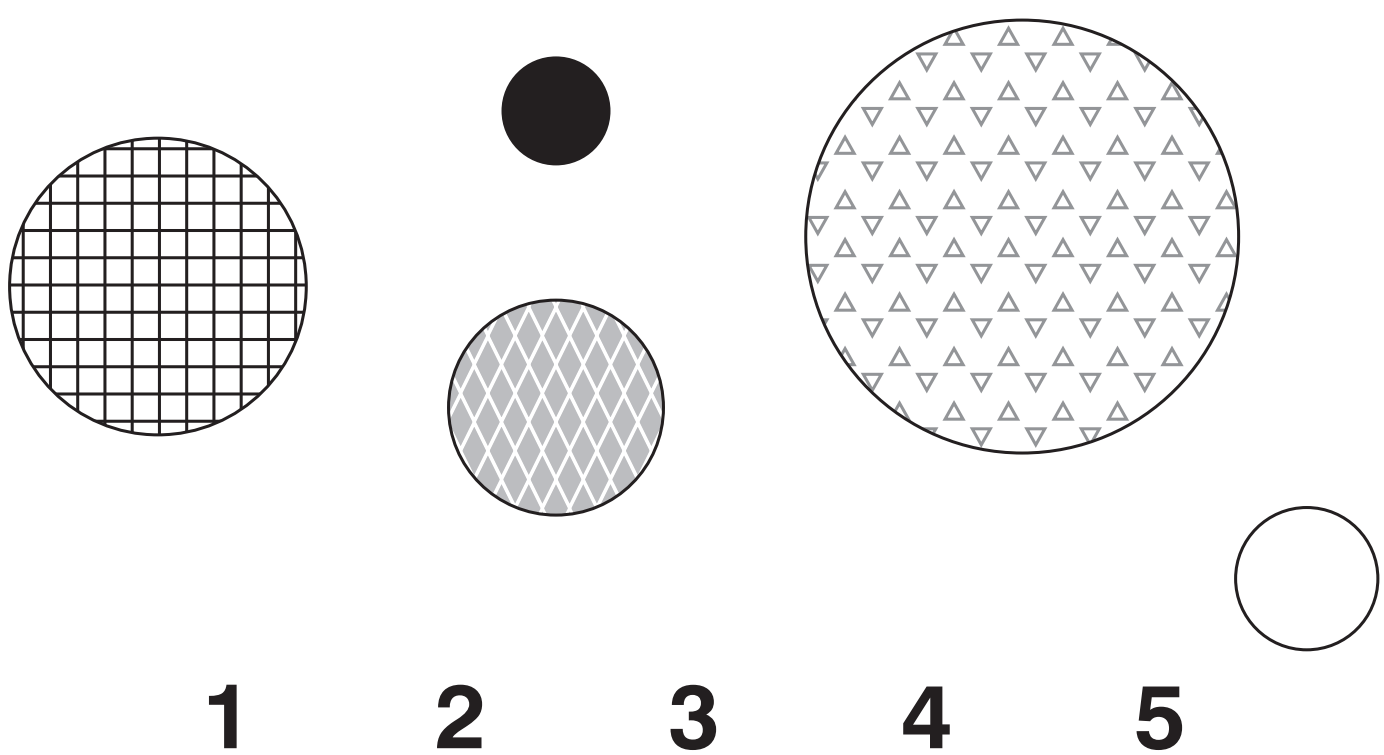

COPYRIGHT © 2017 JUMP MATH: PROHIBIDA LA REPRODUCCIÓN. EDICIÓN EN ESPAÑOL

Nombre _____

☐ Colorea los ◯.

☐ Dibuja una ╳ en las otras figuras.

3.

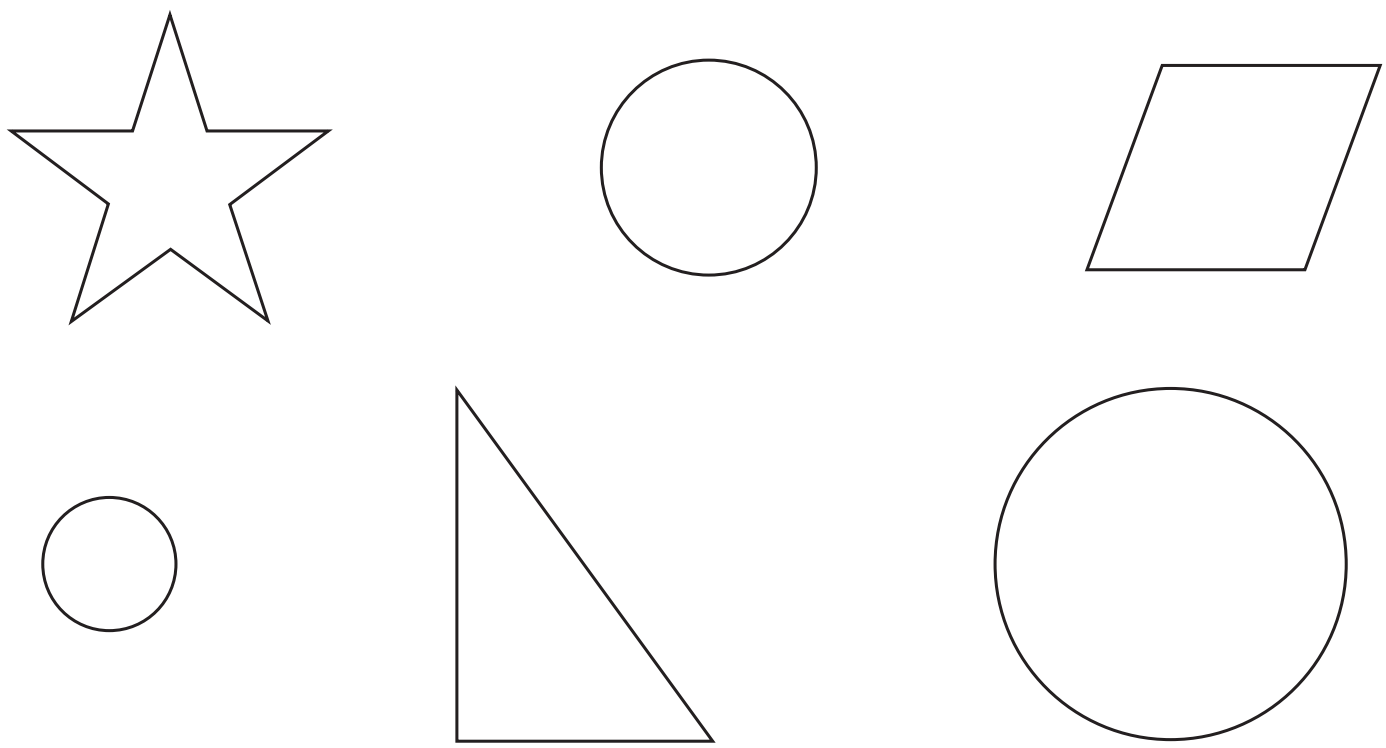

4.

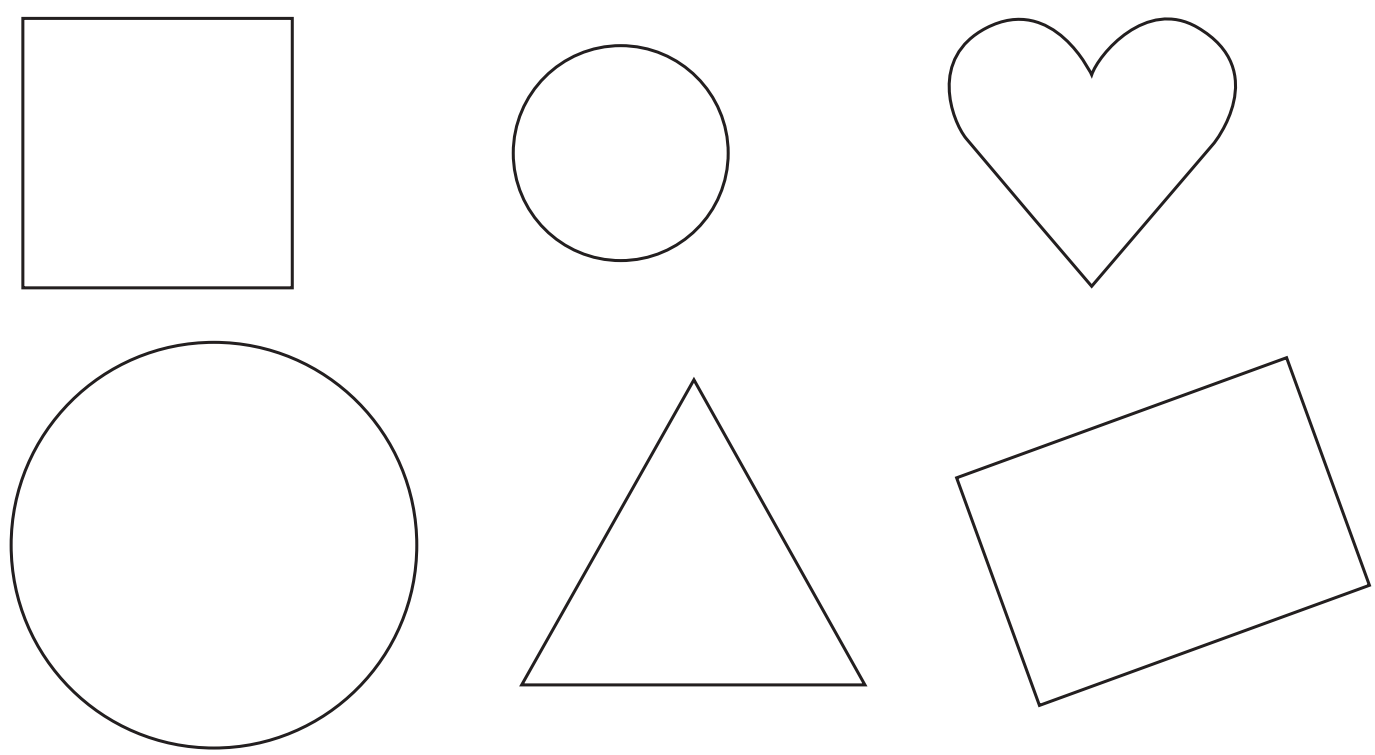

COPYRIGHT © 2017 JUMP MATH: PROHIBIDA LA REPRODUCCIÓN. EDICIÓN EN ESPAÑOL

☐ Colorea los ○.

☐ Dibuja una ╳ en las otras figuras.

5.

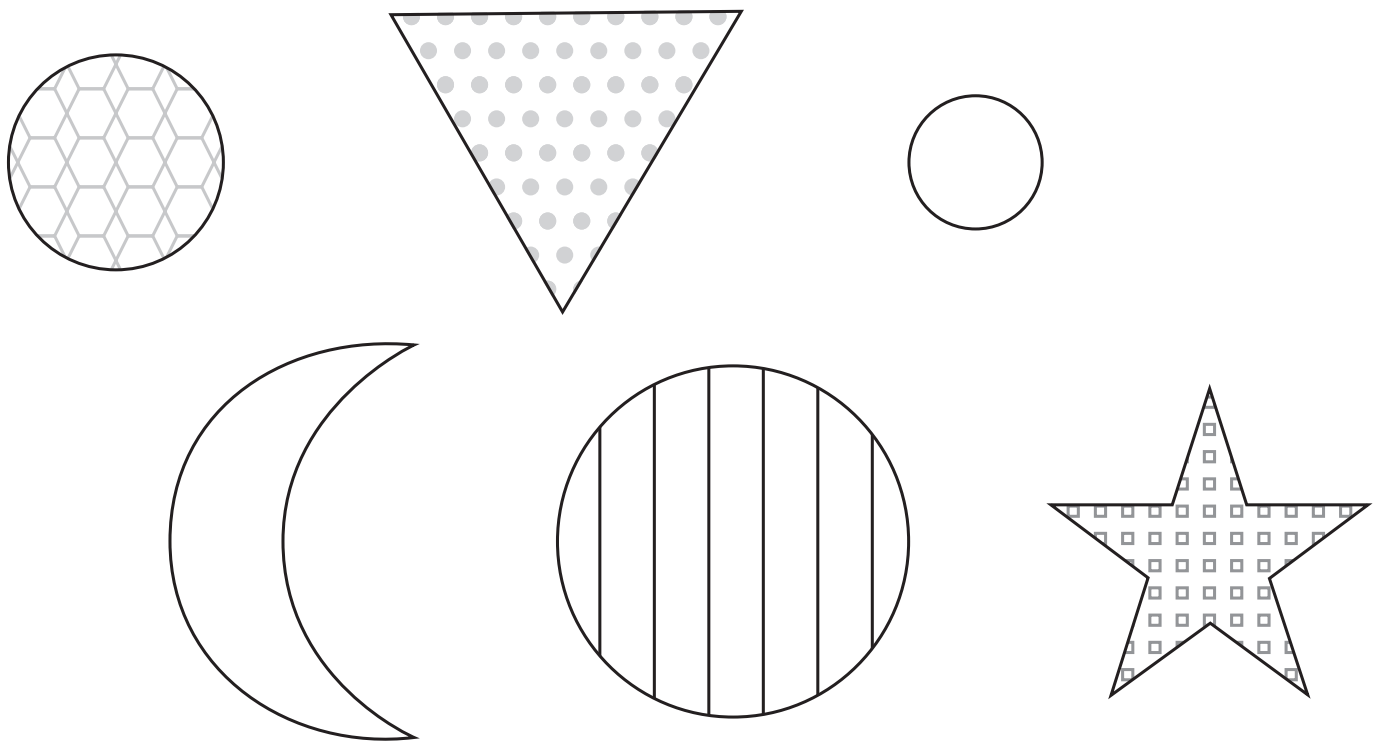

6.

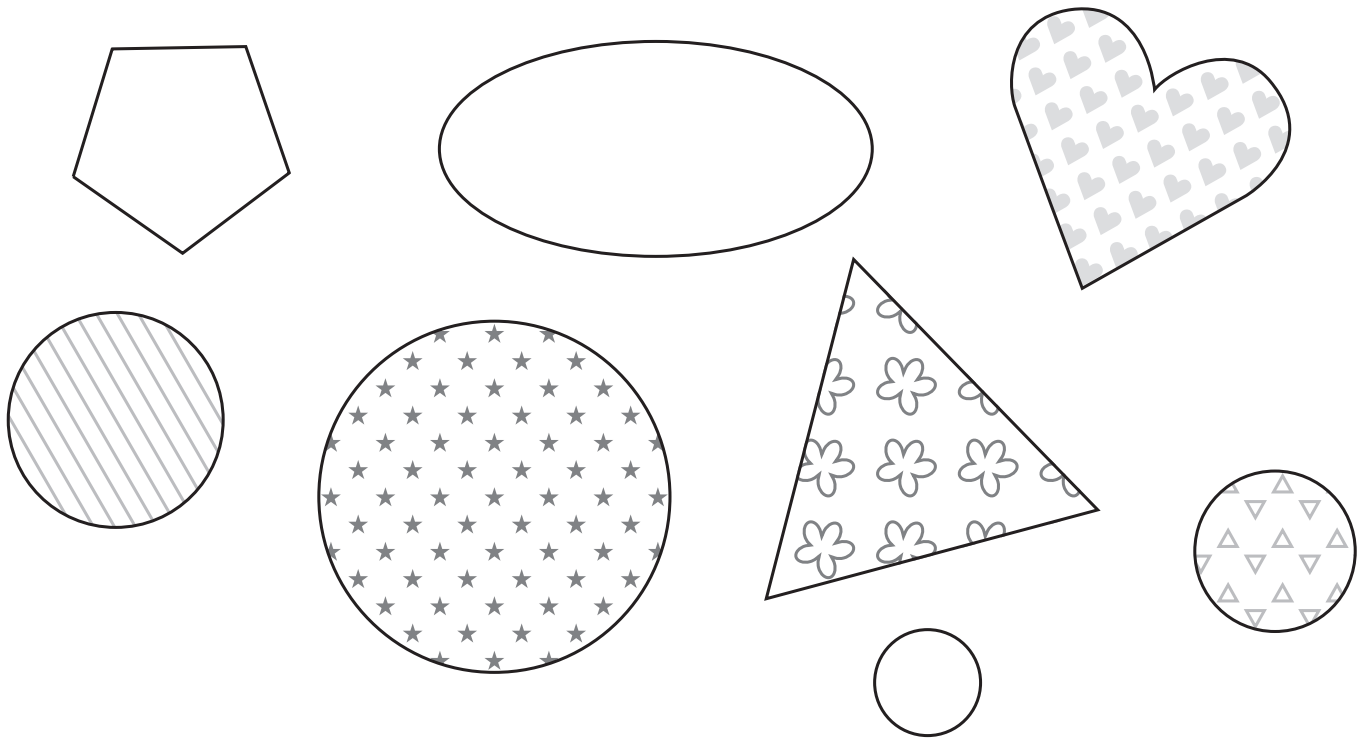

COPYRIGHT © 2017 JUMP MATH: PROHIBIDA LA REPRODUCCIÓN. EDICIÓN EN ESPAÑOL

Nombre _____

GInf-3 Cuadrados

Cuenta los □.

1.

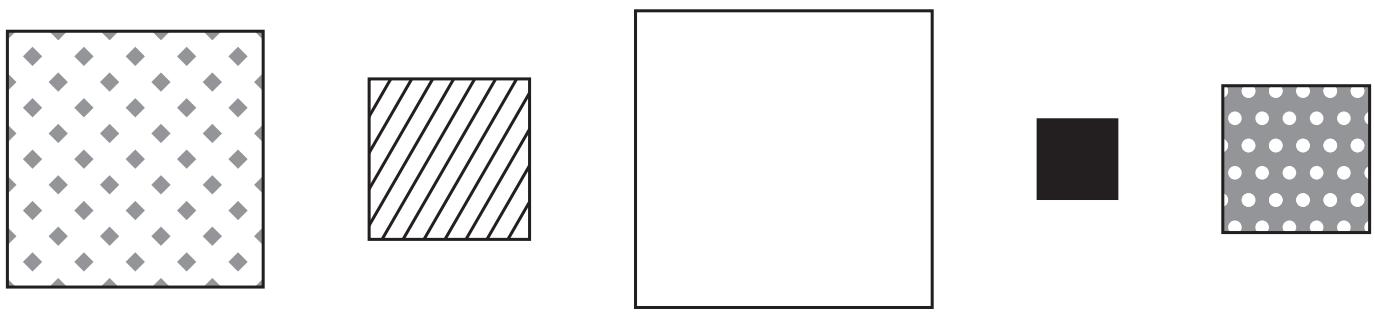

1 2 3 4 5

2.

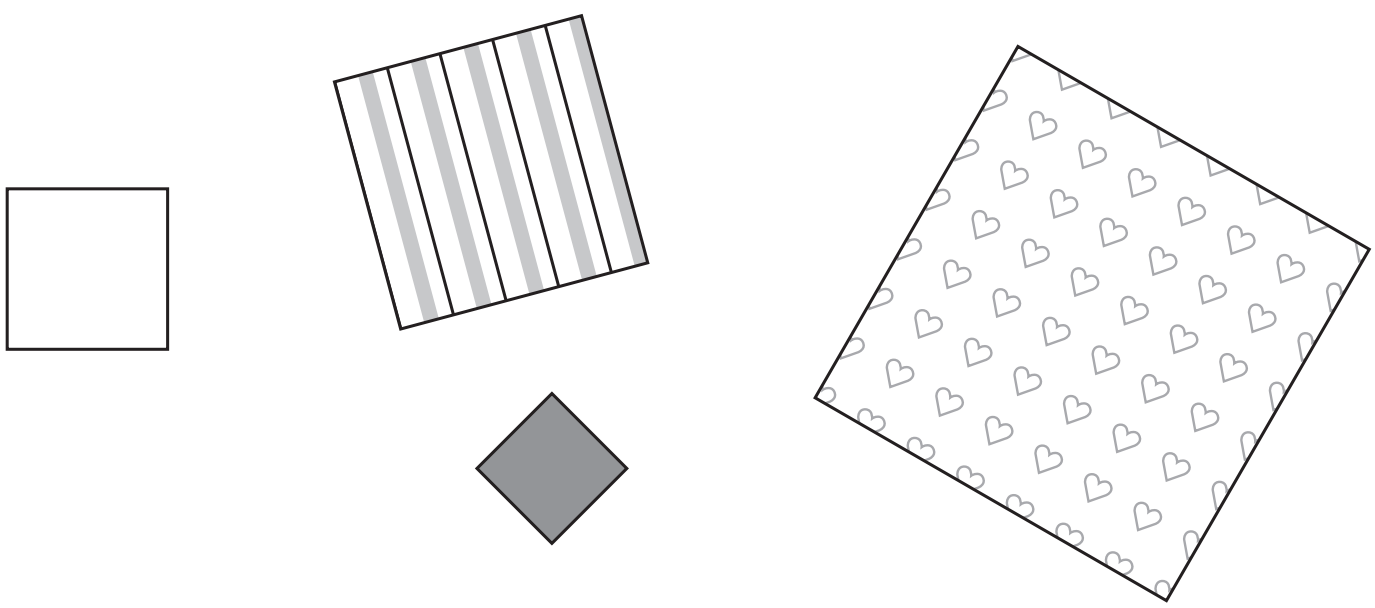

1 2 3 4 5

COPYRIGHT © 2017 JUMP MATH: PROHIBIDA LA REPRODUCCIÓN. EDICIÓN EN ESPAÑOL

☐ Colorea los □.

☐ Dibuja una ╳ en las otras figuras.

3.

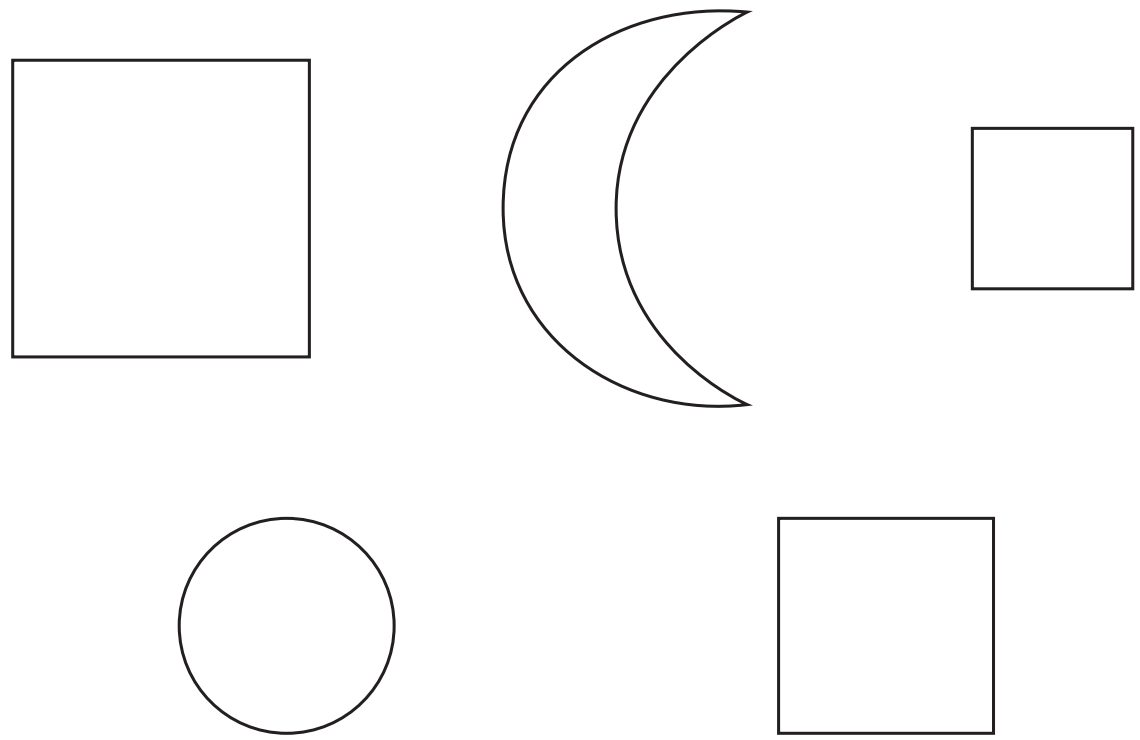

4.

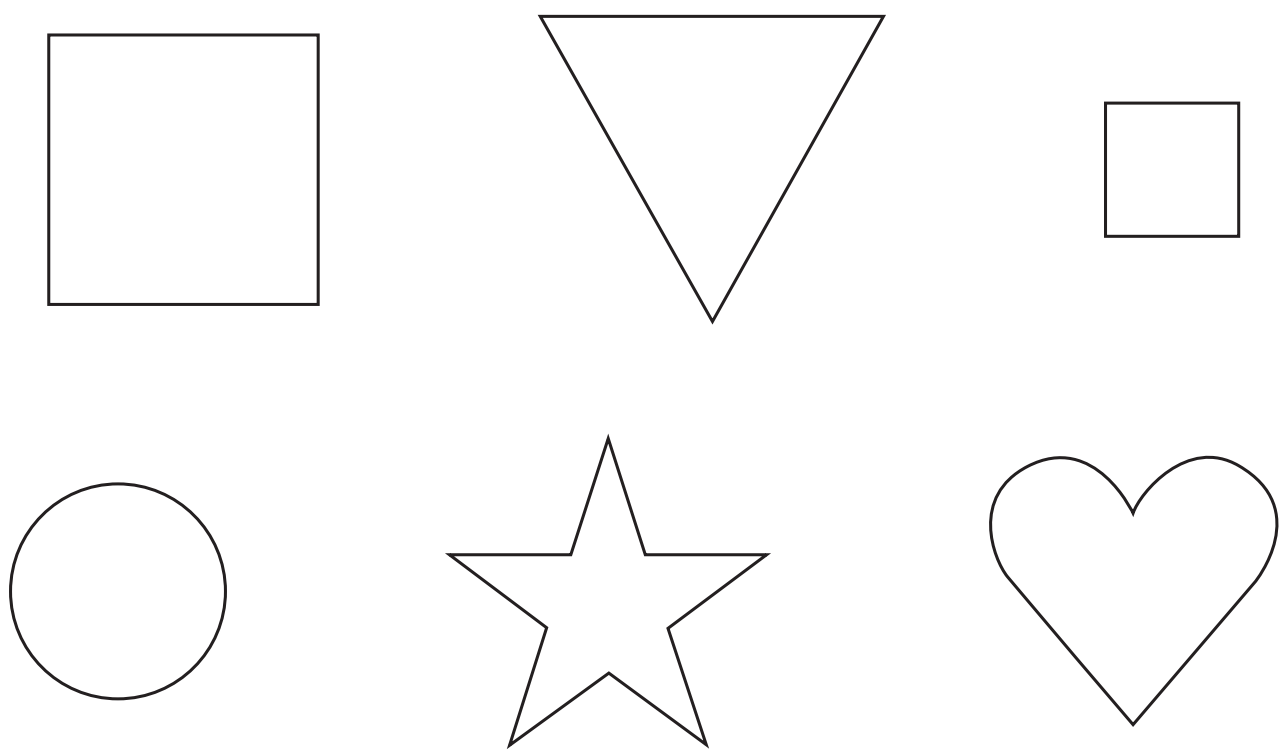

COPYRIGHT © 2017 JUMP MATH: PROHIBIDA LA REPRODUCCIÓN. EDICIÓN EN ESPAÑOL

Nombre _____

☐ Colorea los ☐.

☐ Dibuja una ╳ en las otras figuras.

5.

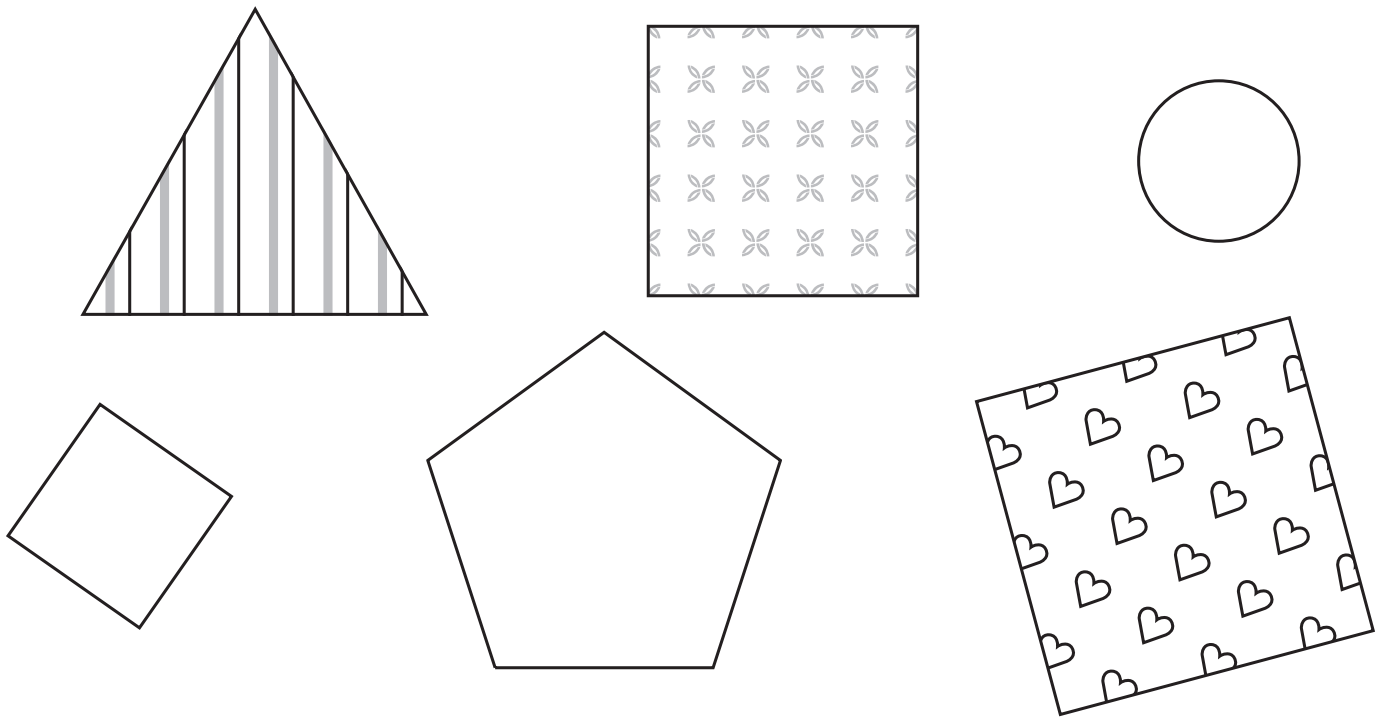

6.

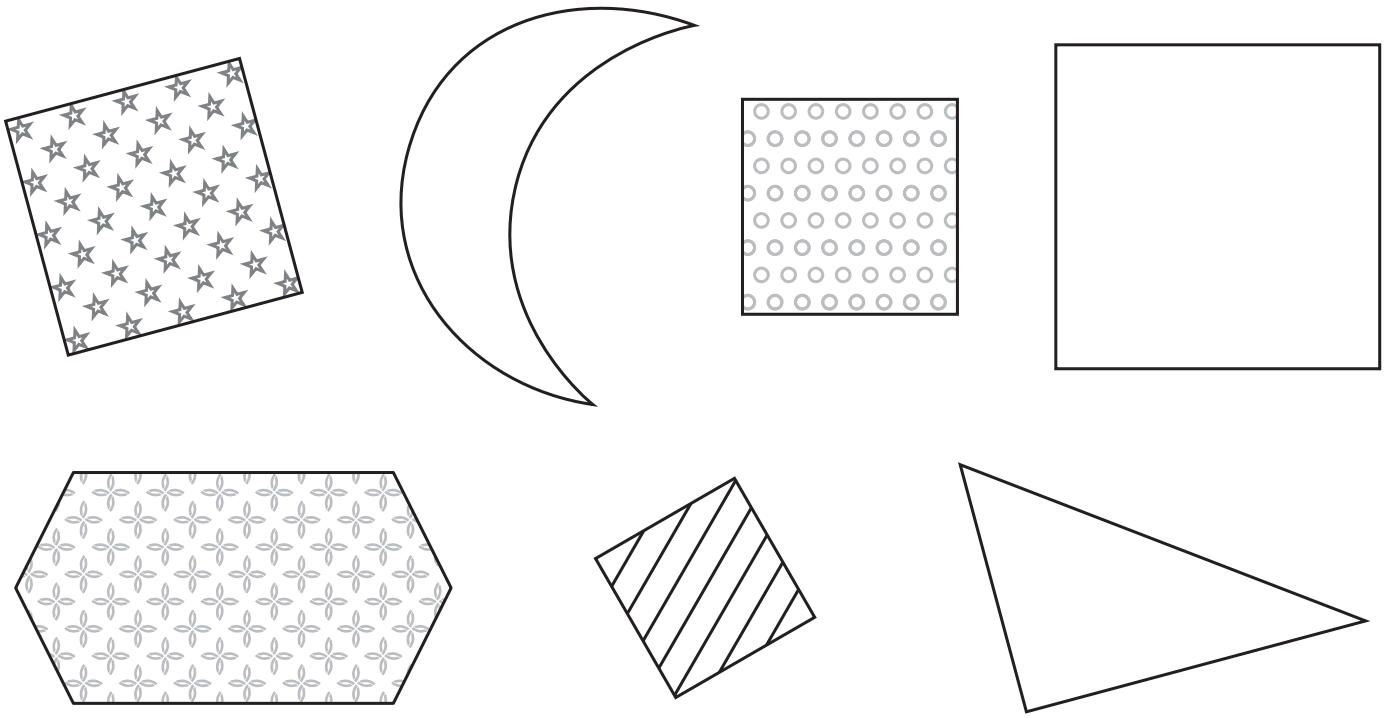

COPYRIGHT © 2017 JUMP MATH: PROHIBIDA LA REPRODUCCIÓN. EDICIÓN EN ESPAÑOL

Cuenta los ▭.

1.

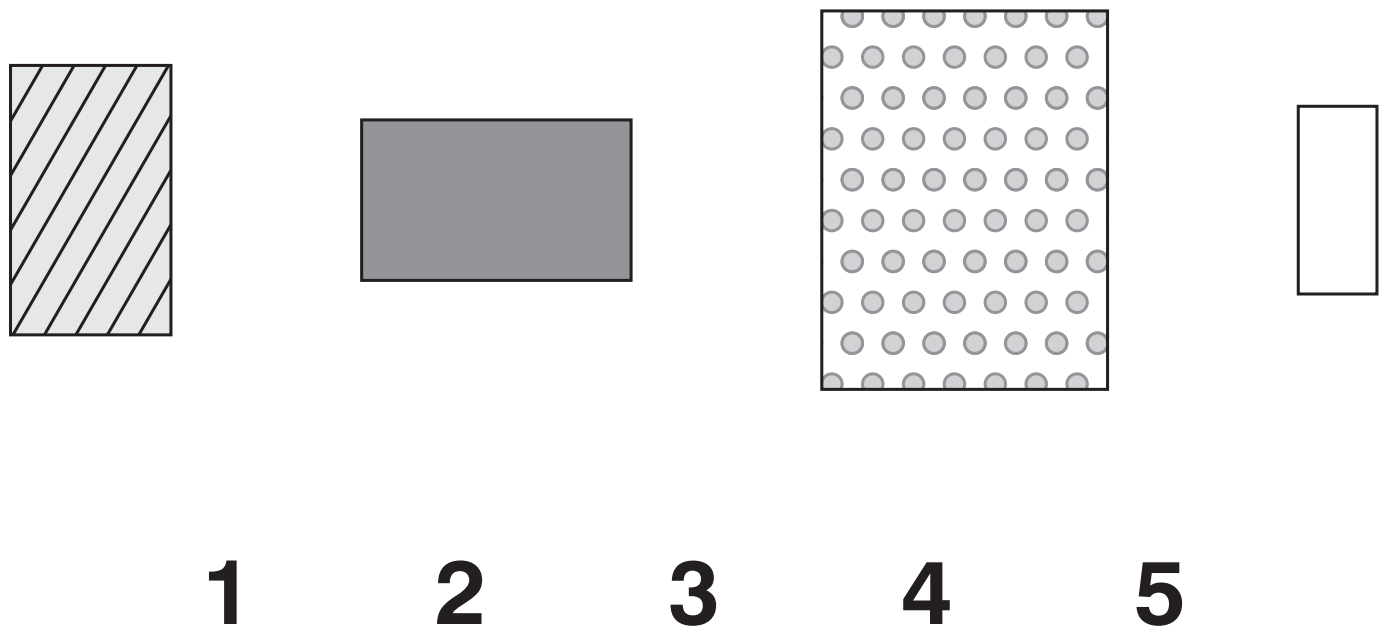

2.

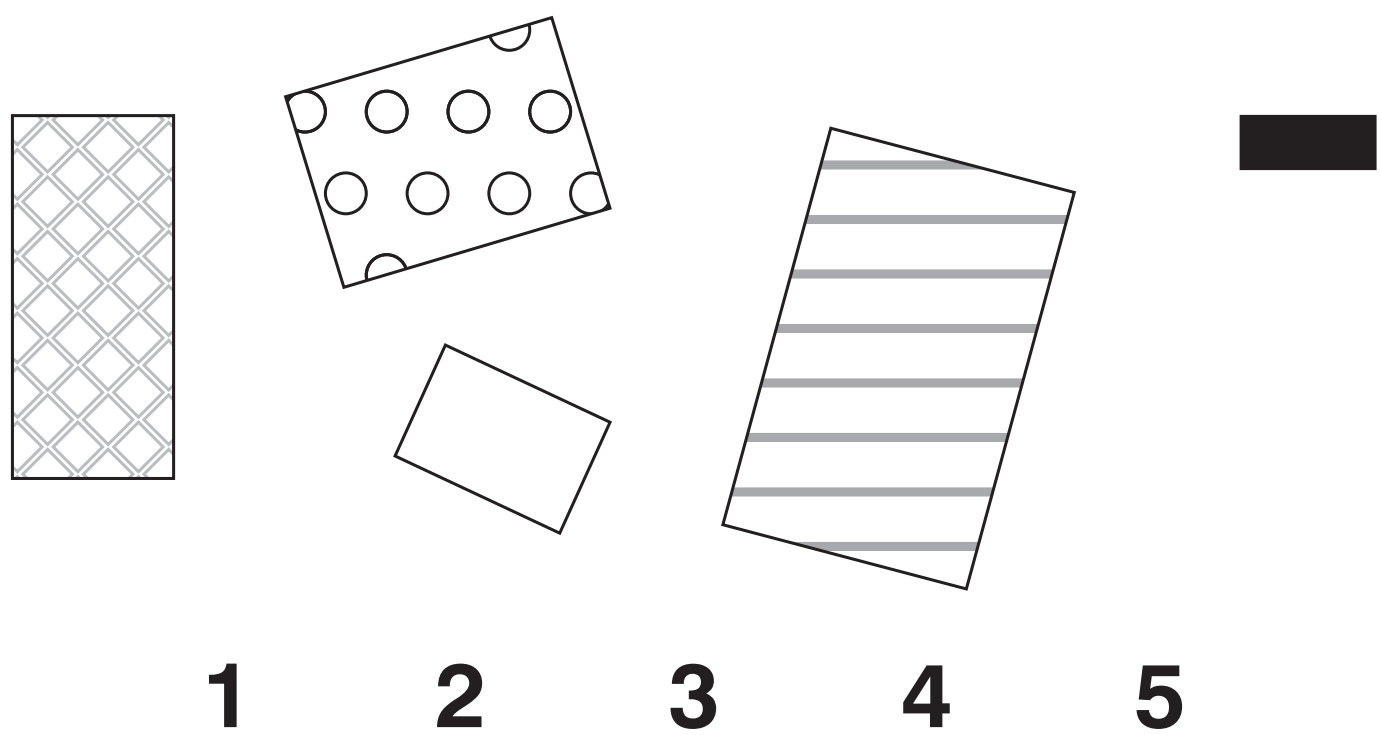

COPYRIGHT © 2017 JUMP MATH: PROHIBIDA LA REPRODUCCIÓN. EDICIÓN EN ESPAÑOL

Nombre _____

☐ Colorea los ▭.

☐ Dibuja una ╳ en las otras figuras.

3.

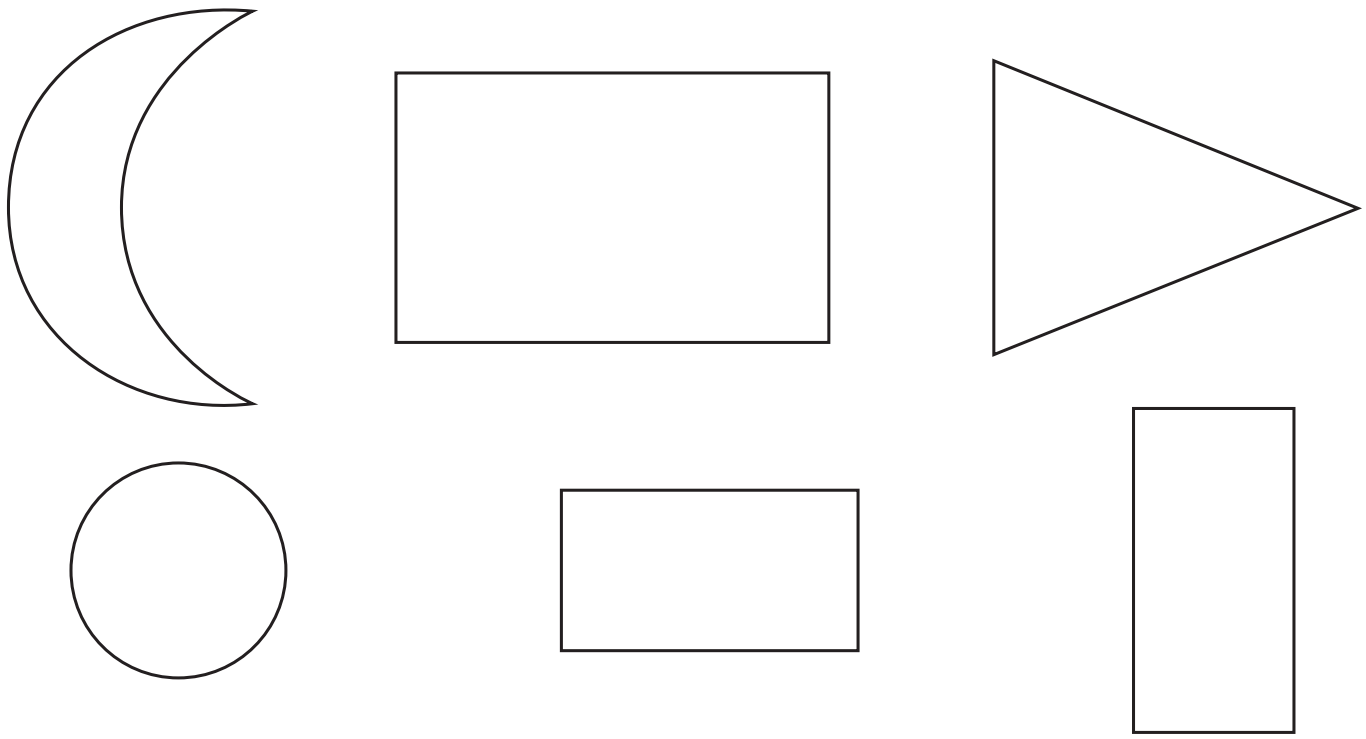

4.

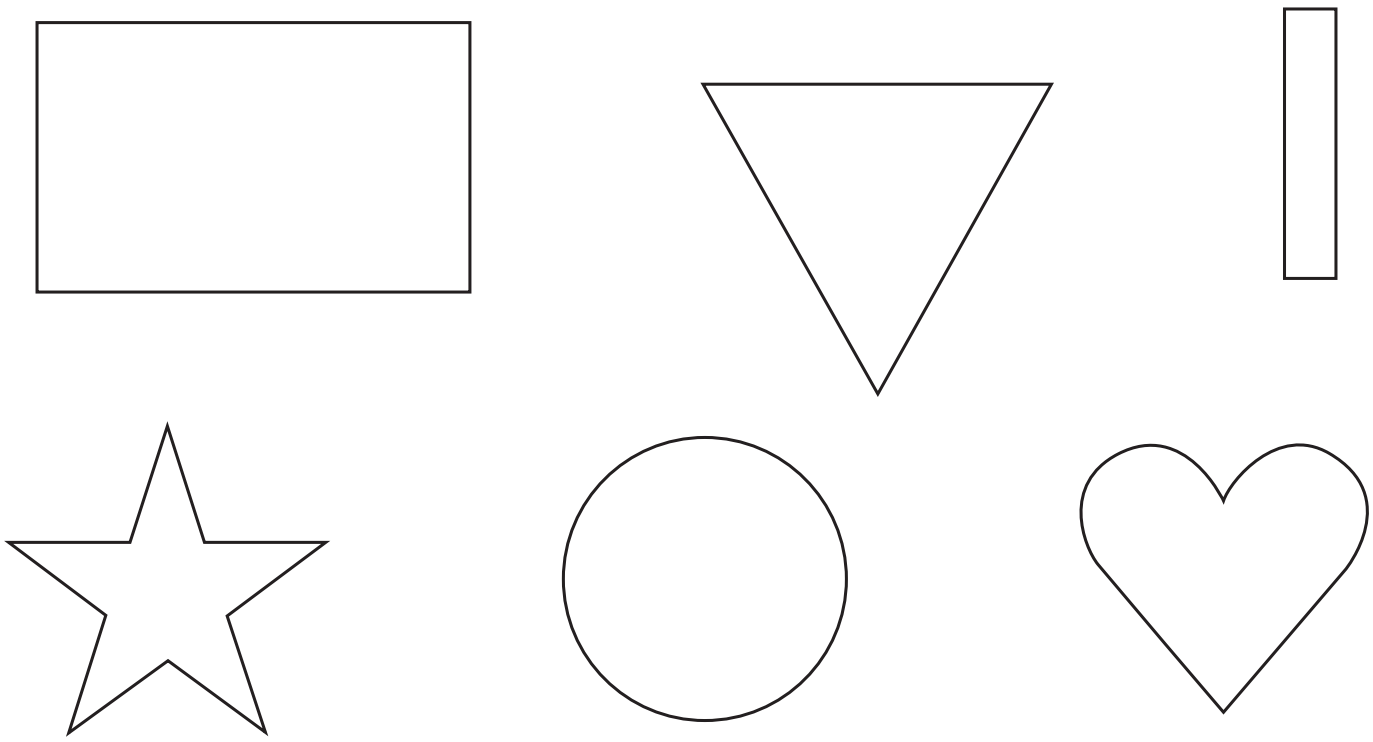

COPYRIGHT © 2017 JUMP MATH: PROHIBIDA LA REPRODUCCIÓN. EDICIÓN EN ESPAÑOL

☐ Colorea los ▭.

☐ Dibuja una ╳ en las otras figuras.

5.

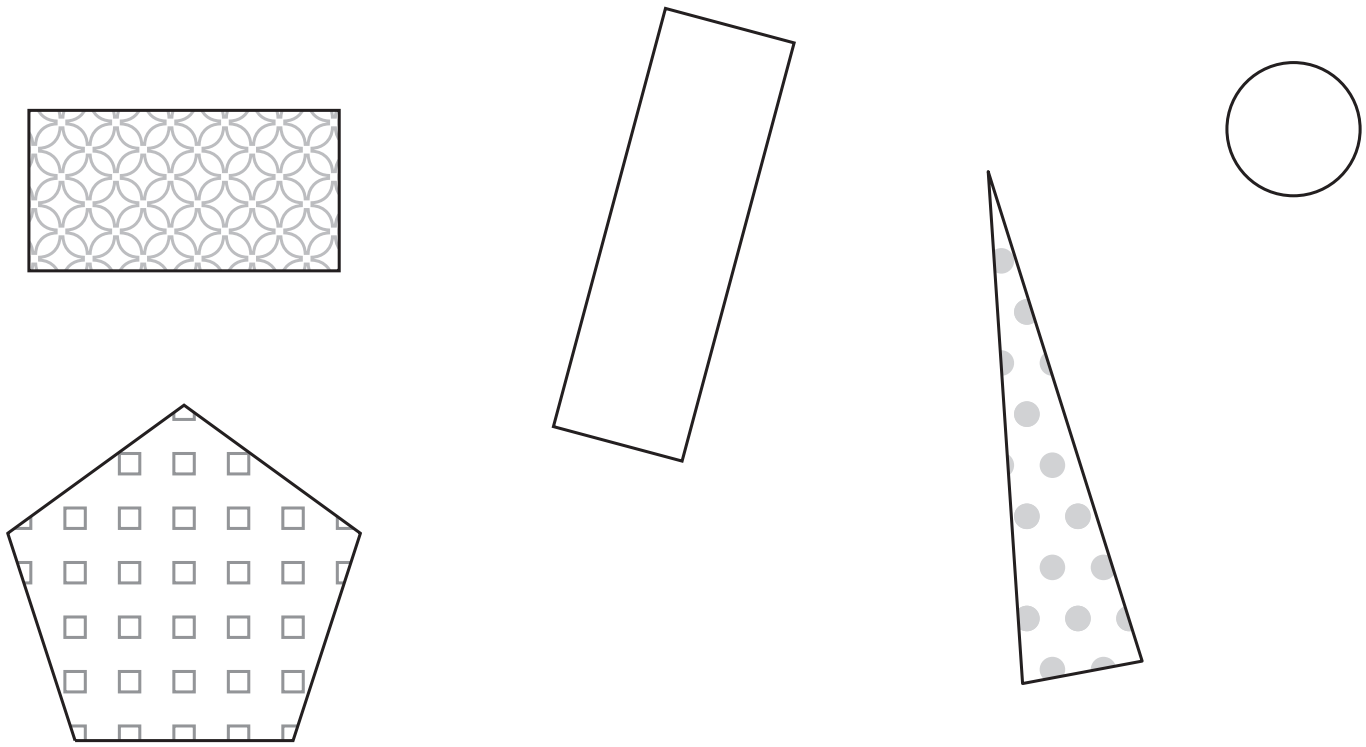

6.

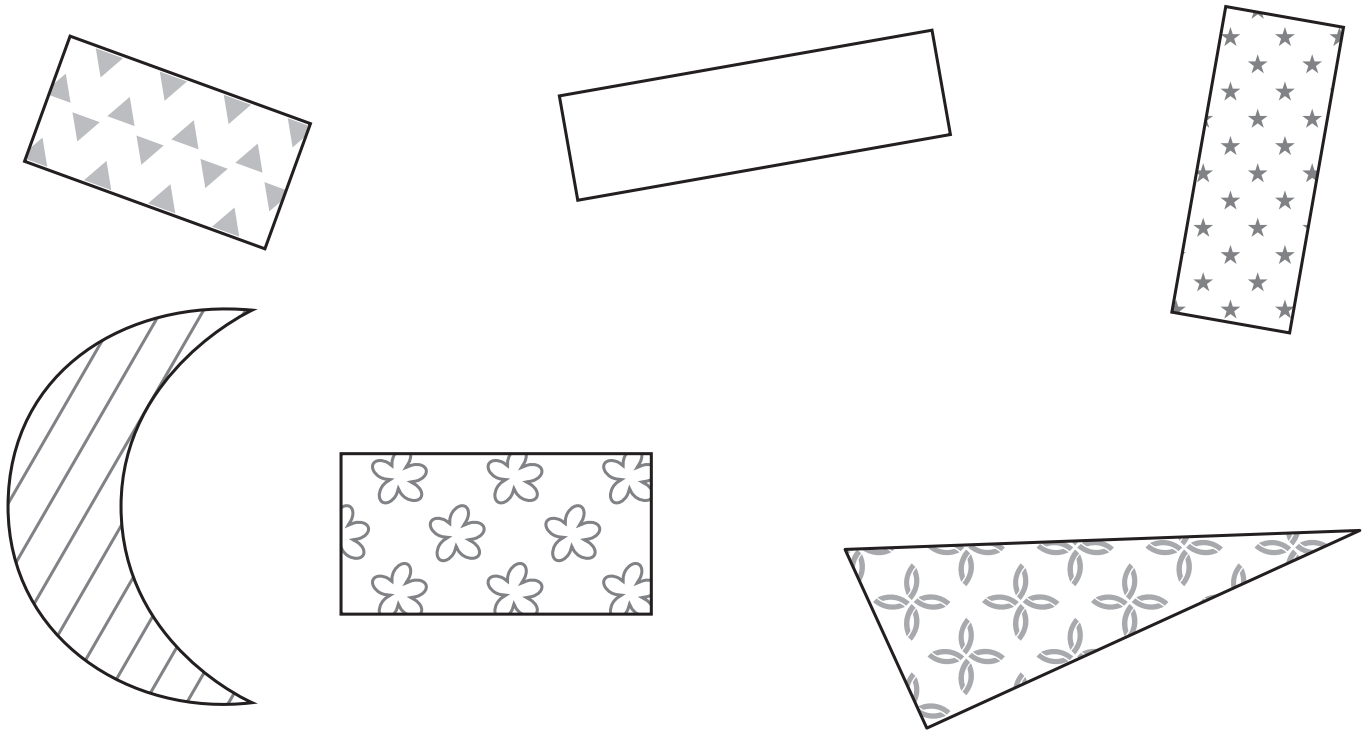

COPYRIGHT © 2017 JUMP MATH: PROHIBIDA LA REPRODUCCIÓN. EDICIÓN EN ESPAÑOL

Nombre _____

GInf-5 Esquinas y lados

☐ Dibuja ● en cada esquina.

1.

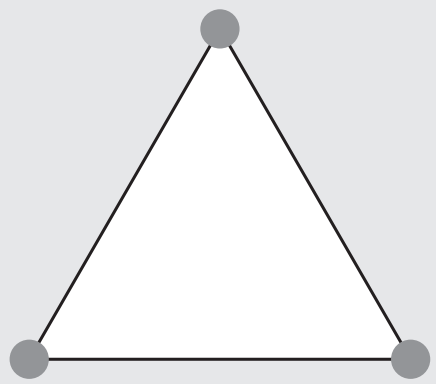

2.

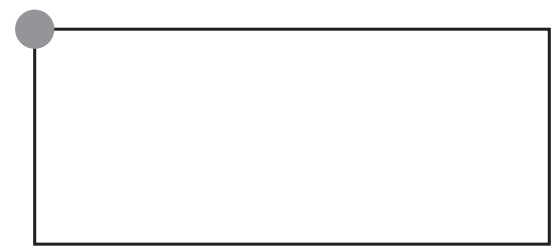

3.

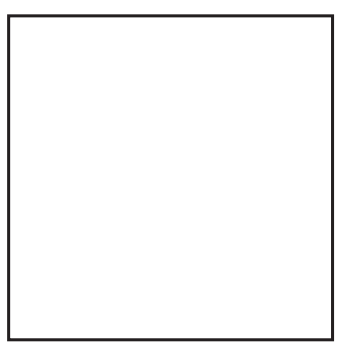

4.

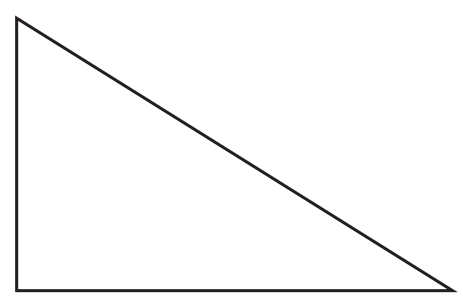

5.

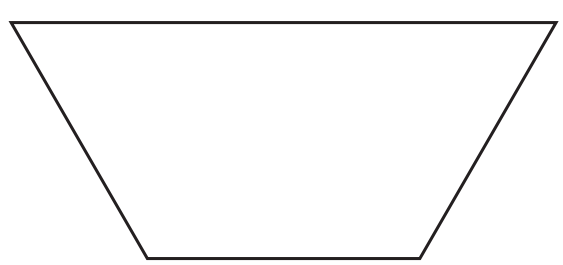

6.

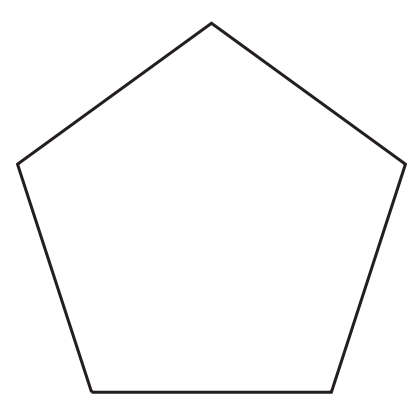

COPYRIGHT © 2017 JUMP MATH: PROHIBIDA LA REPRODUCCIÓN. EDICIÓN EN ESPAÑOL

☐ Colorea los lados.

7.

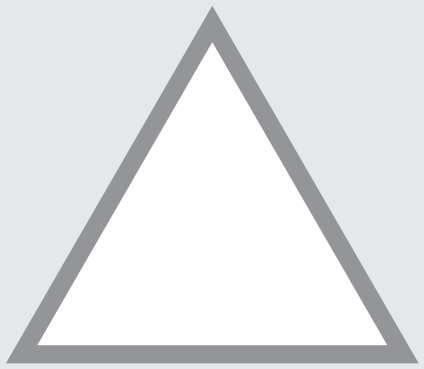

8.

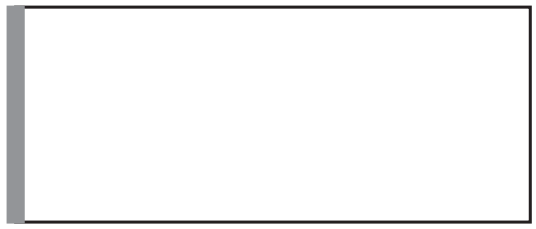

9.

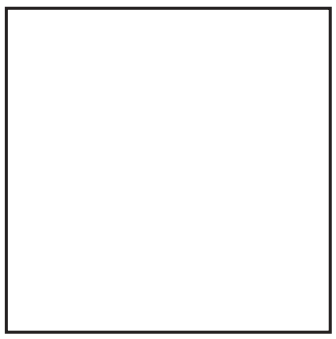

10.

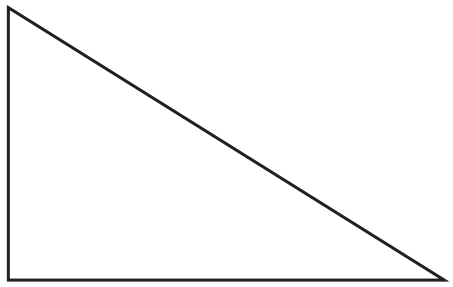

11.

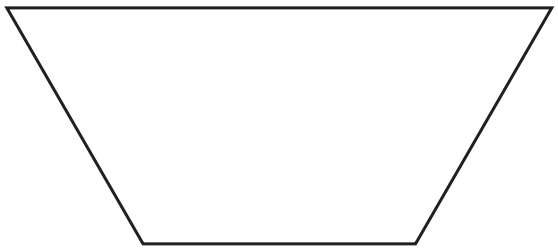

12.

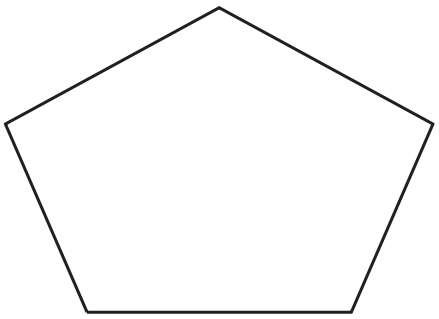

COPYRIGHT © 2017 JUMP MATH: PROHIBIDA LA REPRODUCCIÓN. EDICIÓN EN ESPAÑOL

Nombre _____

GInf-6 Contar esquinas y lados

☐ Dibuja ● en cada esquina.

☐ Cuenta las esquinas.

1.

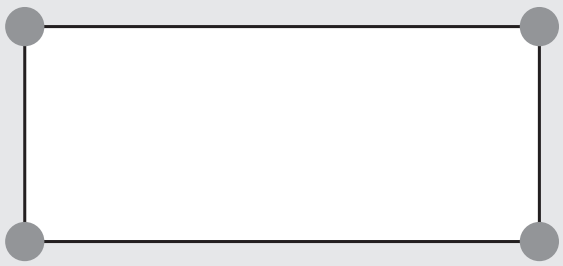

1 2 3 4 5

2.

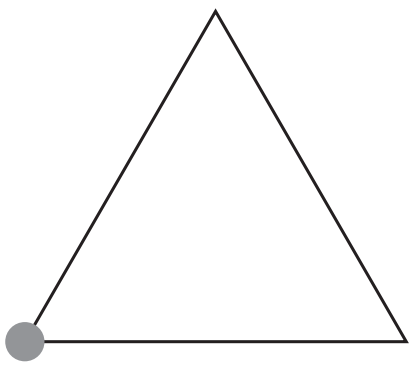

1 2 3 4 5

3.

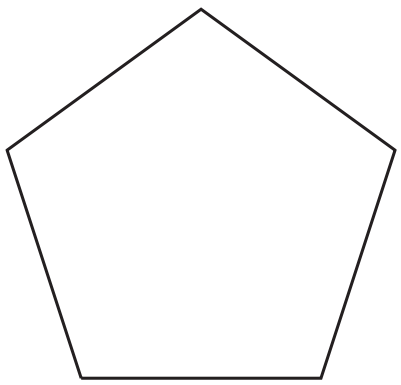

1 2 3 4 5

COPYRIGHT © 2017 JUMP MATH: PROHIBIDA LA REPRODUCCIÓN. EDICIÓN EN ESPAÑOL

☐ Dibuja ● en cada esquina.

☐ Cuenta las esquinas.

4.

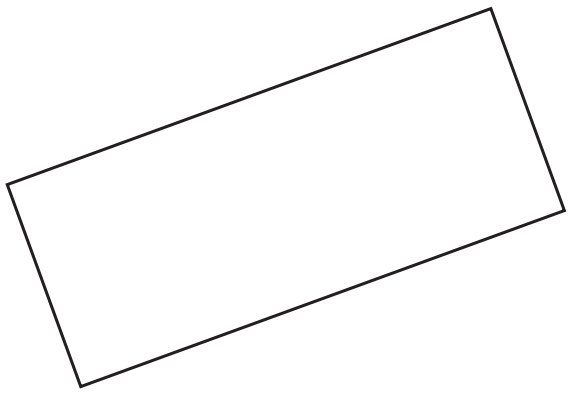

1 2 3 4 5

5.

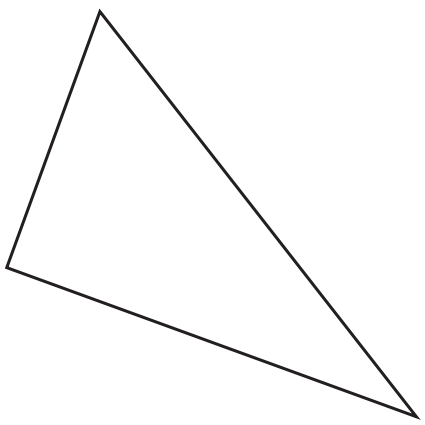

1 2 3 4 5

6.

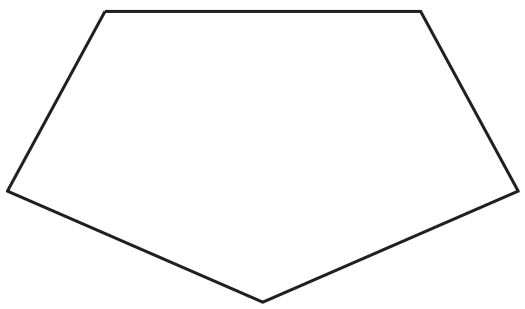

1 2 3 4 5

COPYRIGHT © 2017 JUMP MATH: PROHIBIDA LA REPRODUCCIÓN. EDICIÓN EN ESPAÑOL

Nombre _____

☐ Colorea los lados.

☐ Cuenta los lados.

7.

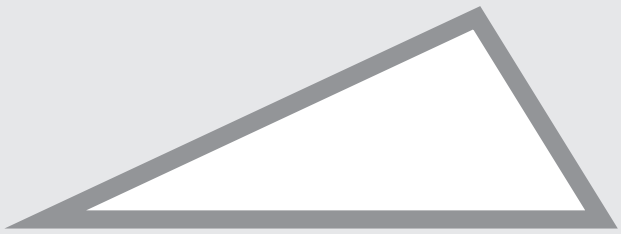

1 2 3 4 5

8.

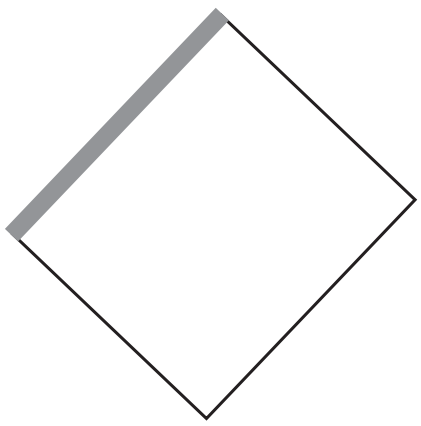

1 2 3 4 5

9.

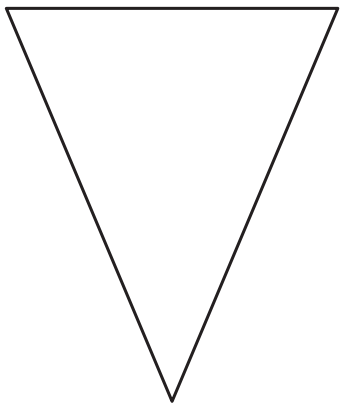

1 2 3 4 5

COPYRIGHT © 2017 JUMP MATH: PROHIBIDA LA REPRODUCCIÓN. EDICIÓN EN ESPAÑOL

☐ Colorea los lados.

☐ Cuenta los lados.

10.

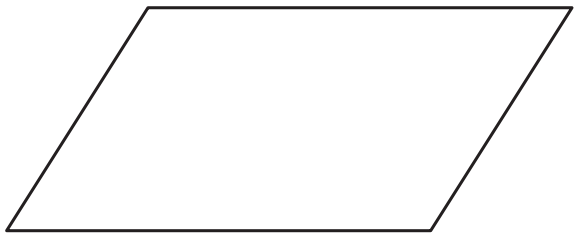

1 2 3 4 5

11.

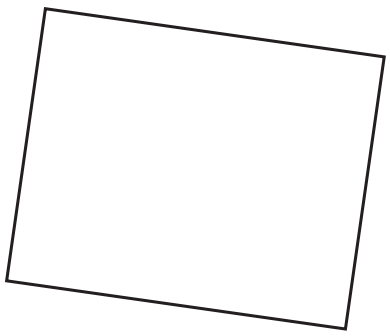

1 2 3 4 5

12.

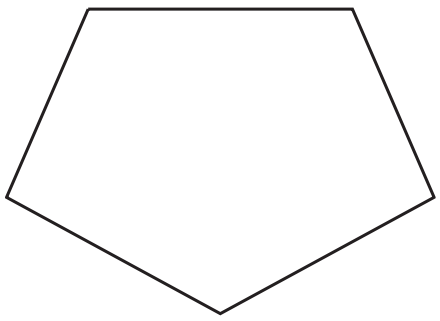

1 2 3 4 5

COPYRIGHT © 2017 JUMP MATH: PROHIBIDA LA REPRODUCCIÓN. EDICIÓN EN ESPAÑOL

Nombre _____

GInf-7 Más cuadrados y rectángulos

Cuenta los □.

1.

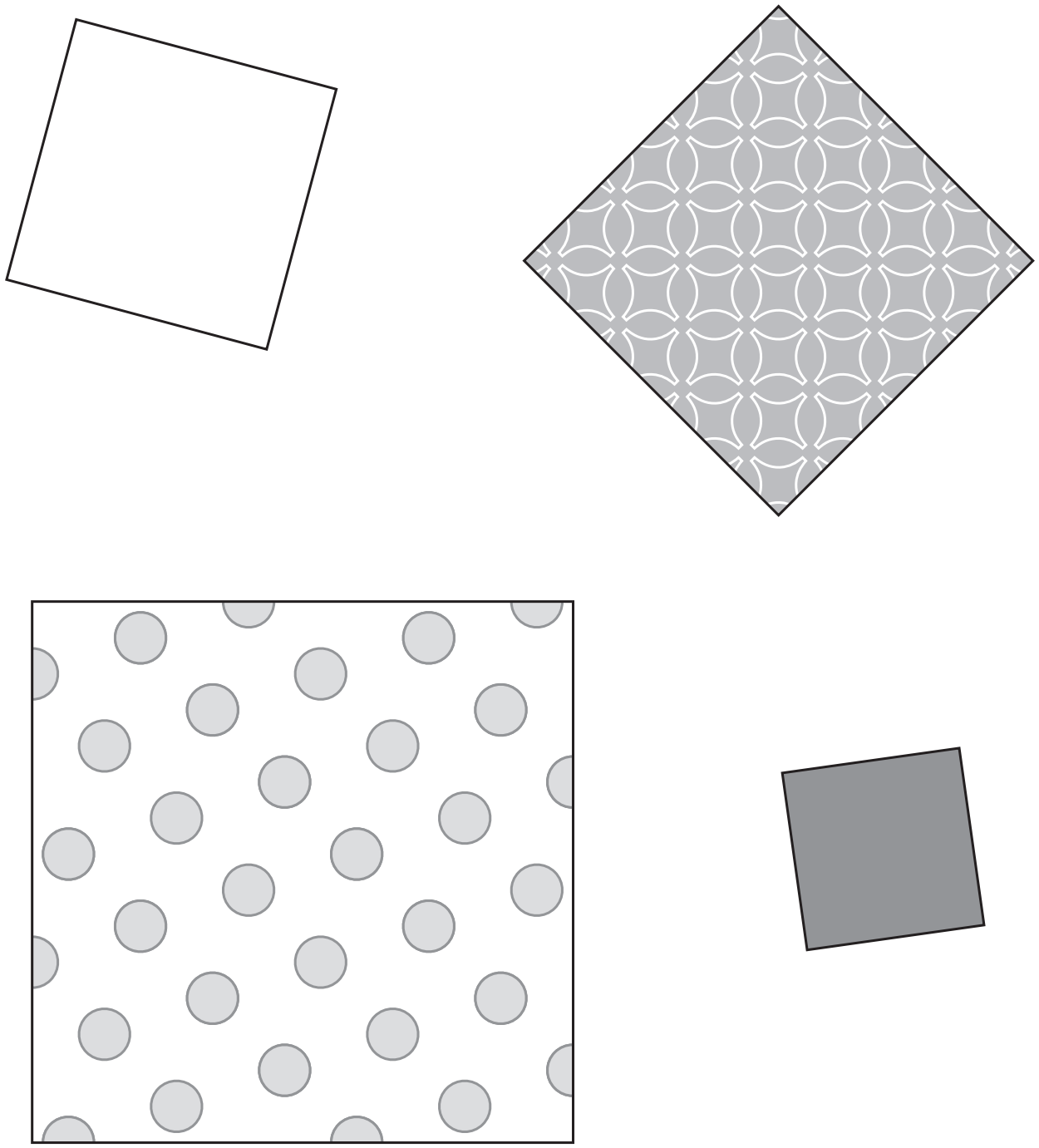

1 2 3 4 5

COPYRIGHT © 2017 JUMP MATH: PROHIBIDA LA REPRODUCCIÓN. EDICIÓN EN ESPAÑOL

☐ Colorea los □.

☐ Dibuja ╳ en las otras figuras.

2.

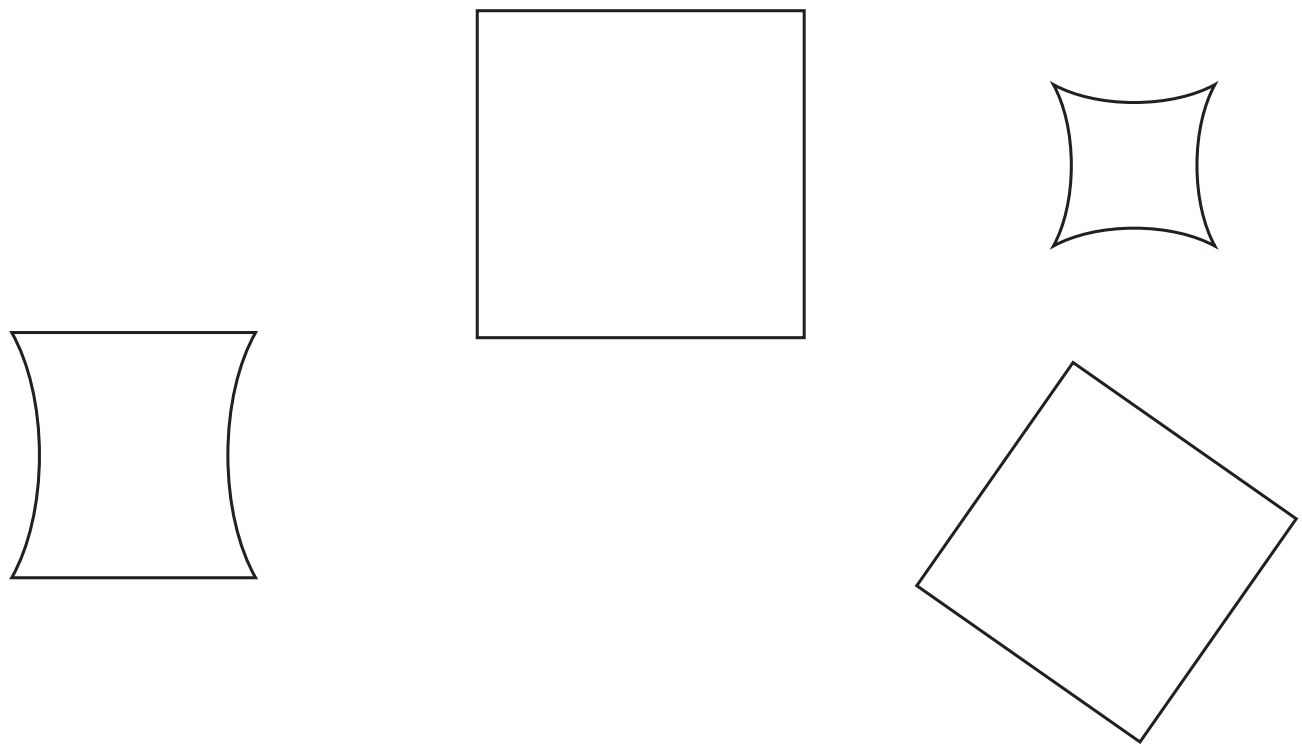

3.

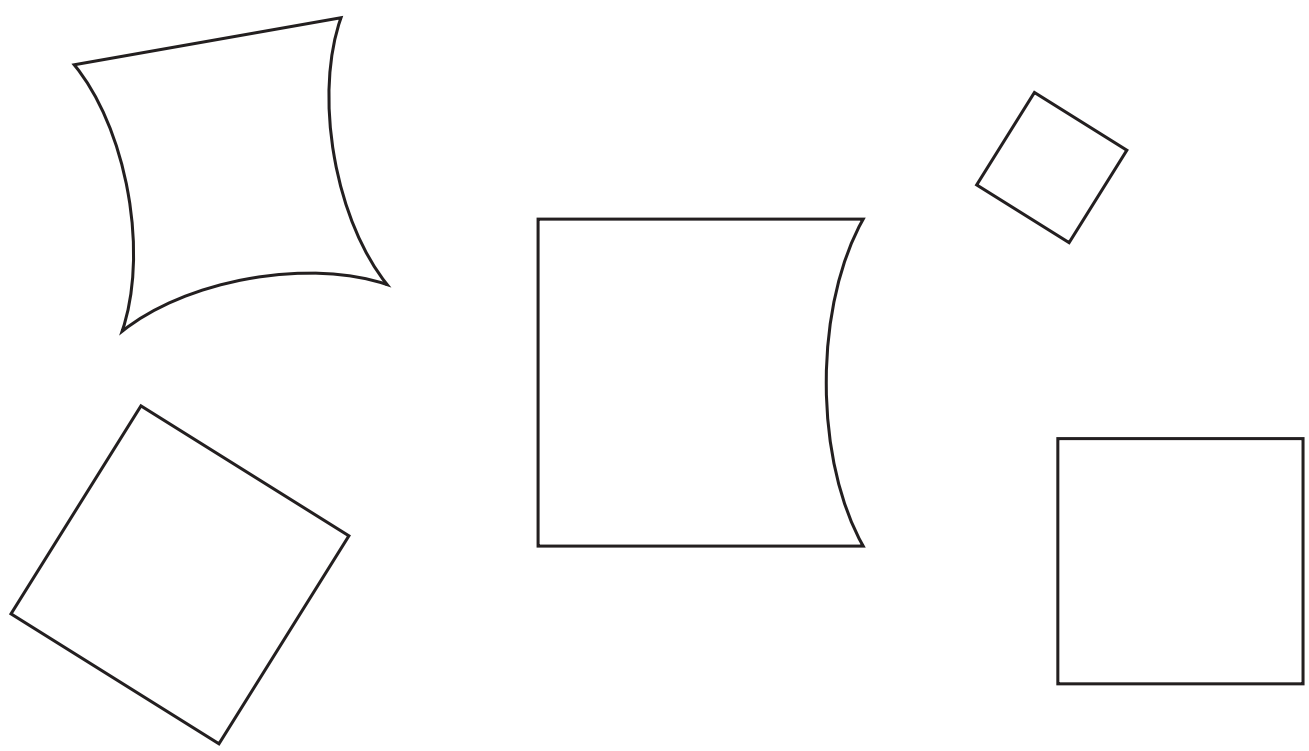

COPYRIGHT © 2017 JUMP MATH: PROHIBIDA LA REPRODUCCIÓN. EDICIÓN EN ESPAÑOL

Nombre _____

Cuenta los ▭ .

4.

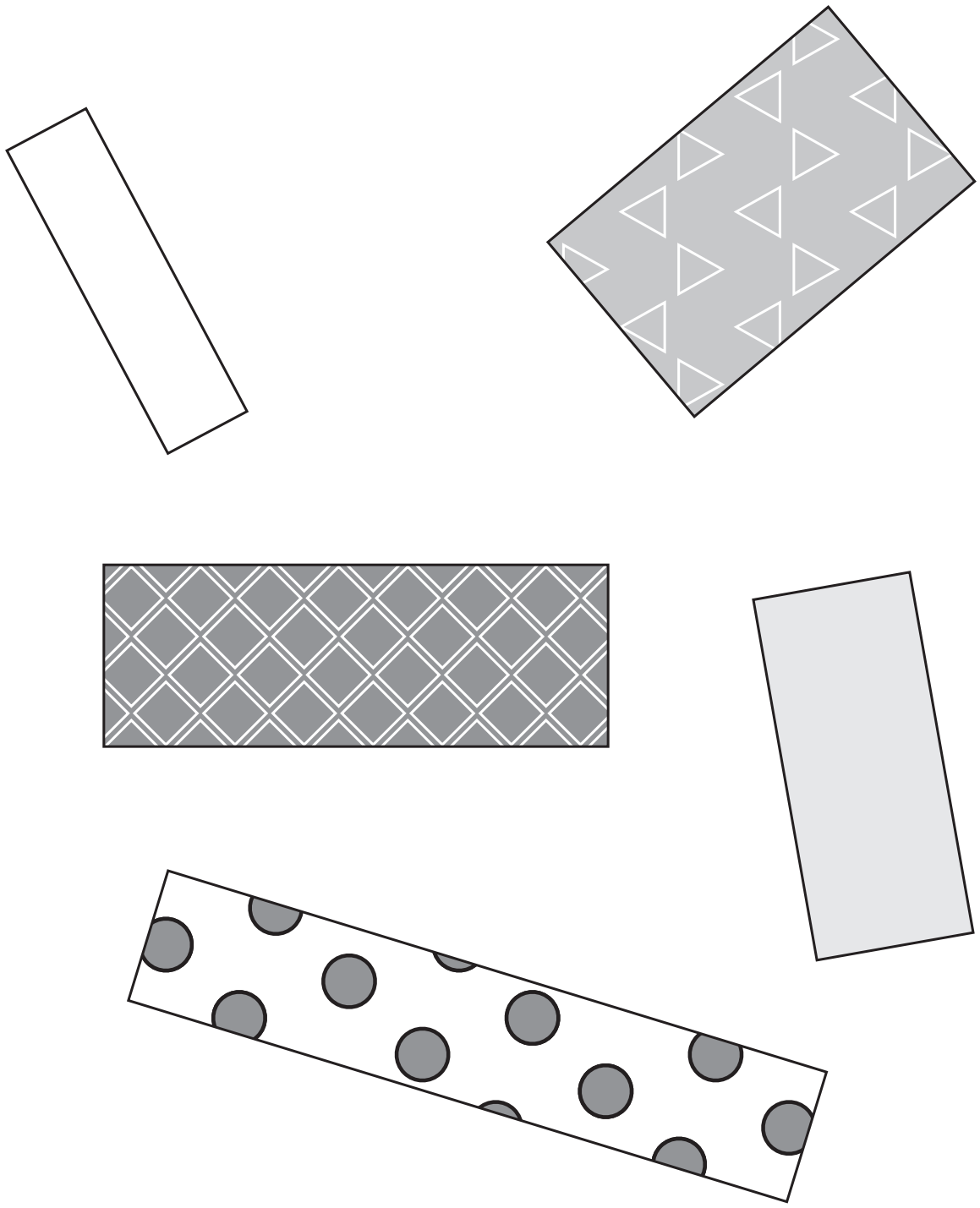

1 2 3 4 5

COPYRIGHT © 2017 JUMP MATH: PROHIBIDA LA REPRODUCCIÓN. EDICIÓN EN ESPAÑOL

☐ Colorea los ▭.

☐ Dibuja ╳ en las otras figuras.

5.

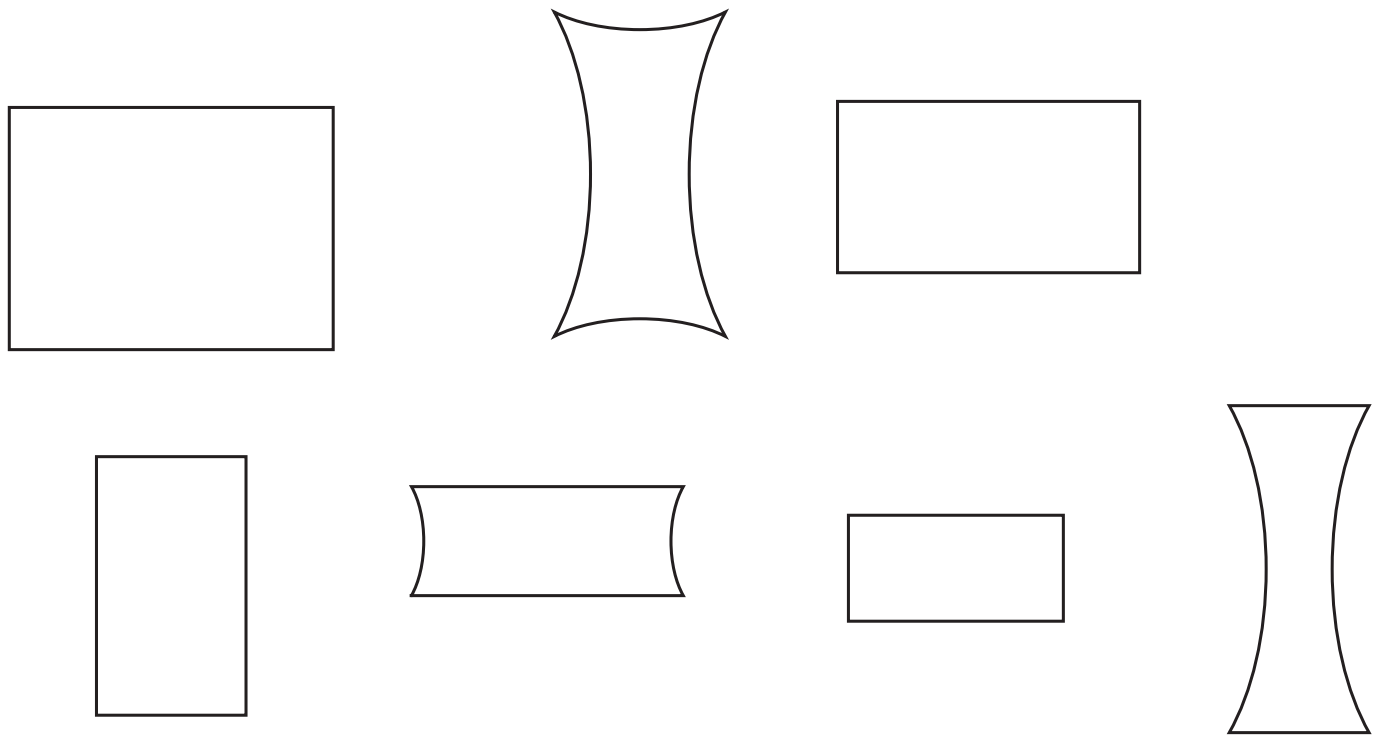

6.

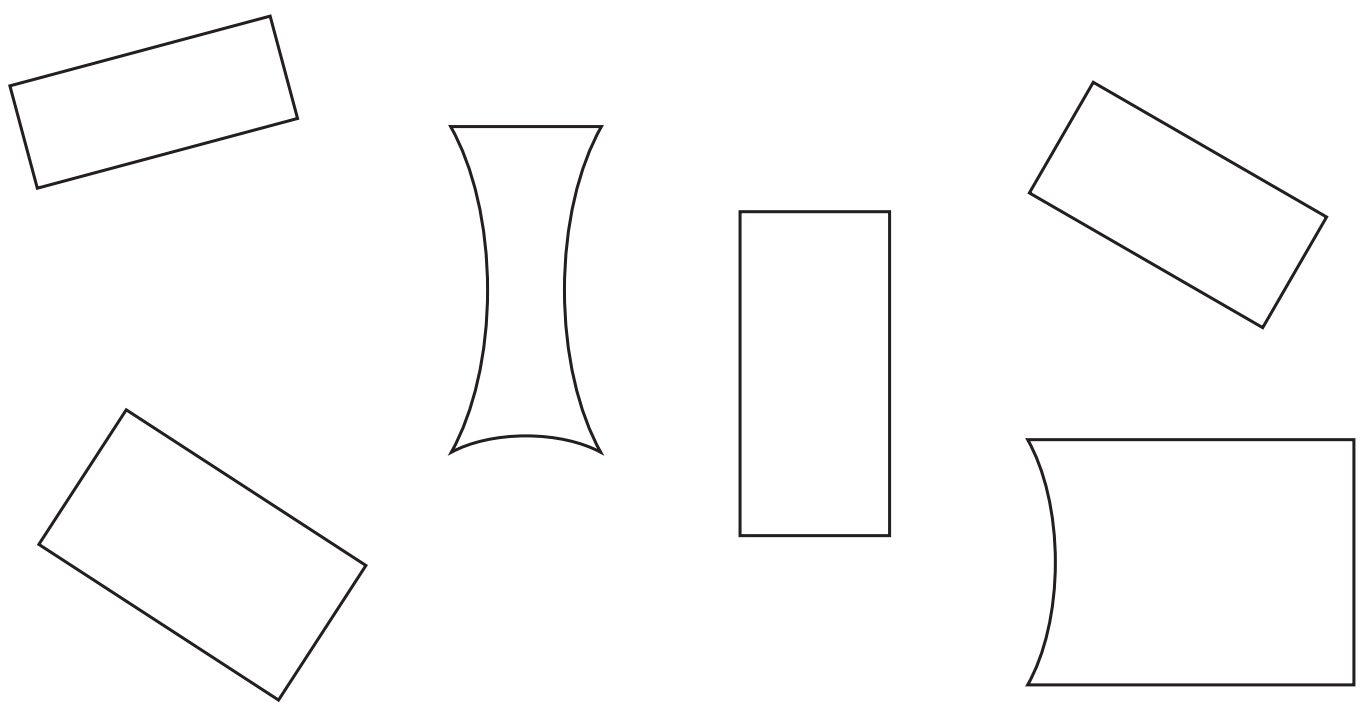

COPYRIGHT © 2017 JUMP MATH: PROHIBIDA LA REPRODUCCIÓN. EDICIÓN EN ESPAÑOL

Nombre _____

GInf-8 Triángulos

☐ Cuenta los △.

1.

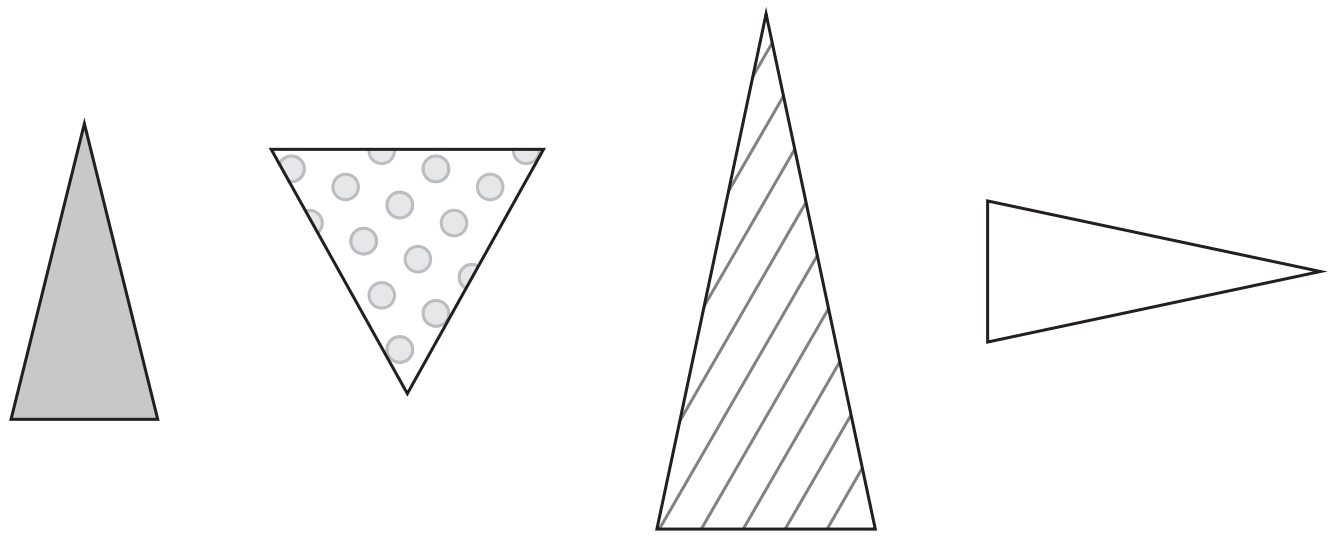

1 2 3 4 5

2.

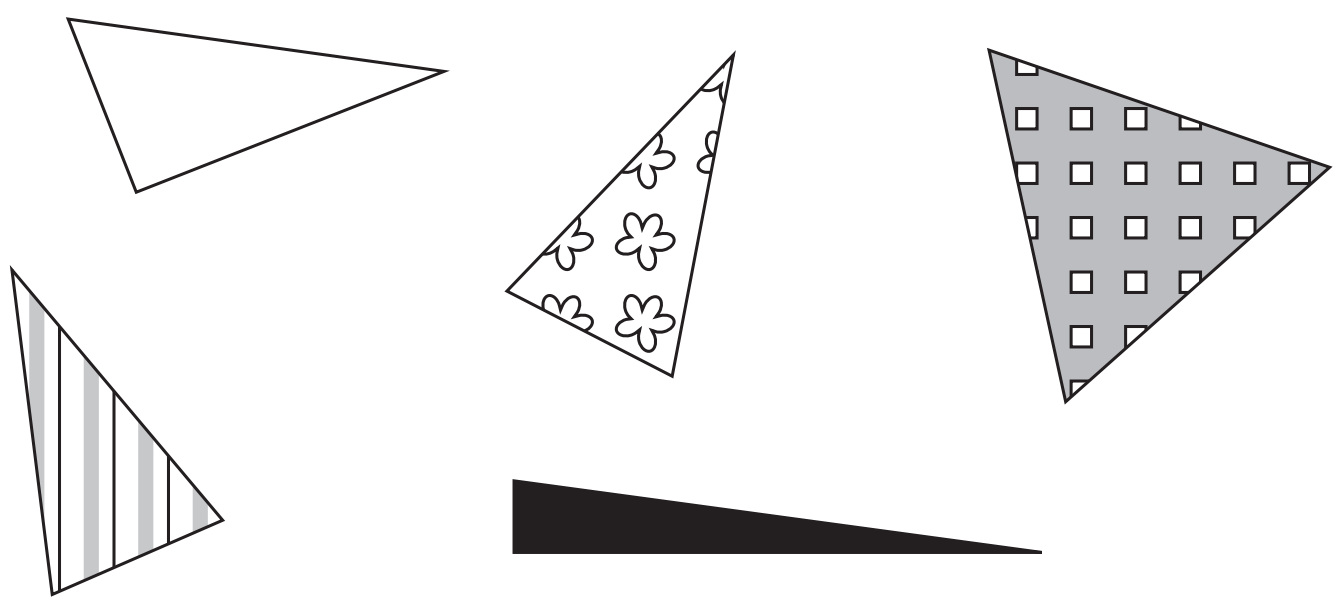

1 2 3 4 5

COPYRIGHT © 2017 JUMP MATH: PROHIBIDA LA REPRODUCCIÓN. EDICIÓN EN ESPAÑOL

☐ Colorea los △.

☐ Dibuja ╳ en las otras figuras.

3.

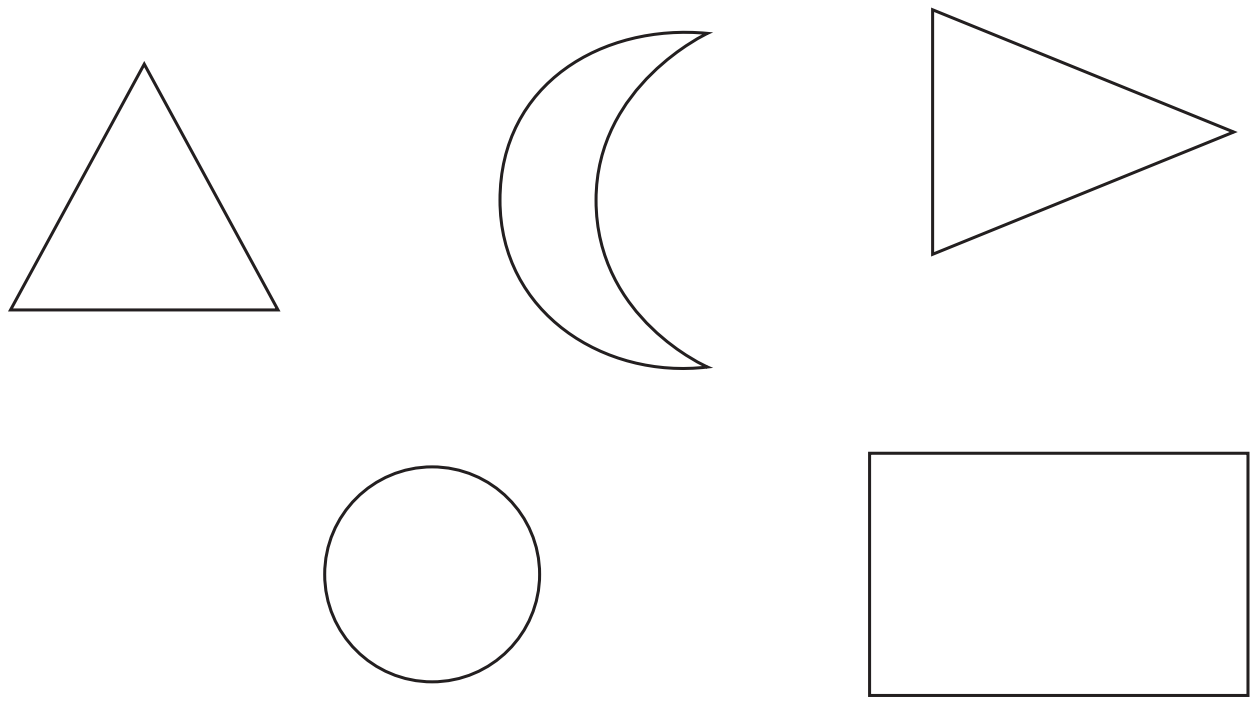

4.

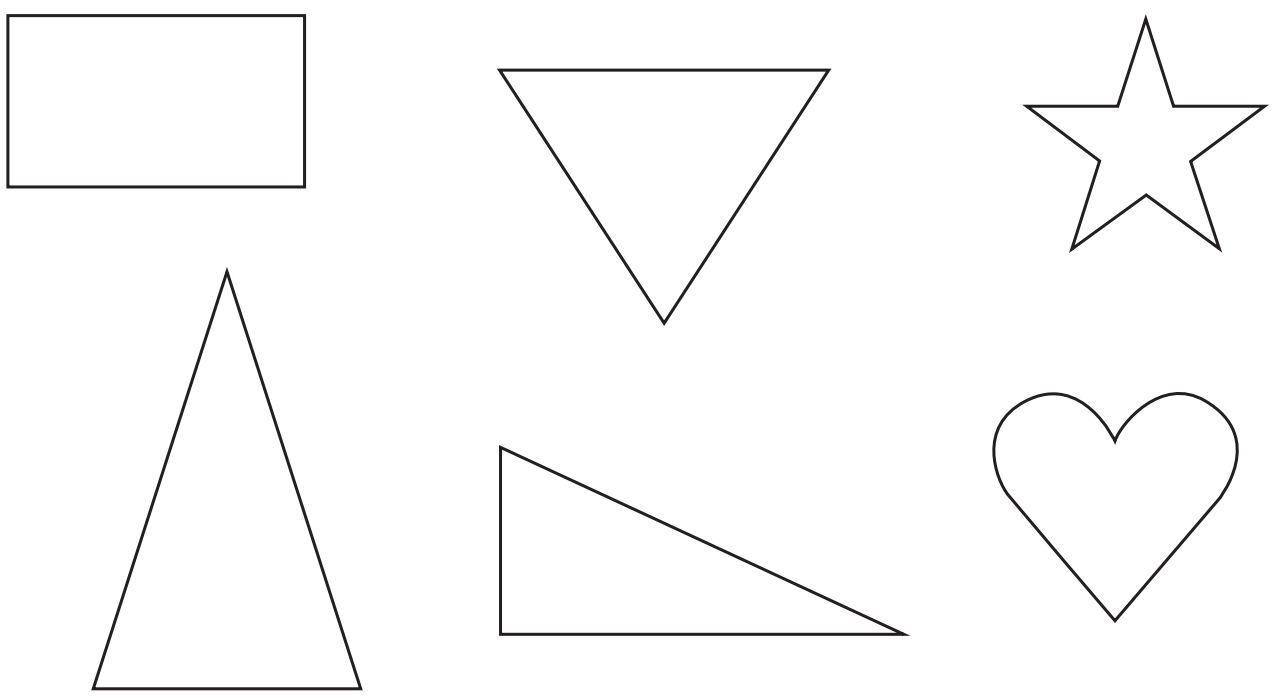

COPYRIGHT © 2017 JUMP MATH: PROHIBIDA LA REPRODUCCIÓN. EDICIÓN EN ESPAÑOL

Nombre _____

☐ Colorea los △.

☐ Dibuja ╳ en las otras figuras.

5.

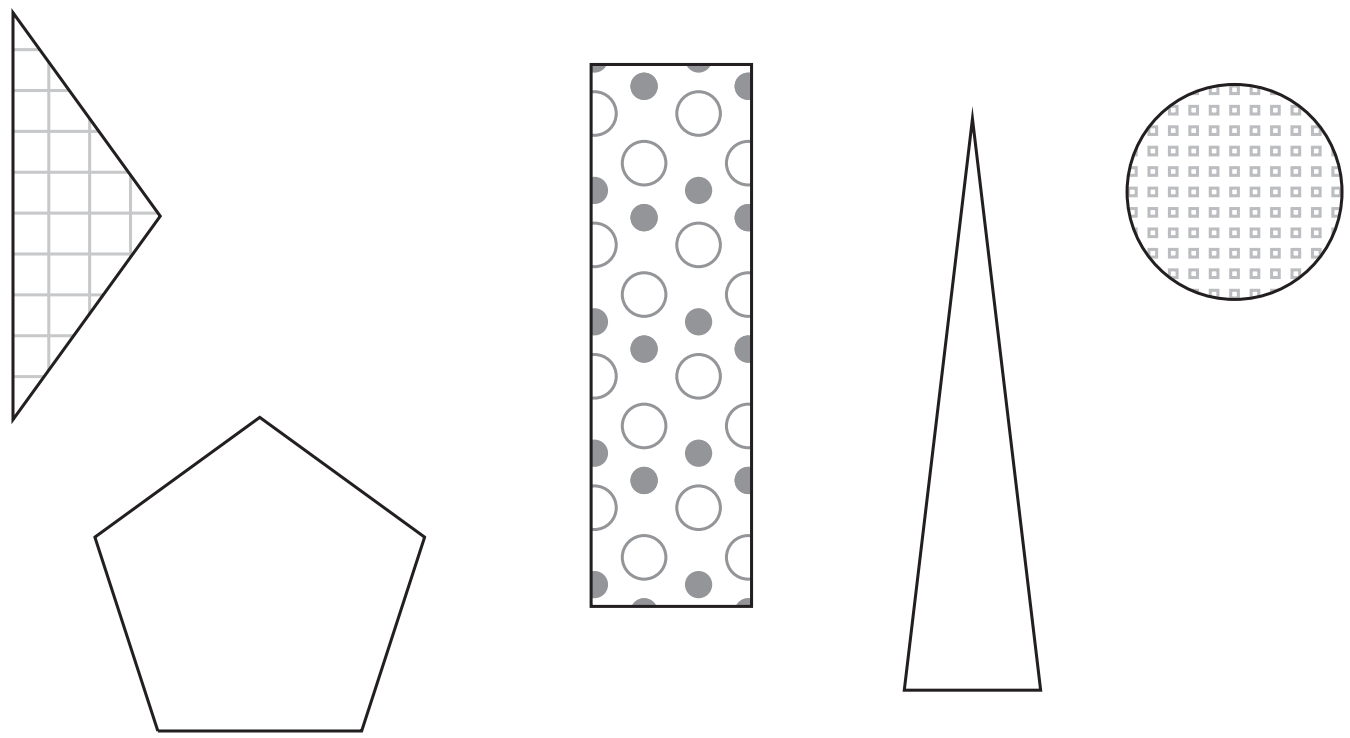

6.

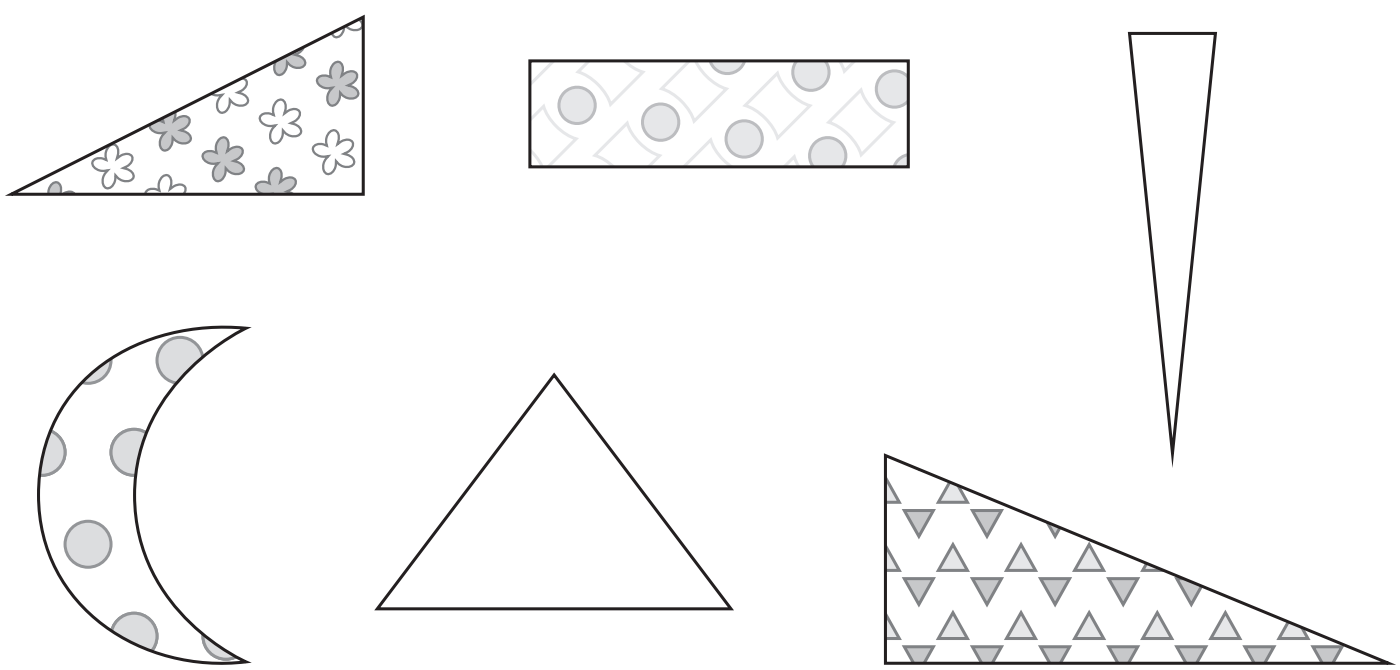

COPYRIGHT © 2017 JUMP MATH: PROHIBIDA LA REPRODUCCIÓN. EDICIÓN EN ESPAÑOL

GInf-9 Describir y comparar figuras

☐ Rodea las figuras que tienen la **misma** forma.

1.

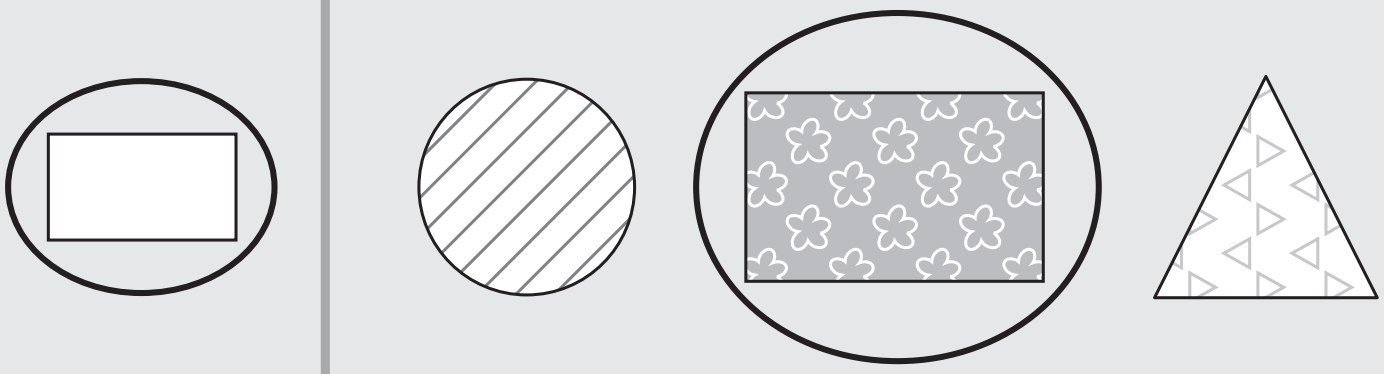

2.

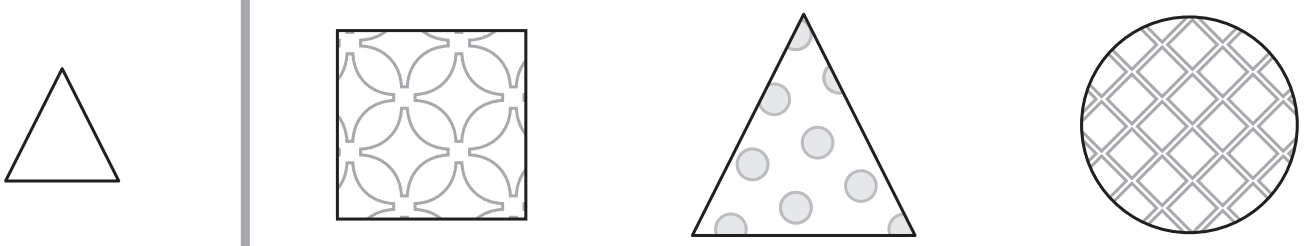

3.

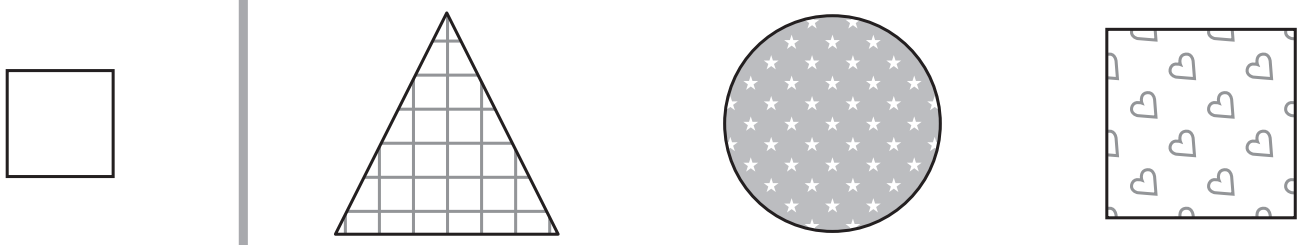

COPYRIGHT © 2017 JUMP MATH: PROHIBIDA LA REPRODUCCIÓN. EDICIÓN EN ESPAÑOL

Nombre _____

Rodea las figuras que tienen la **misma** forma.

4.

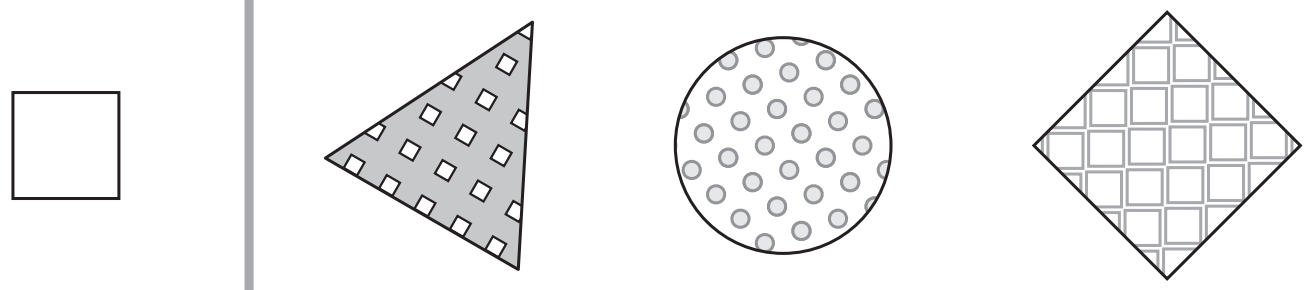

5.

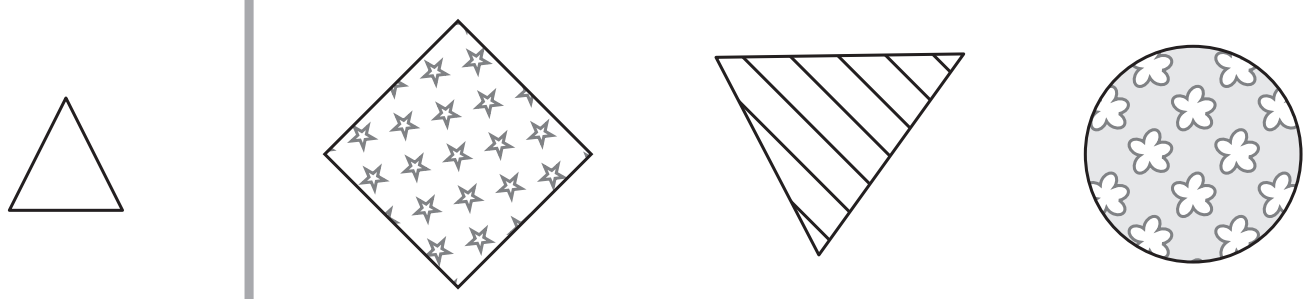

6.

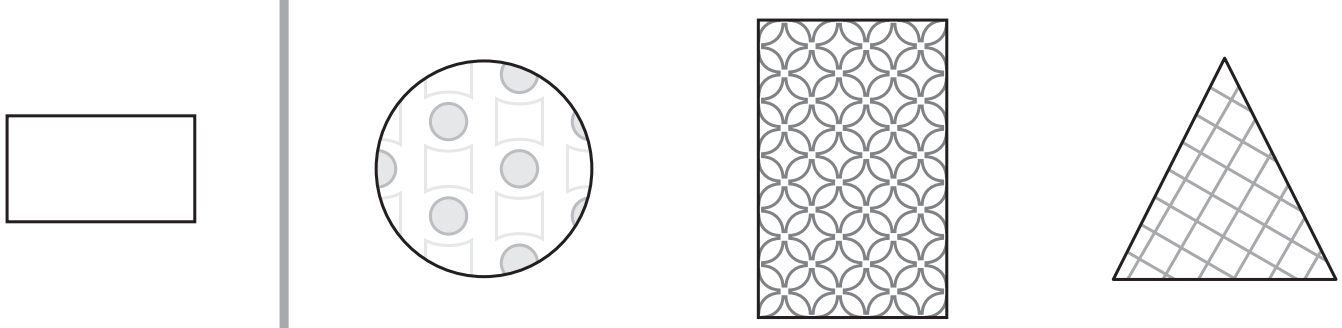

COPYRIGHT © 2017 JUMP MATH: PROHIBIDA LA REPRODUCCIÓN. EDICIÓN EN ESPAÑOL

GInf-10 Figuras abiertas y figuras cerradas

☐ Colorea las **figuras cerradas**.

☐ Dibuja una ╳ en las **figuras abiertas**.

1.

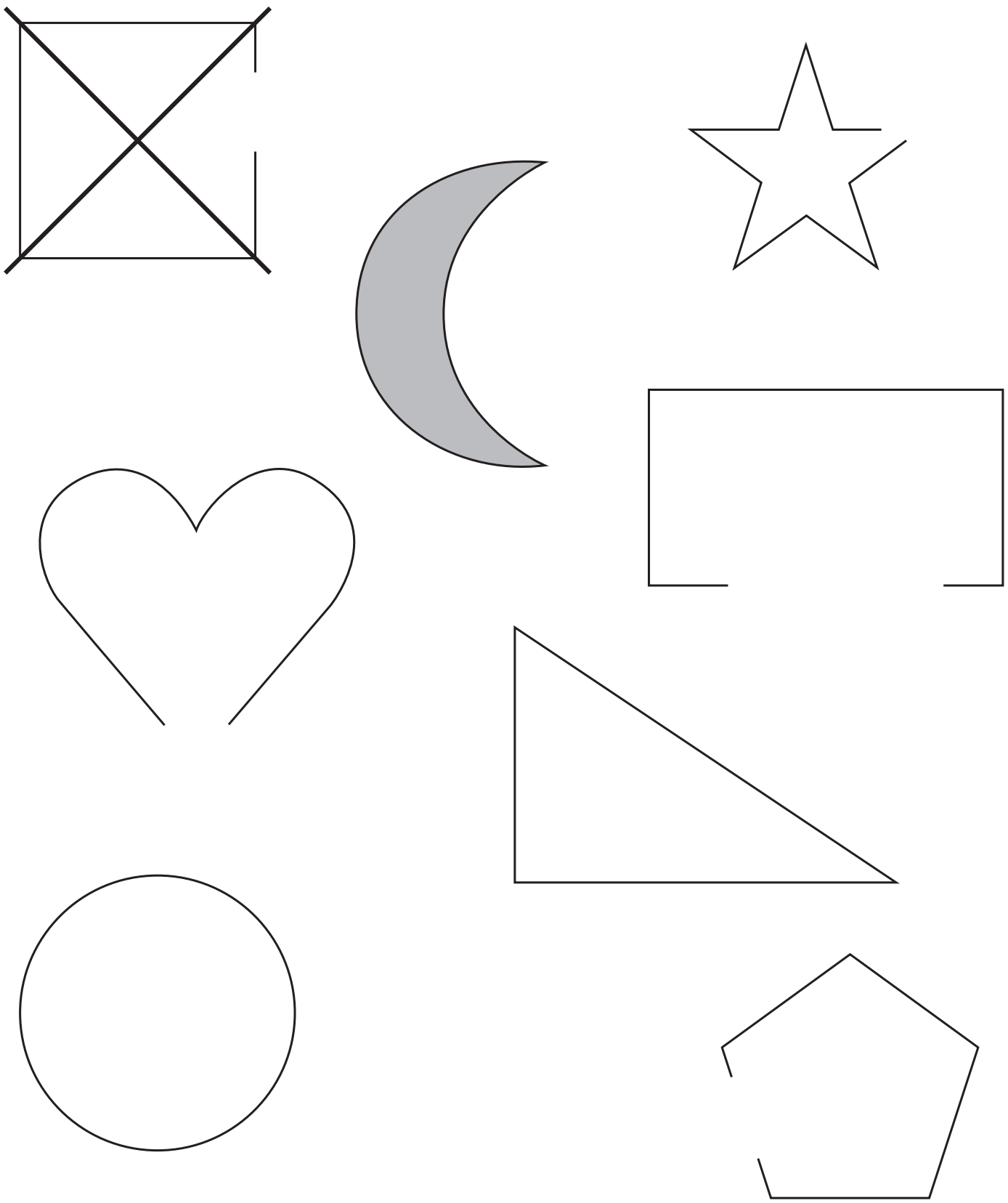

COPYRIGHT © 2017 JUMP MATH: PROHIBIDA LA REPRODUCCIÓN. EDICIÓN EN ESPAÑOL

Nombre _____

☐ Colorea las **figuras cerradas**.

☐ Dibuja una ╳ en las **figuras abiertas**.

2.

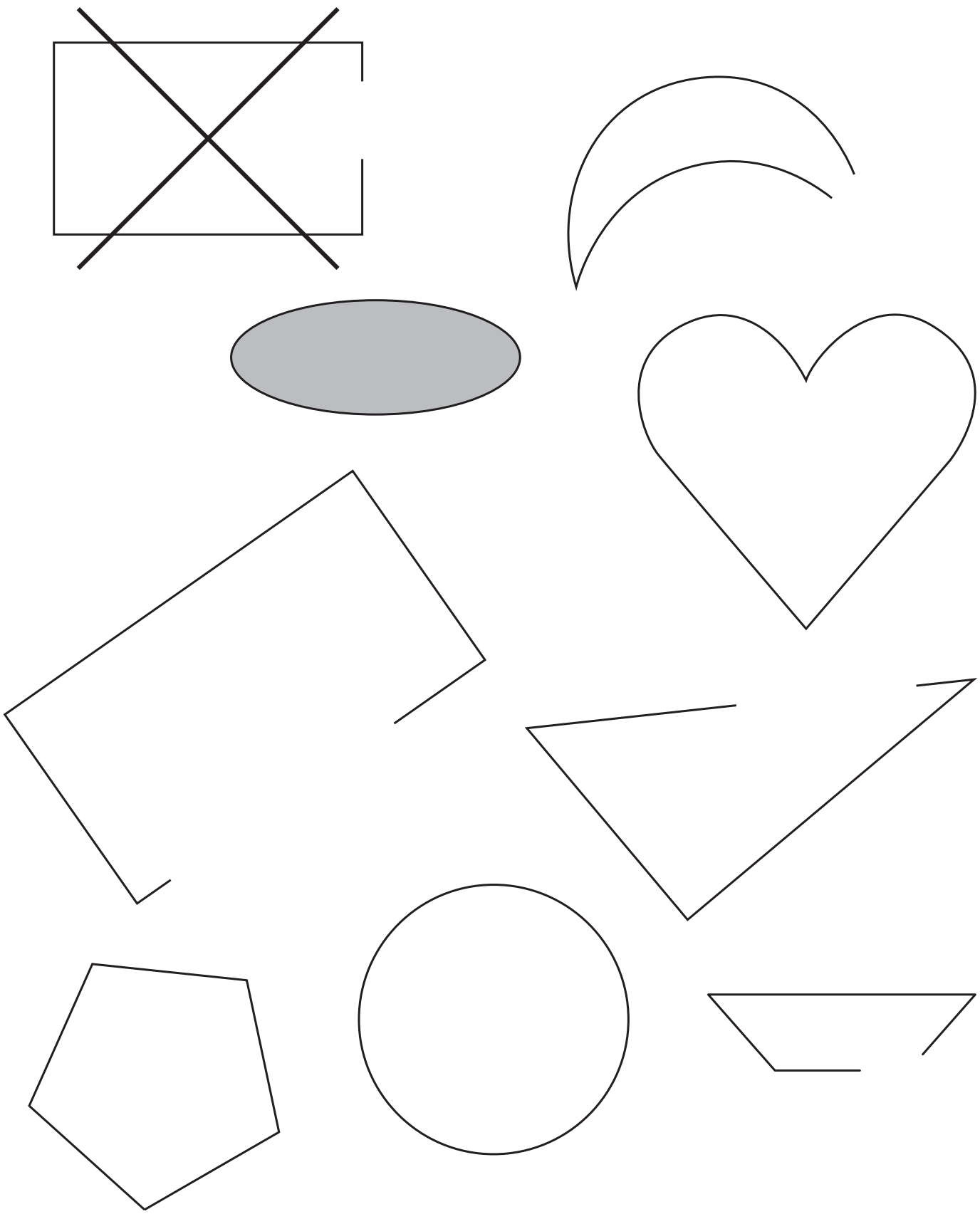

COPYRIGHT © 2017 JUMP MATH: PROHIBIDA LA REPRODUCCIÓN. EDICIÓN EN ESPAÑOL

☐ Rodea la figura que está **encima**.

1.

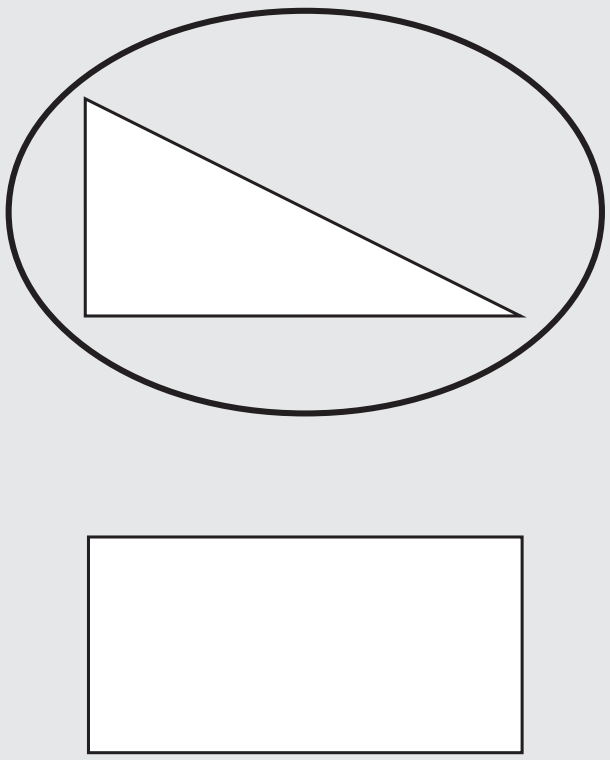

2.

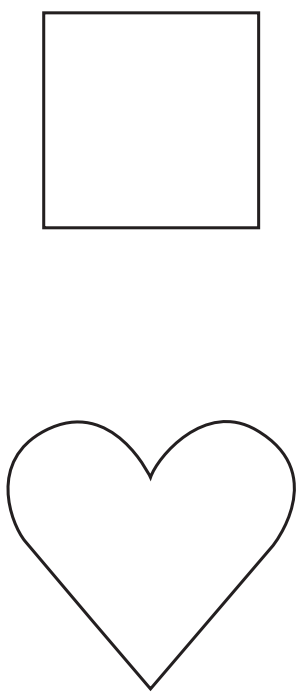

3.

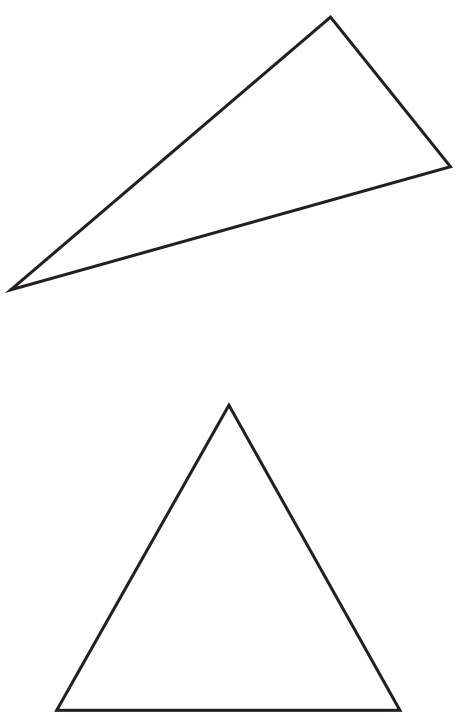

4.

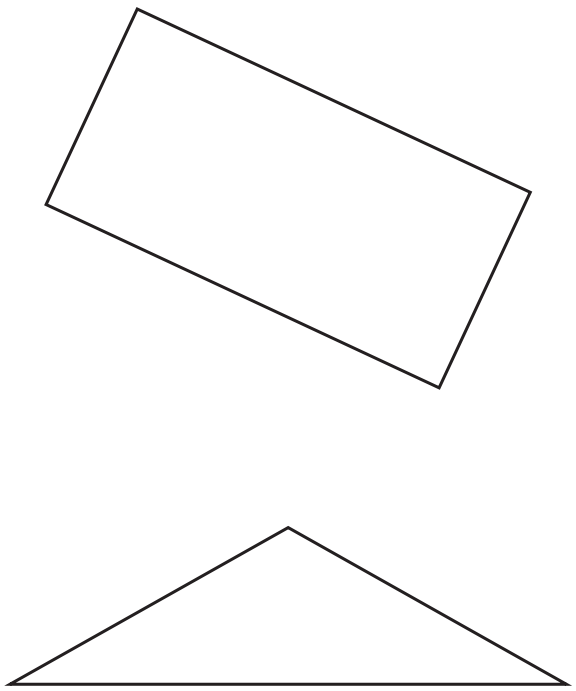

COPYRIGHT © 2017 JUMP MATH: PROHIBIDA LA REPRODUCCIÓN. EDICIÓN EN ESPAÑOL

Nombre _____

☐ ¿Cuántas figuras hay encima de la línea?

5.

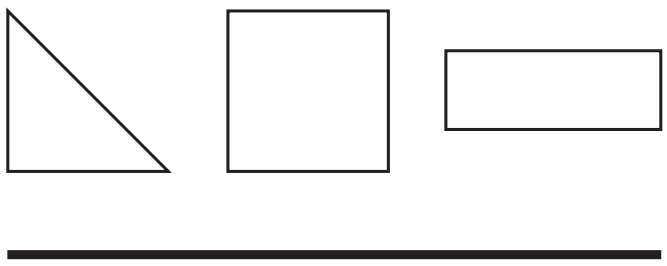

1 2 3 4 5

6.

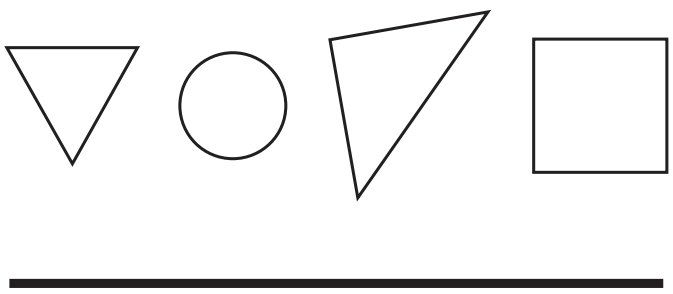

1 2 3 4 5

7.

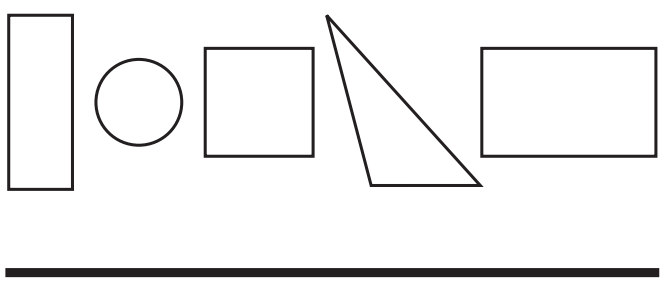

1 2 3 4 5

COPYRIGHT © 2017 JUMP MATH: PROHIBIDA LA REPRODUCCIÓN. EDICIÓN EN ESPAÑOL

☐ ¿Cuántas figuras hay encima de la línea?

8.

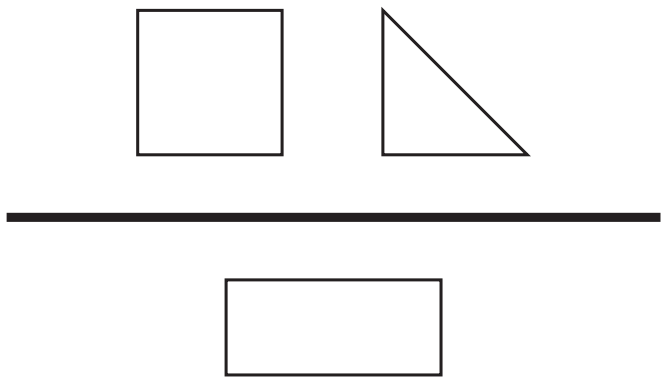

1 2 3 4 5

9.

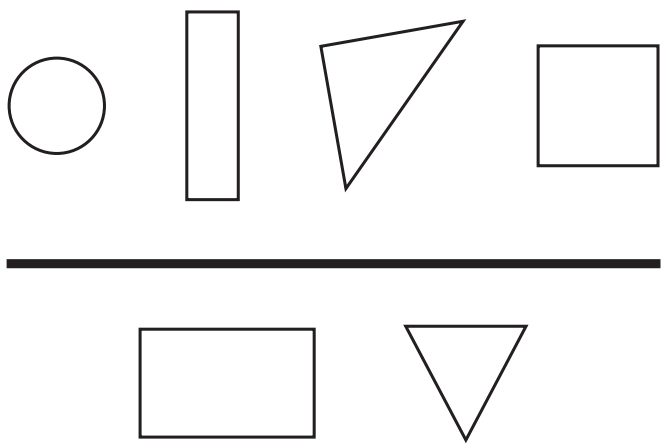

1 2 3 4 5

10.

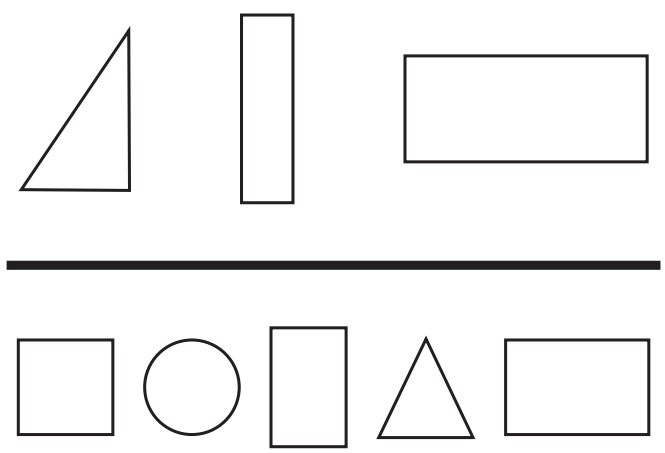

1 2 3 4 5

COPYRIGHT © 2017 JUMP MATH: PROHIBIDA LA REPRODUCCIÓN. EDICIÓN EN ESPAÑOL

Nombre _____

GInf-12 *Debajo*

☐ Rodea la figura que está **debajo**.

1.

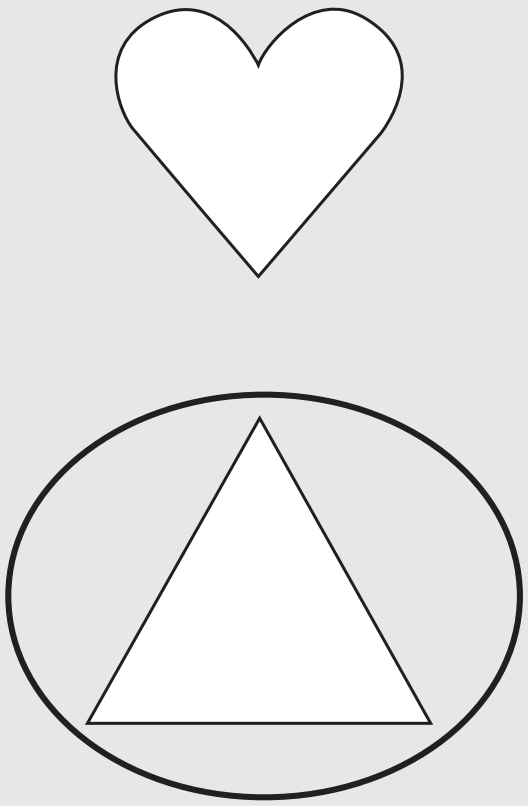

2.

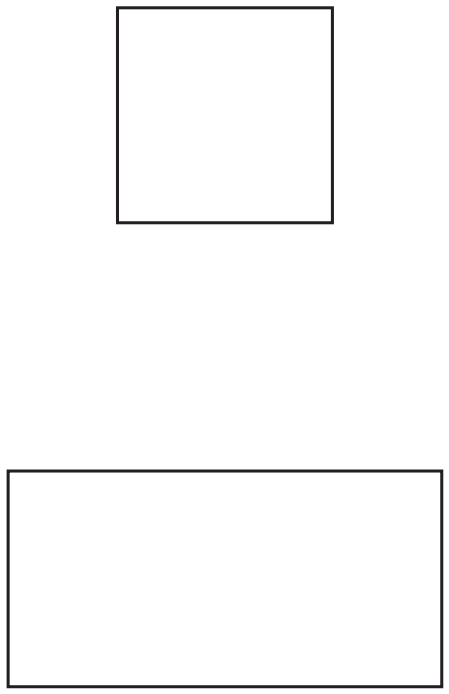

3.

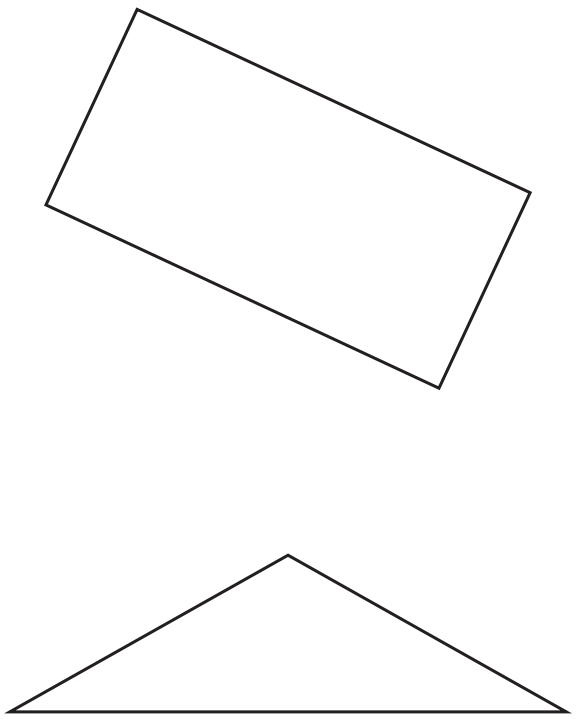

4.

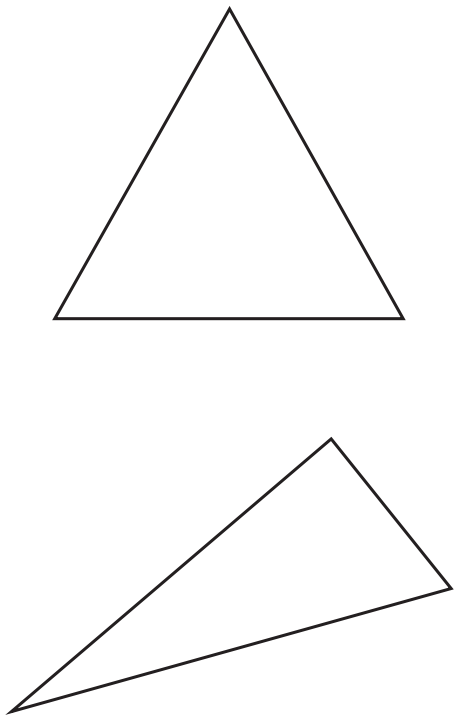

COPYRIGHT © 2017 JUMP MATH: PROHIBIDA LA REPRODUCCIÓN. EDICIÓN EN ESPAÑOL

☐ ¿Cuántas figuras hay debajo de la línea?

5.

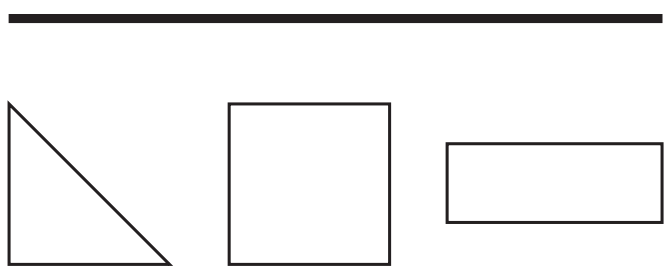

1 2 3 4 5

6.

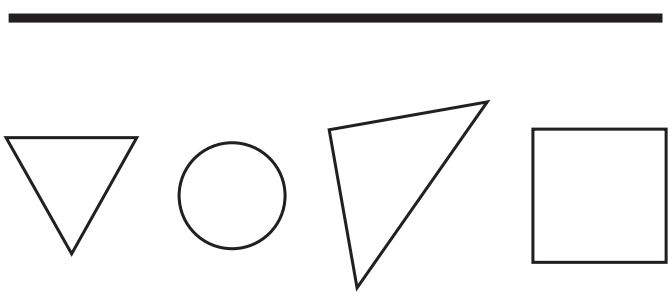

1 2 3 4 5

7.

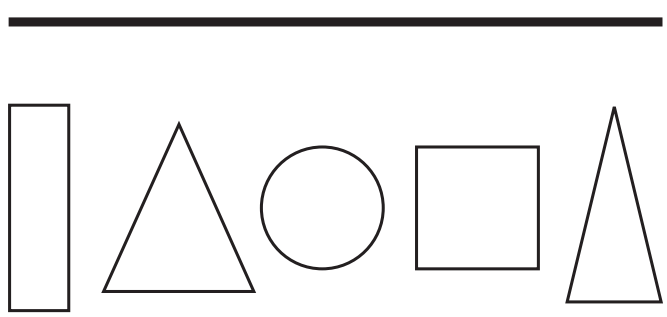

1 2 3 4 5

COPYRIGHT © 2017 JUMP MATH: PROHIBIDA LA REPRODUCCIÓN. EDICIÓN EN ESPAÑOL

Nombre _____

☐ ¿Cuántas figuras hay debajo de la línea?

8.

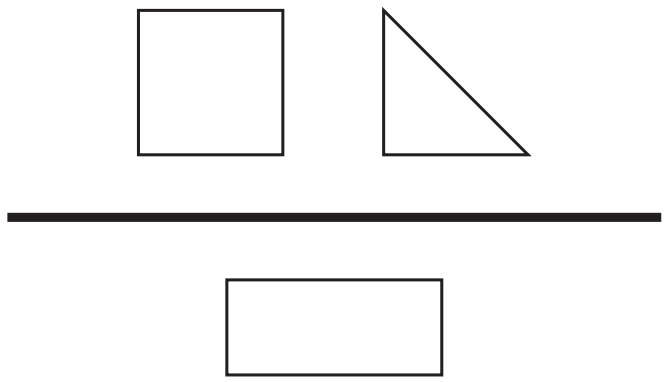

1 2 3 4 5

9.

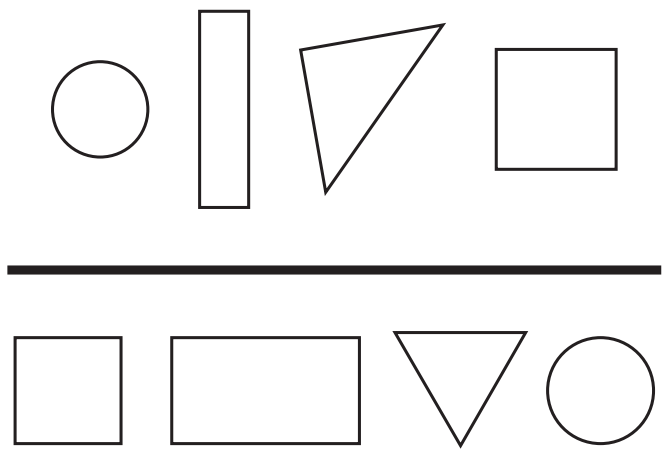

1 2 3 4 5

10.

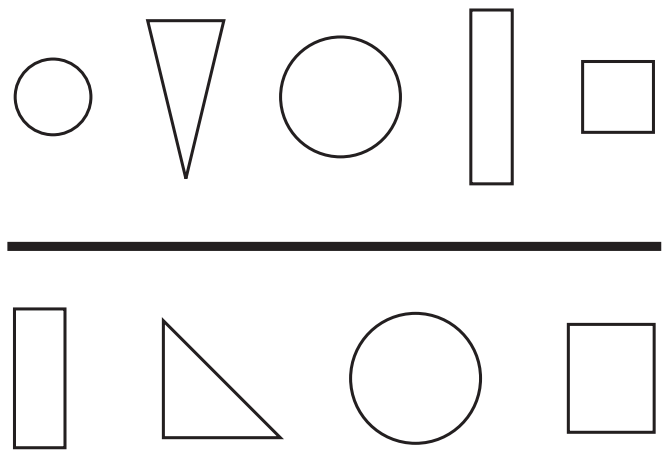

1 2 3 4 5

COPYRIGHT © 2017 JUMP MATH: PROHIBIDA LA REPRODUCCIÓN. EDICIÓN EN ESPAÑOL

☐ Dibuja una ╳ en la figura que hay **al lado** del ◯.

1.

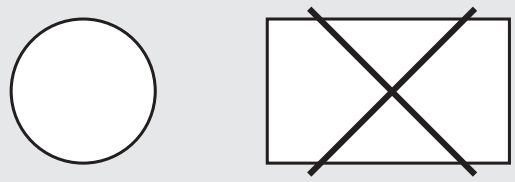

2.

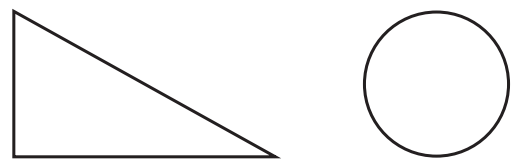

3.

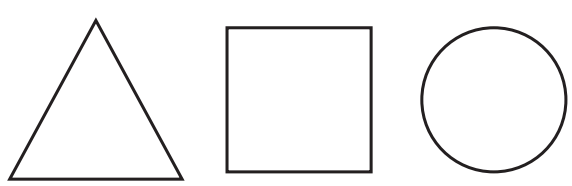

4.

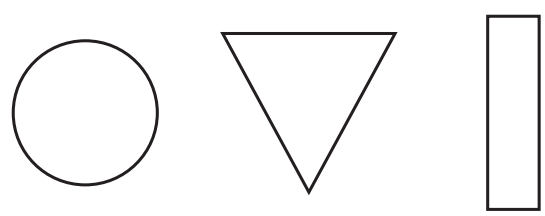

5.

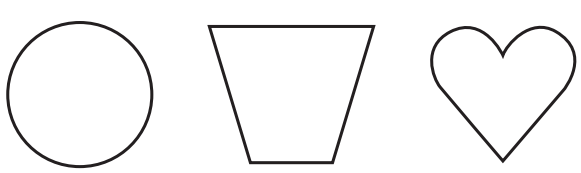

6.

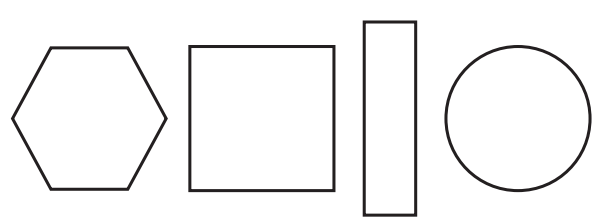

COPYRIGHT © 2017 JUMP MATH: PROHIBIDA LA REPRODUCCIÓN. EDICIÓN EN ESPAÑOL

Nombre _____

☐ Dibuja una ╳ en la figura que hay al lado del ○.

7.

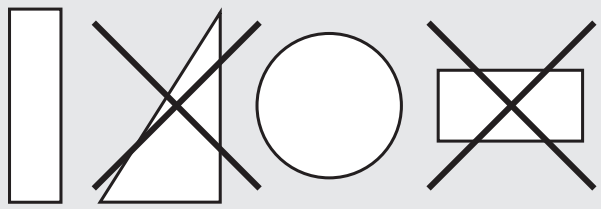

8.

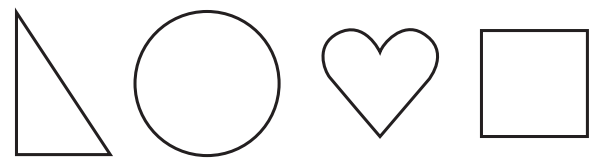

9.

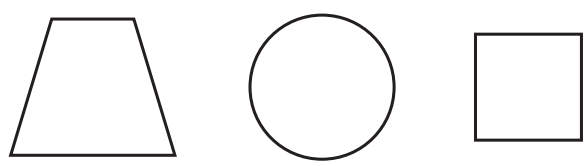

10.

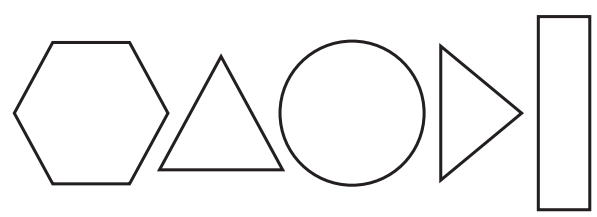

11.

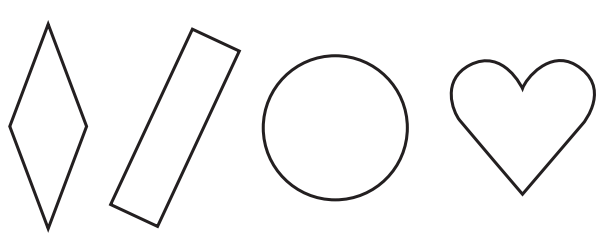

12.

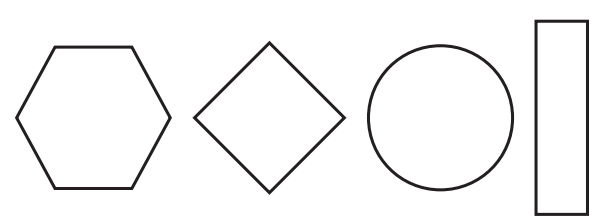

COPYRIGHT © 2017 JUMP MATH: PROHIBIDA LA REPRODUCCIÓN. EDICIÓN EN ESPAÑOL

GInf-14 Componer figuras

☐ Utiliza **2** bloques lógicos para componer la figura.

1.

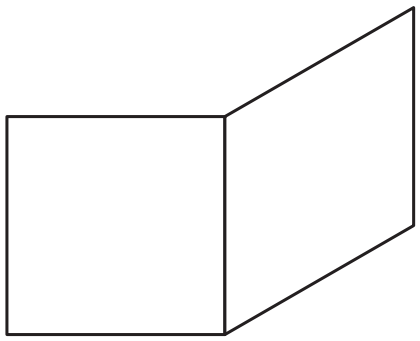

2.

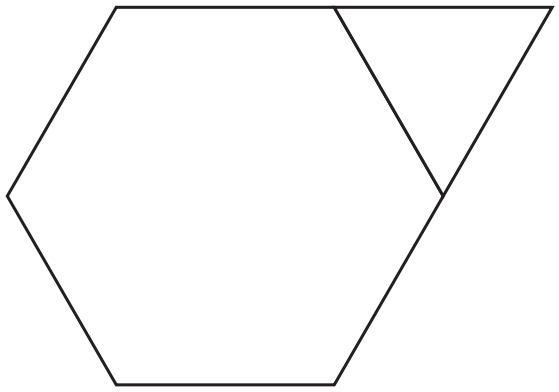

3.

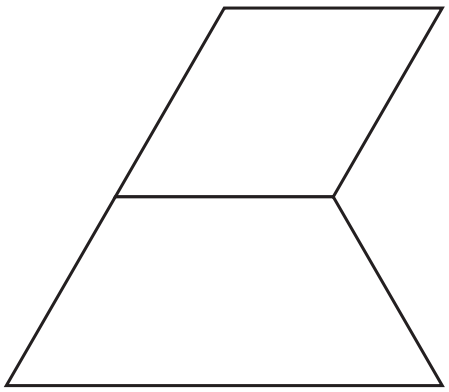

4.

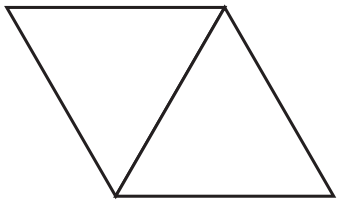

5.

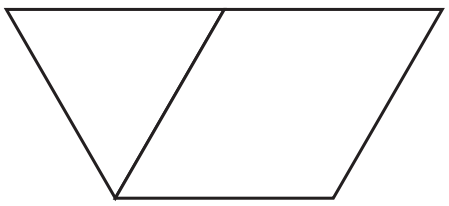

6.

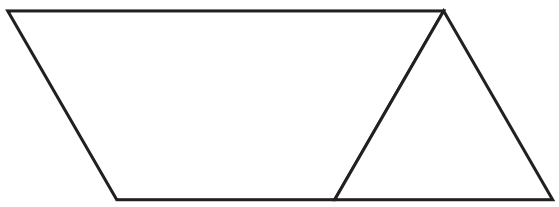

COPYRIGHT © 2017 JUMP MATH: PROHIBIDA LA REPRODUCCIÓN. EDICIÓN EN ESPAÑOL

Nombre _____

☐ Utiliza bloques lógicos para componer la figura.

7.

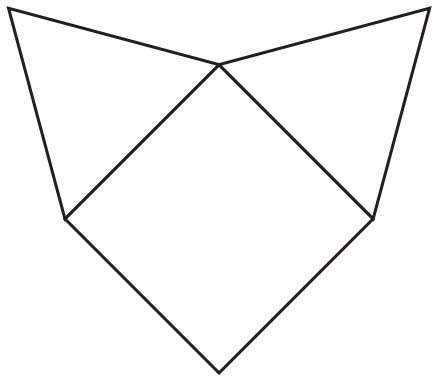

8.

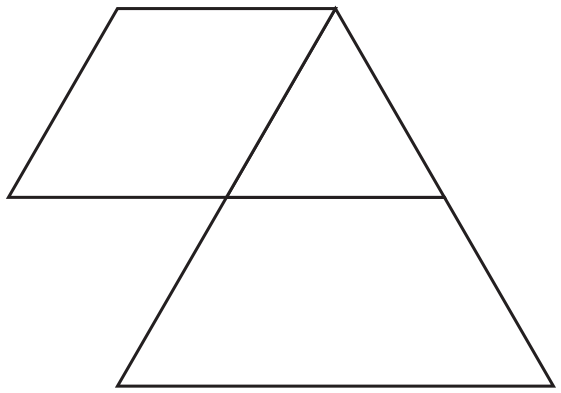

9.

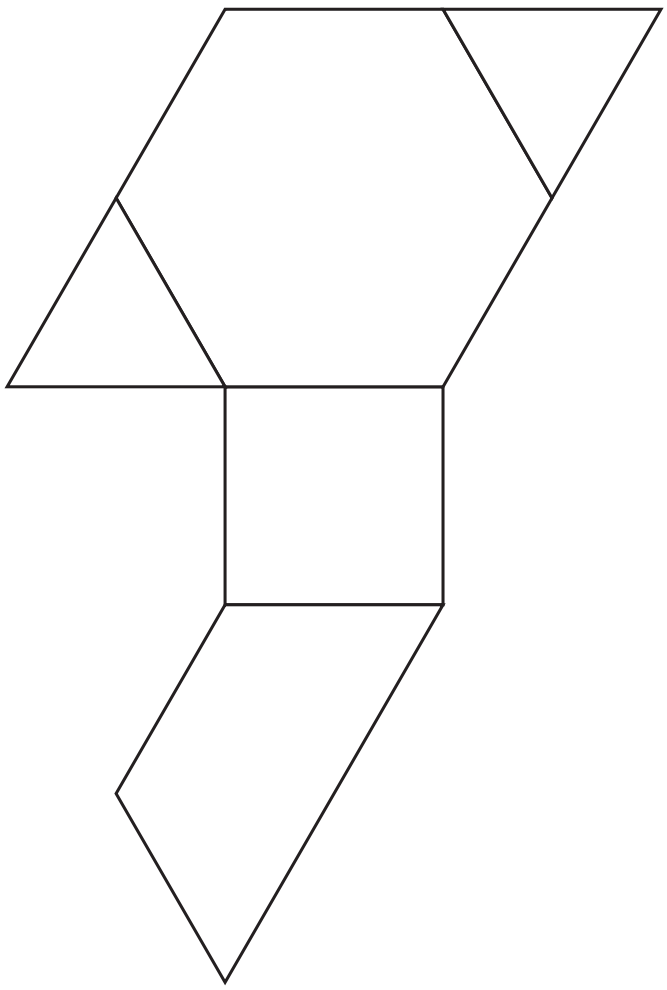

10.

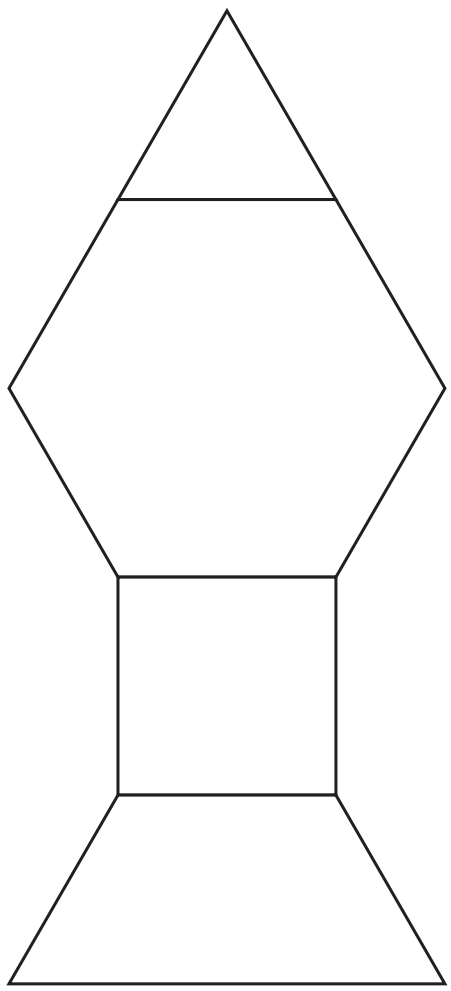

COPYRIGHT © 2017 JUMP MATH: PROHIBIDA LA REPRODUCCIÓN. EDICIÓN EN ESPAÑOL

☐ Utiliza bloques lógicos para componer la figura.

11.

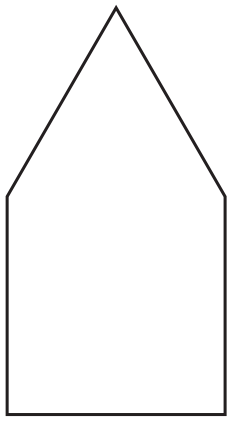

12.

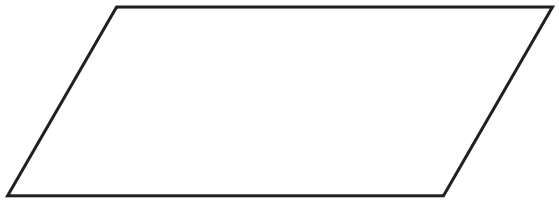

13.

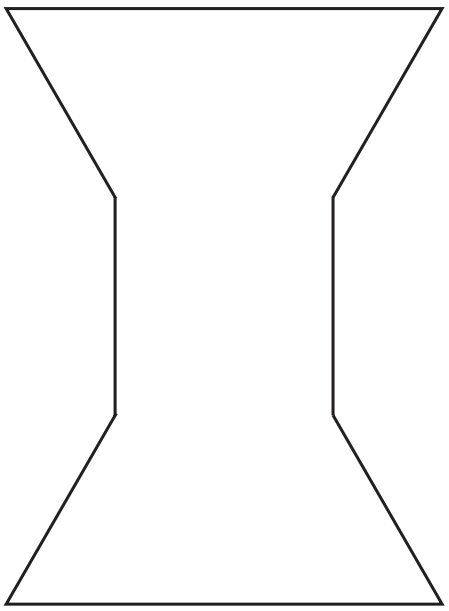

14.

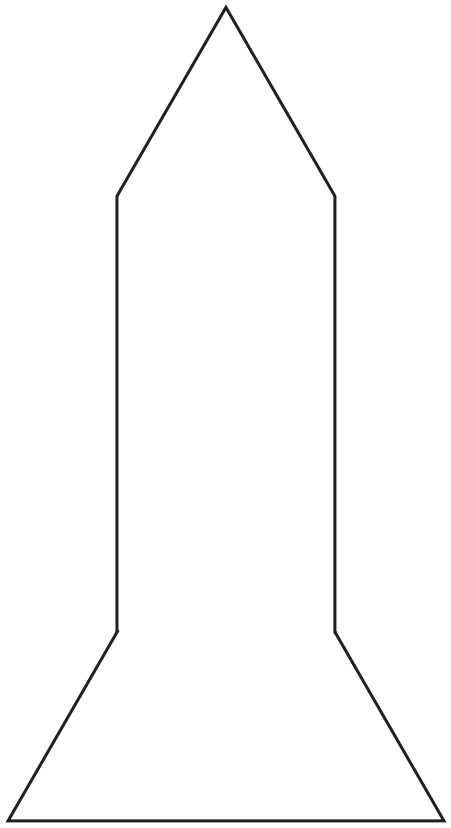

COPYRIGHT © 2017 JUMP MATH: PROHIBIDA LA REPRODUCCIÓN. EDICIÓN EN ESPAÑOL

Nombre _____

CCInf-25 Contar hasta el 40

☐ Repasa.

1.

30 31 32

33 34 35

36 37 38

39 40

2.

3 3 3 3 3 3 3

☐ Escribe el 3.

3.

COPYRIGHT © 2017 JUMP MATH: PROHIBIDA LA REPRODUCCIÓN. EDICIÓN EN ESPAÑOL

¿Cuántos?

☐ Cuenta. Rodea el número.

1.

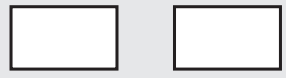

1 2 3 4 5 6 7

2.

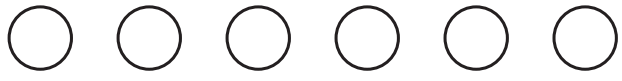

1 2 3 4 5 6 7

3.

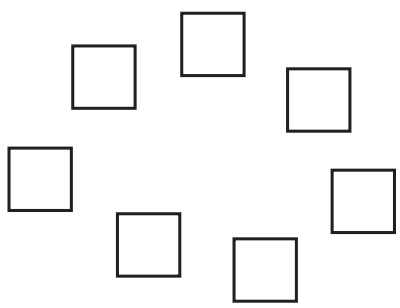

1 2 3 4 5 6 7

4.

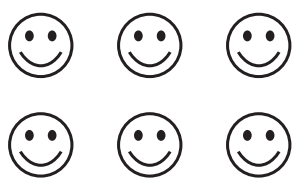

1 2 3 4 5 6 7

COPYRIGHT © 2017 JUMP MATH: PROHIBIDA LA REPRODUCCIÓN. EDICIÓN EN ESPAÑOL

Nombre _____

¿Cuántos?

☐ Cuenta. Rodea el número.

5.

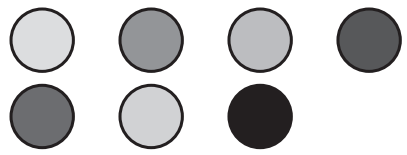

1 2 3 4 5 6 7

6.

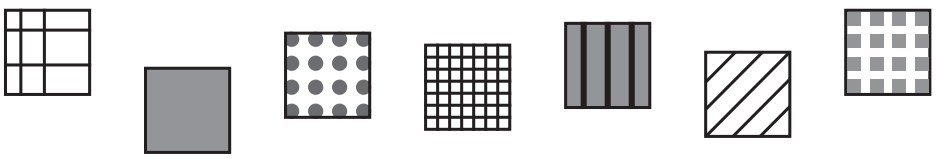

1 2 3 4 5 6 7

7.

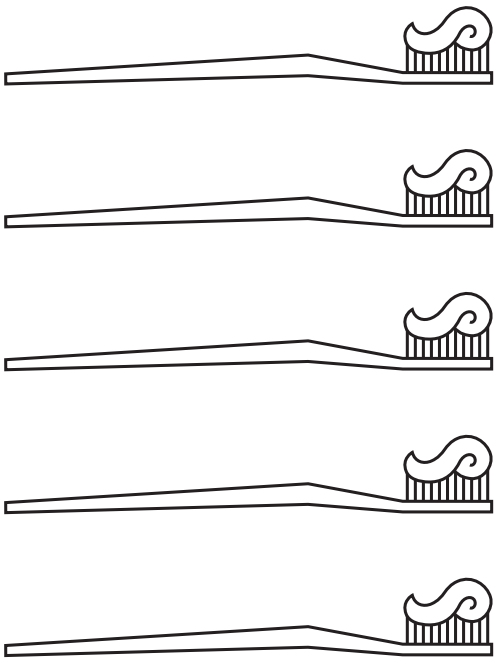

1 2 3 4 5 6 7

COPYRIGHT © 2017 JUMP MATH: PROHIBIDA LA REPRODUCCIÓN. EDICIÓN EN ESPAÑOL

☐ Cuenta y tacha.

8.

2

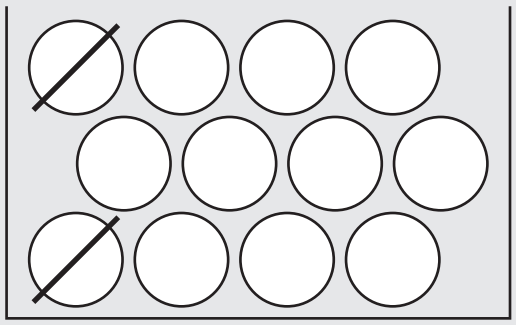

9.

5

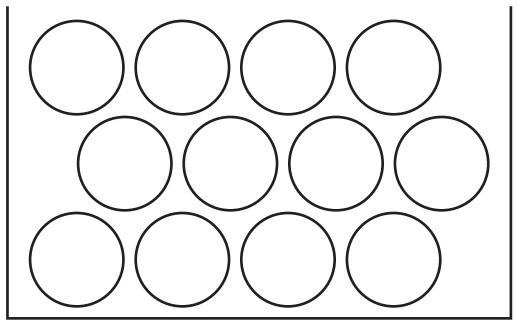

10.

3

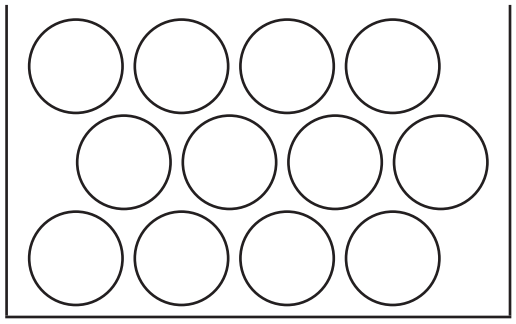

11.

6

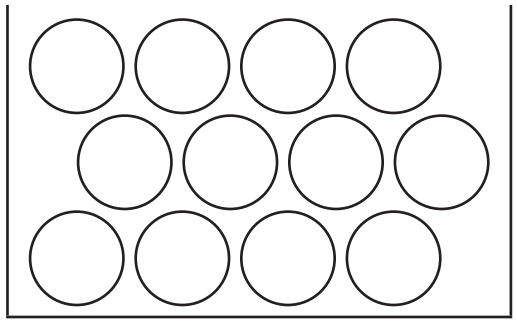

12.

7

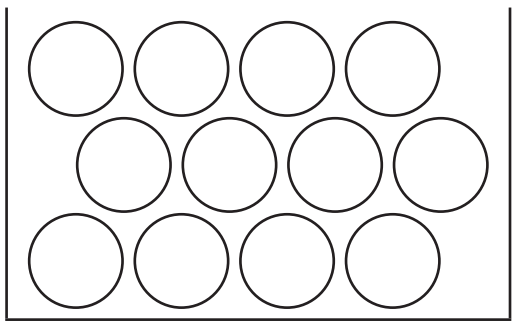

13.

4

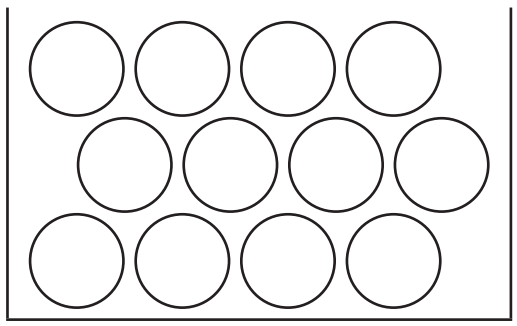

COPYRIGHT © 2017 JUMP MATH: PROHIBIDA LA REPRODUCCIÓN. EDICIÓN EN ESPAÑOL

Nombre _____

CCInf-27 Los números 6 y 7

☐ Une con una línea.

1.

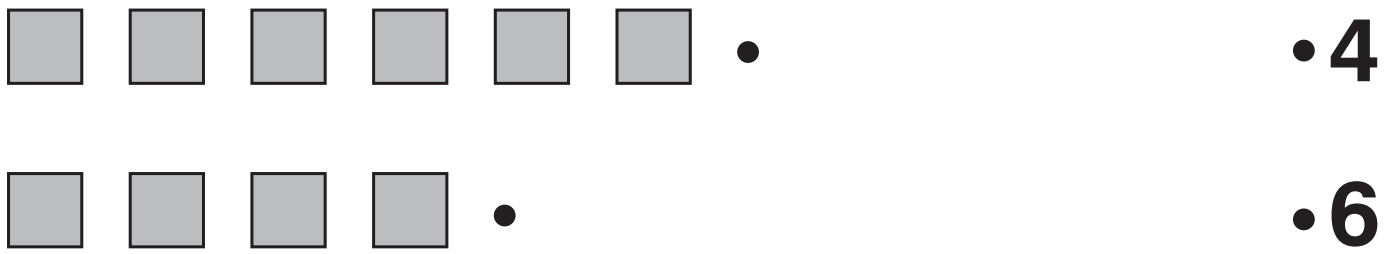

2.

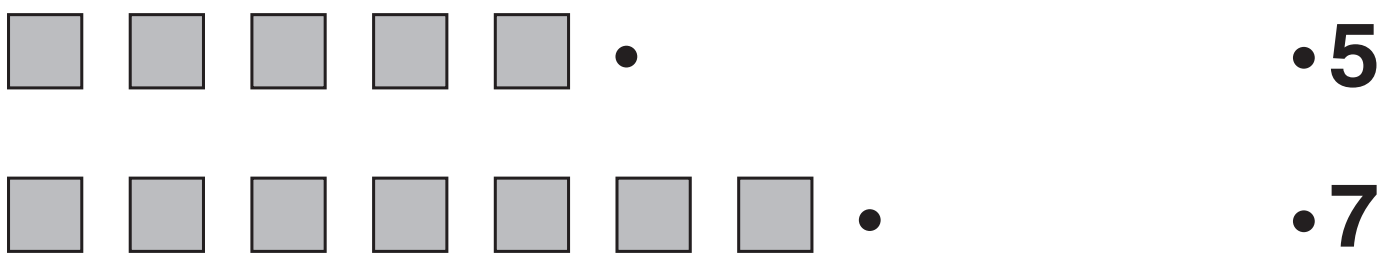

3.

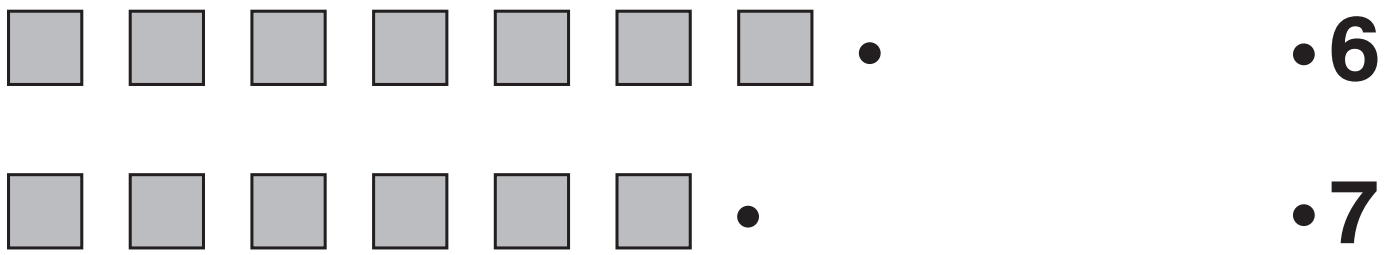

4.

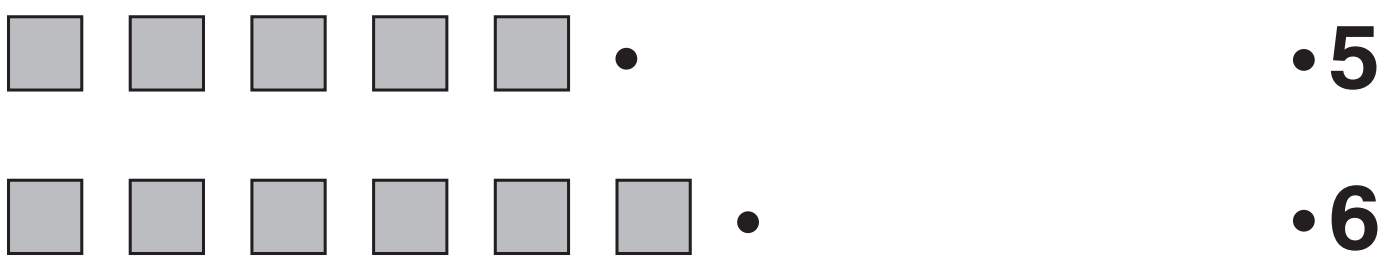

COPYRIGHT © 2017 JUMP MATH: PROHIBIDA LA REPRODUCCIÓN. EDICIÓN EN ESPAÑOL

☐ Une con una línea.

5.

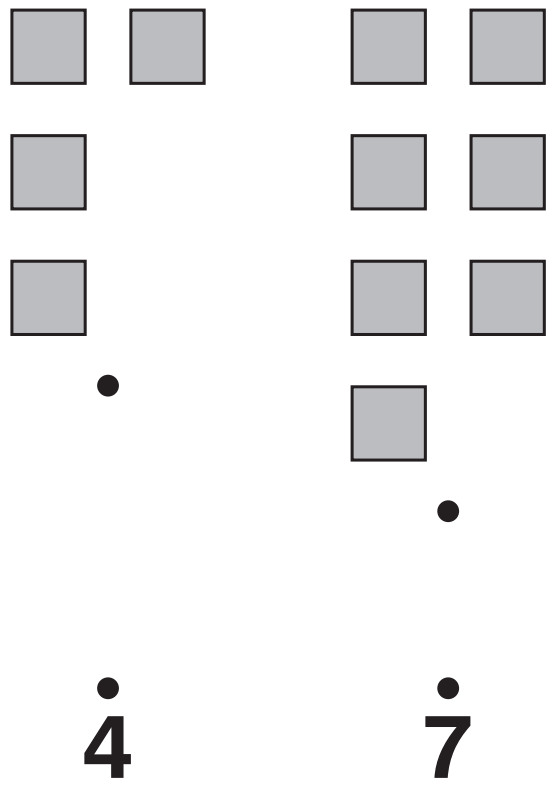

6.

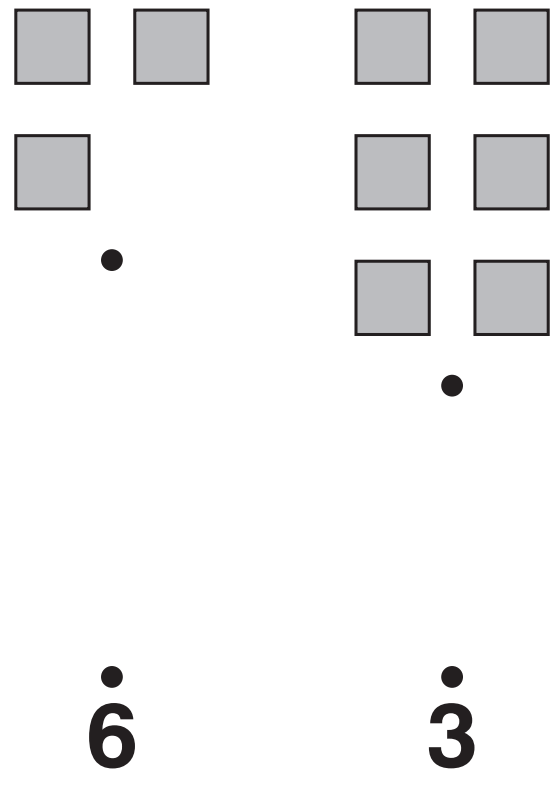

7.

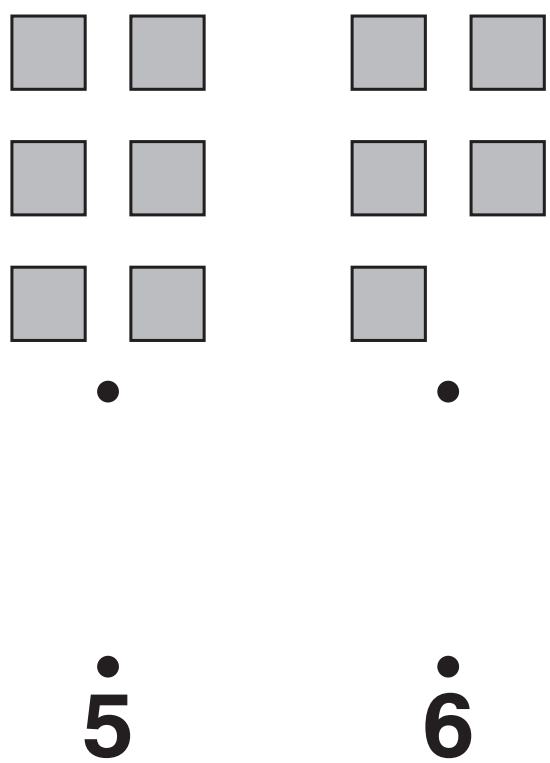

8.

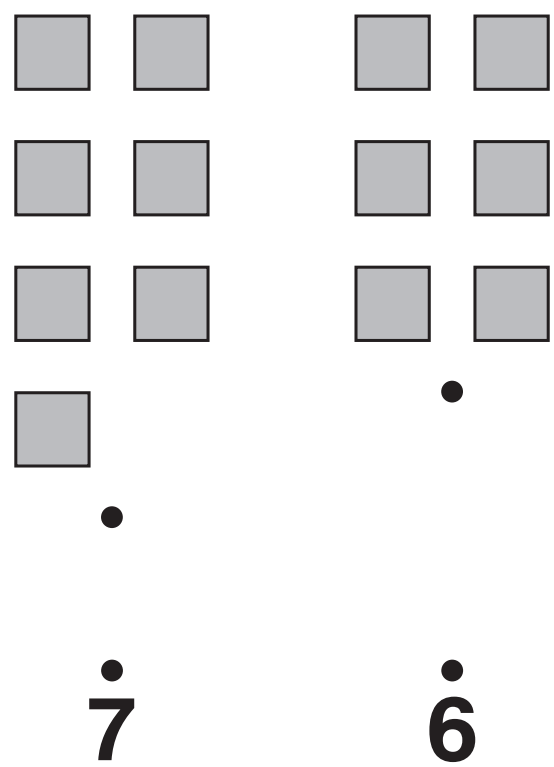

COPYRIGHT © 2017 JUMP MATH: PROHIBIDA LA REPRODUCCIÓN. EDICIÓN EN ESPAÑOL

Nombre _____

☐ Une con una línea.

9.

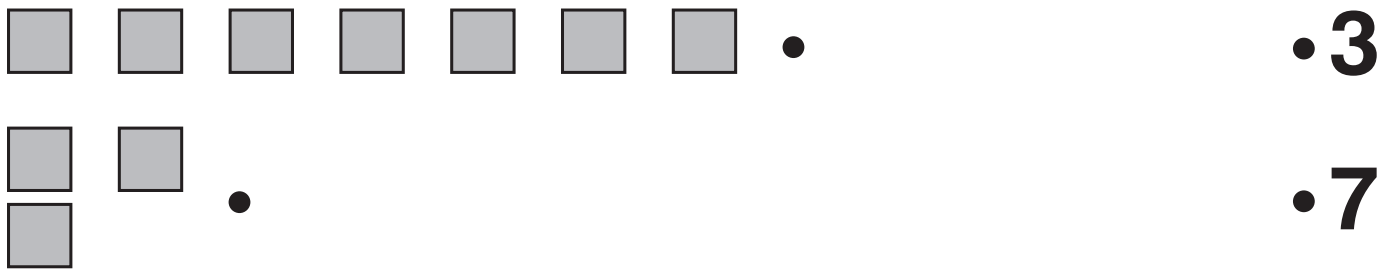

10.

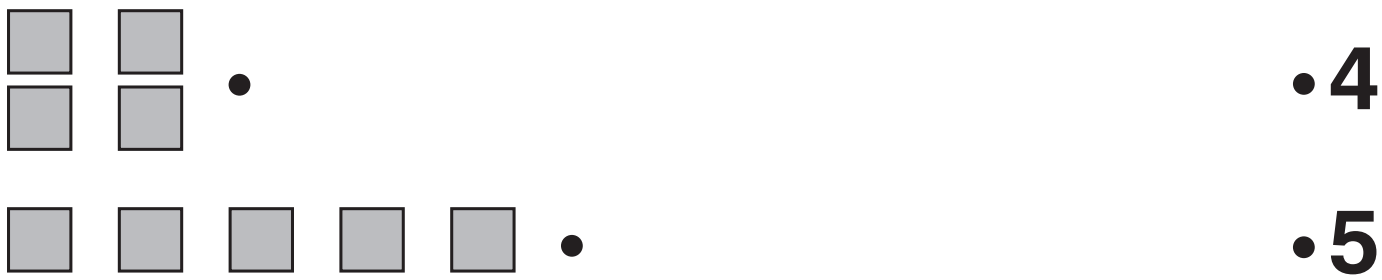

11.

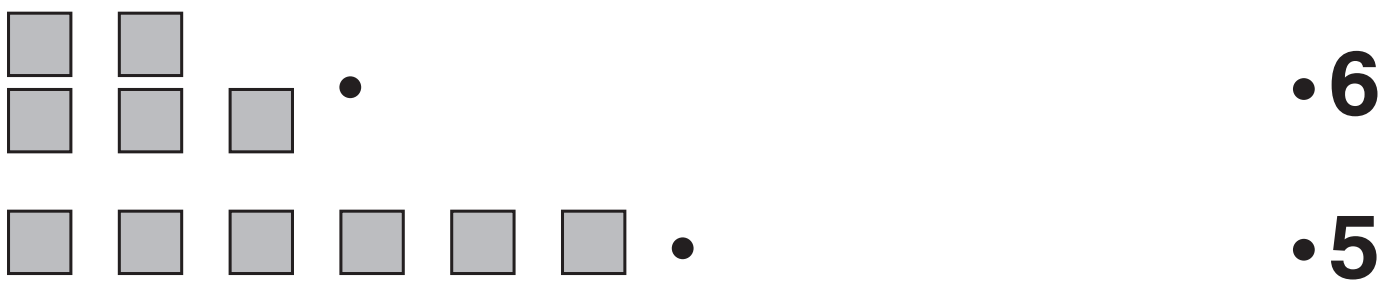

12.

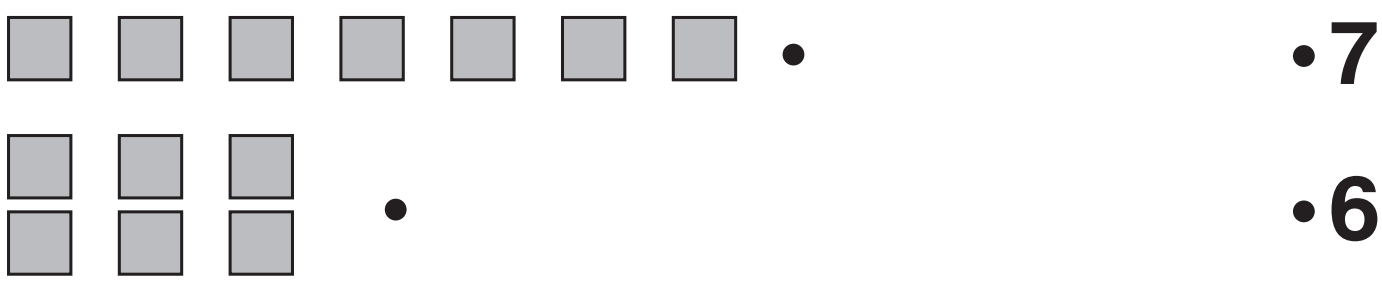

COPYRIGHT © 2017 JUMP MATH: PROHIBIDA LA REPRODUCCIÓN. EDICIÓN EN ESPAÑOL

Escribir el 6 y el 7

☐ Repasa.

1.

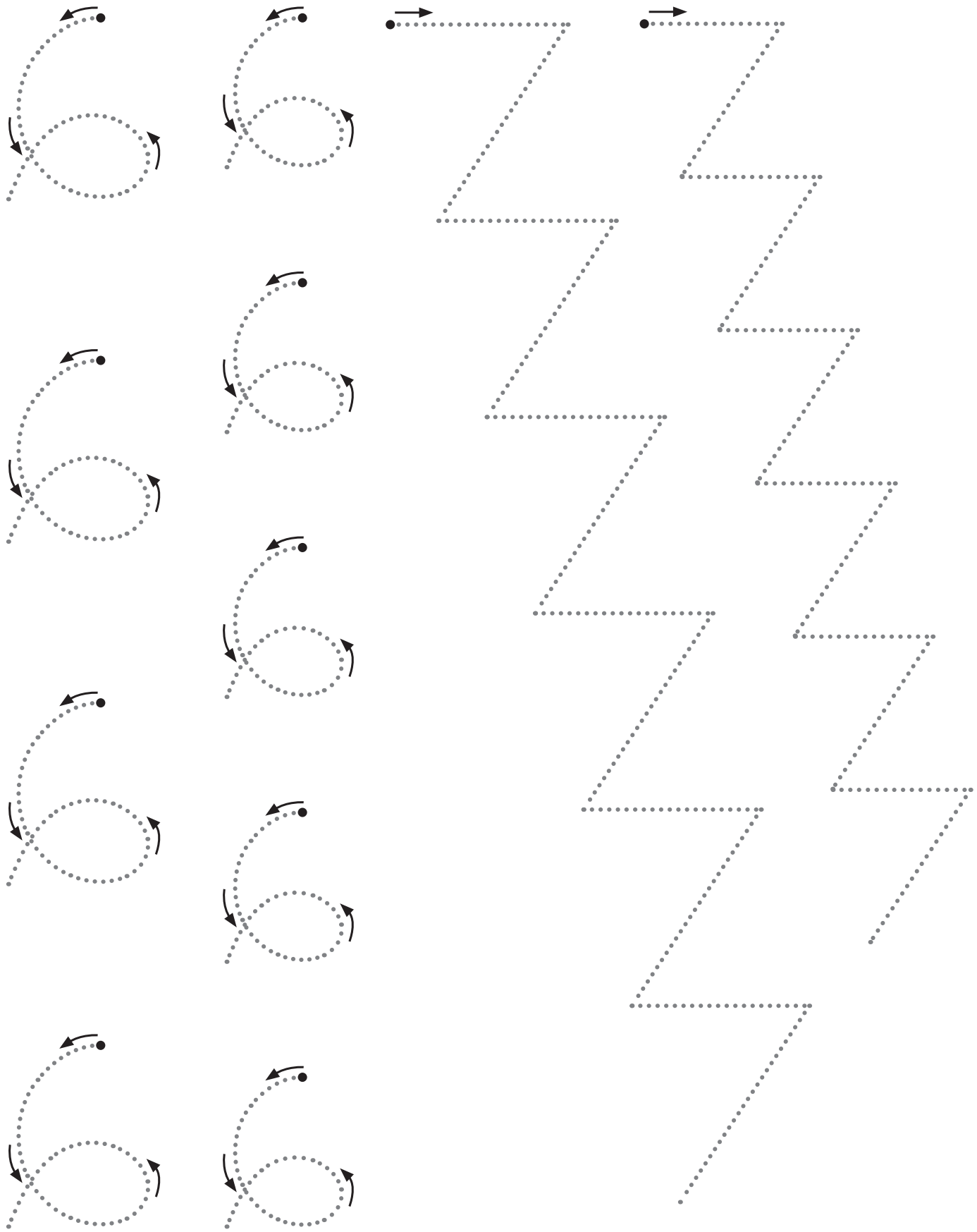

COPYRIGHT © 2017 JUMP MATH: PROHIBIDA LA REPRODUCCIÓN. EDICIÓN EN ESPAÑOL

Nombre _____

☐ Repasa.

2.

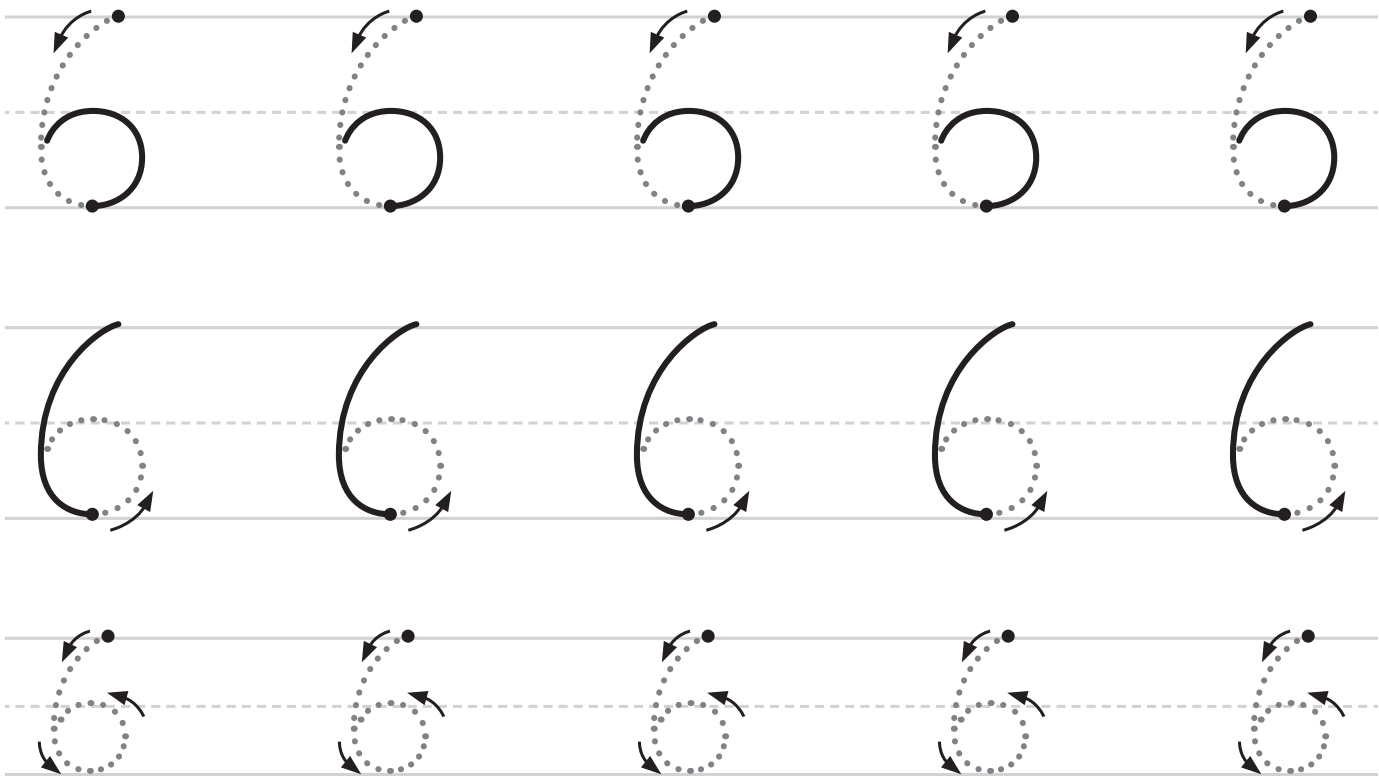

3.

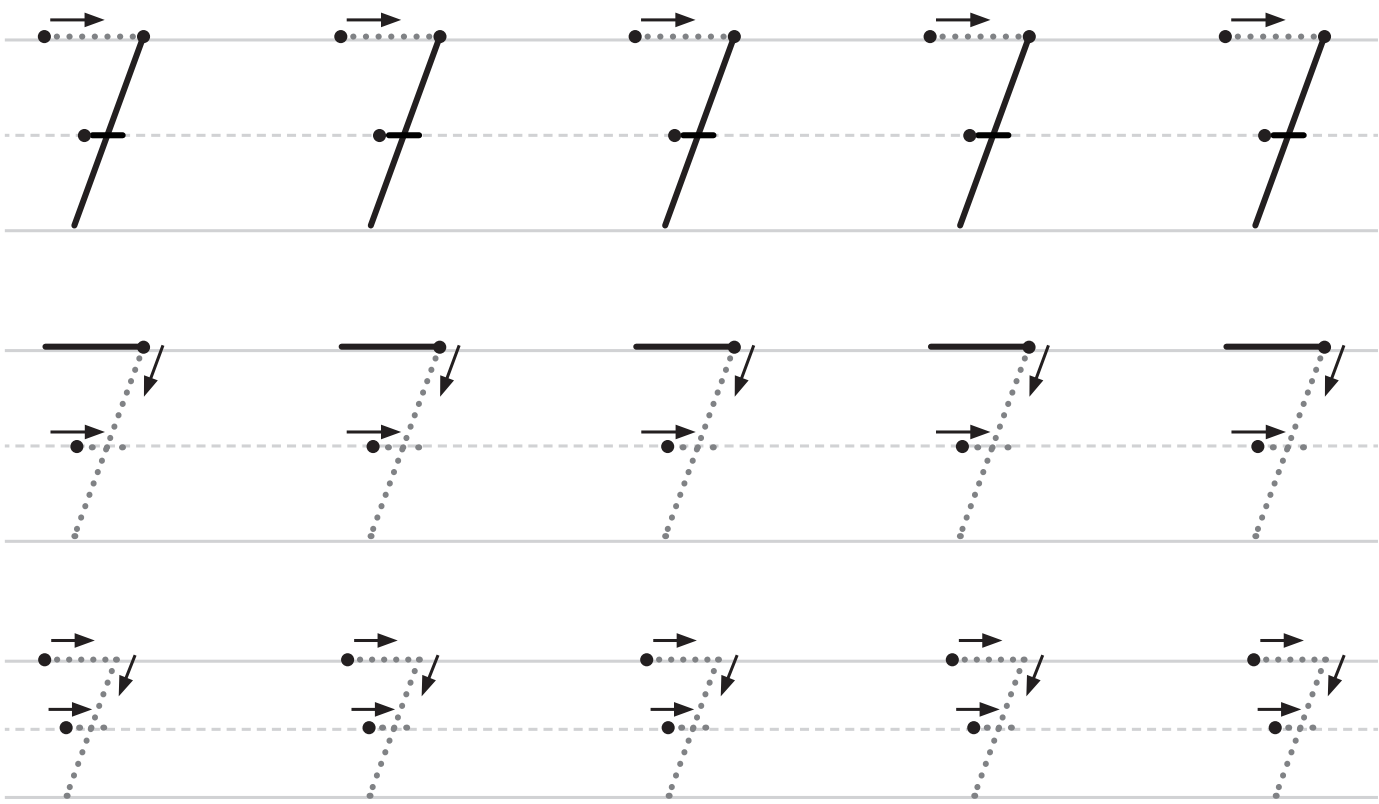

COPYRIGHT © 2017 JUMP MATH: PROHIBIDA LA REPRODUCCIÓN. EDICIÓN EN ESPAÑOL

☐ Cuenta y tacha.

1.

4

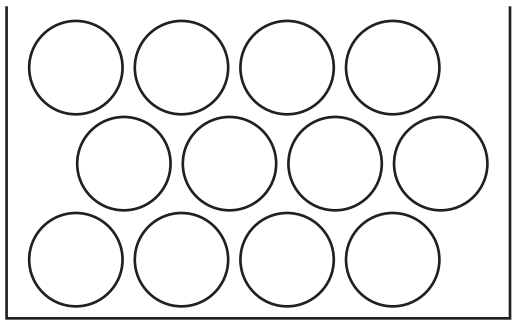

2.

6

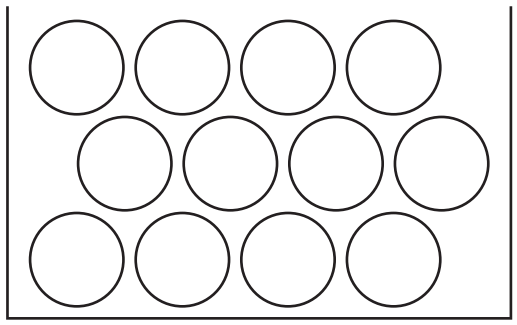

3.

9

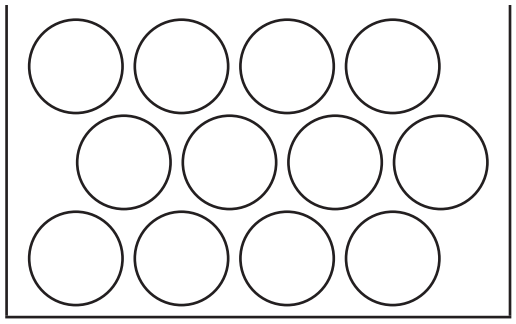

4.

8

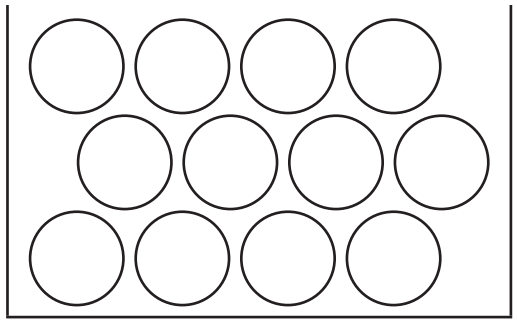

5.

7

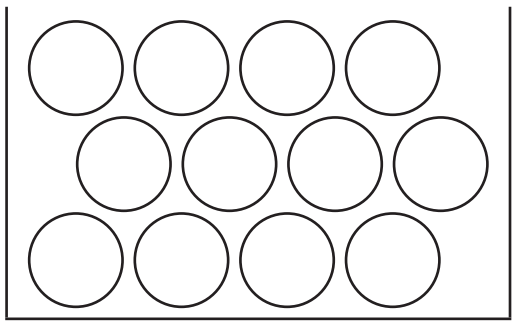

6.

5

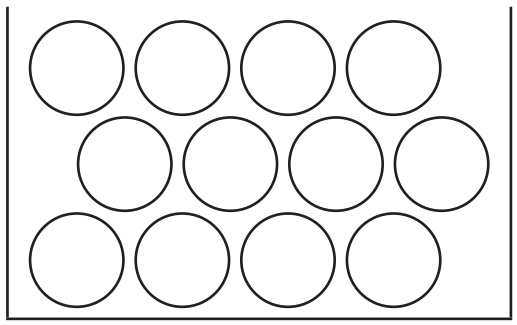

COPYRIGHT © 2017 JUMP MATH: PROHIBIDA LA REPRODUCCIÓN. EDICIÓN EN ESPAÑOL

Nombre _____

☐ Usa ■.

☐ Mueve y cuenta cada ■.

☐ Rodea el número.

7.

8 9

8.

_____

8 9

COPYRIGHT © 2017 JUMP MATH: PROHIBIDA LA REPRODUCCIÓN. EDICIÓN EN ESPAÑOL

☐ Usa ■.

☐ Mueve y cuenta cada ■.

☐ Rodea el número.

9.

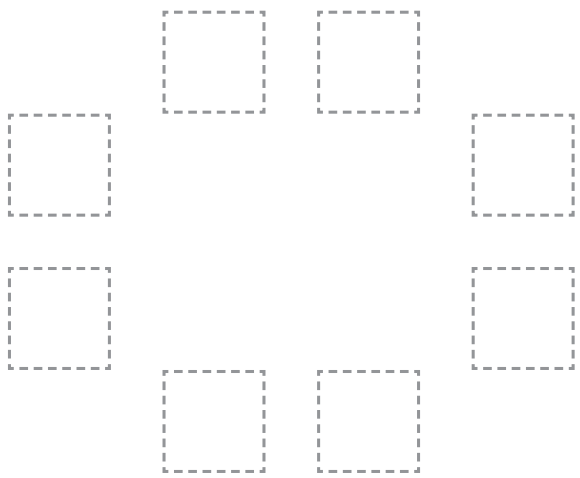

8 9

10.

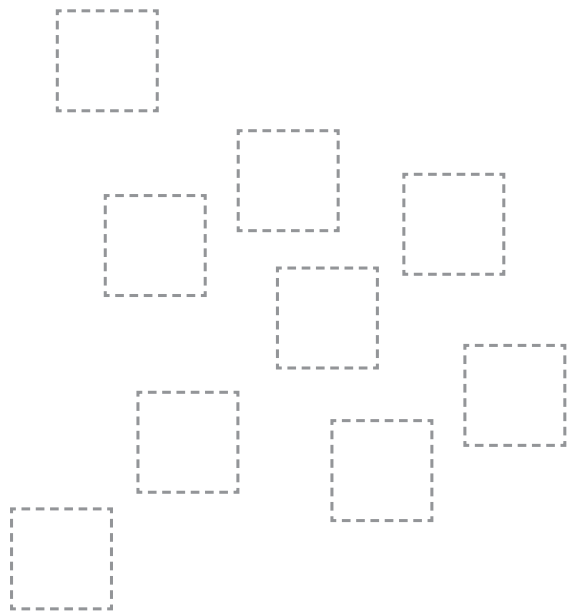

8 9

COPYRIGHT © 2017 JUMP MATH: PROHIBIDA LA REPRODUCCIÓN. EDICIÓN EN ESPAÑOL

Nombre _____

CCInf-30 Los números 8 y 9

☐ Une con una línea.

1.

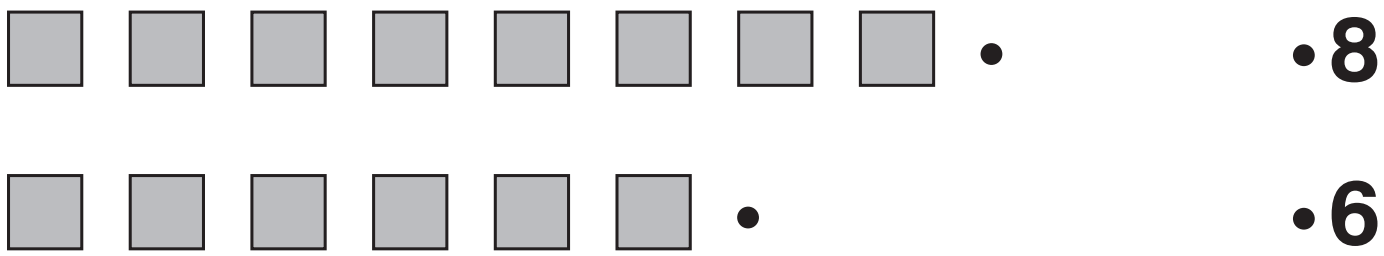

2.

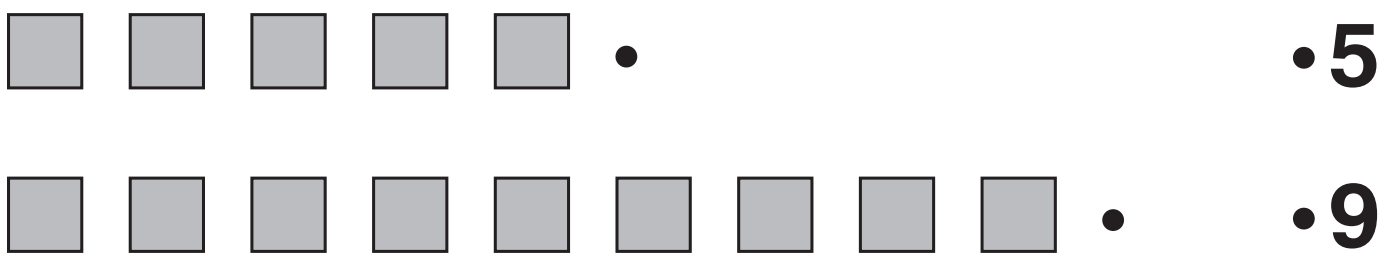

3.

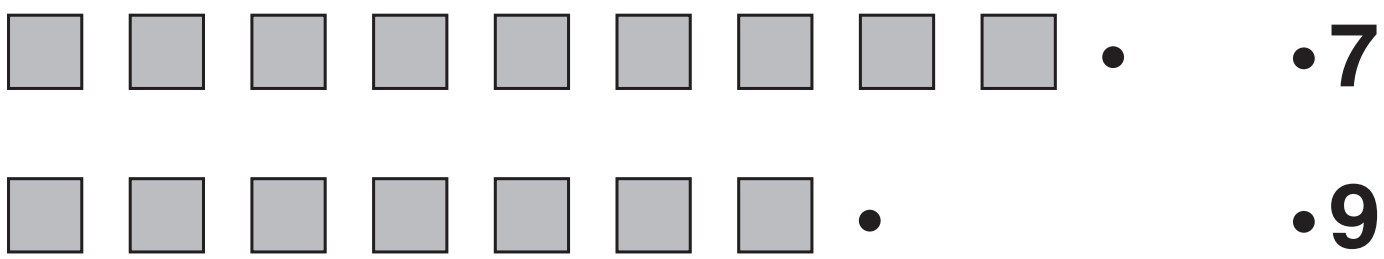

4.

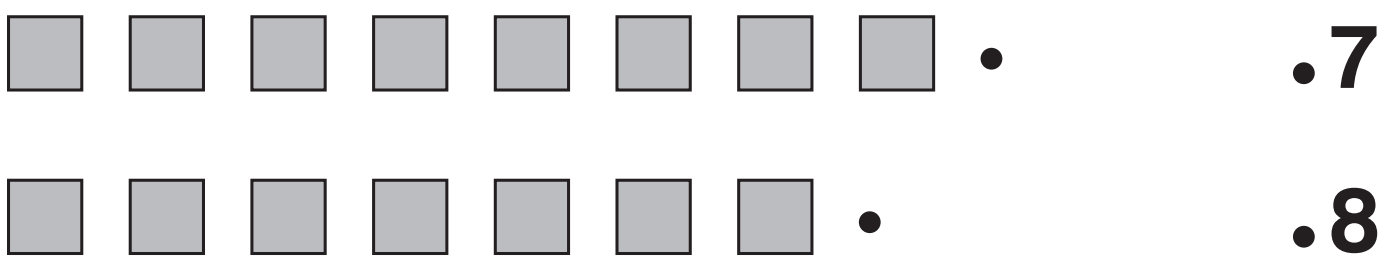

COPYRIGHT © 2017 JUMP MATH: PROHIBIDA LA REPRODUCCIÓN. EDICIÓN EN ESPAÑOL

☐ Une con una línea.

5.

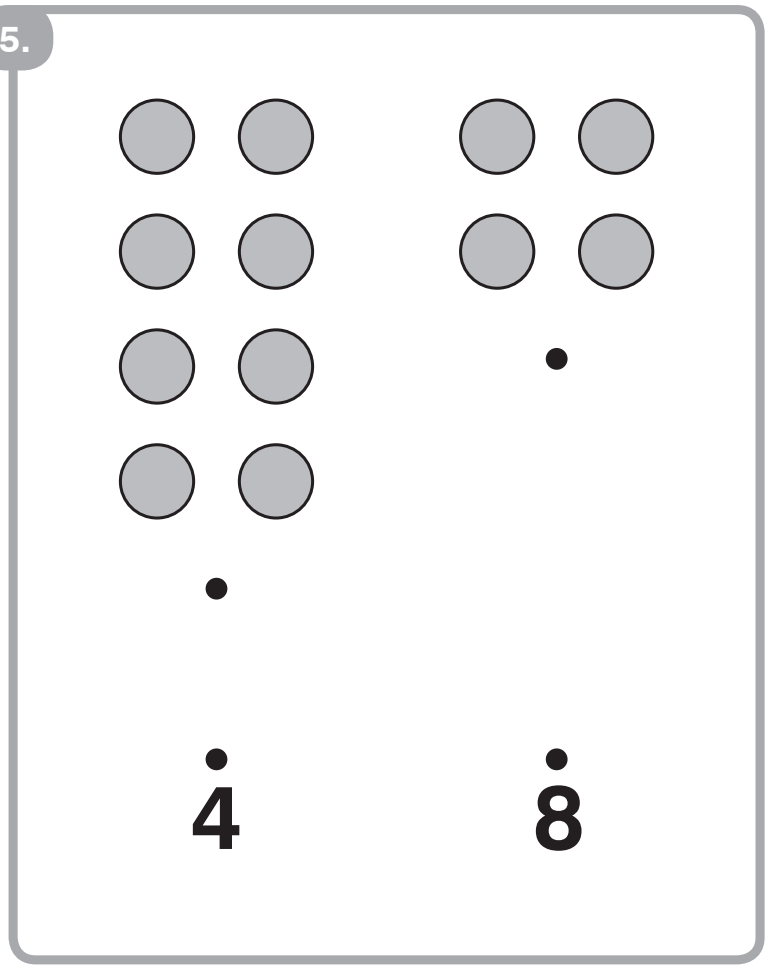

6.

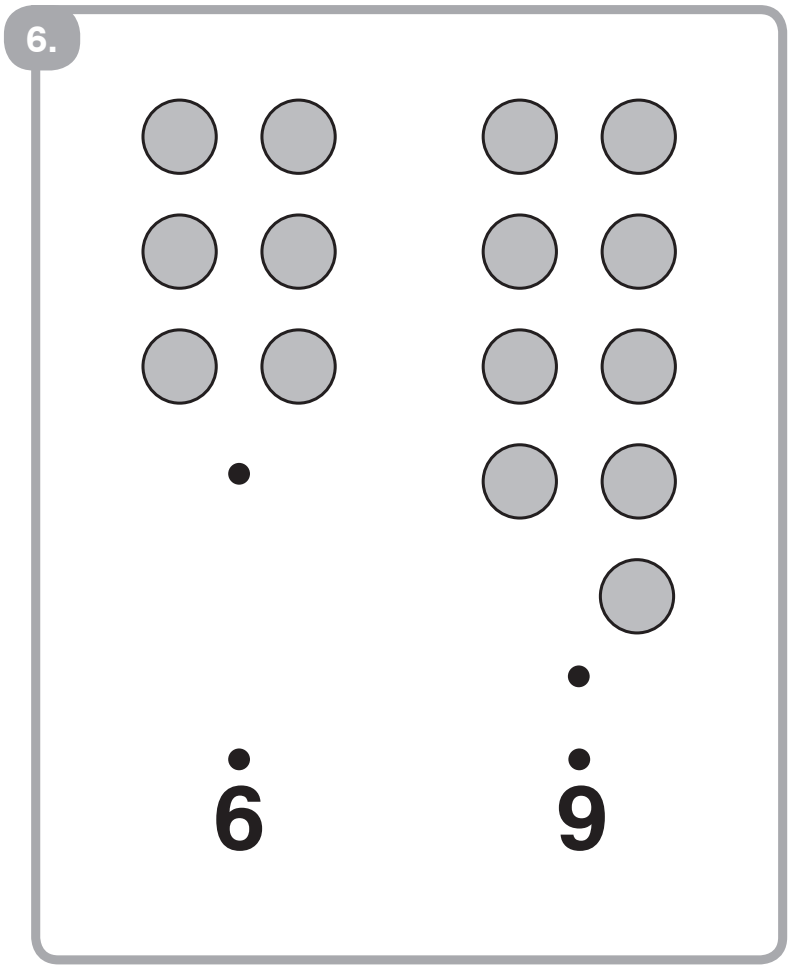

7.

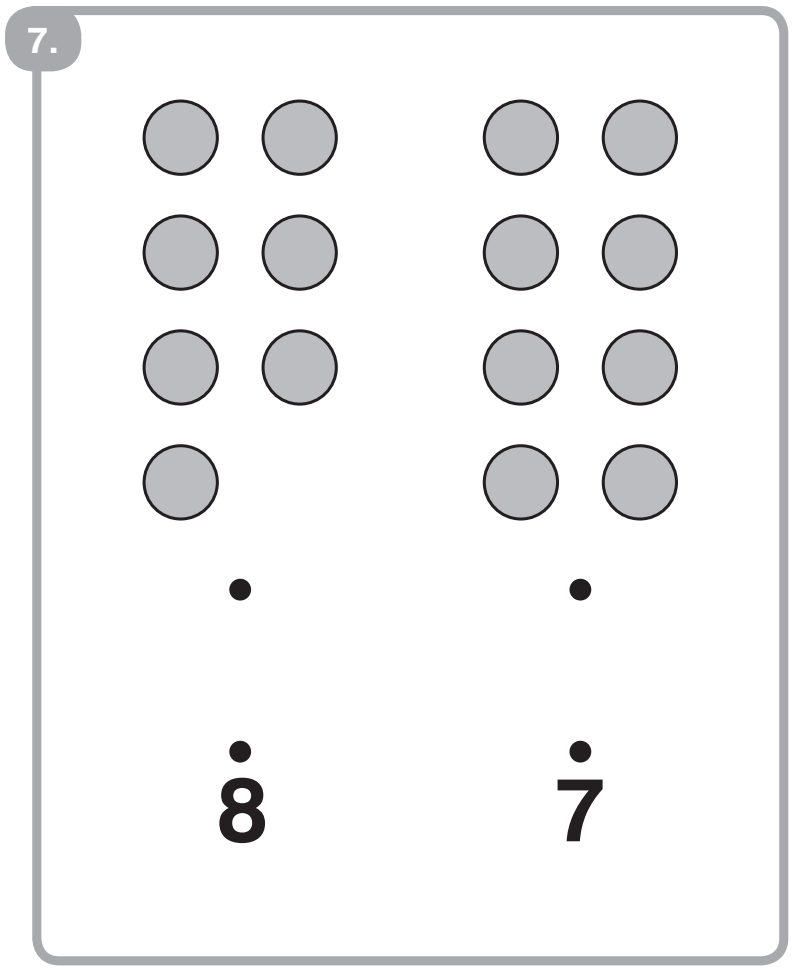

8.

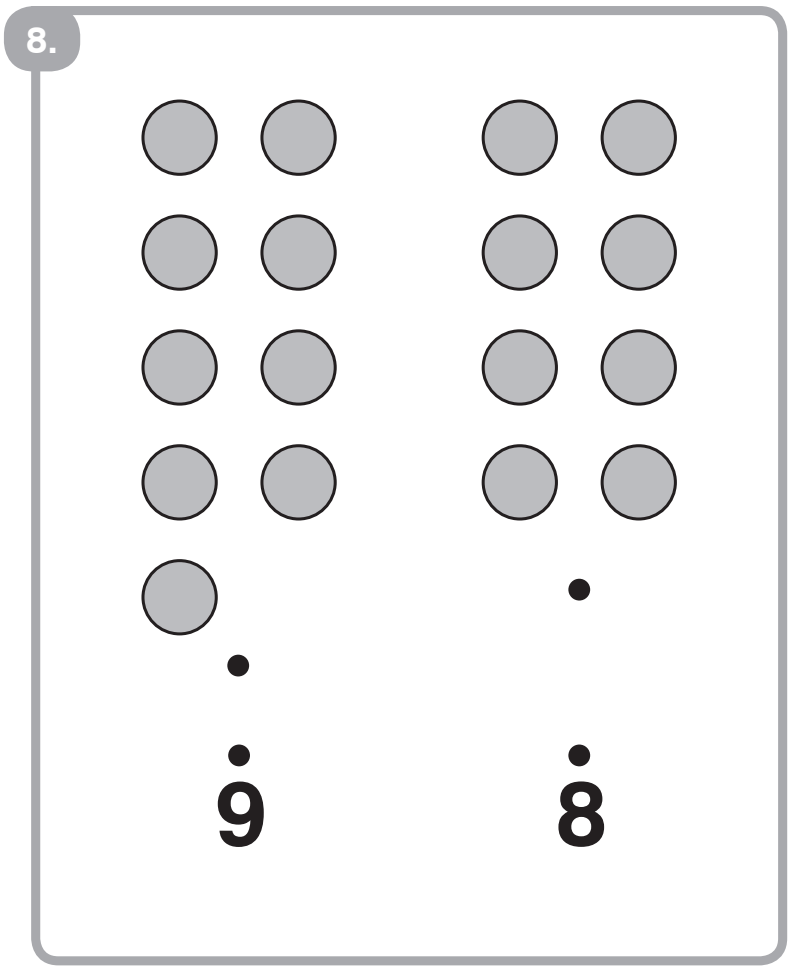

COPYRIGHT © 2017 JUMP MATH: PROHIBIDA LA REPRODUCCIÓN. EDICIÓN EN ESPAÑOL

Nombre _____

☐ **EXTRA:** Une con una línea.

9.

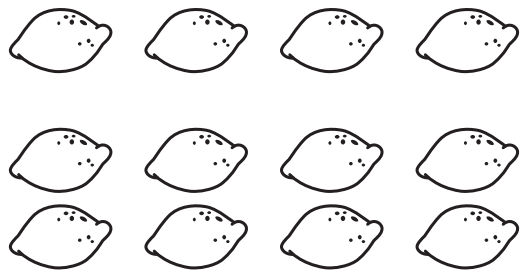

• 8

• 4

10.

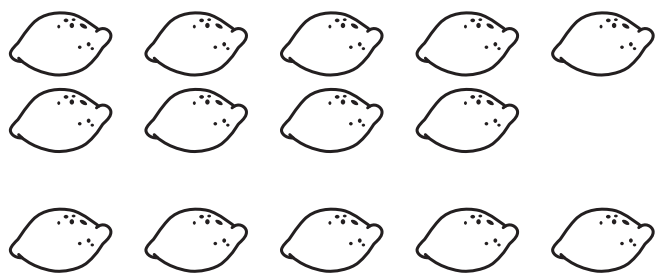

• 9

• 5

11.

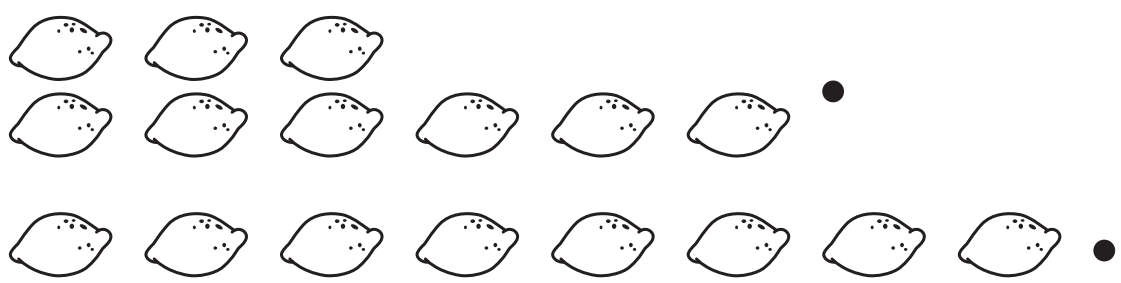

• 8

• 9

12.

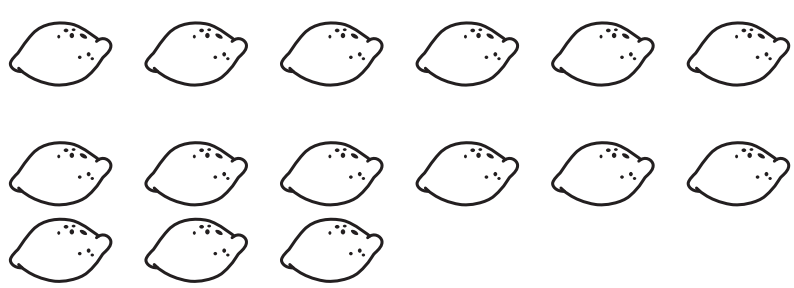

• 6

• 9

COPYRIGHT © 2017 JUMP MATH: PROHIBIDA LA REPRODUCCIÓN. EDICIÓN EN ESPAÑOL

Escribir el 8 y el 9

☐ Repasa.

1.

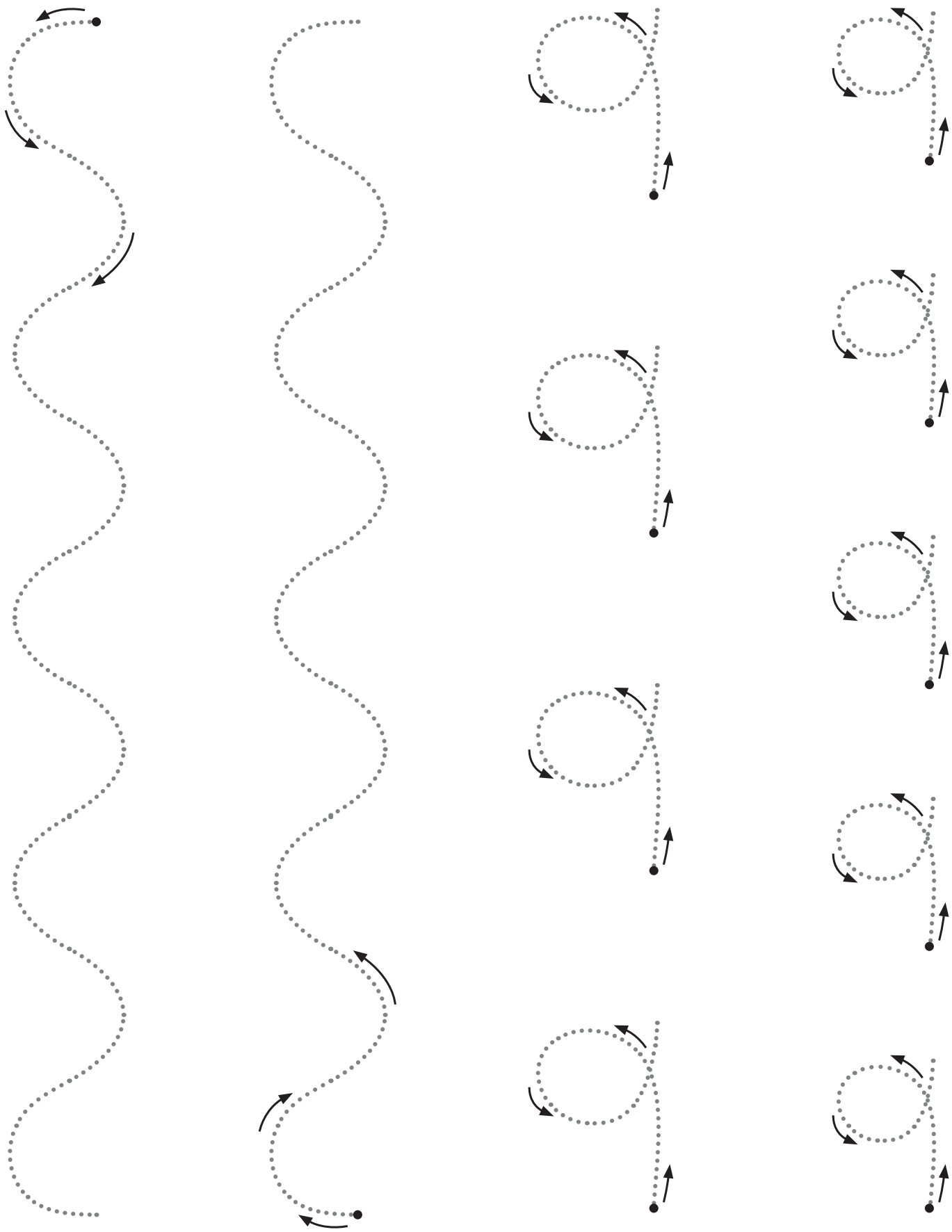

COPYRIGHT © 2017 JUMP MATH: PROHIBIDA LA REPRODUCCIÓN. EDICIÓN EN ESPAÑOL

Nombre _____

☐ Repasa.

2.

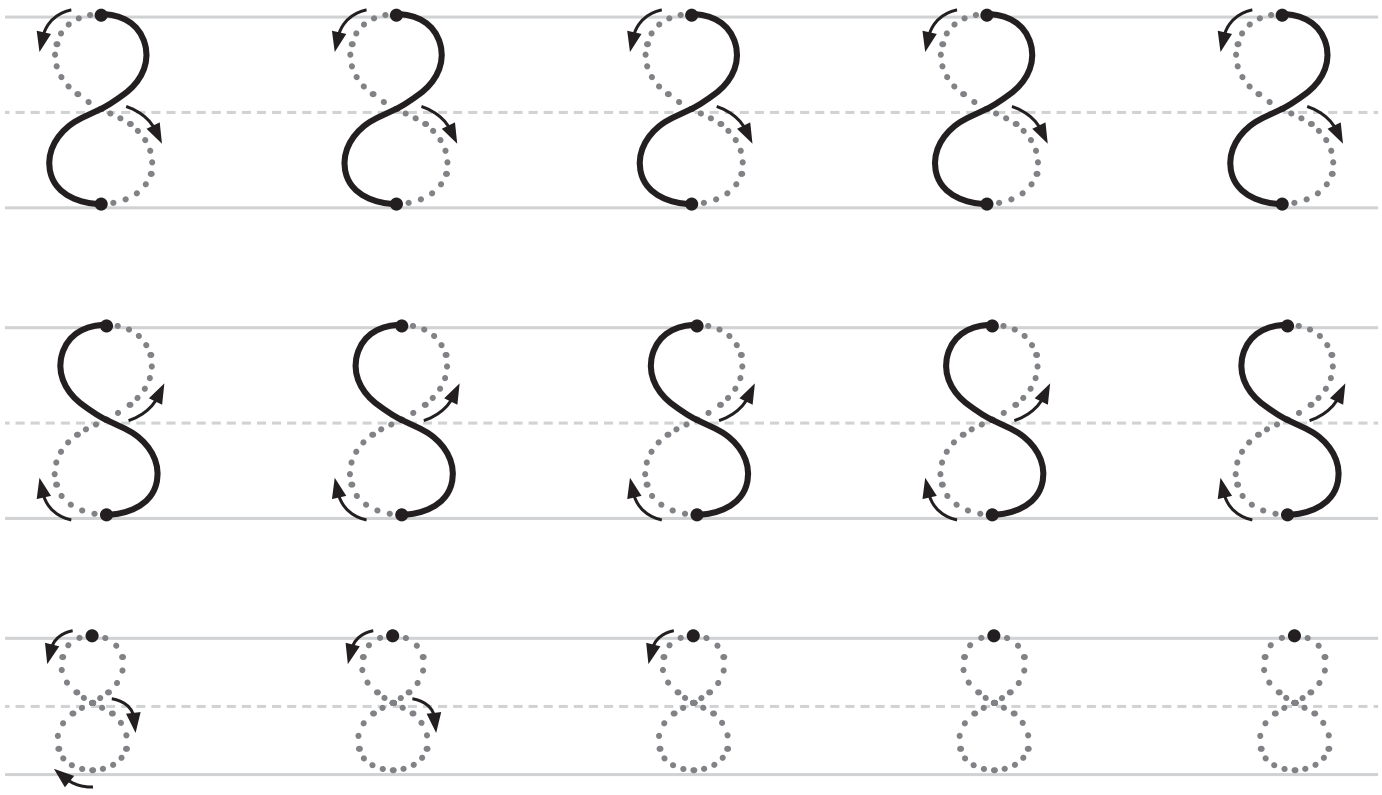

3.

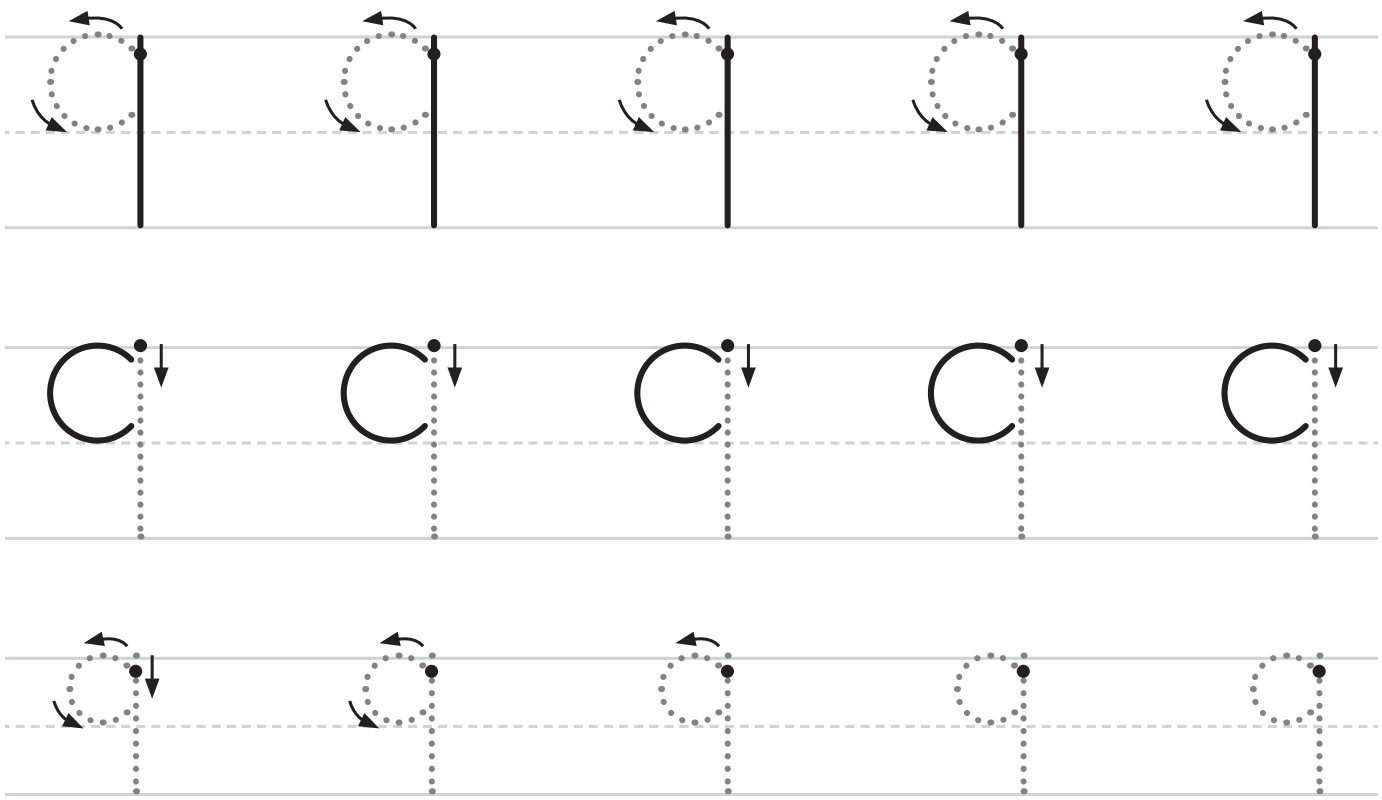

COPYRIGHT © 2017 JUMP MATH: PROHIBIDA LA REPRODUCCIÓN. EDICIÓN EN ESPAÑOL

¿Cuántos?

☐ Cuenta. Rodea el número.

1.

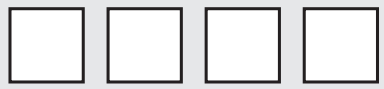

1 2 3 4 5 6 7 8 9 10

2.

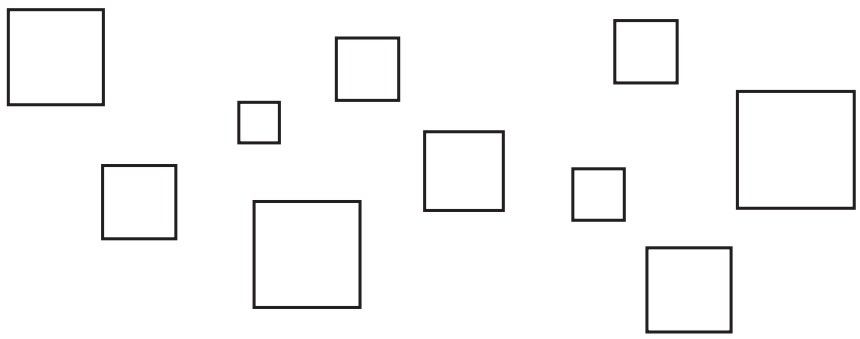

1 2 3 4 5 6 7 8 9 10

3.

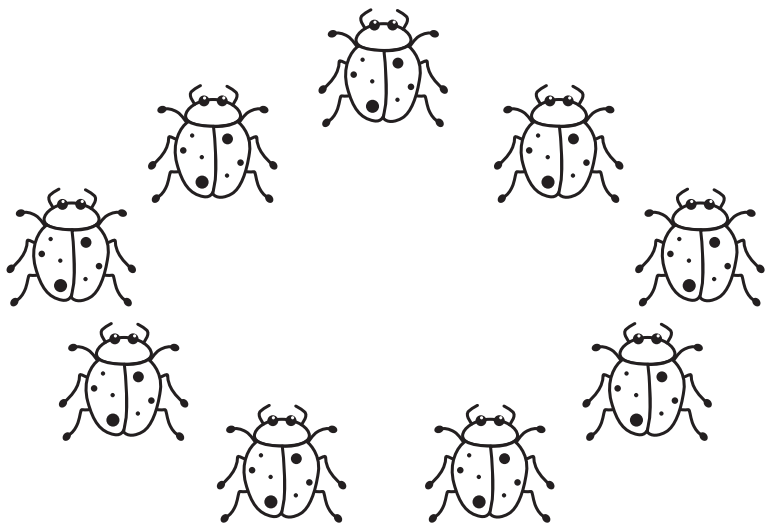

1 2 3 4 5 6 7 8 9 10

COPYRIGHT © 2017 JUMP MATH: PROHIBIDA LA REPRODUCCIÓN. EDICIÓN EN ESPAÑOL

Nombre _____

¿Cuántos?

☐ Cuenta. Rodea el número.

4.

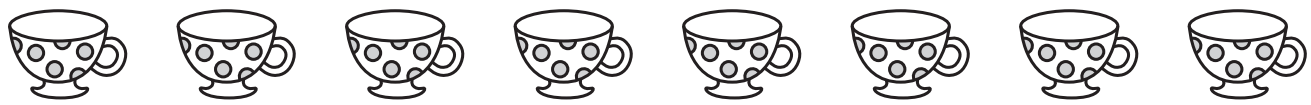

1 2 3 4 5 6 7 8 9 10

5.

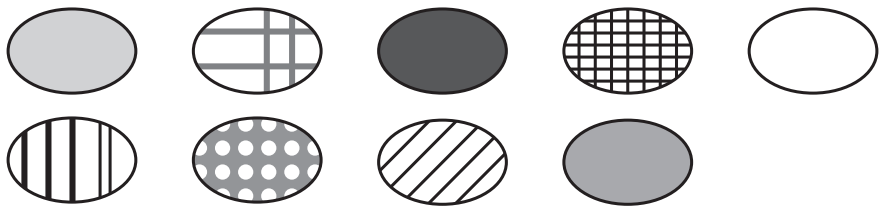

1 2 3 4 5 6 7 8 9 10

6.

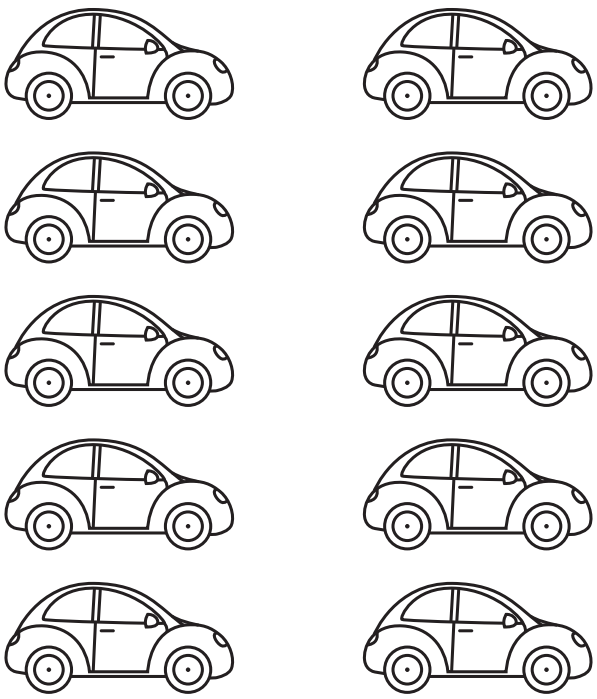

1 2 3 4 5 6 7 8 9 10

COPYRIGHT © 2017 JUMP MATH: PROHIBIDA LA REPRODUCCIÓN. EDICIÓN EN ESPAÑOL

☐ Cuenta y tacha.

7.

5

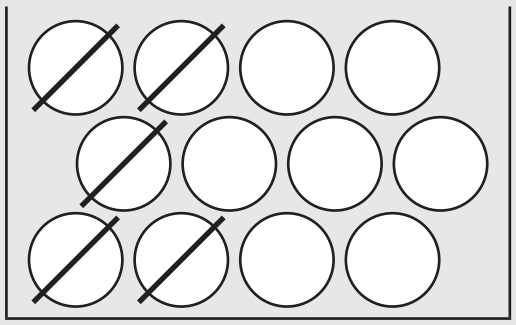

8.

8

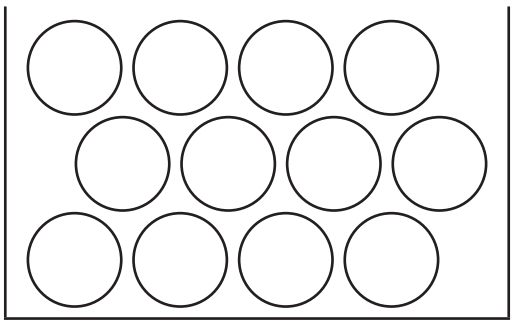

9.

7

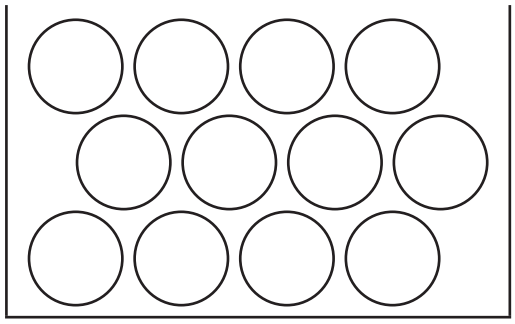

10.

9

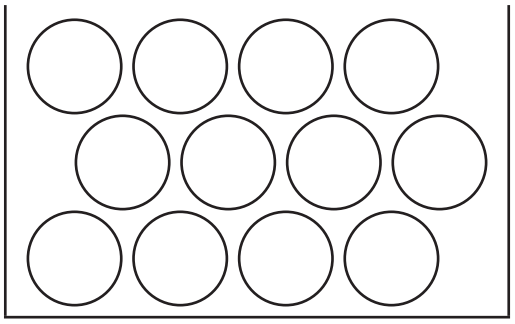

11.

10

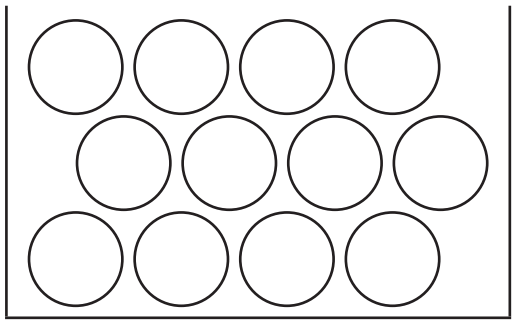

12.

6

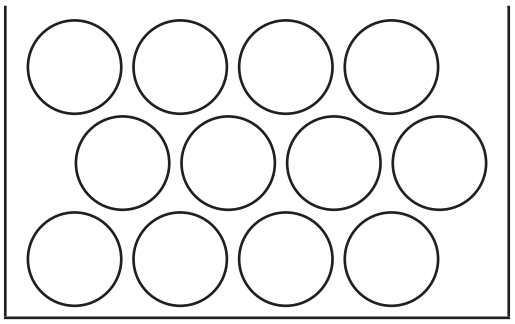

COPYRIGHT © 2017 JUMP MATH: PROHIBIDA LA REPRODUCCIÓN. EDICIÓN EN ESPAÑOL

Nombre _____

CCInf-33 El número 10

☐ Une con una línea.

1.

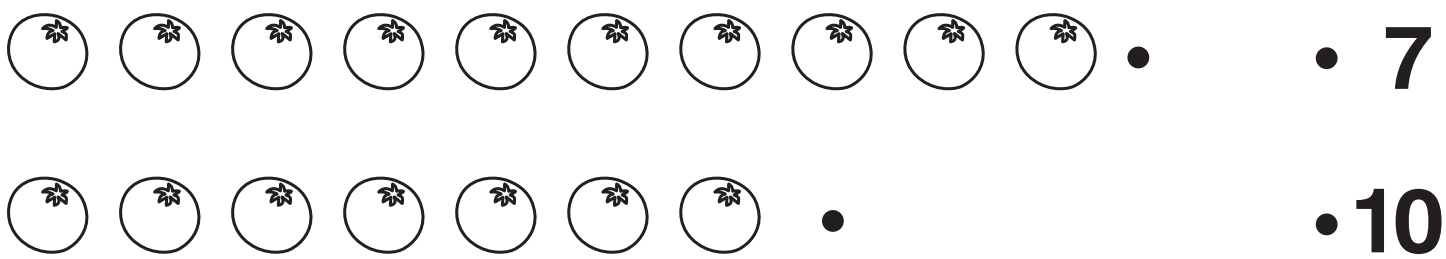

2.

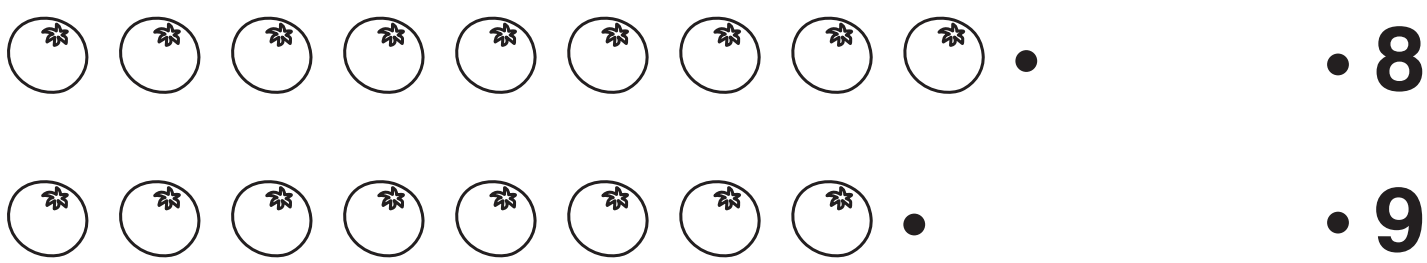

3.

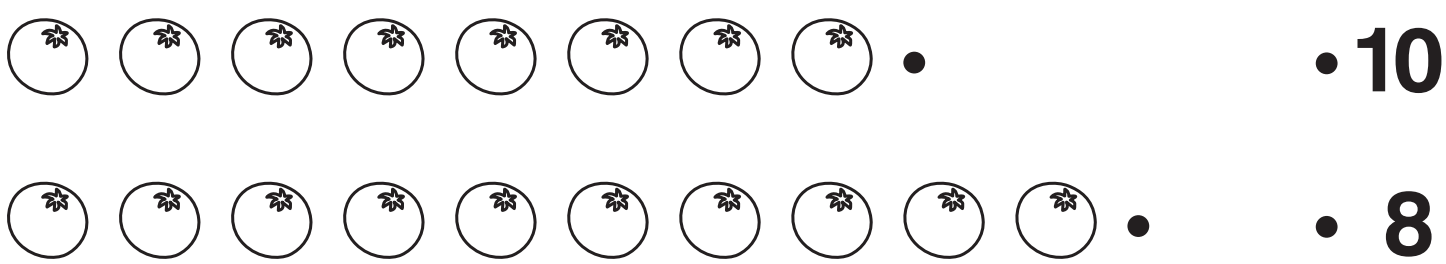

4.

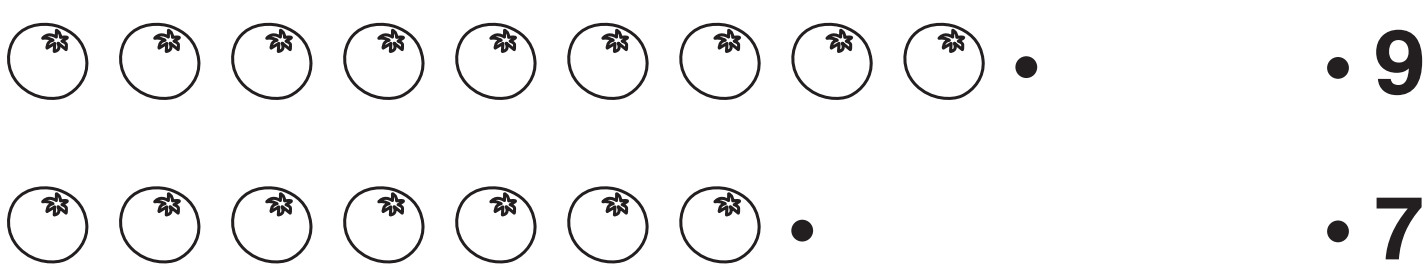

COPYRIGHT © 2017 JUMP MATH: PROHIBIDA LA REPRODUCCIÓN. EDICIÓN EN ESPAÑOL

☐ Une con una línea.

5.

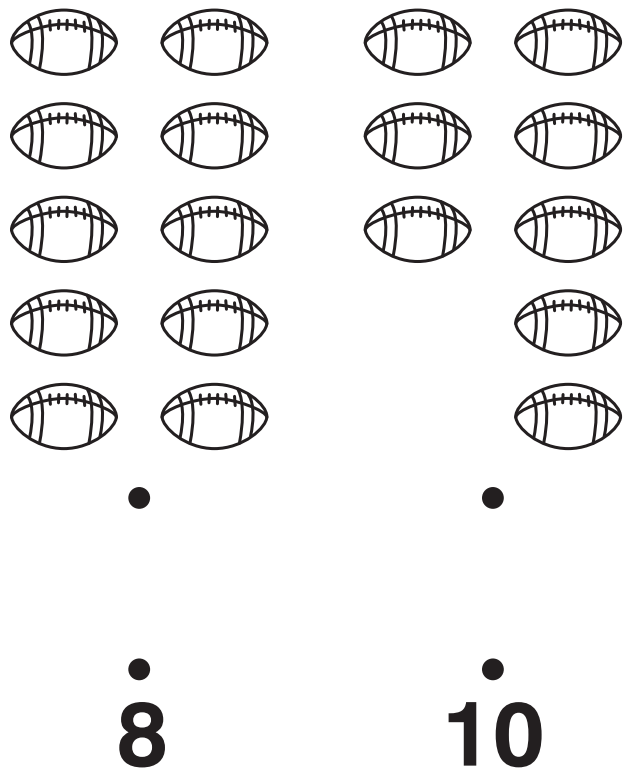

6.

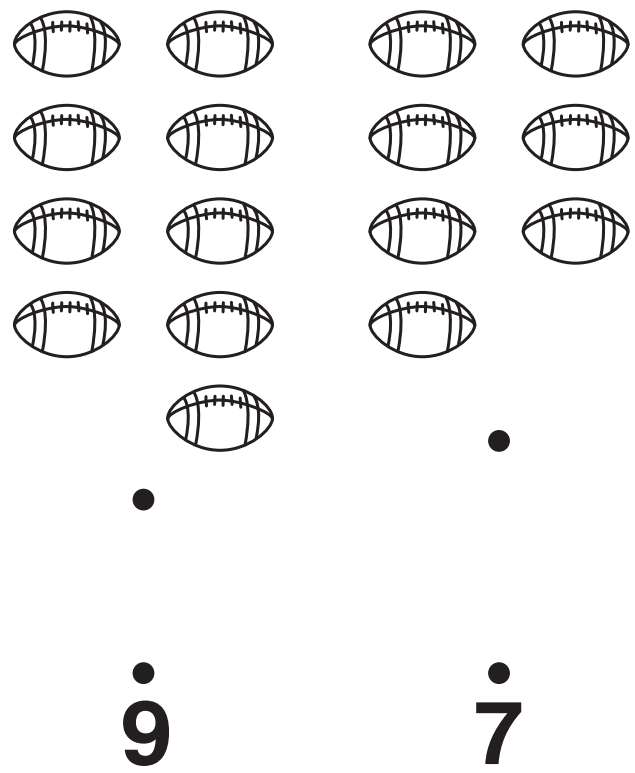

7.

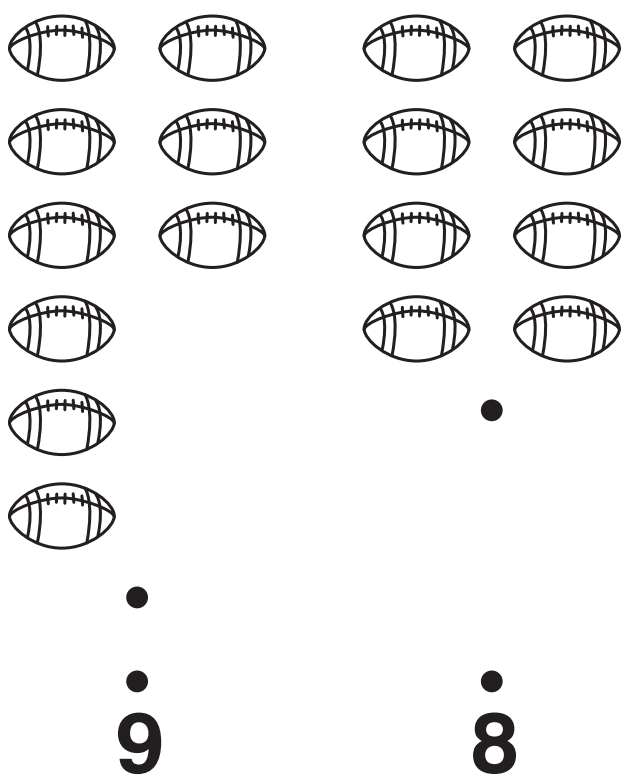

8.

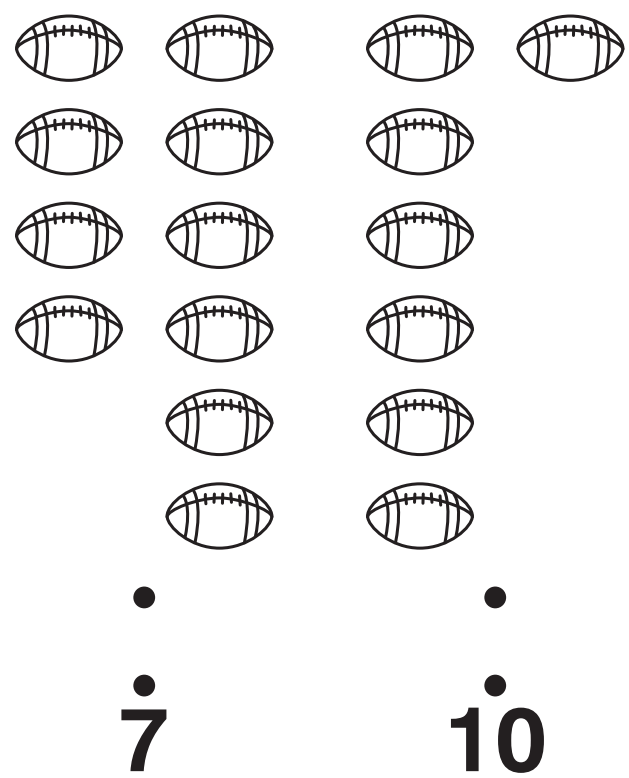

COPYRIGHT © 2017 JUMP MATH: PROHIBIDA LA REPRODUCCIÓN. EDICIÓN EN ESPAÑOL

Nombre _____

CCInf-34 Escribir el 10

☐ Repasa.

1.

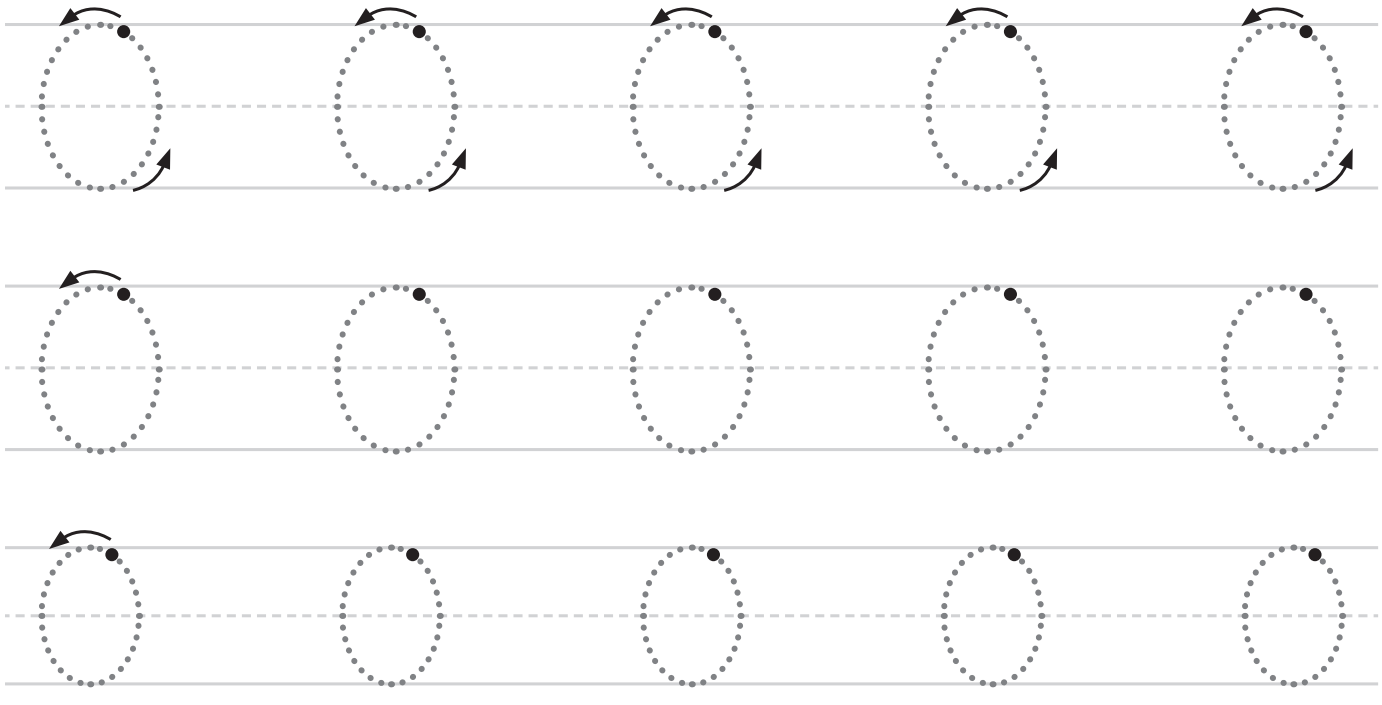

2.

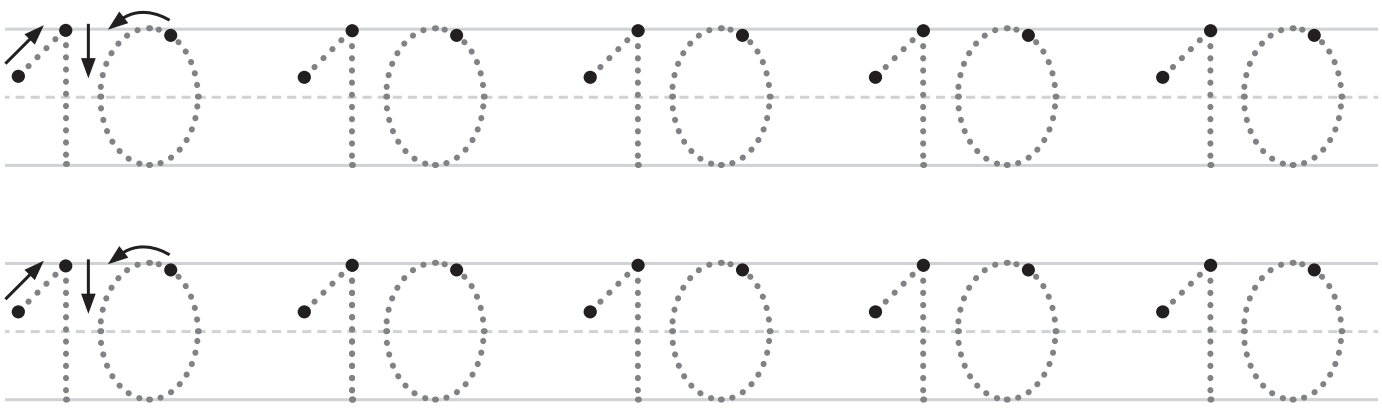

☐ Escribe el 10.

3.

COPYRIGHT © 2017 JUMP MATH: PROHIBIDA LA REPRODUCCIÓN. EDICIÓN EN ESPAÑOL

☐ Repasa.

4.

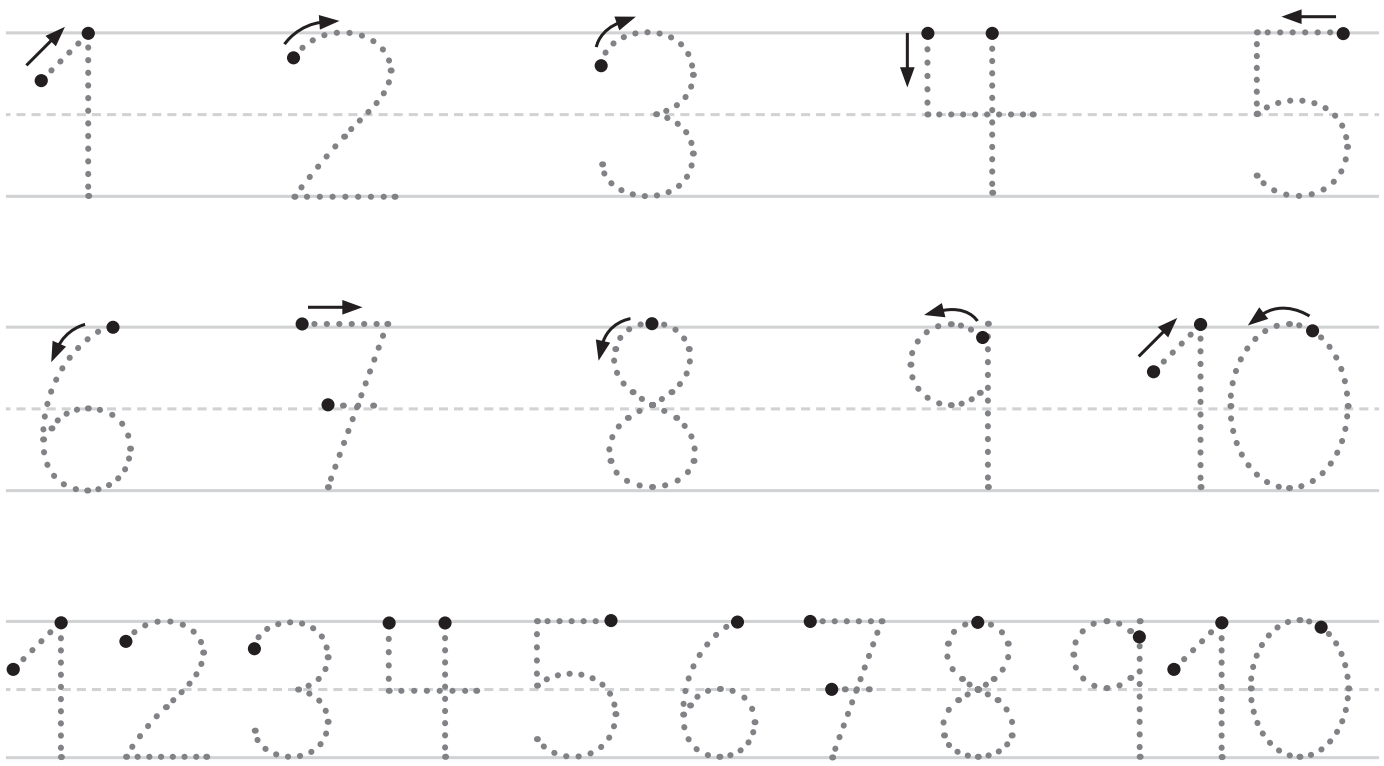

5.

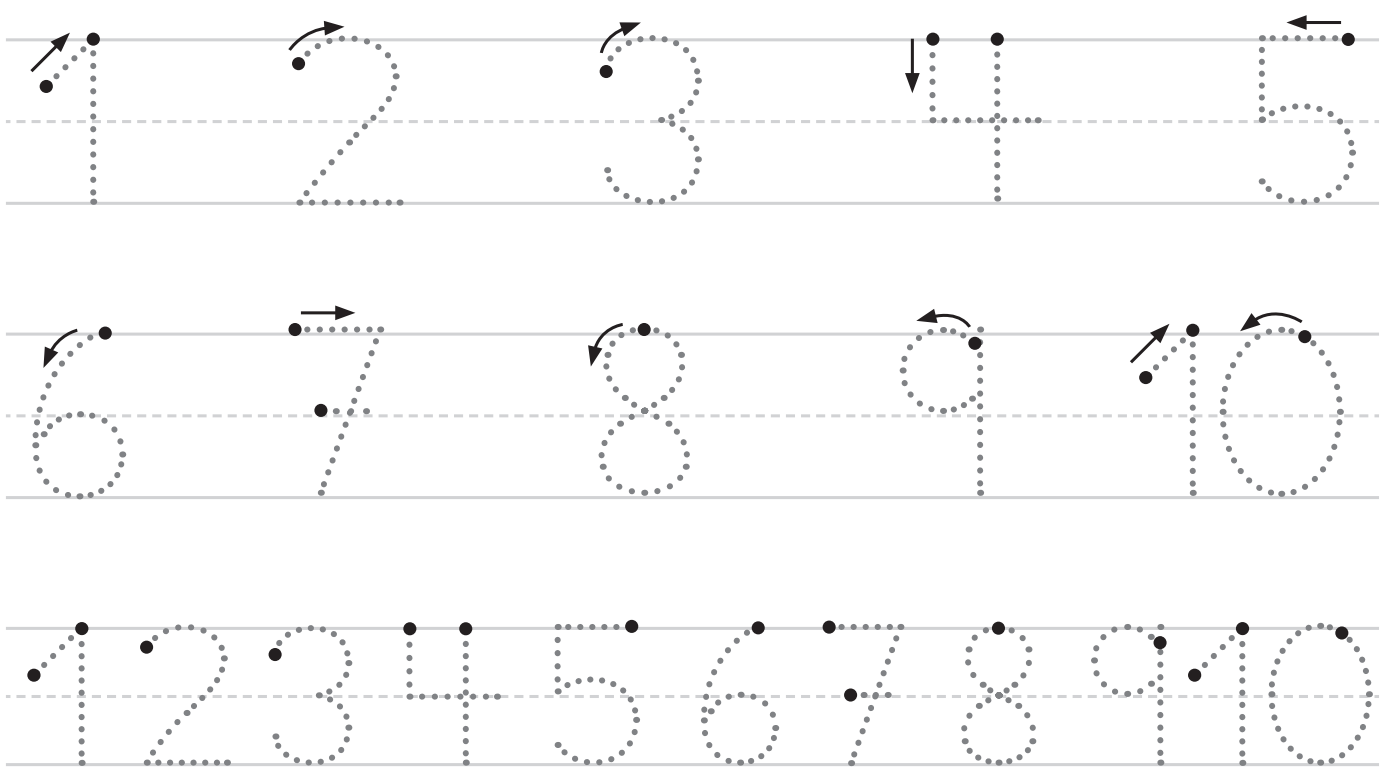

COPYRIGHT © 2017 JUMP MATH: PROHIBIDA LA REPRODUCCIÓN. EDICIÓN EN ESPAÑOL

Nombre _____

CCInf-35 Repaso de 0 a 10

☐ Repasa.

☐ Colorea el número de cuadrados.

1.

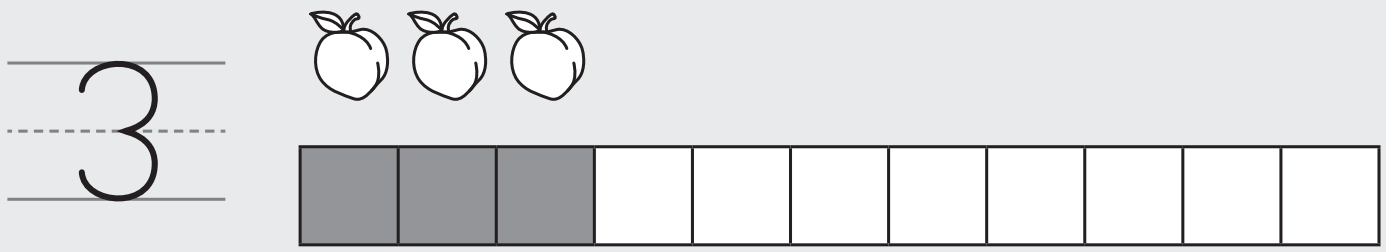

2.

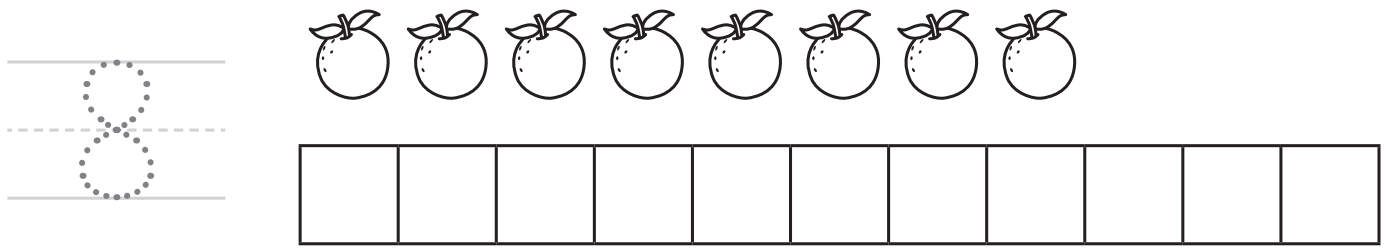

3.

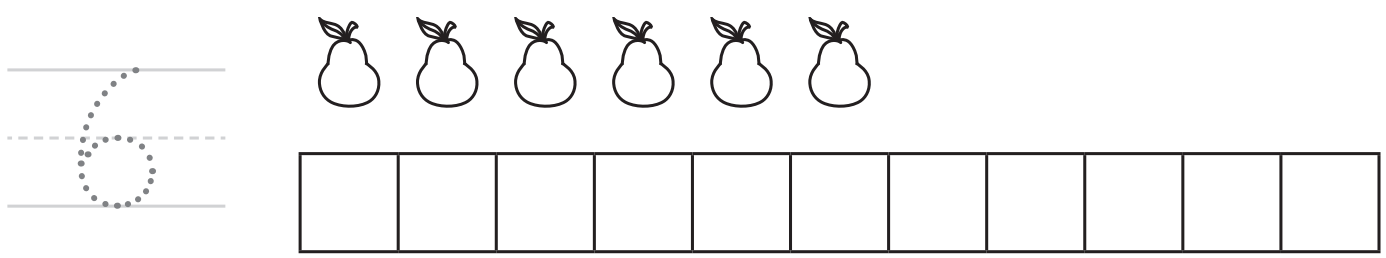

4.

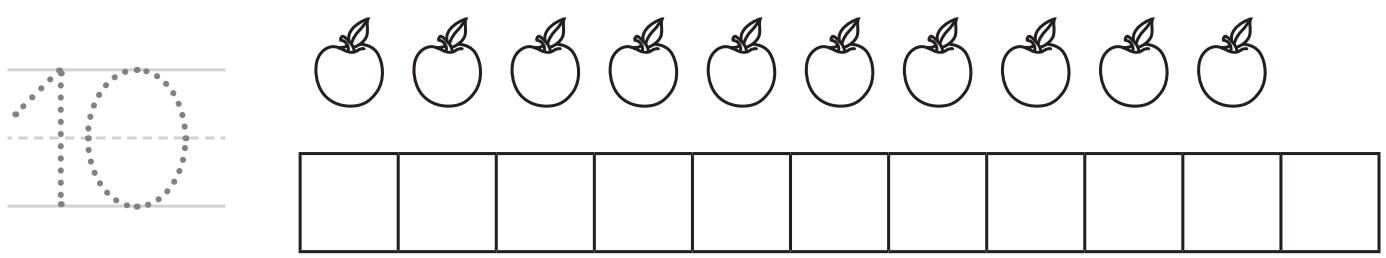

COPYRIGHT © 2017 JUMP MATH: PROHIBIDA LA REPRODUCCIÓN. EDICIÓN EN ESPAÑOL

Nombre _____

CCInf-36 Contar hasta el 50

☐ Repasa.

1.

0 1 2

3 4 5

6 7 8

9 50

2.

☐ Escribe el 4.

3.

COPYRIGHT © 2017 JUMP MATH: PROHIBIDA LA REPRODUCCIÓN. EDICIÓN EN ESPAÑOL

☐ Une con una línea.

☐ Colorea ☺ si es igual. Colorea ☹ si es diferente.

1.

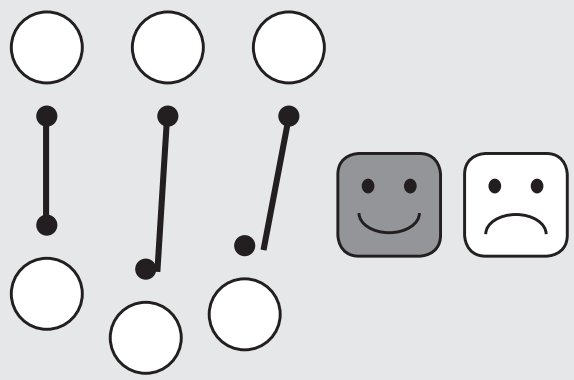

2.

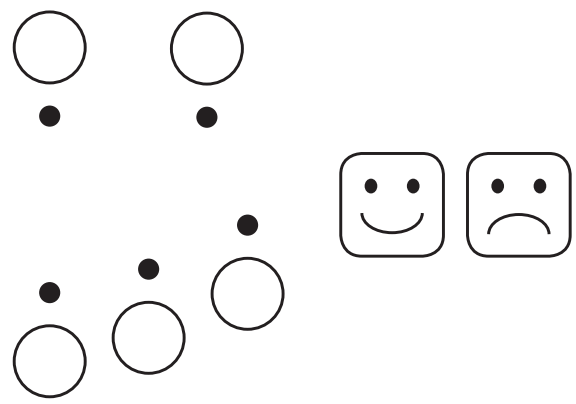

3.

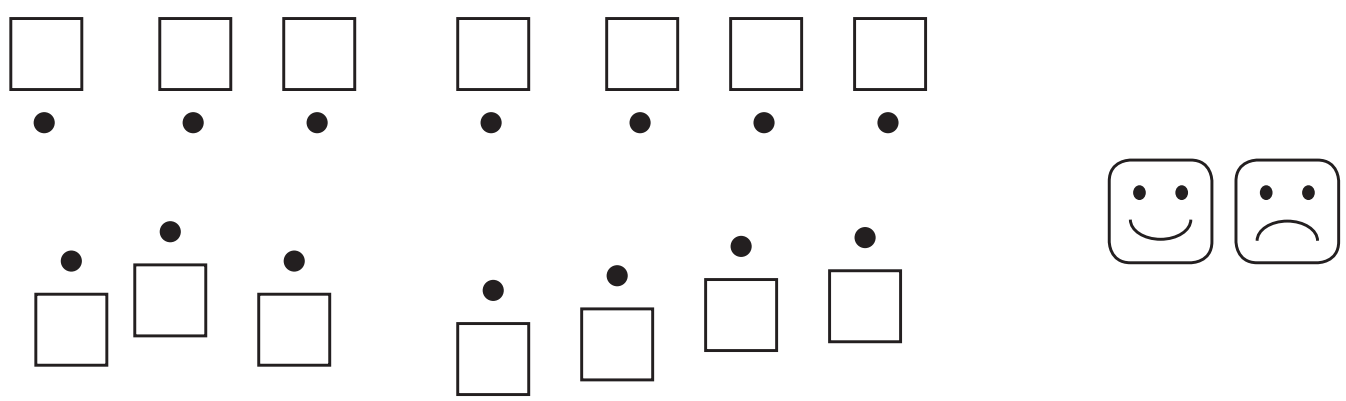

4.

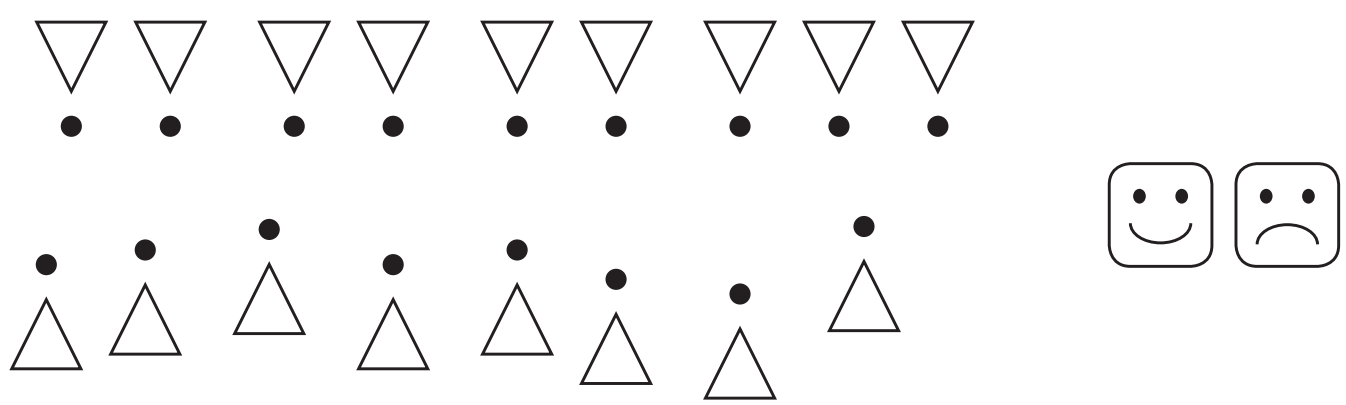

COPYRIGHT © 2017 JUMP MATH: PROHIBIDA LA REPRODUCCIÓN. EDICIÓN EN ESPAÑOL

Nombre _____

☐ Une con una línea.

☐ Colorea ☺ si es igual. Colorea ☹ si es diferente.

5.

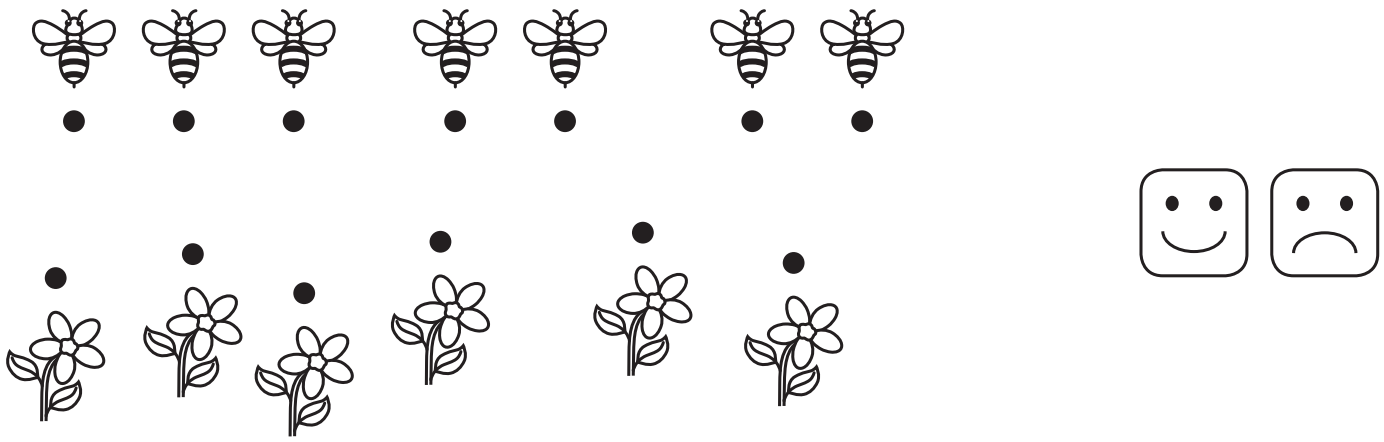

6.

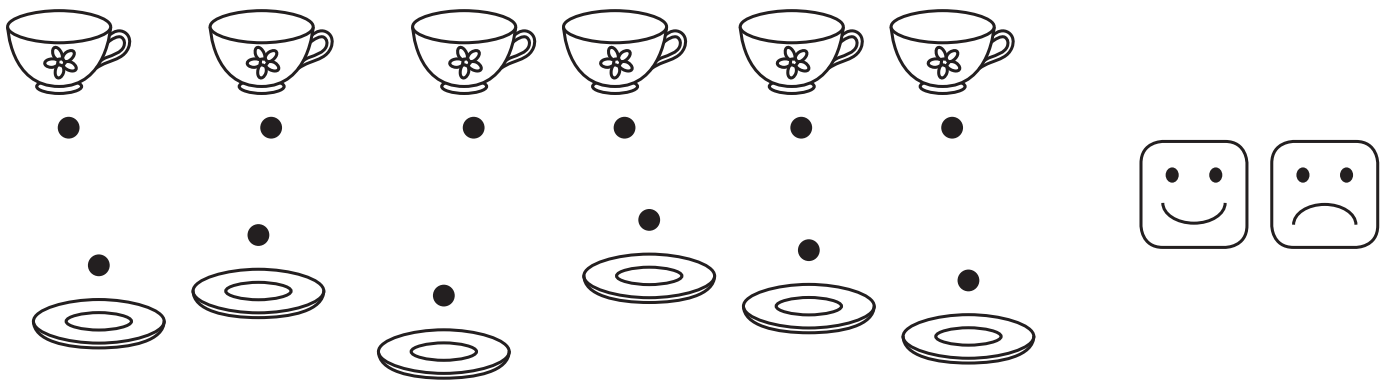

7.

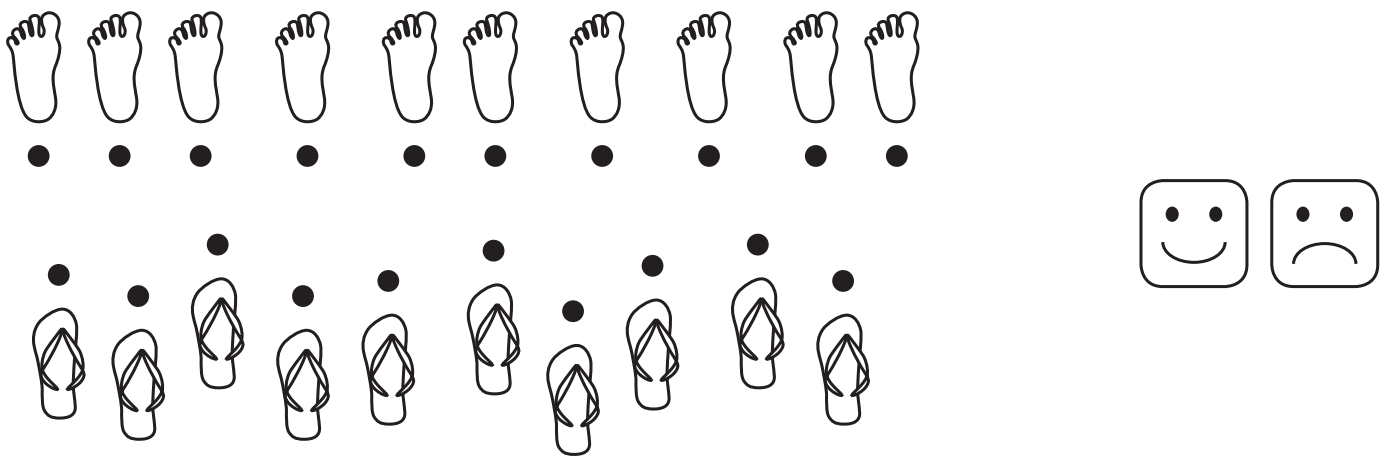

COPYRIGHT © 2017 JUMP MATH: PROHIBIDA LA REPRODUCCIÓN. EDICIÓN EN ESPAÑOL

☐ Cuenta. Rodea el número.

☐ Colorea ☺ si es igual. Colorea ☹ si es diferente.

8.

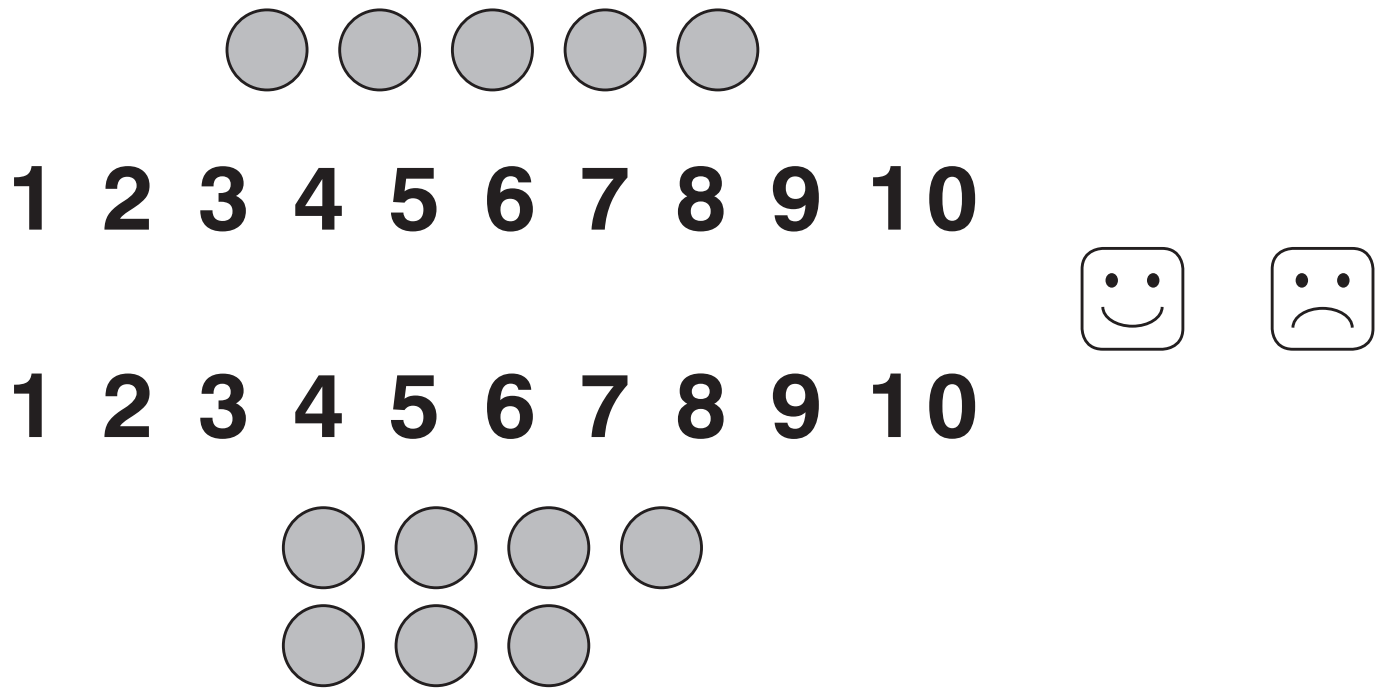

9.

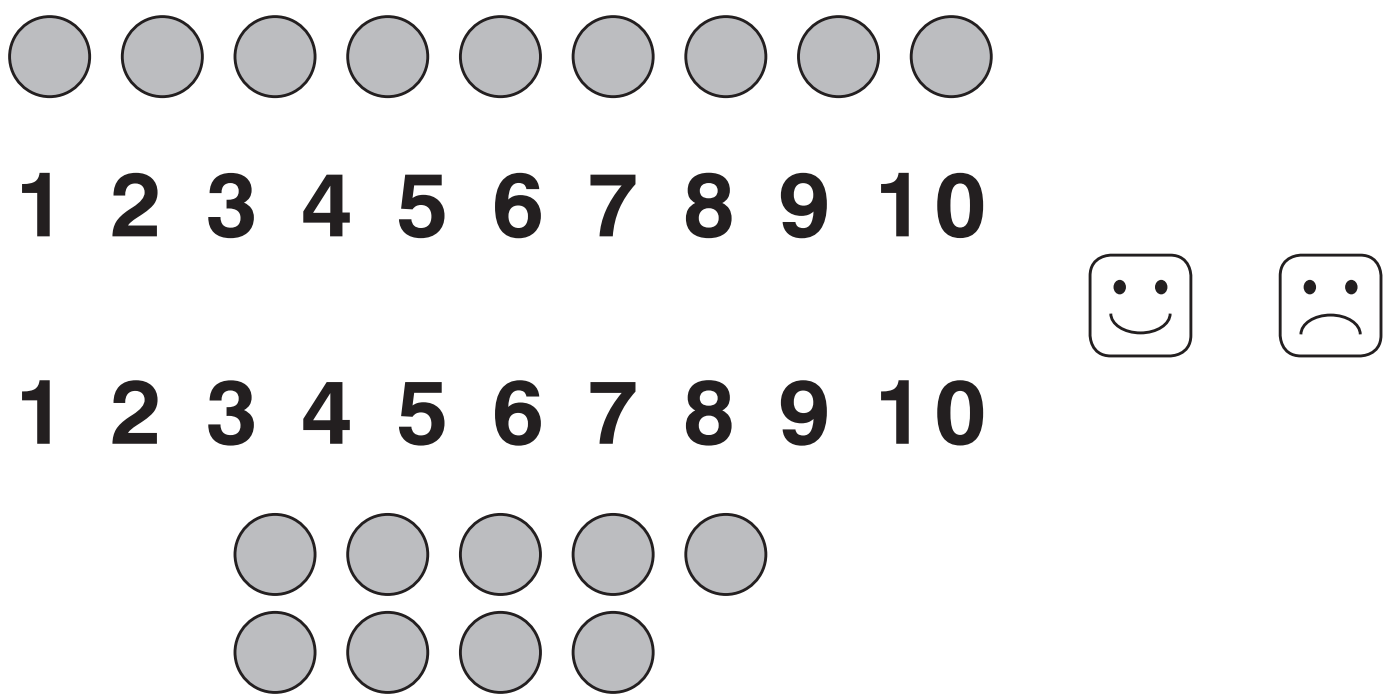

COPYRIGHT © 2017 JUMP MATH: PROHIBIDA LA REPRODUCCIÓN. EDICIÓN EN ESPAÑOL

Nombre _____

☐ Cuenta. Rodea el número.

☐ Colorea ☺ si es igual. Colorea ☹ si es diferente.

10.

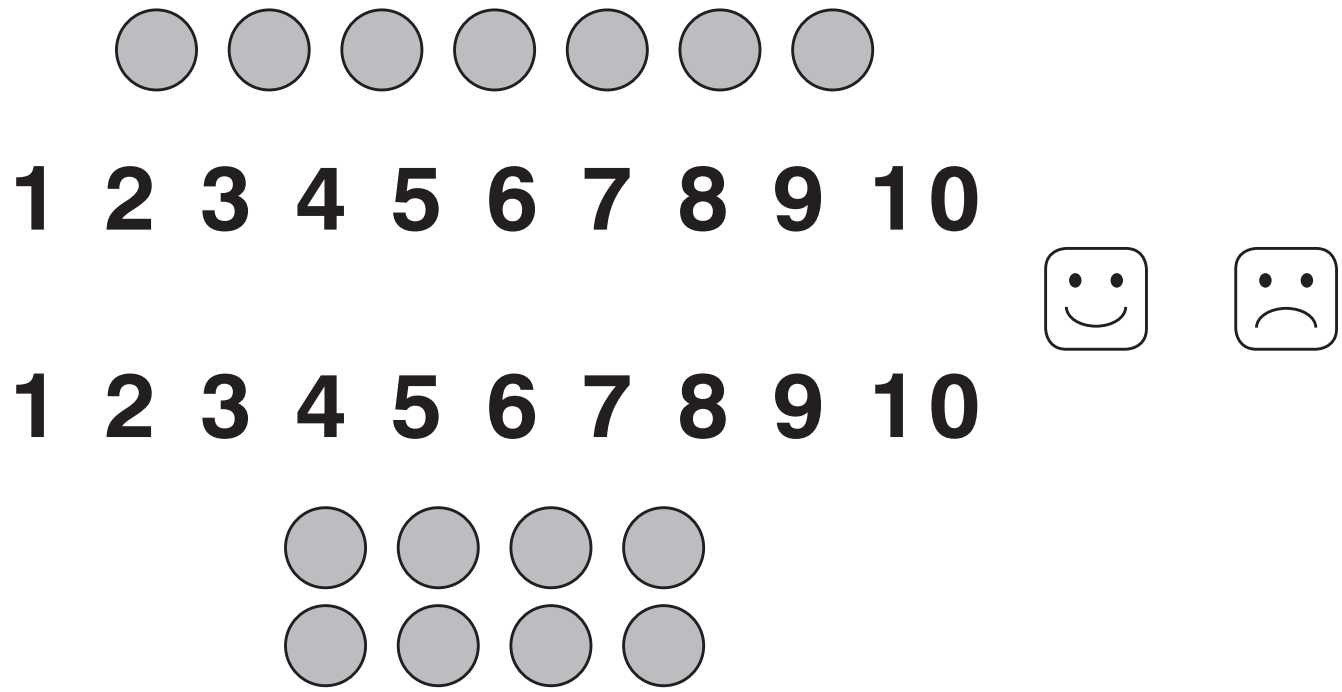

11.

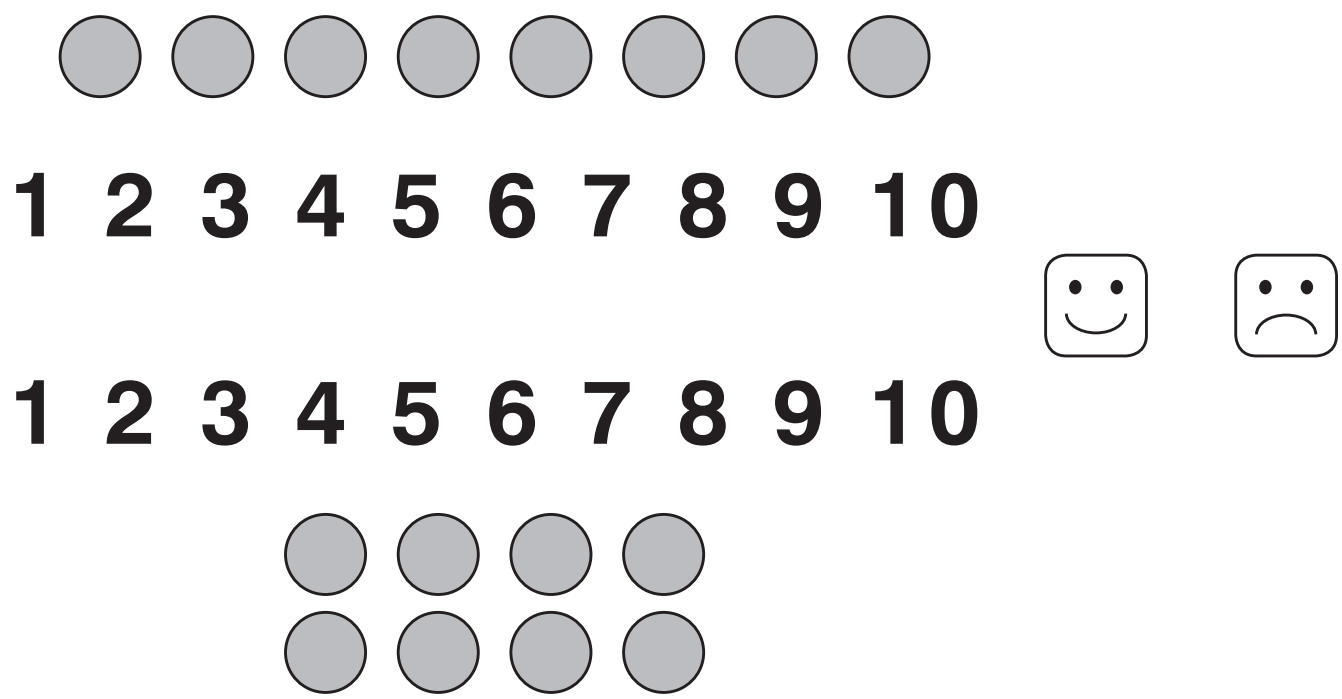

COPYRIGHT © 2017 JUMP MATH: PROHIBIDA LA REPRODUCCIÓN. EDICIÓN EN ESPAÑOL

☐ Cuenta. Rodea el número.

☐ Colorea ☺ si es igual. Colorea ☹ si es diferente.

12.

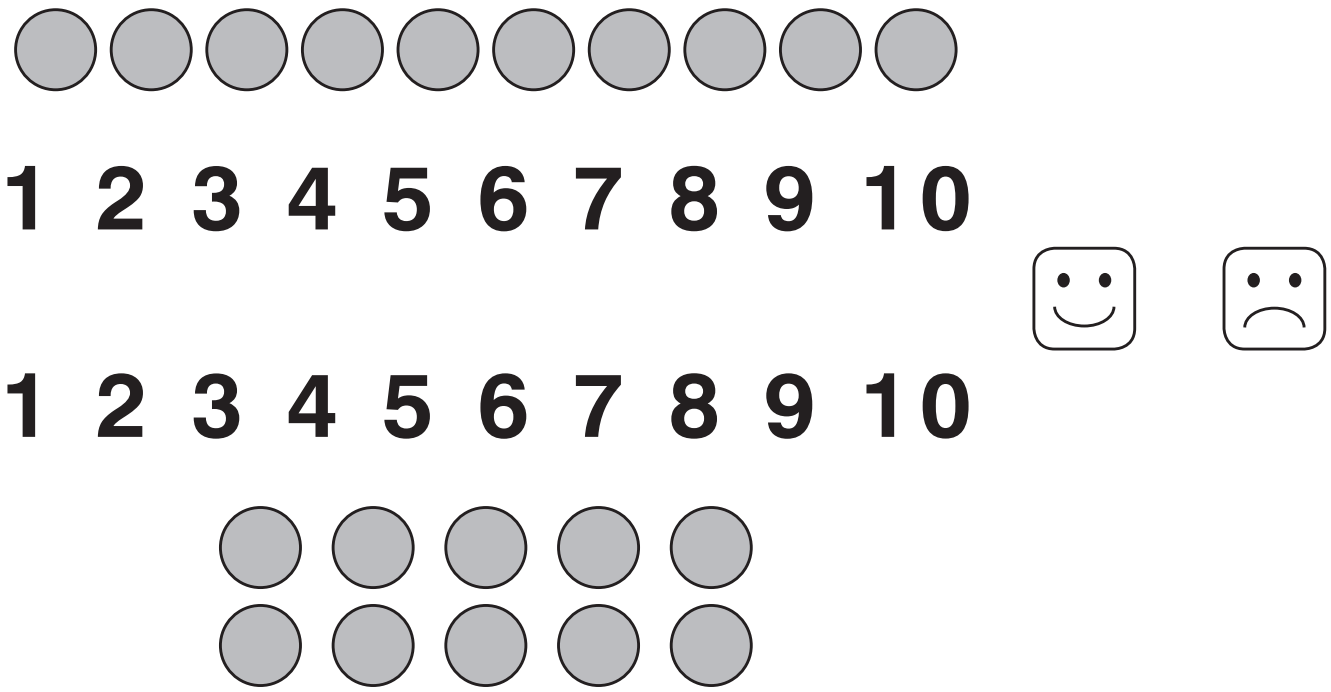

13.

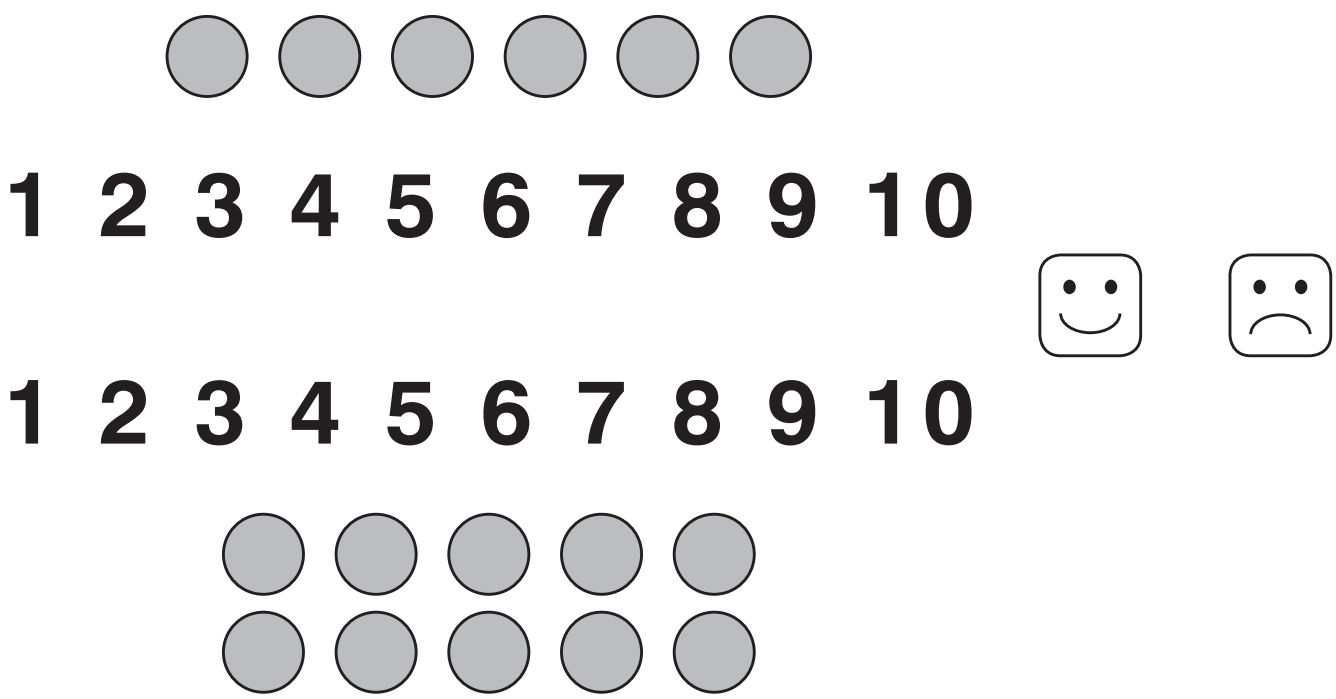

COPYRIGHT © 2017 JUMP MATH: PROHIBIDA LA REPRODUCCIÓN. EDICIÓN EN ESPAÑOL

Nombre _____

☐ Cuenta. Rodea el número.

☐ Colorea ☺ si es igual. Colorea ☹ si es diferente.

14.

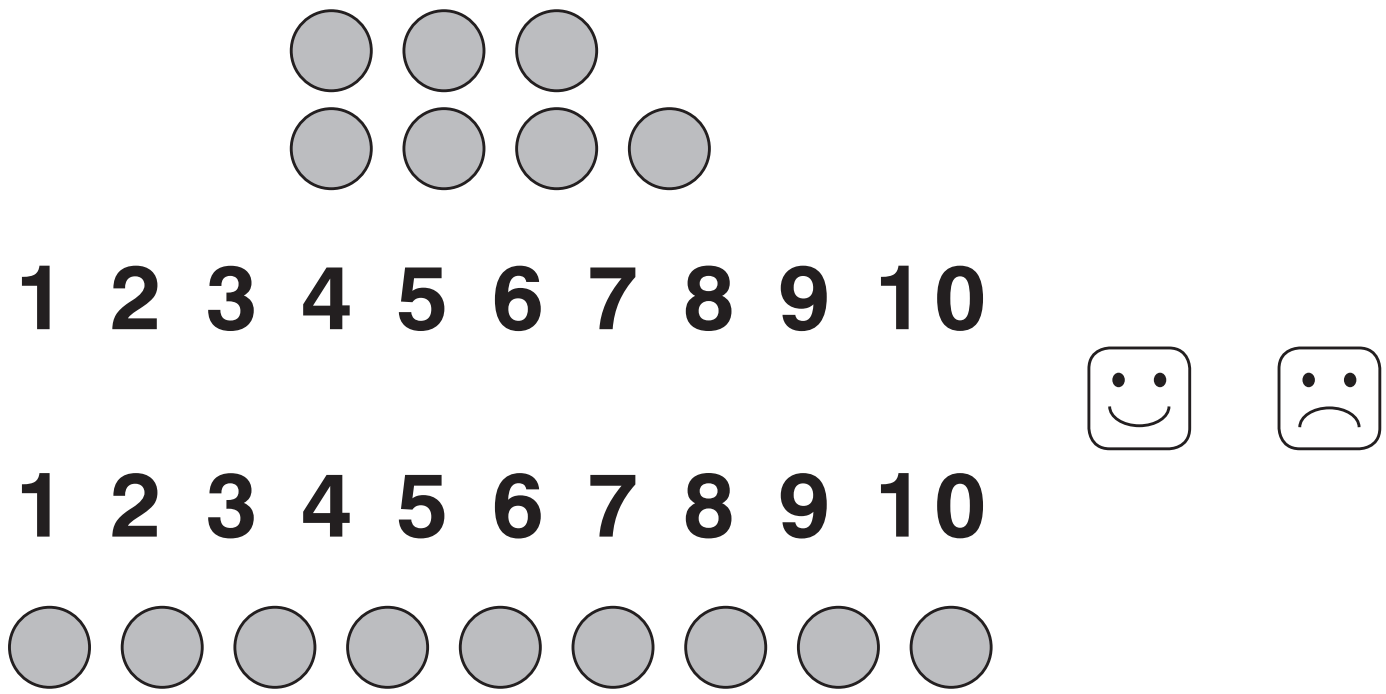

15. EXTRA

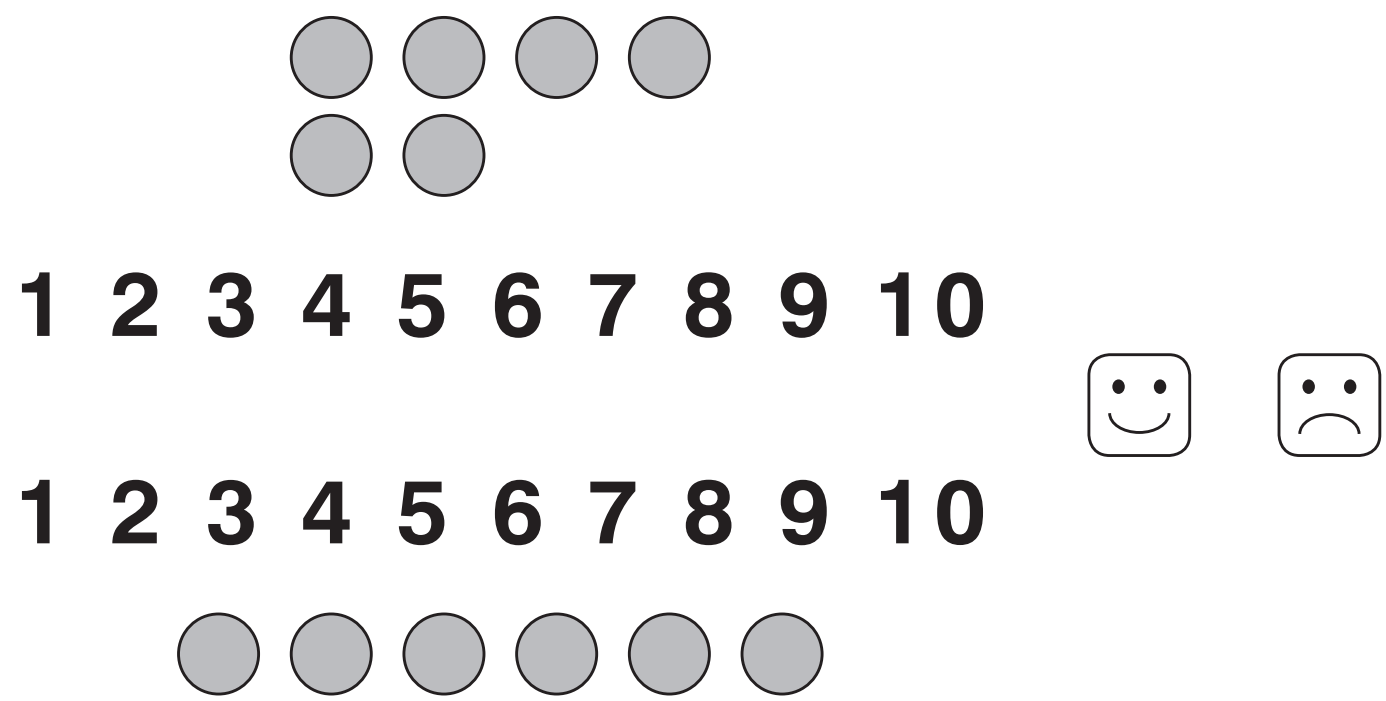

COPYRIGHT © 2017 JUMP MATH: PROHIBIDA LA REPRODUCCIÓN. EDICIÓN EN ESPAÑOL

☐ Une con una línea.

☐ Colorea el ☼ del grupo que tiene más elementos.

1.

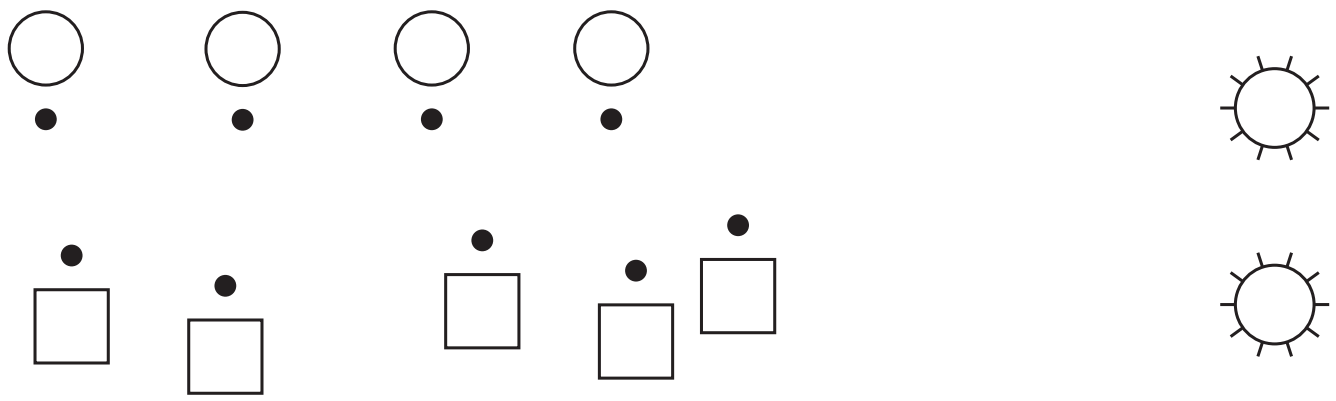

2.

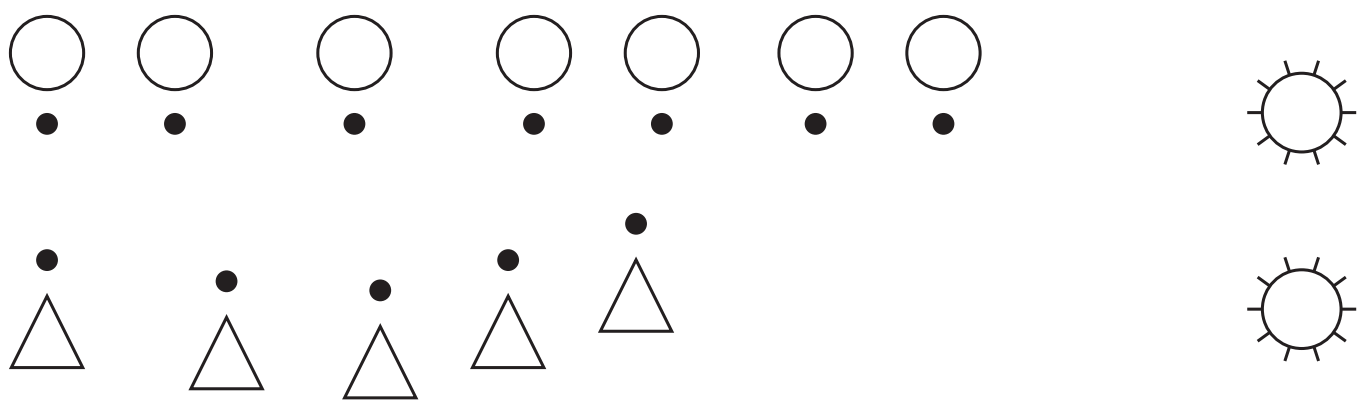

3.

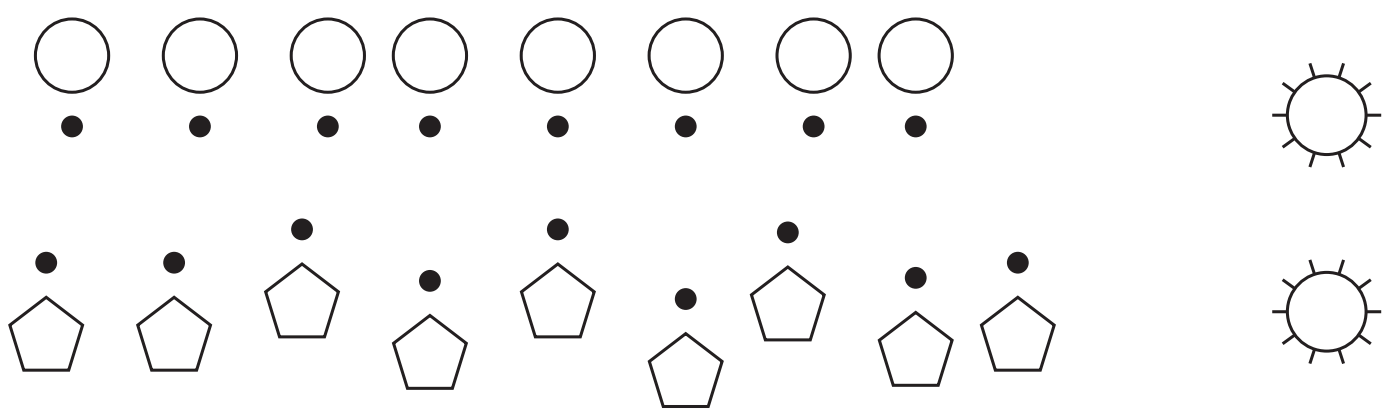

COPYRIGHT © 2017 JUMP MATH: PROHIBIDA LA REPRODUCCIÓN. EDICIÓN EN ESPAÑOL

Nombre _____

☐ Une con una línea.

☐ Colorea el ☼ del grupo que tiene más elementos.

4.

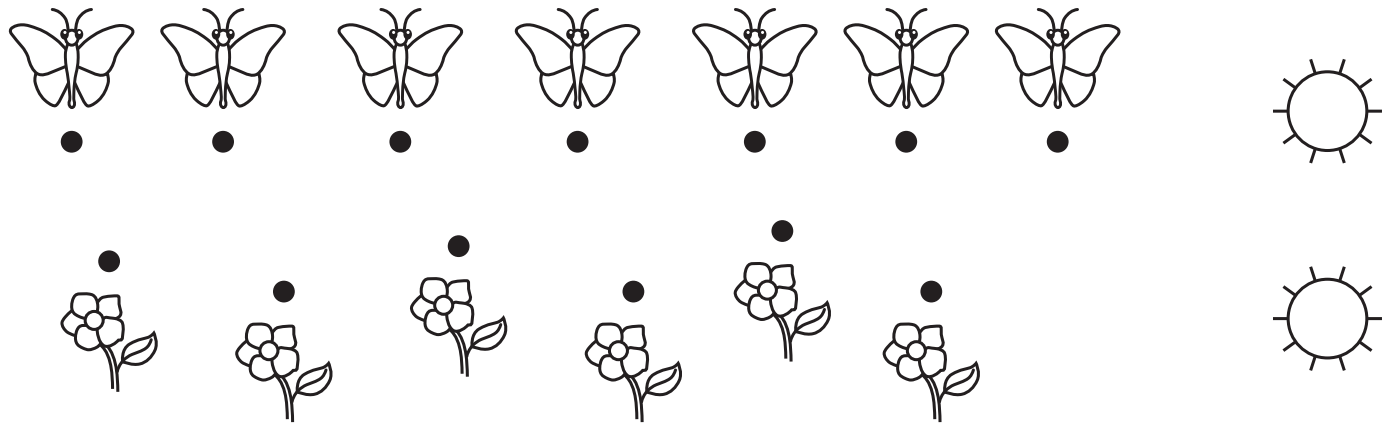

5.

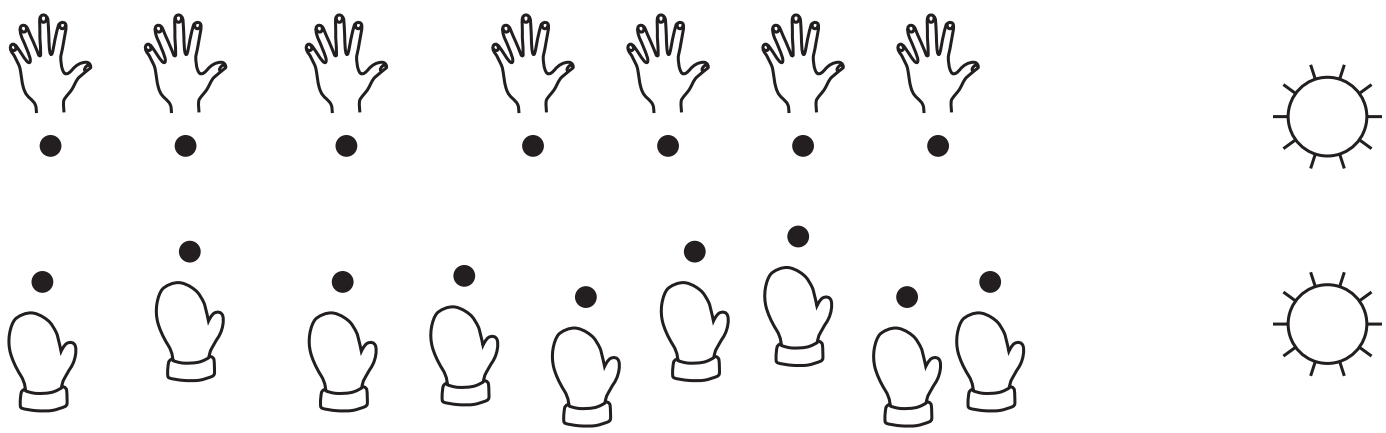

6.

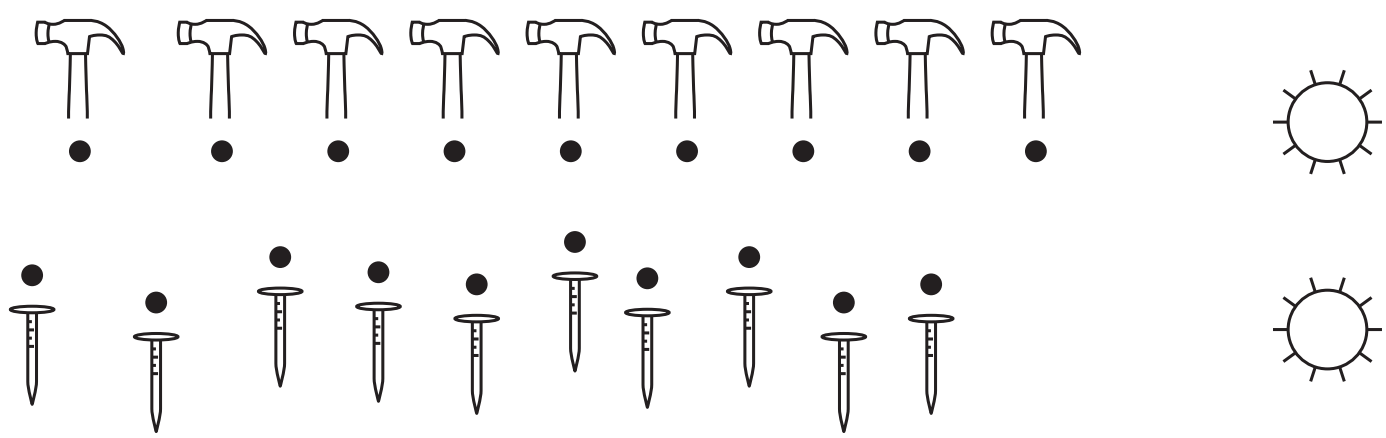

COPYRIGHT © 2017 JUMP MATH: PROHIBIDA LA REPRODUCCIÓN. EDICIÓN EN ESPAÑOL

☐ Cuenta. Rodea el número.

☐ Colorea el ☼ del número mayor.

7.

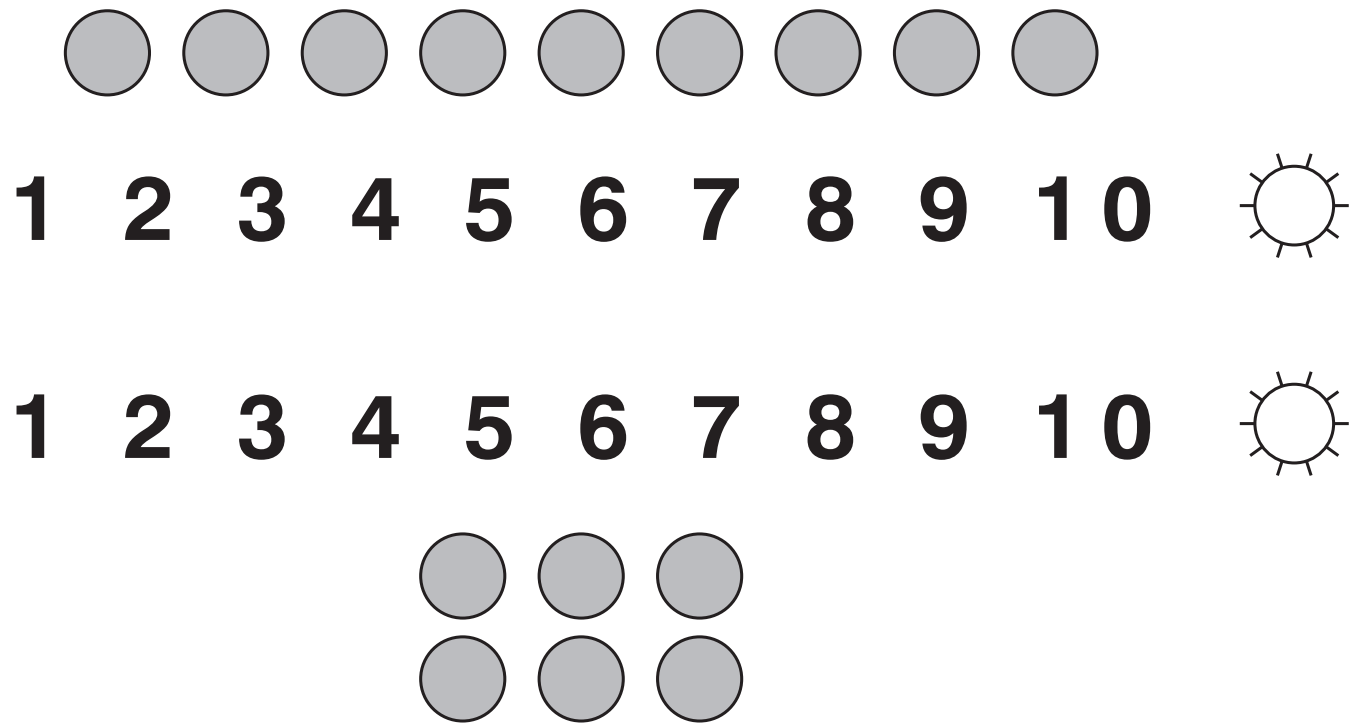

8.

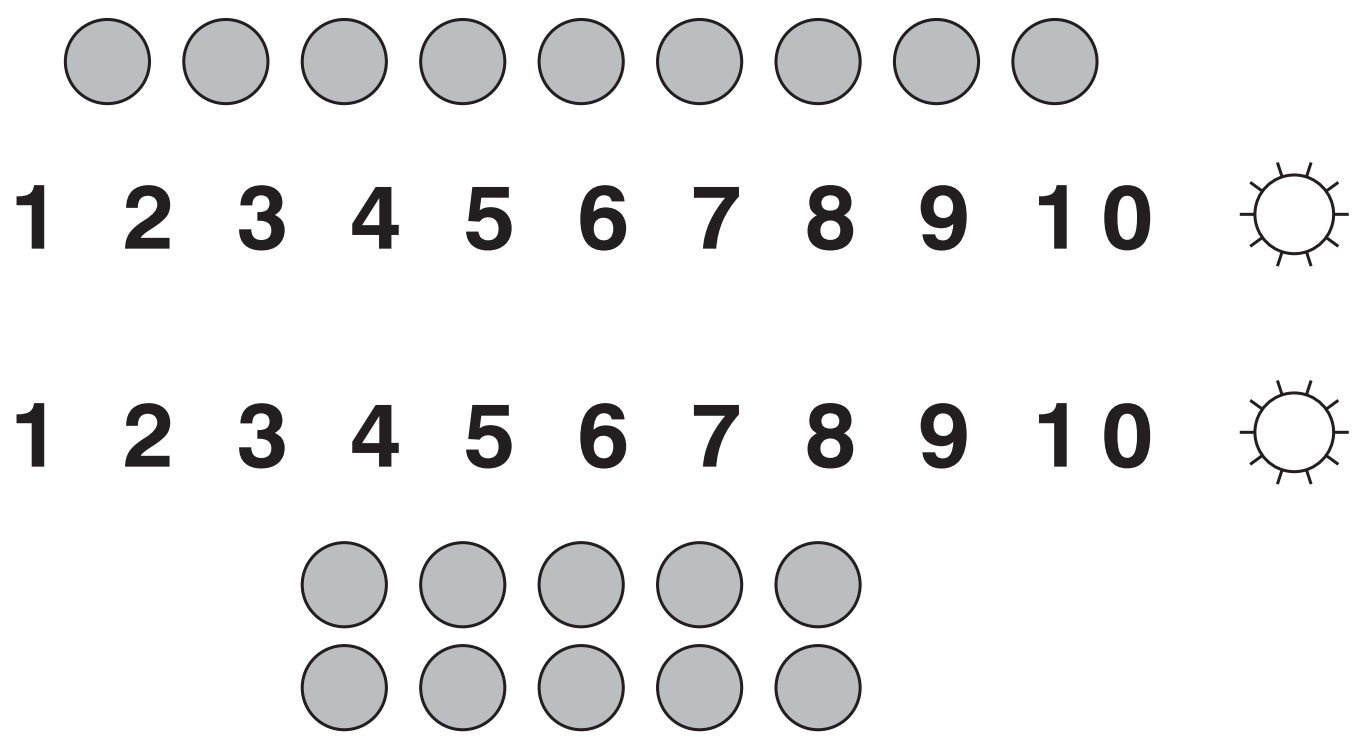

COPYRIGHT © 2017 JUMP MATH: PROHIBIDA LA REPRODUCCIÓN. EDICIÓN EN ESPAÑOL

Nombre _____

☐ Cuenta. Rodea el número.

☐ Colorea el ☼ del número mayor.

9.

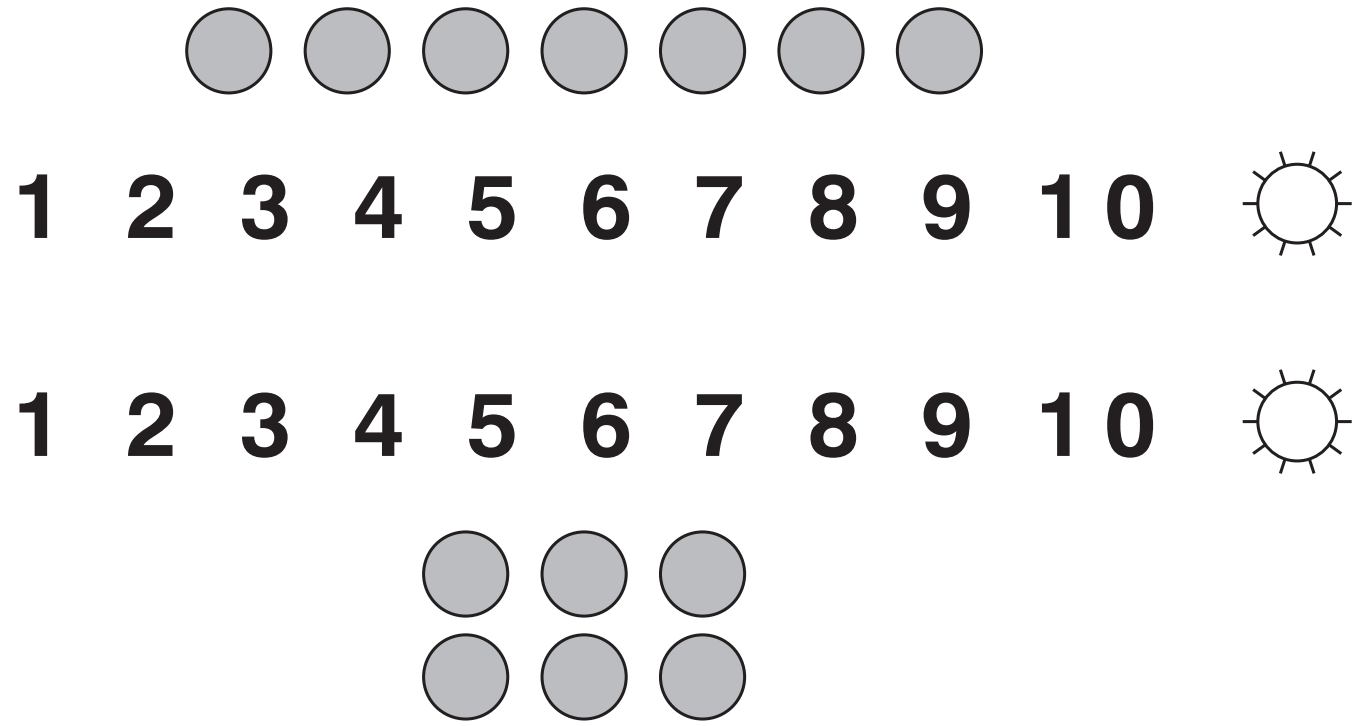

10.

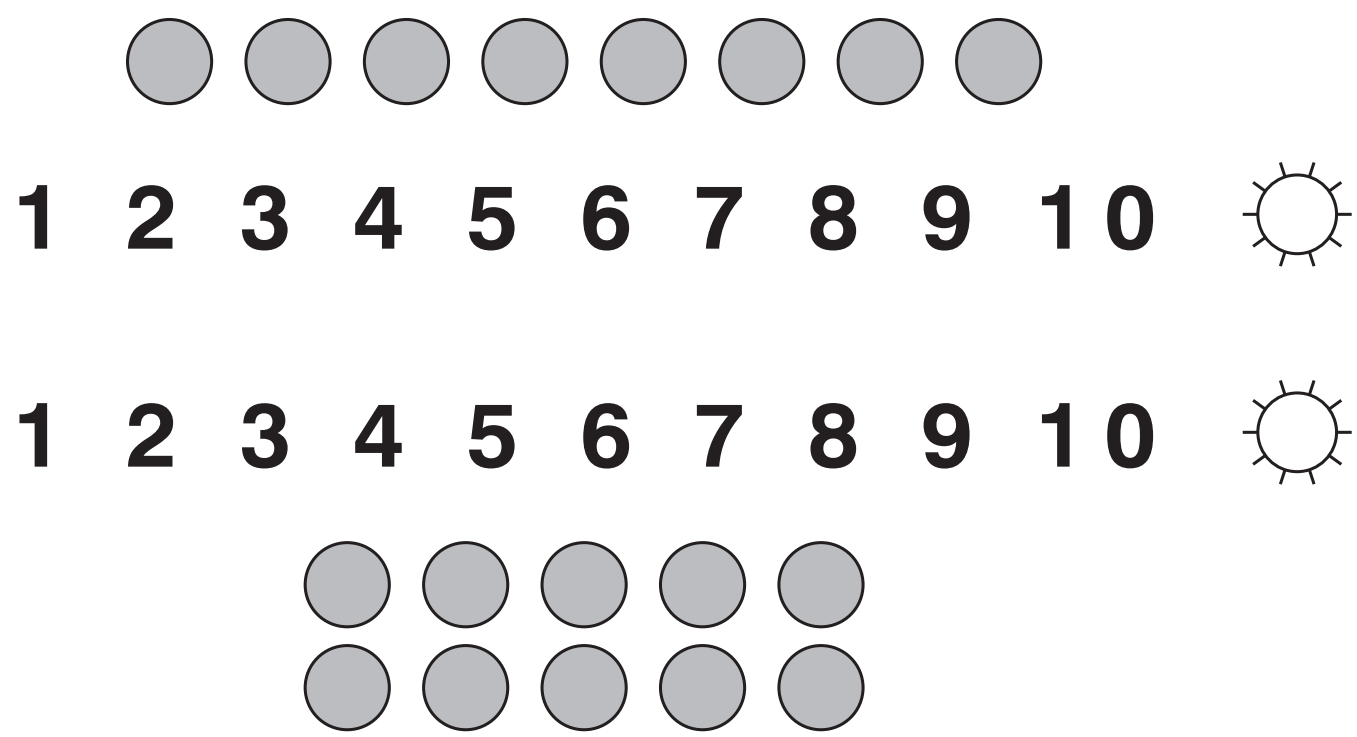

COPYRIGHT © 2017 JUMP MATH: PROHIBIDA LA REPRODUCCIÓN. EDICIÓN EN ESPAÑOL

☐ Cuenta. Rodea el número.

☐ Colorea el ☼ del número mayor.

11.

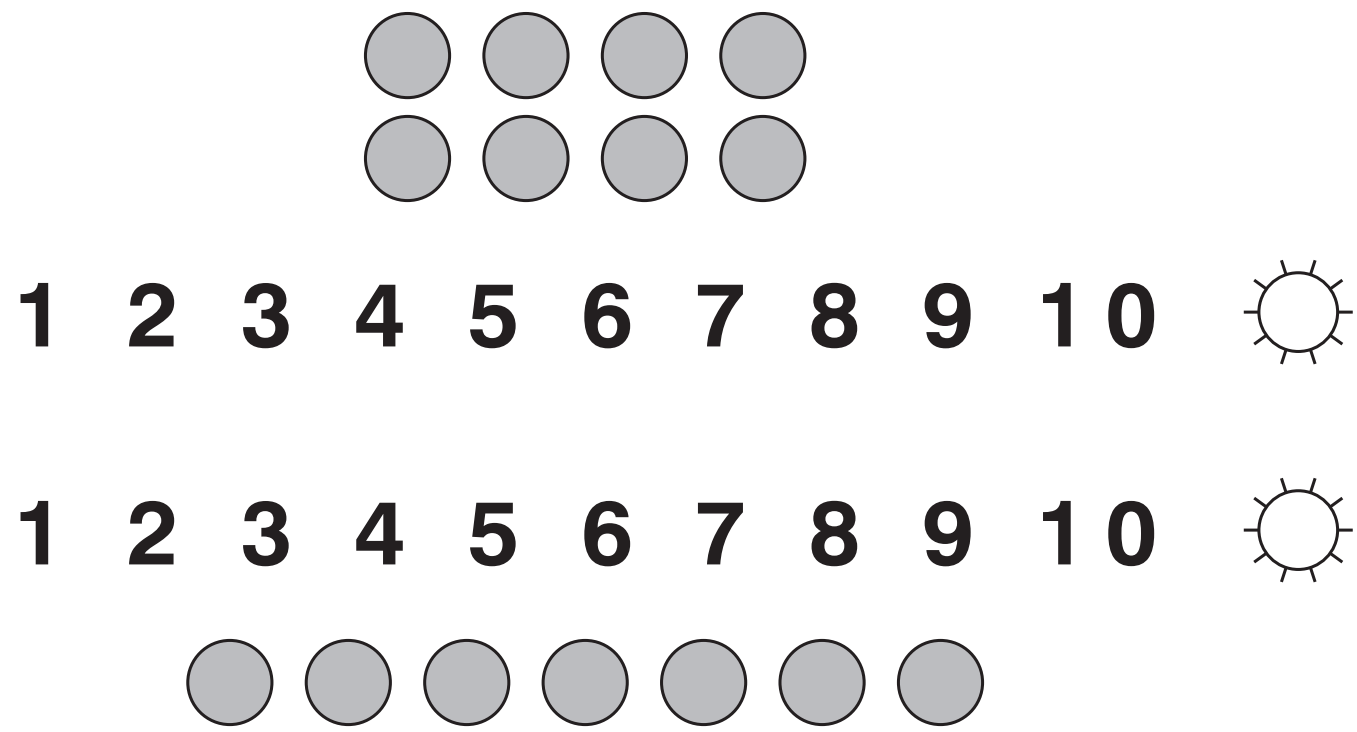

12.

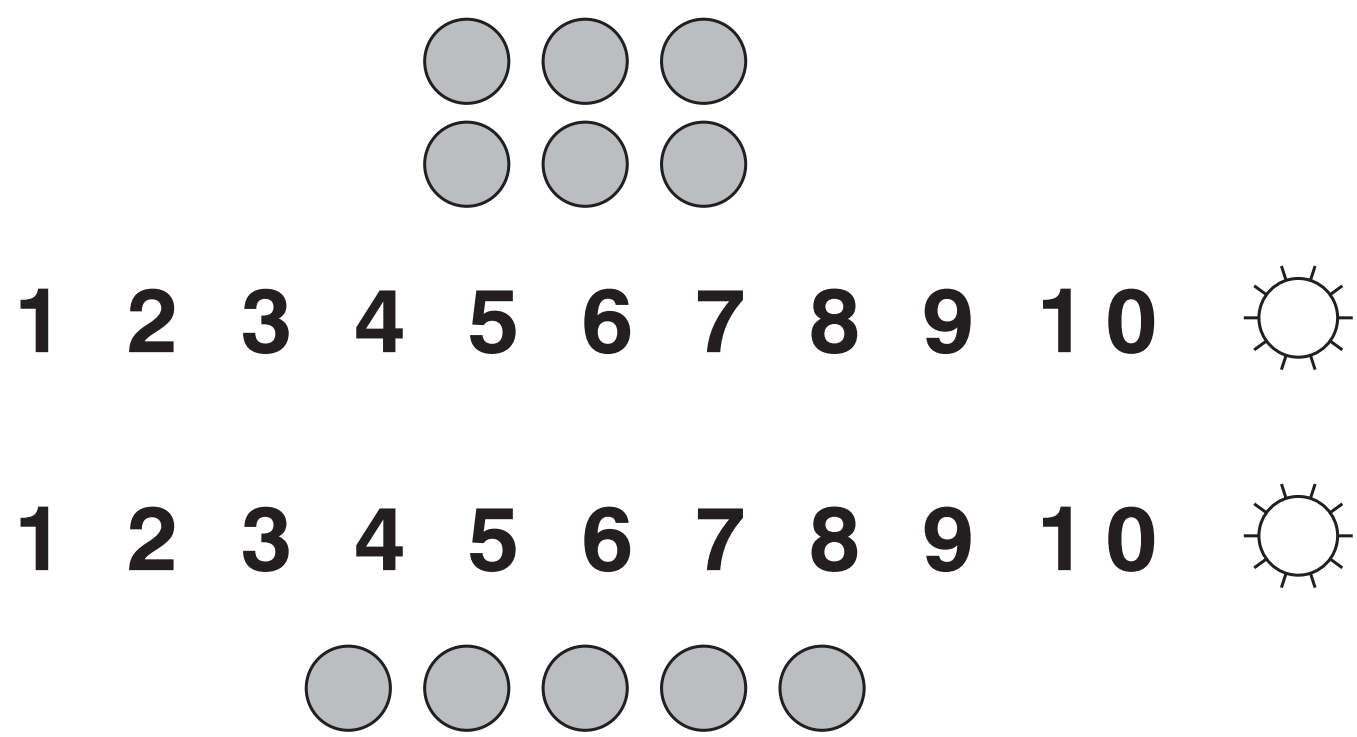

COPYRIGHT © 2017 JUMP MATH: PROHIBIDA LA REPRODUCCIÓN. EDICIÓN EN ESPAÑOL

Nombre _____

☐ Cuenta. Rodea el número.

☐ Colorea el ☼ del número mayor.

13. EXTRA

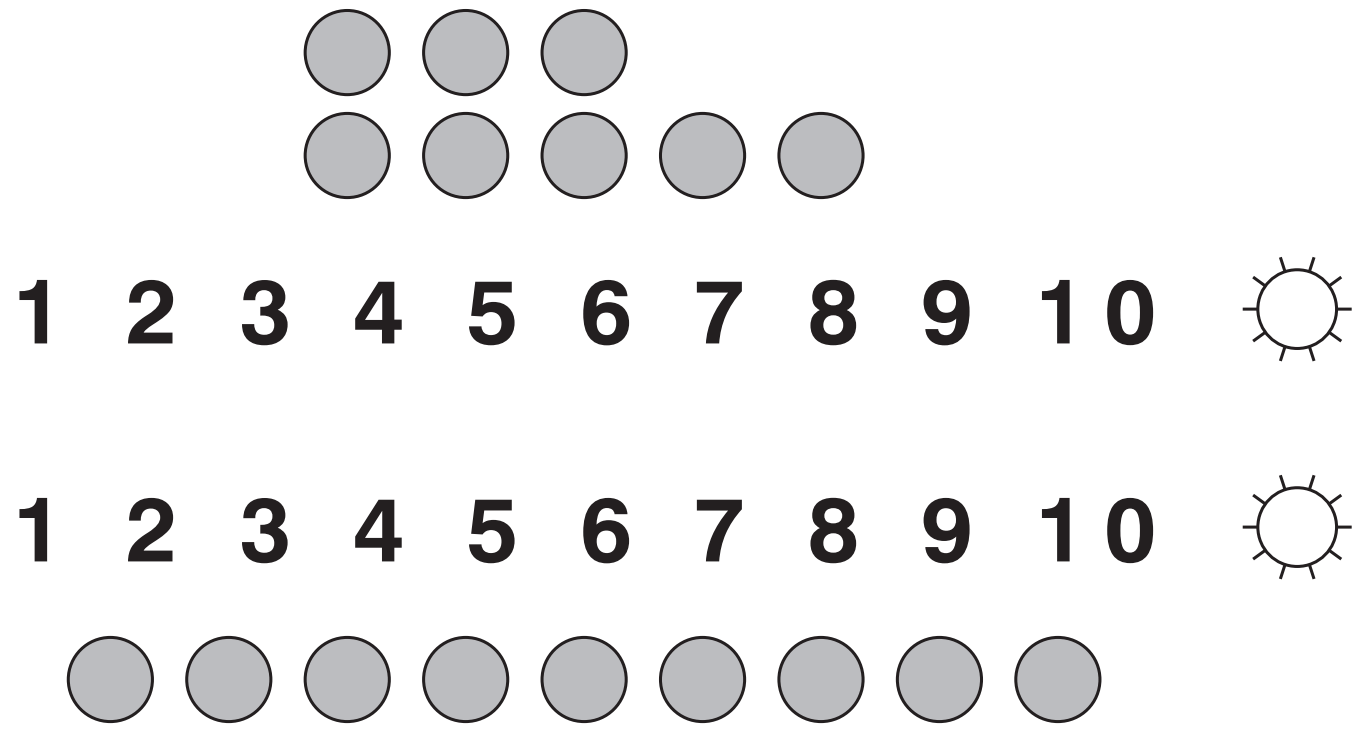

14. EXTRA

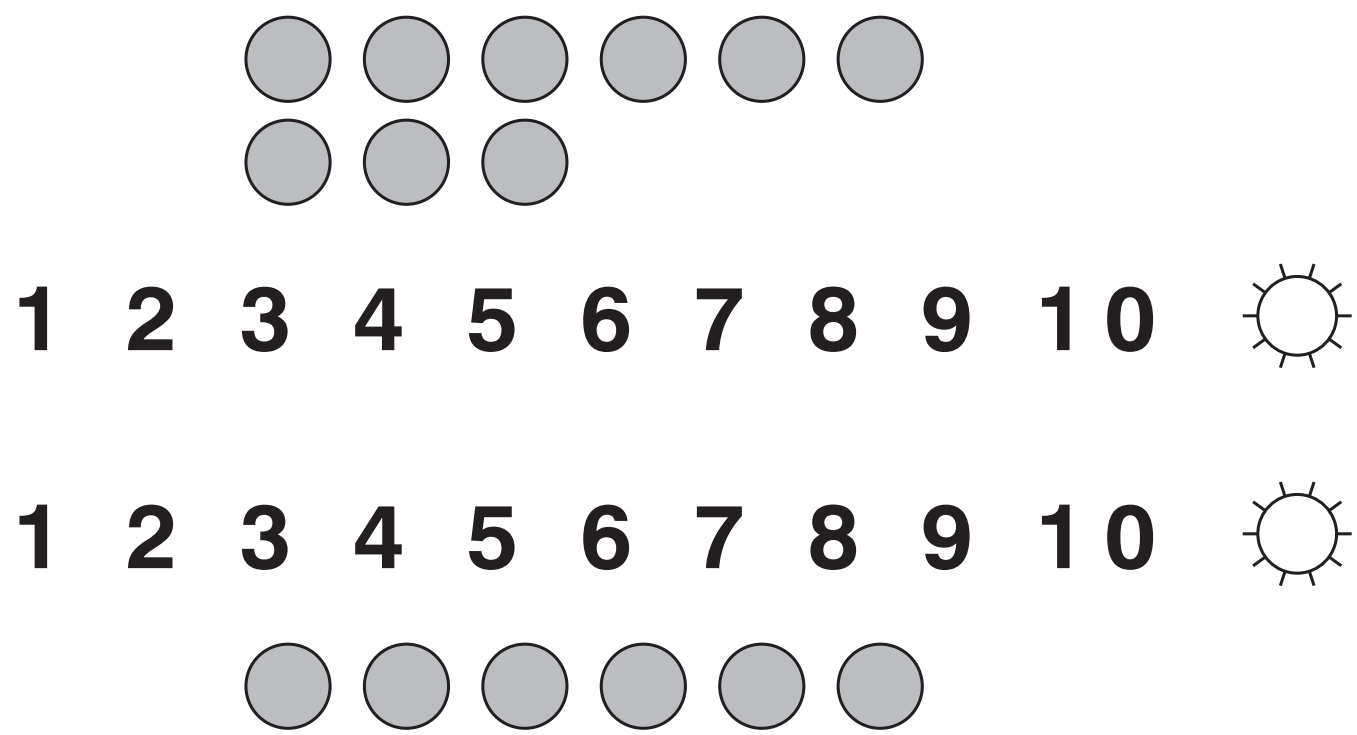

COPYRIGHT © 2017 JUMP MATH: PROHIBIDA LA REPRODUCCIÓN. EDICIÓN EN ESPAÑOL

☐ Une con una línea.

☐ Colorea el ☼ del grupo que tiene menos elementos.

1.

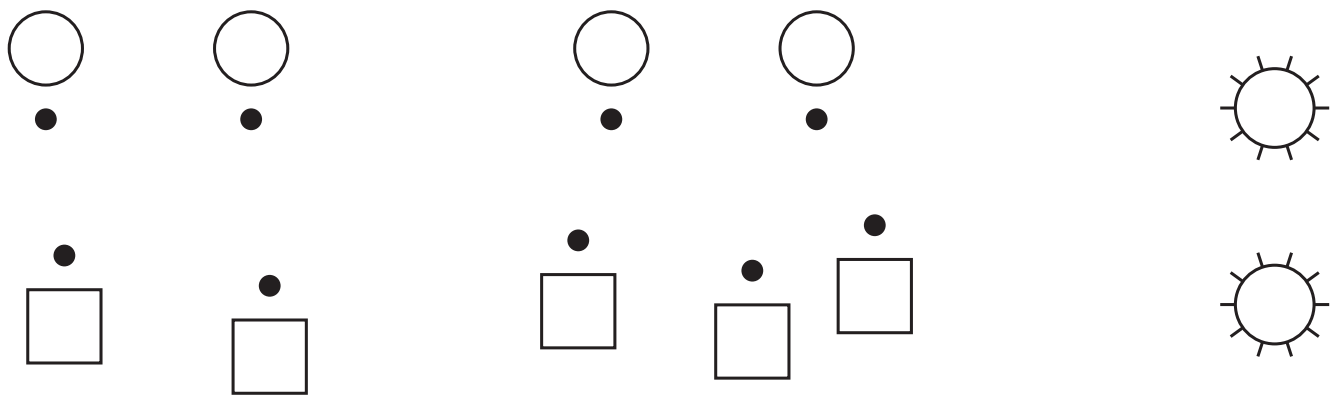

2.

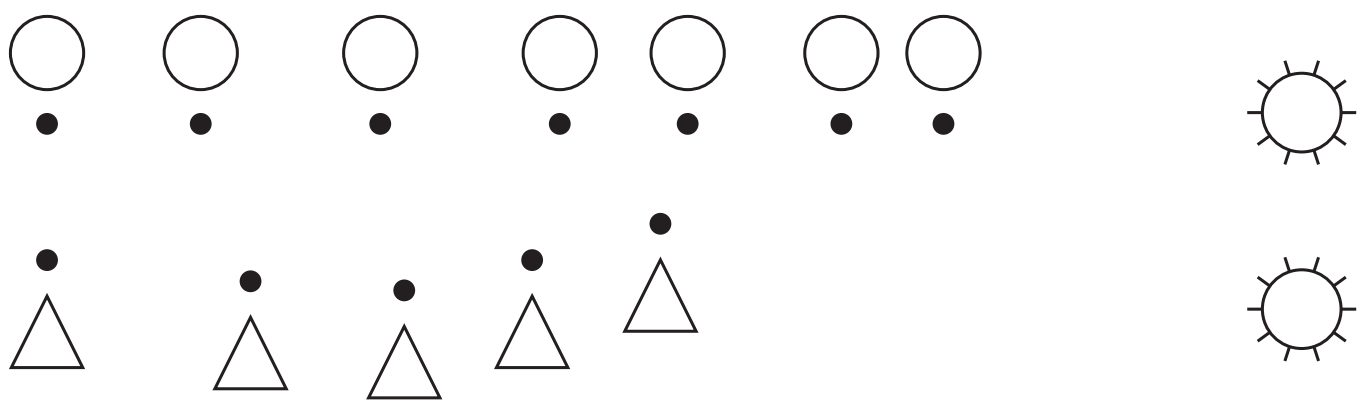

3.

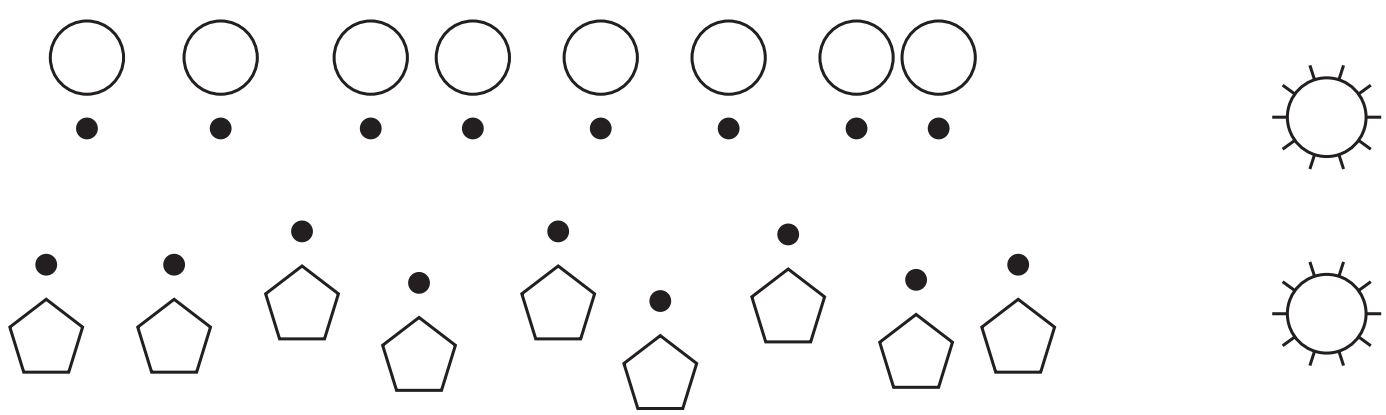

COPYRIGHT © 2017 JUMP MATH: PROHIBIDA LA REPRODUCCIÓN. EDICIÓN EN ESPAÑOL

Nombre _____

☐ Une con una línea.

☐ Colorea el ☼ del grupo que tiene menos elementos.

4.

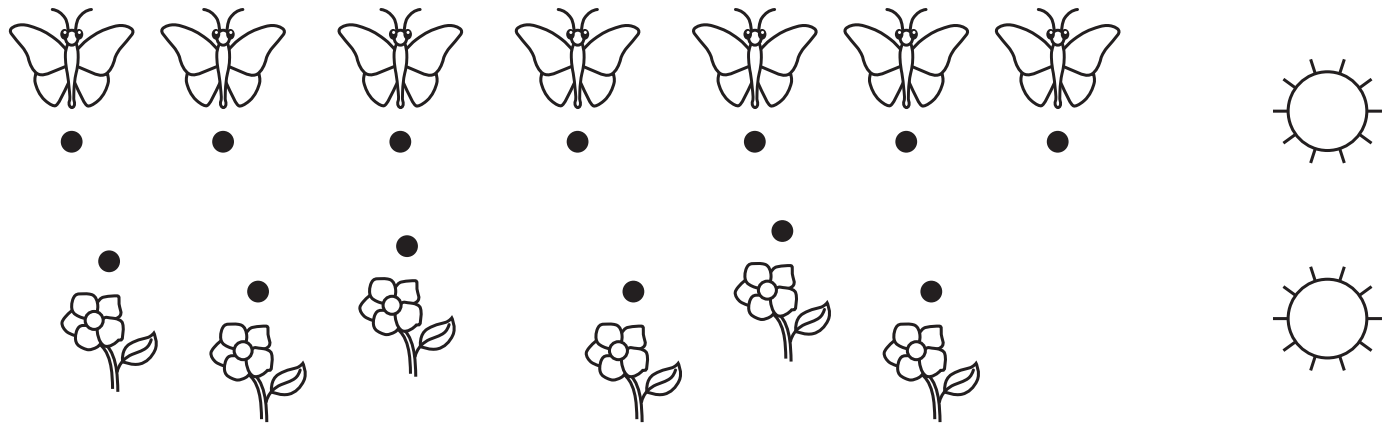

5.

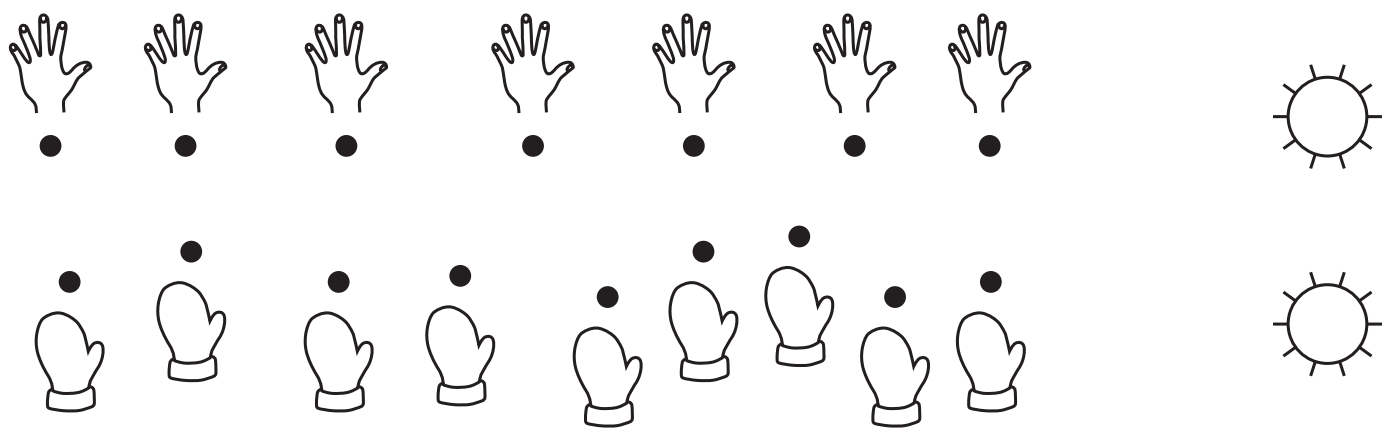

6.

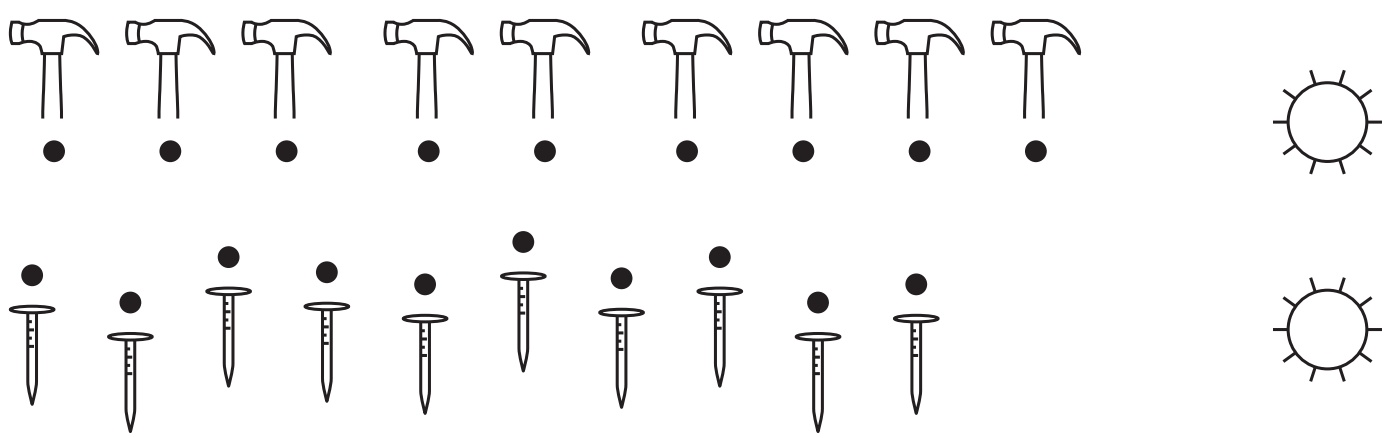

COPYRIGHT © 2017 JUMP MATH: PROHIBIDA LA REPRODUCCIÓN. EDICIÓN EN ESPAÑOL

☐ Cuenta. Rodea el número.

☐ Colorea el ☼ del número menor.

7.

1 2 3 4 5 6 7 8 9 10 ☼

1 2 3 4 5 6 7 8 9 10 ☼

8.

1 2 3 4 5 6 7 8 9 10 ☼

1 2 3 4 5 6 7 8 9 10 ☼

COPYRIGHT © 2017 JUMP MATH: PROHIBIDA LA REPRODUCCIÓN. EDICIÓN EN ESPAÑOL

Nombre _____

☐ Cuenta. Rodea el número.

☐ Colorea el ☼ del número menor.

9.

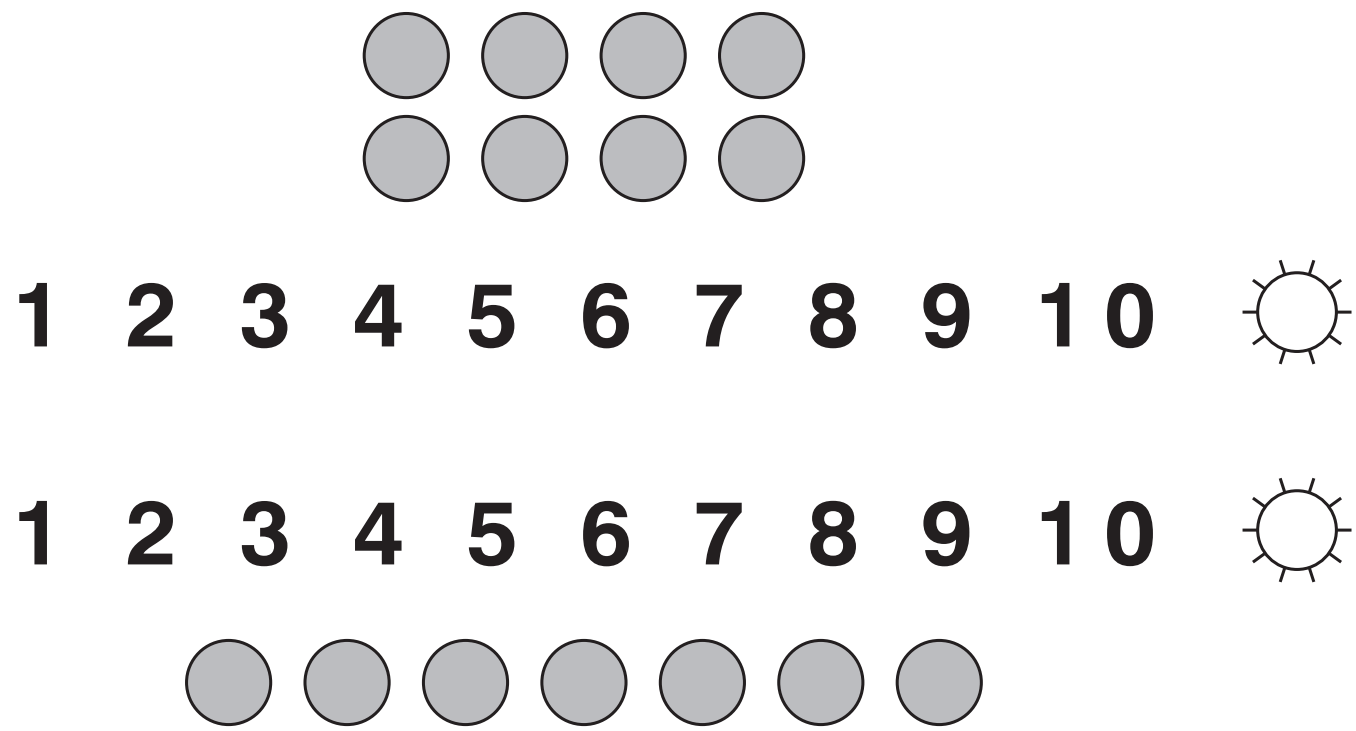

10.

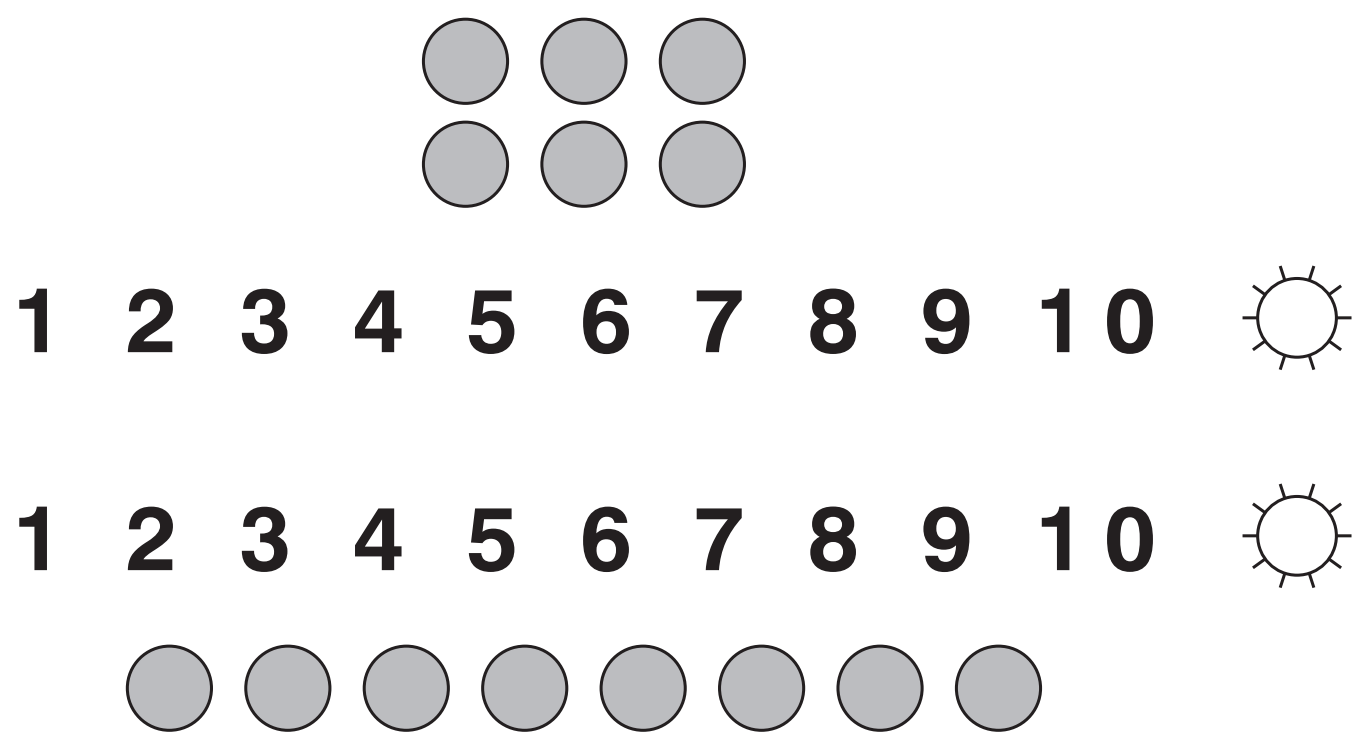

COPYRIGHT © 2017 JUMP MATH: PROHIBIDA LA REPRODUCCIÓN. EDICIÓN EN ESPAÑOL

☐ Cuenta. Rodea el número.

☐ Colorea el ☼ del número menor.

11.

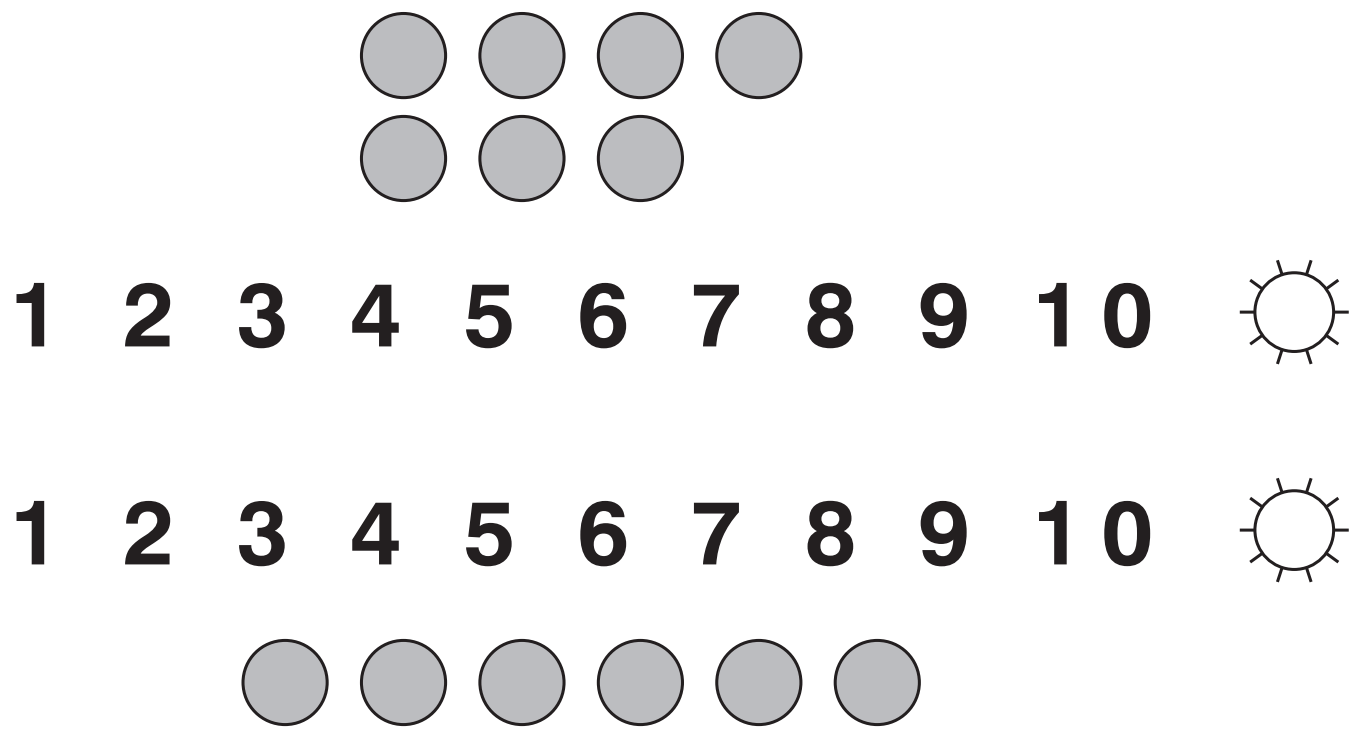

12.

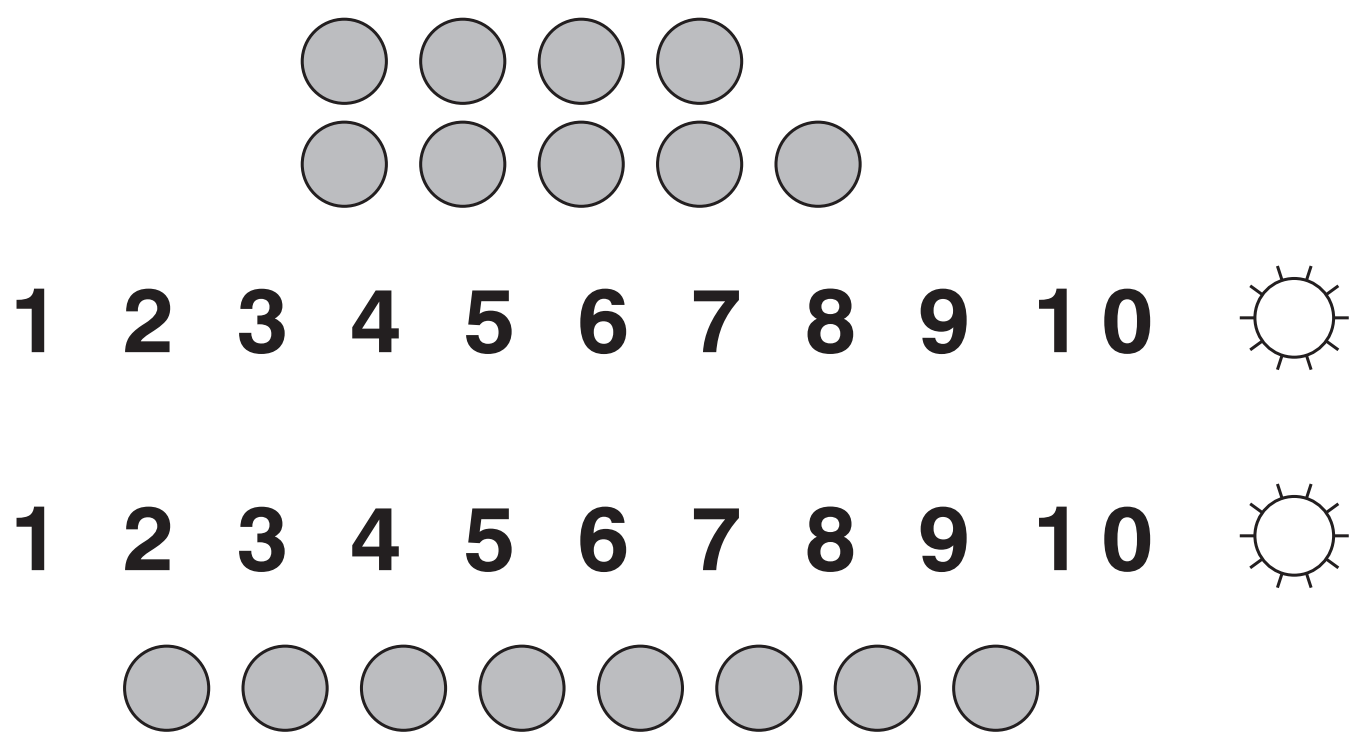

COPYRIGHT © 2017 JUMP MATH: PROHIBIDA LA REPRODUCCIÓN. EDICIÓN EN ESPAÑOL

Nombre _____

☐ Cuenta. Rodea el número.

☐ Colorea el ☼ del número menor.

13. EXTRA

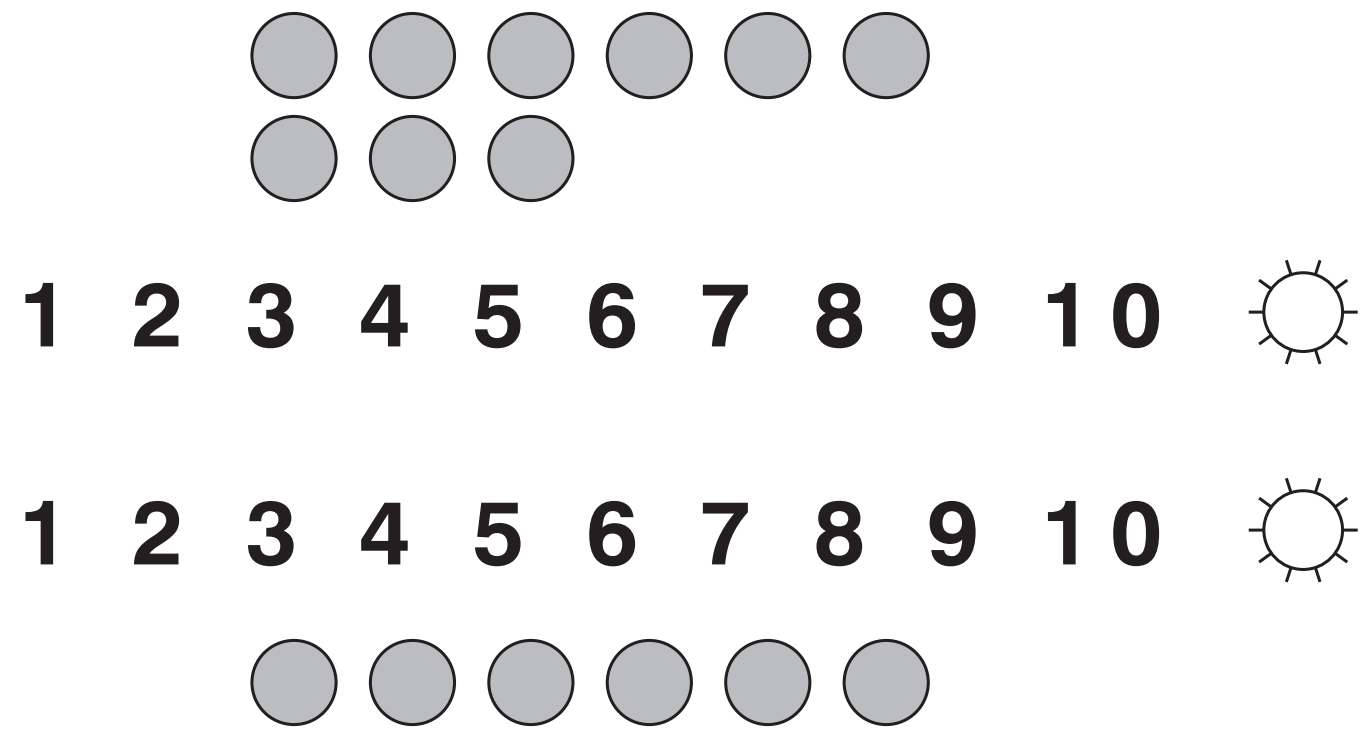

14. EXTRA

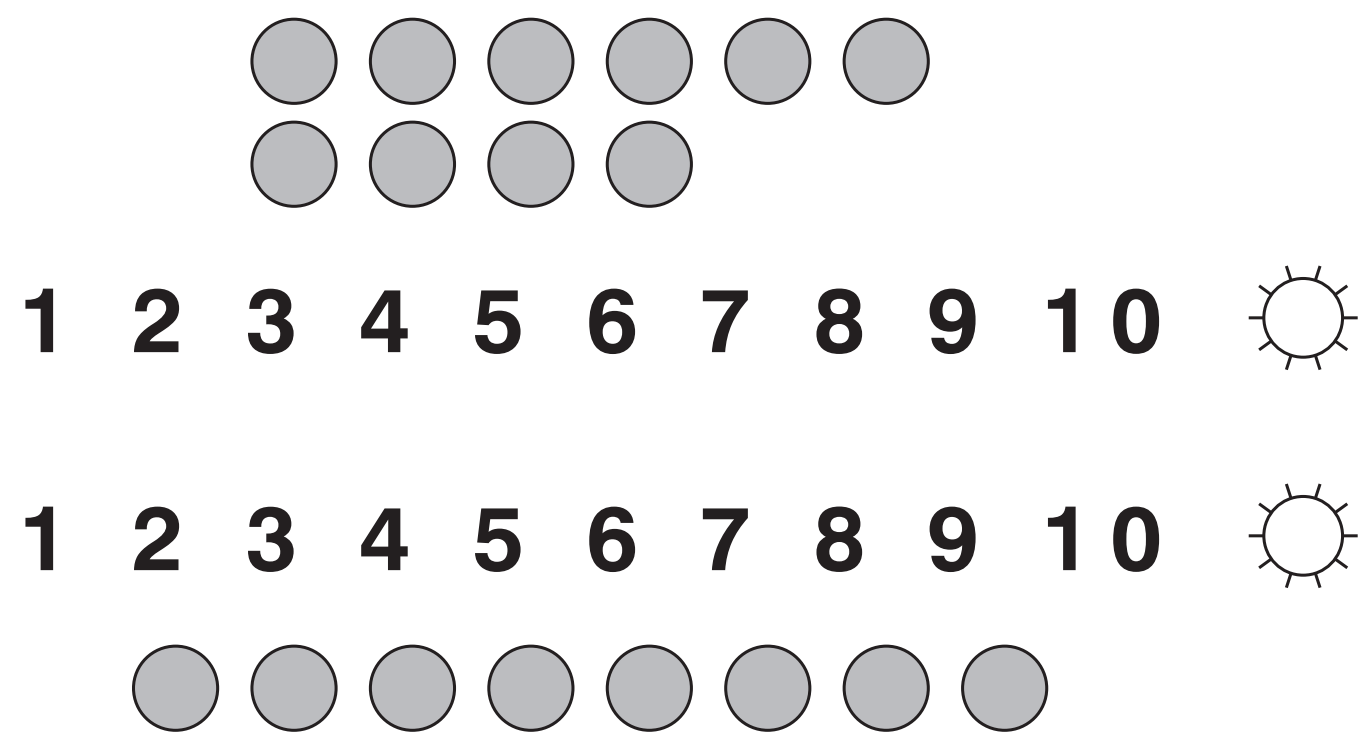

COPYRIGHT © 2017 JUMP MATH: PROHIBIDA LA REPRODUCCIÓN. EDICIÓN EN ESPAÑOL

CCInf-40 *Uno más que*

☐ Dibuja una línea debajo del número.

☐ Rodea el número siguiente.

1.

4	1	2	3	4	5	6	7	8	9	10

2.

9	1	2	3	4	5	6	7	8	9	10

3.

5	1	2	3	4	5	6	7	8	9	10

4.

2	1	2	3	4	5	6	7	8	9	10

5.

8	1	2	3	4	5	6	7	8	9	10

COPYRIGHT © 2017 JUMP MATH: PROHIBIDA LA REPRODUCCIÓN. EDICIÓN EN ESPAÑOL

Nombre _____

☐ Une con una línea.

☐ Rodea los ● que sobran.

☐ Escribe cuántos sobran.

6.

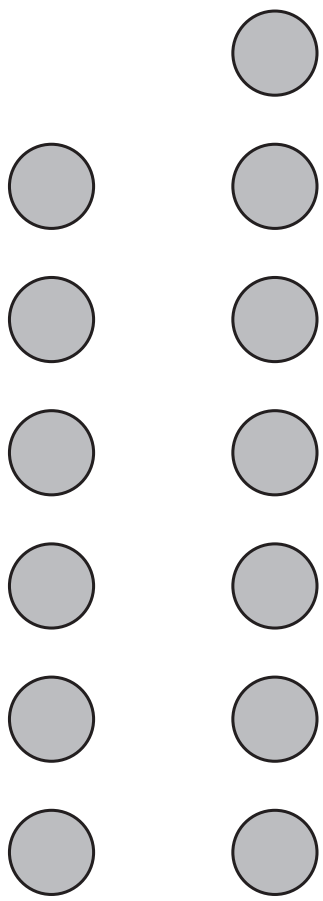

6 **7**

_____

- - - - - - - - - -

_____

7.

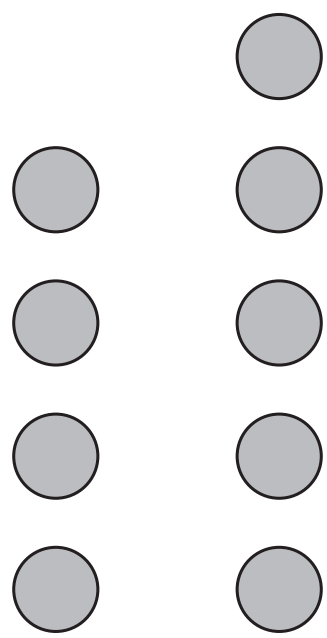

4 **5**

_____

- - - - - - - - - -

_____

8.

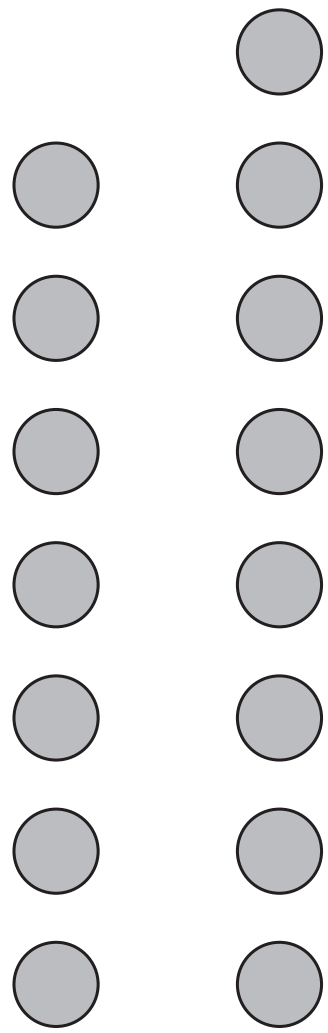

7 **8**

_____

- - - - - - - - - -

_____

COPYRIGHT © 2017 JUMP MATH: PROHIBIDA LA REPRODUCCIÓN. EDICIÓN EN ESPAÑOL

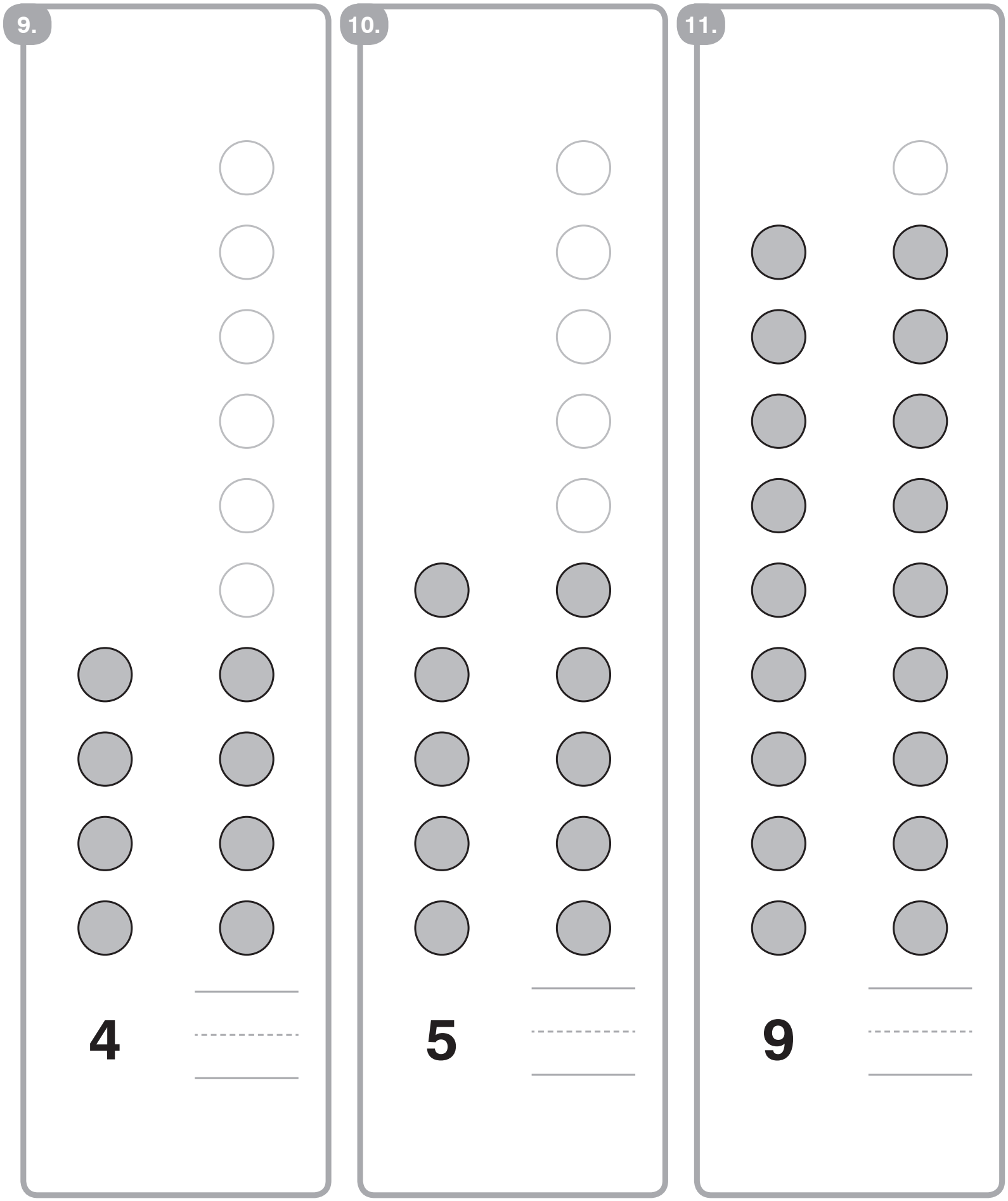

☐ Escribe el número siguiente.

☐ Colorea para obtener el número siguiente.

COPYRIGHT © 2017 JUMP MATH: PROHIBIDA LA REPRODUCCIÓN. EDICIÓN EN ESPAÑOL

Nombre _____

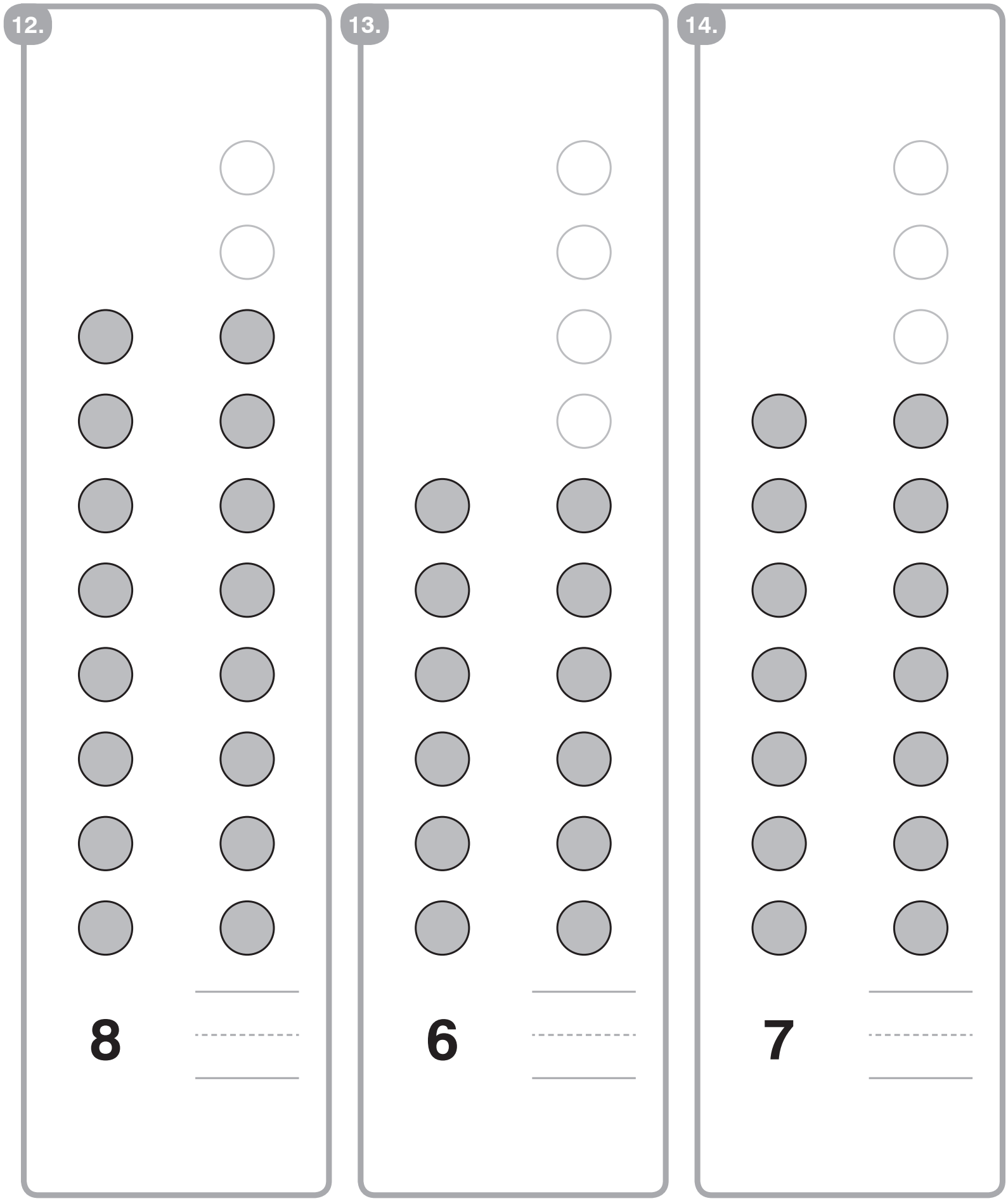

☐ Escribe el número siguiente.

☐ Colorea para obtener el número siguiente.

COPYRIGHT © 2017 JUMP MATH: PROHIBIDA LA REPRODUCCIÓN. EDICIÓN EN ESPAÑOL

Comparar números

☐ Rodea los números.

☐ Colorea el ☼ del número mayor.

1.

7 ☼

2 ☼

1 2 3 4 5 6 7 8 9 10

2.

3 ☼

9 ☼

1 2 3 4 5 6 7 8 9 10

3.

10 ☼

1 ☼

1 2 3 4 5 6 7 8 9 10

4.

4 ☼

6 ☼

1 2 3 4 5 6 7 8 9 10

COPYRIGHT © 2017 JUMP MATH: PROHIBIDA LA REPRODUCCIÓN. EDICIÓN EN ESPAÑOL

Nombre _____

☐ Colorea los círculos que indican los números y únelos.

☐ Rodea el número menor.

5.

1 4

6.

4 2

7.

3 5

8.

6 2

9.

3 6

10.

1 5

COPYRIGHT © 2017 JUMP MATH: PROHIBIDA LA REPRODUCCIÓN. EDICIÓN EN ESPAÑOL

☐ Colorea los círculos que indican los números y únelos.

☐ Rodea el número menor.

11.

9 5

12.

8 3

13.

6 10

COPYRIGHT © 2017 JUMP MATH: PROHIBIDA LA REPRODUCCIÓN. EDICIÓN EN ESPAÑOL

Nombre _____

MDInf-1 Contar hasta el 60

☐ Repasa.

1.

50 51 52

53 54 55

56 57 58

59 60

2.

5 5 5 5 5 5 5

☐ Escribe el 5.

3.

COPYRIGHT © 2017 JUMP MATH: PROHIBIDA LA REPRODUCCIÓN. EDICIÓN EN ESPAÑOL

MDInf-2 Clasificar en dos grupos

¿A dónde pertenece cada figura?

☐ Dibuja una línea.

1.

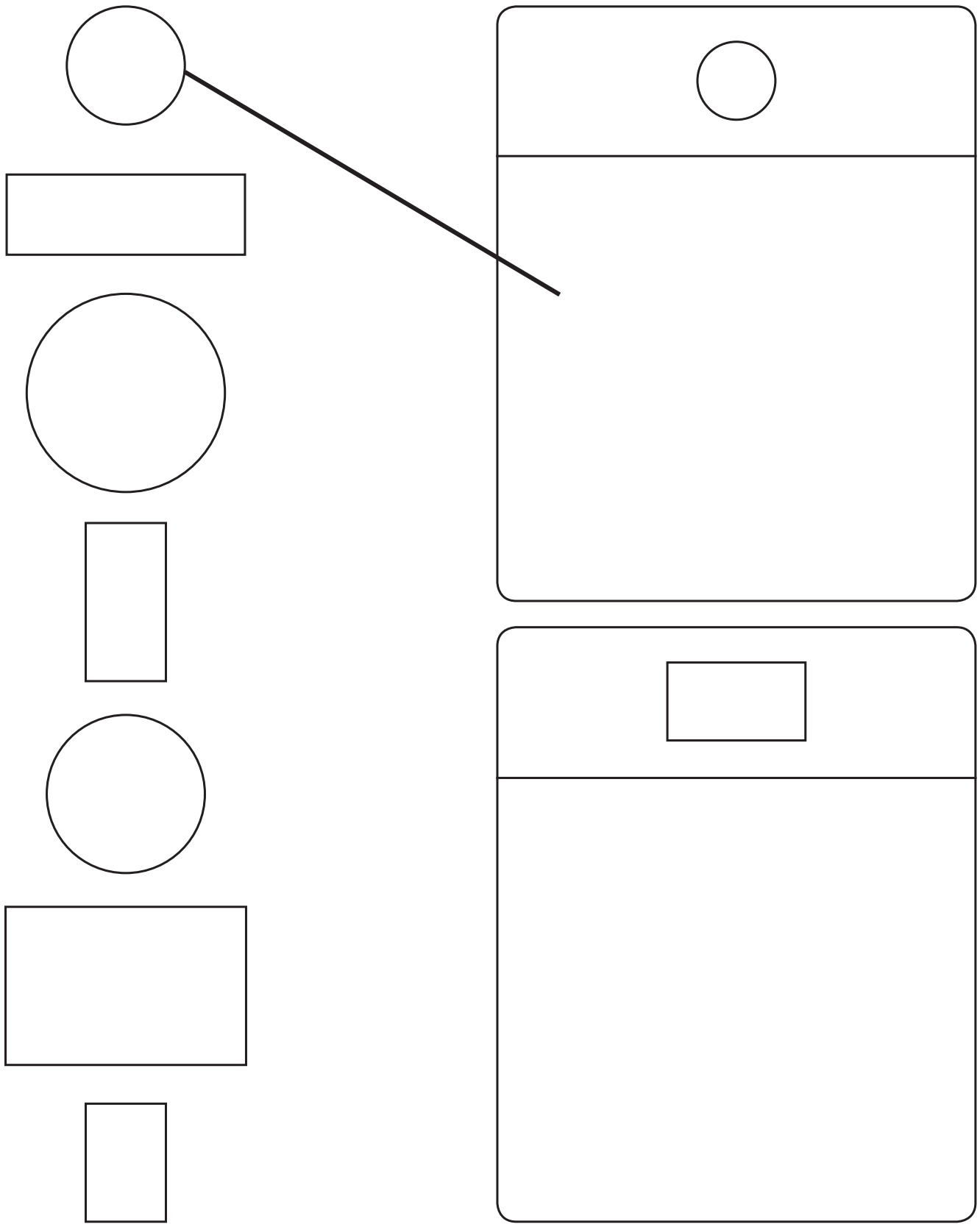

COPYRIGHT © 2017 JUMP MATH: PROHIBIDA LA REPRODUCCIÓN. EDICIÓN EN ESPAÑOL

Nombre _____

¿A dónde pertenece cada figura?

☐ Dibuja una línea.

2.

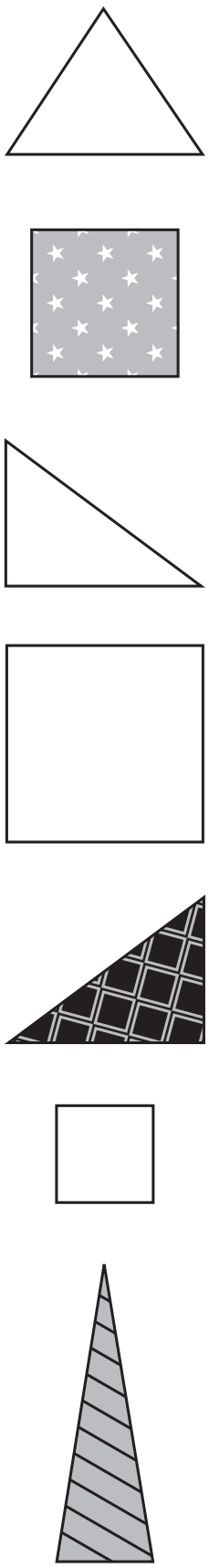

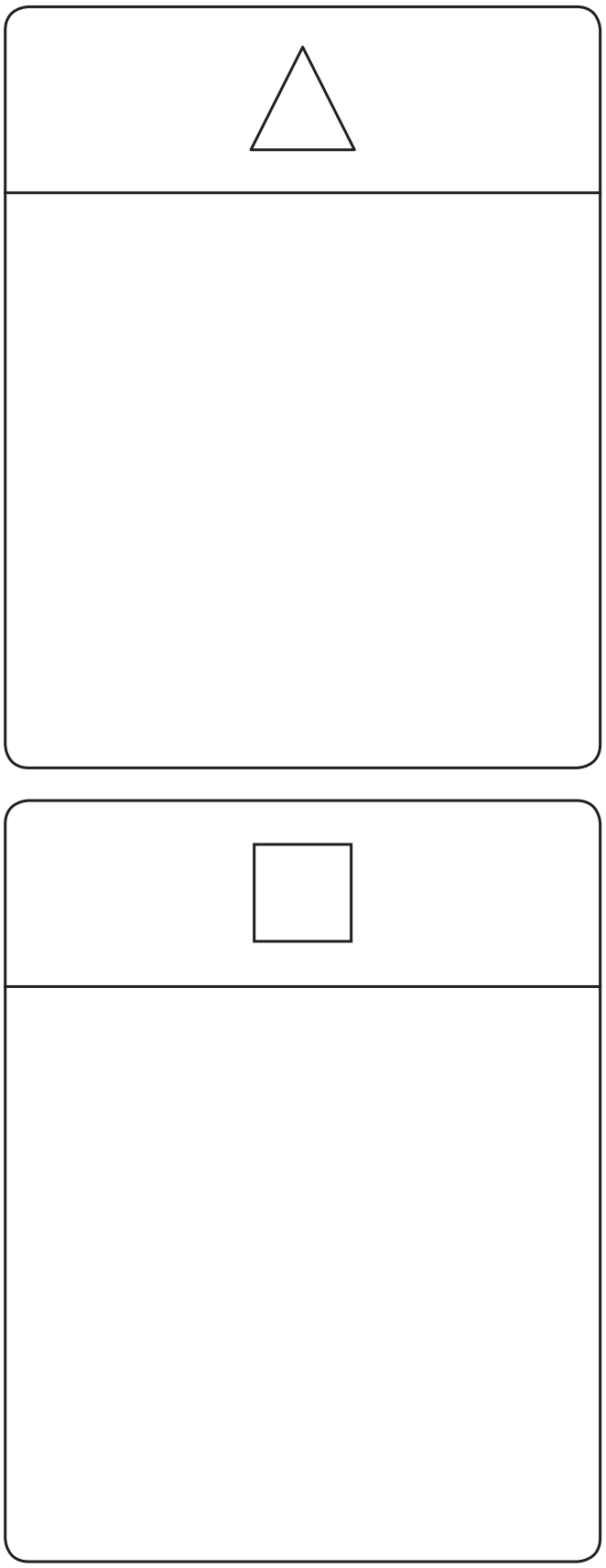

COPYRIGHT © 2017 JUMP MATH: PROHIBIDA LA REPRODUCCIÓN. EDICIÓN EN ESPAÑOL

☐ Escribe cuántos △ hay.

☐ Escribe cuántos □ hay.

3.

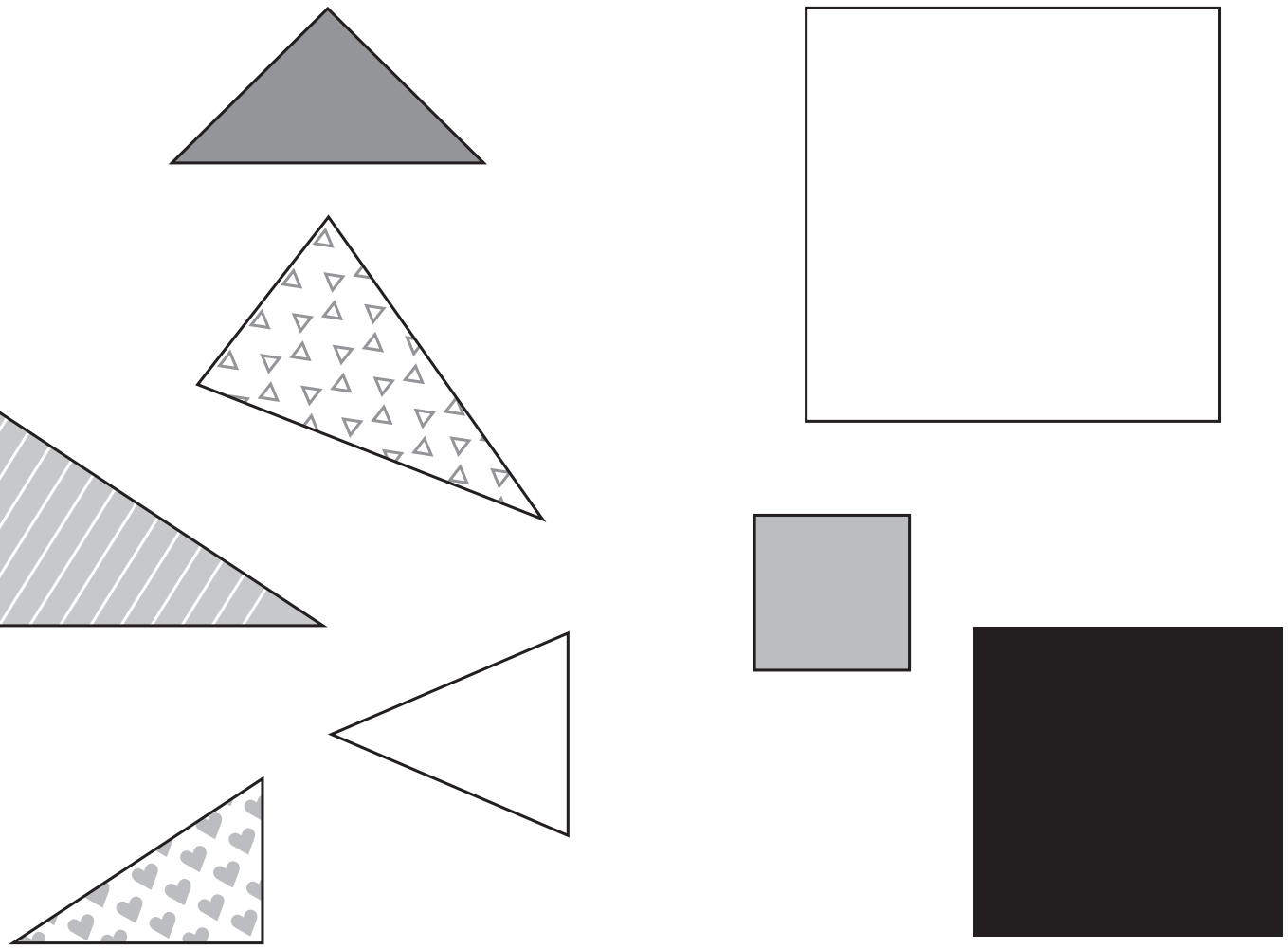

¿Hay más △ o □ ?

☐ Rodea la respuesta.

4.

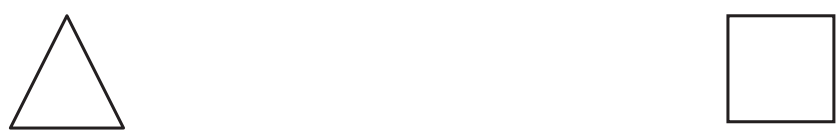

COPYRIGHT © 2017 JUMP MATH: PROHIBIDA LA REPRODUCCIÓN. EDICIÓN EN ESPAÑOL

Nombre _____

☐ Escribe cuántos △ hay.

☐ Escribe cuántos ▭ hay.

5.

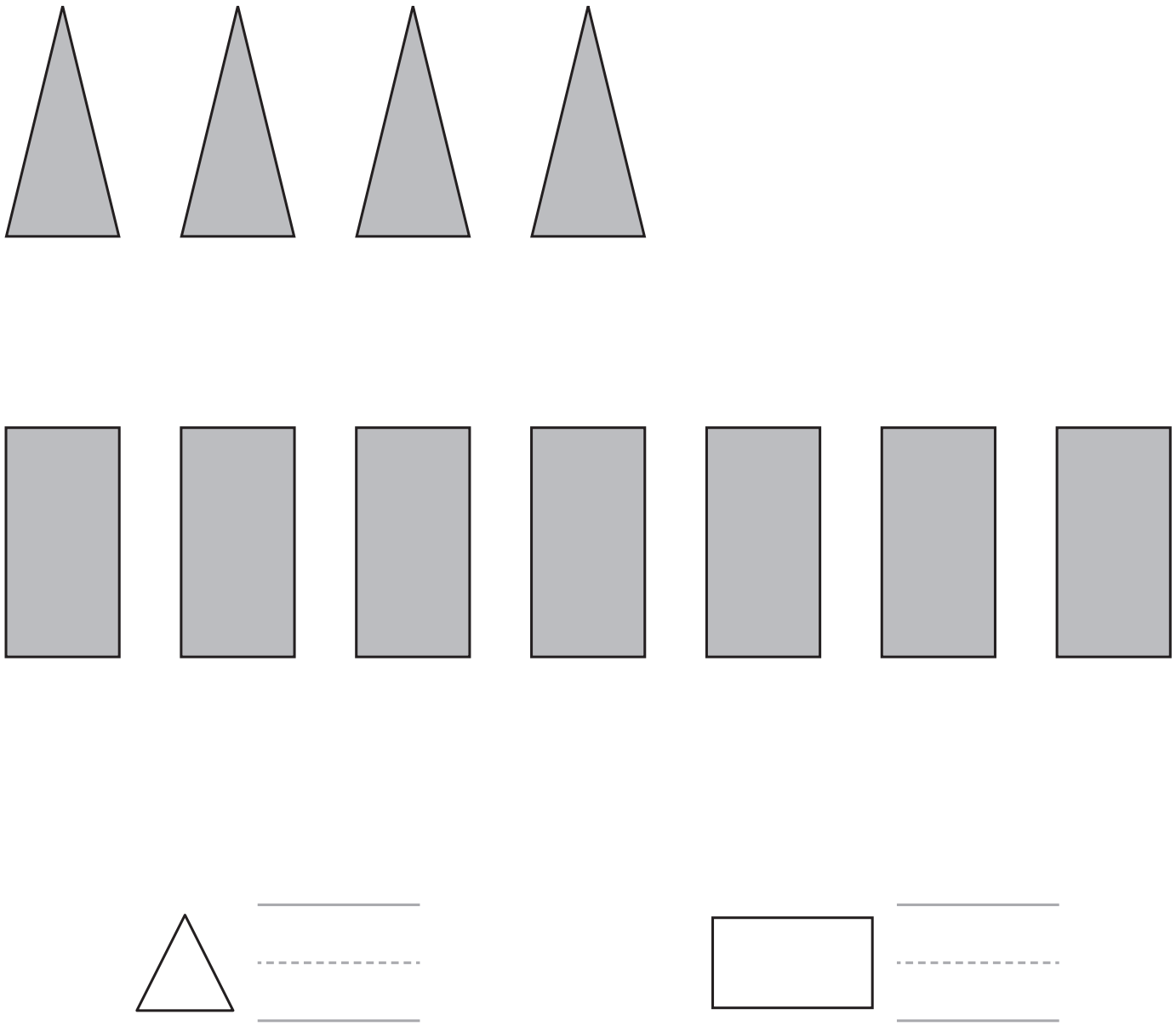

¿Hay más △ o ▭ ?

☐ Rodea la respuesta.

6.

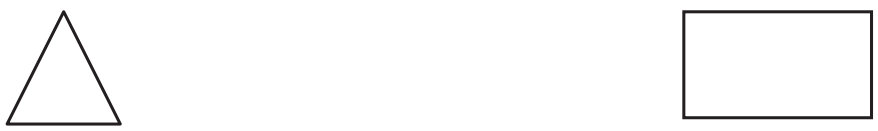

COPYRIGHT © 2017 JUMP MATH: PROHIBIDA LA REPRODUCCIÓN. EDICIÓN EN ESPAÑOL

MDInf-3 Clasificar en tres grupos

¿A dónde pertenece cada figura?

☐ Dibuja una línea.

1.

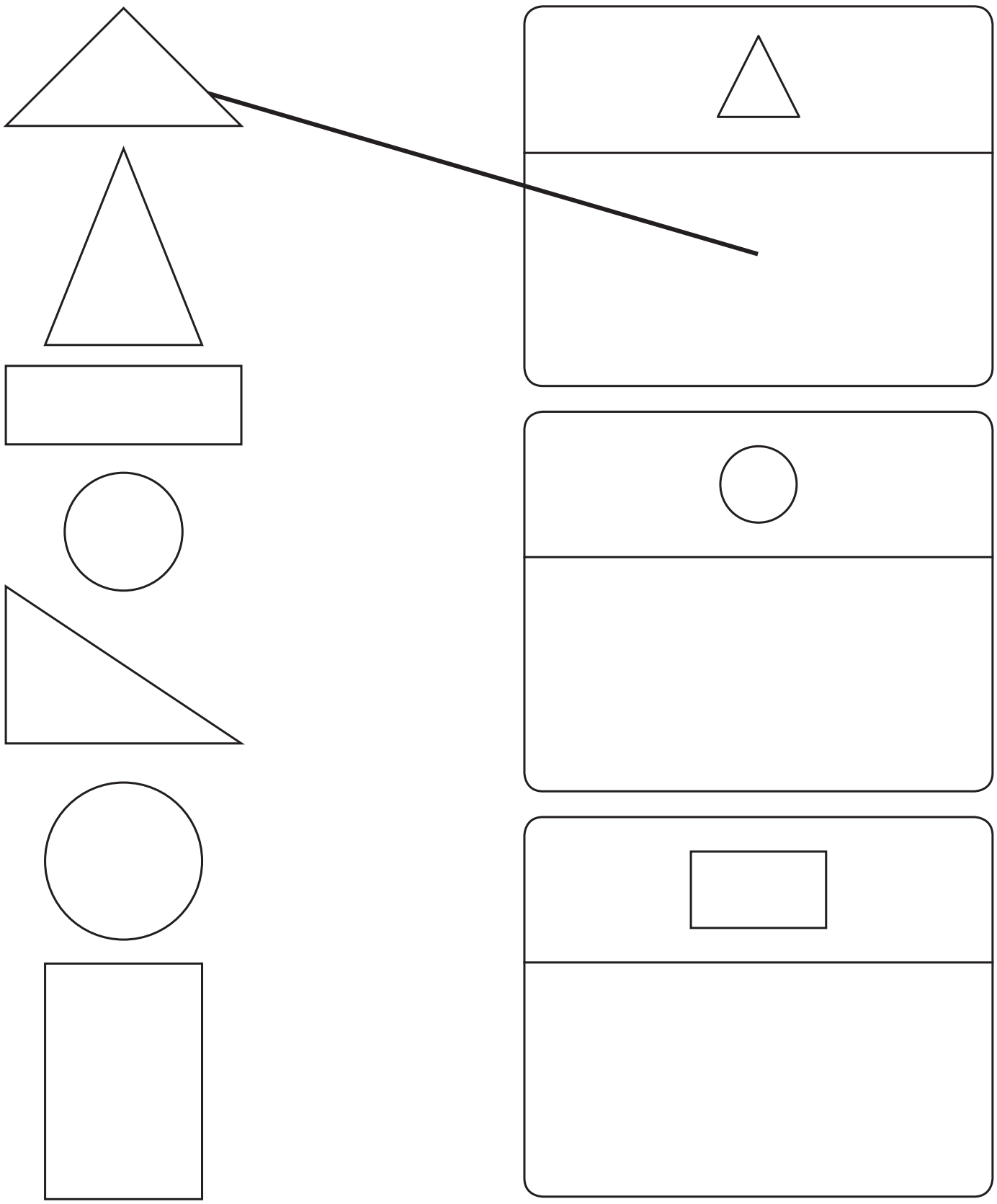

COPYRIGHT © 2017 JUMP MATH: PROHIBIDA LA REPRODUCCIÓN. EDICIÓN EN ESPAÑOL

Nombre _____

¿A dónde pertenece cada figura?

☐ Dibuja una línea.

2.

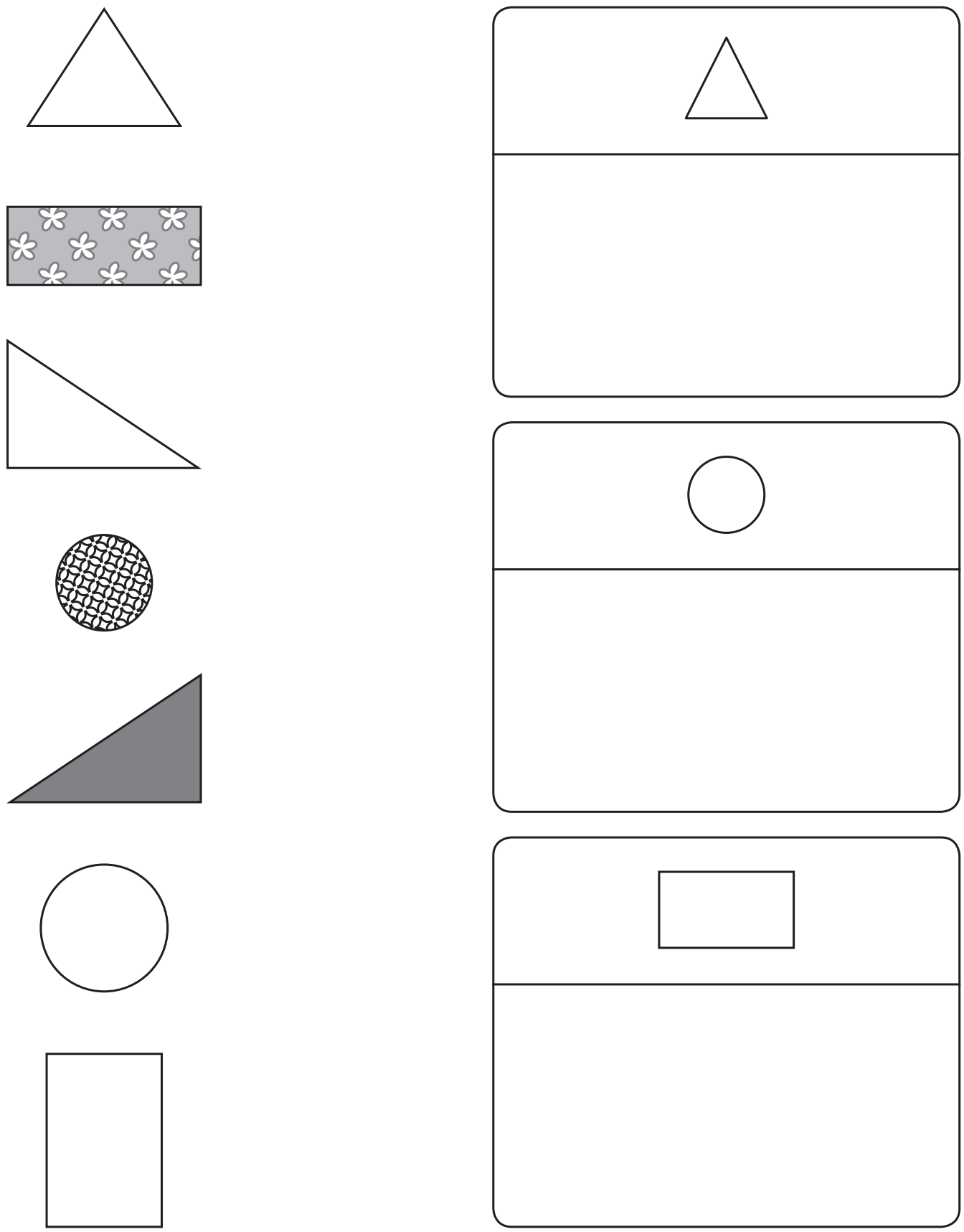

COPYRIGHT © 2017 JUMP MATH: PROHIBIDA LA REPRODUCCIÓN. EDICIÓN EN ESPAÑOL

☐ Escribe cuántos hay de cada figura.

3.

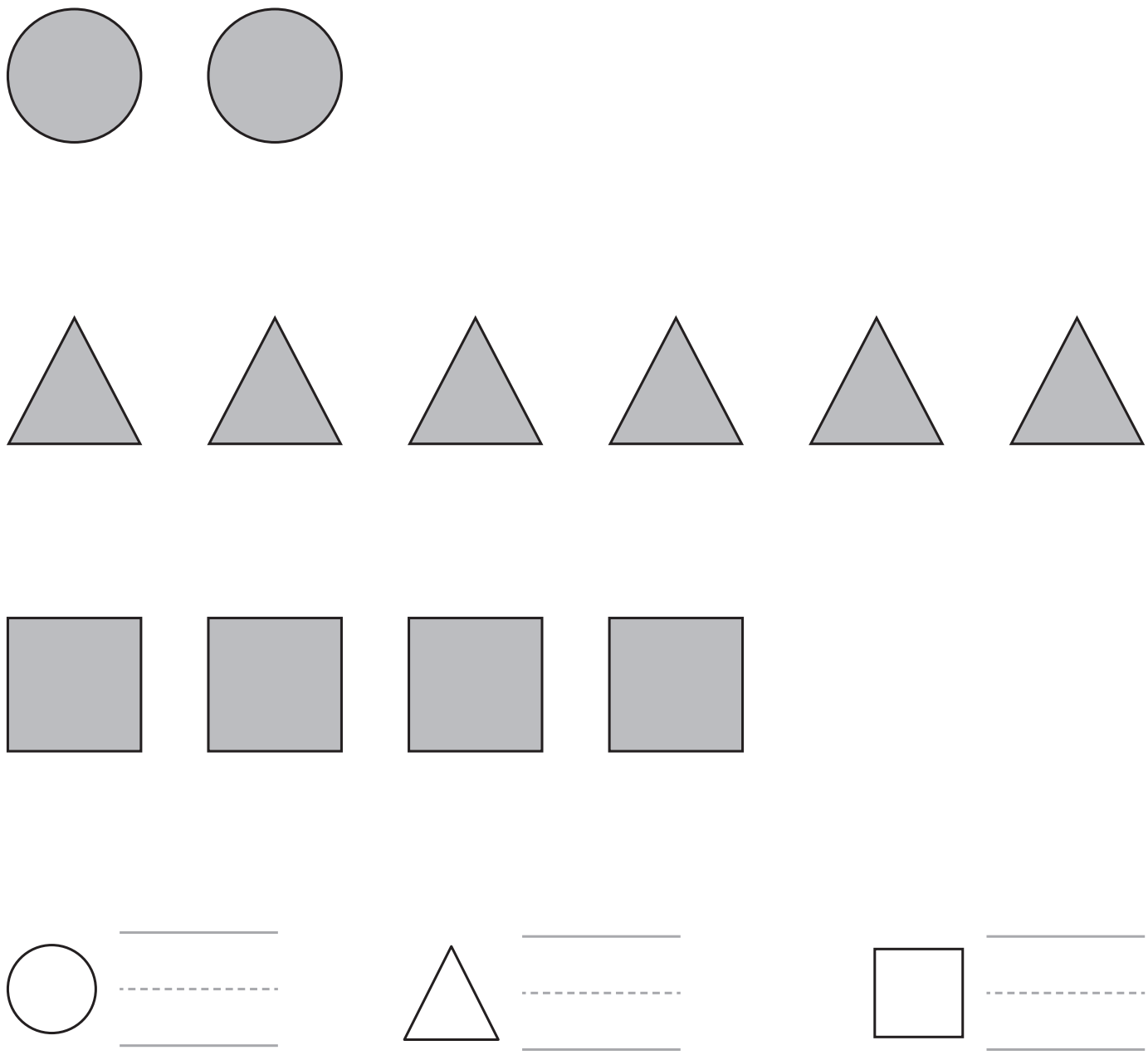

¿Hay más △ o □ ?

☐ Rodea la respuesta.

4.

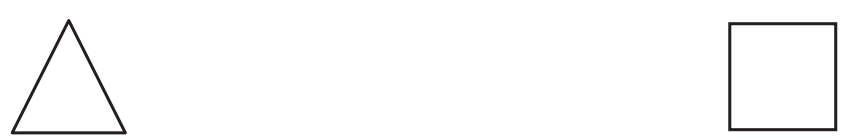

COPYRIGHT © 2017 JUMP MATH: PROHIBIDA LA REPRODUCCIÓN. EDICIÓN EN ESPAÑOL

Nombre _____

¿Cuántas piezas de cada fruta hay?

☐ Dibuja una línea.

5.

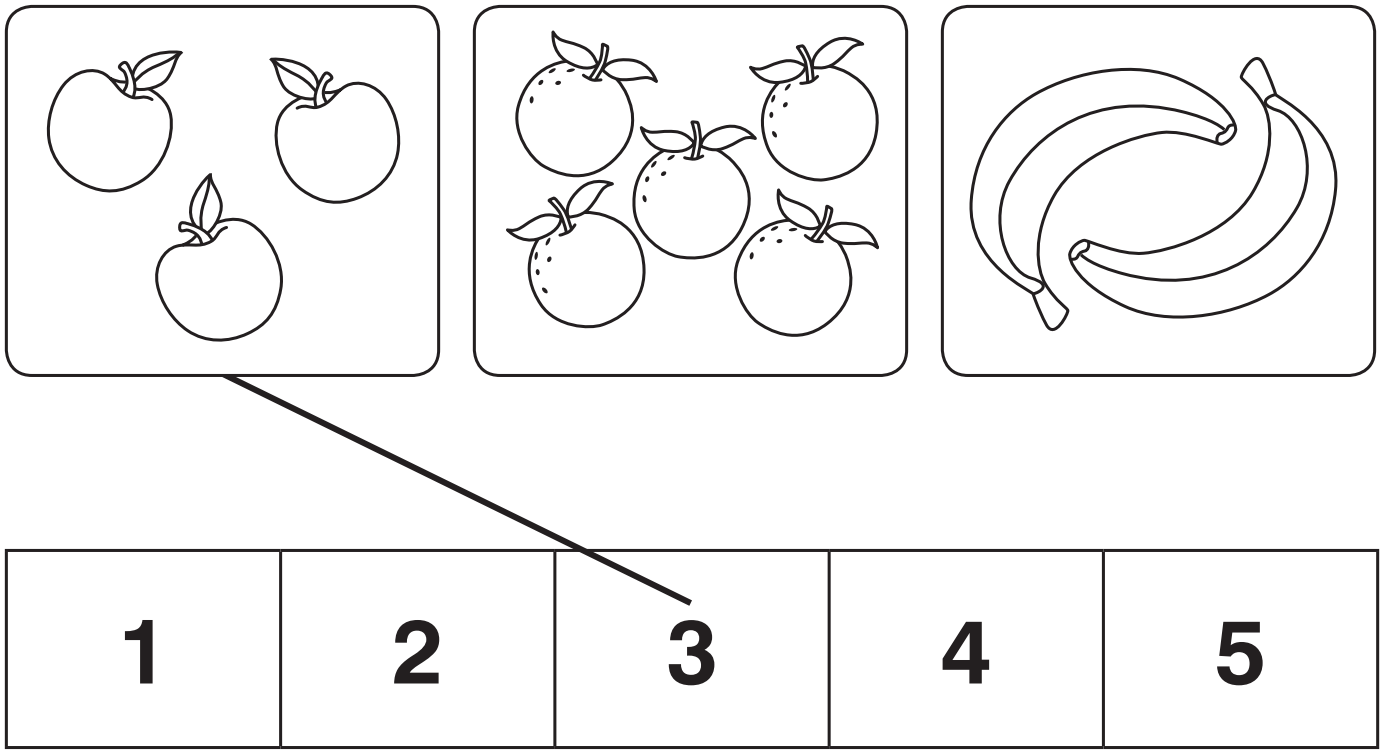

6.

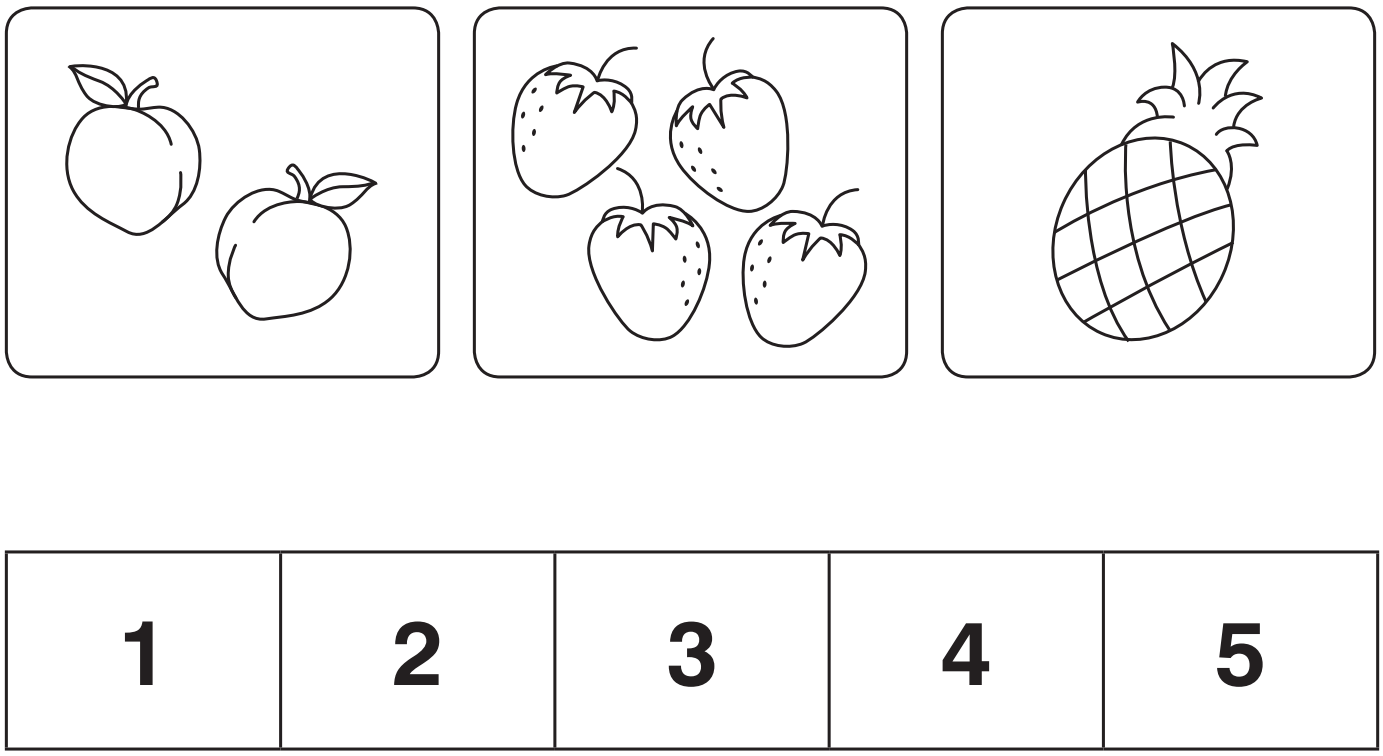

COPYRIGHT © 2017 JUMP MATH: PROHIBIDA LA REPRODUCCIÓN. EDICIÓN EN ESPAÑOL

Varias maneras de clasificar

☐ Dibuja líneas para clasificar por colores.

☐ Dibuja líneas para clasificar por figuras.

1.

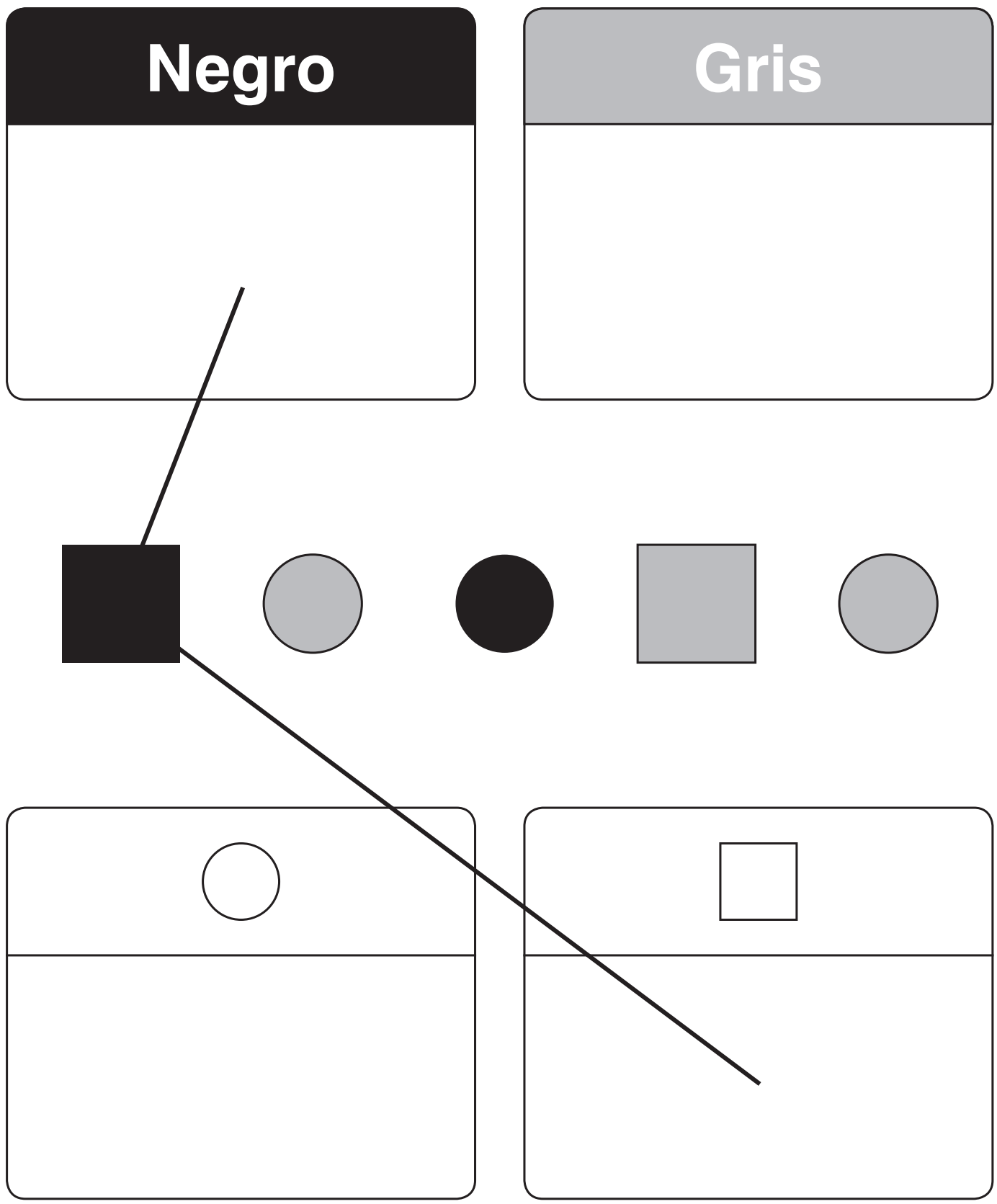

COPYRIGHT © 2017 JUMP MATH: PROHIBIDA LA REPRODUCCIÓN. EDICIÓN EN ESPAÑOL

Nombre _____

☐ Dibuja líneas para clasificar por colores.

☐ Dibuja líneas para clasificar por figuras.

2.

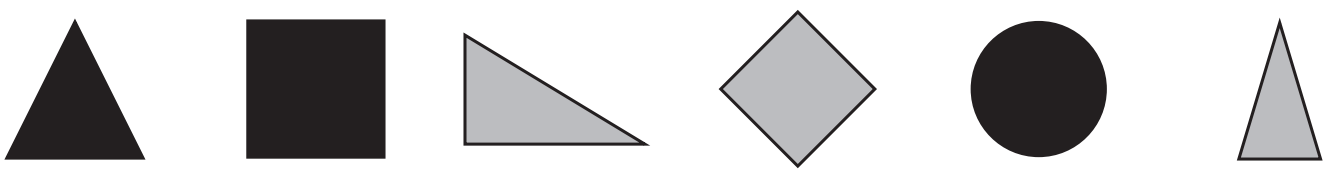

Negro	Gris

△	□	○

COPYRIGHT © 2017 JUMP MATH: PROHIBIDA LA REPRODUCCIÓN. EDICIÓN EN ESPAÑOL

¿Cuántas esquinas tienen?

☐ Dibuja una línea.

1.

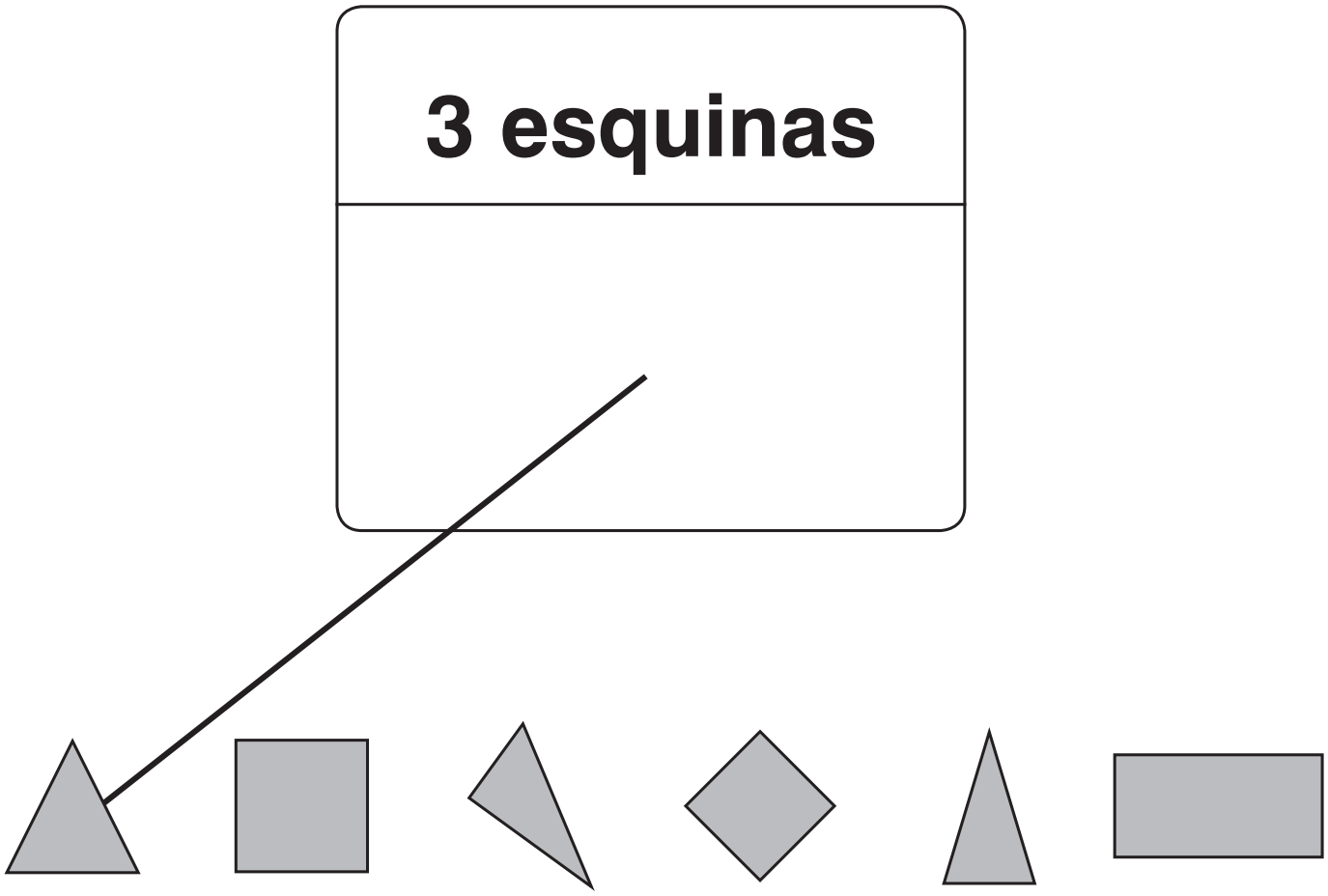

3 esquinas

4 esquinas

COPYRIGHT © 2017 JUMP MATH: PROHIBIDA LA REPRODUCCIÓN. EDICIÓN EN ESPAÑOL

Nombre _____

¿Cuántos lados tienen?

☐ Dibuja una línea.

2.

3 lados

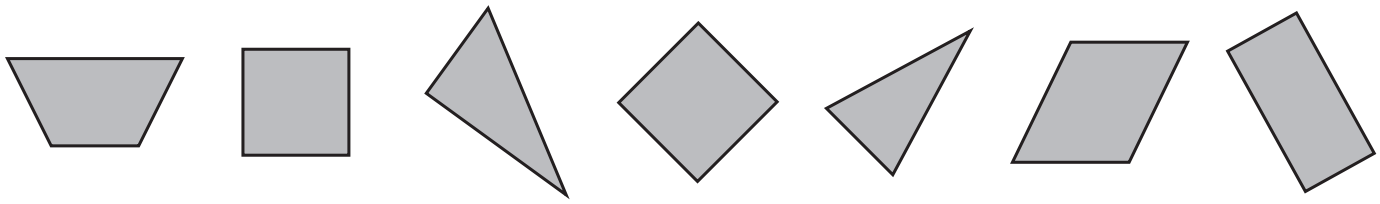

4 lados

COPYRIGHT © 2017 JUMP MATH: PROHIBIDA LA REPRODUCCIÓN. EDICIÓN EN ESPAÑOL